Global History Sample Exam

Name: _____

1)

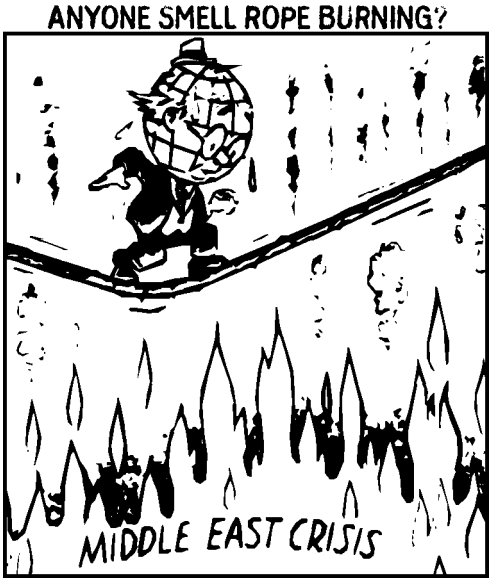

The *main* idea of the cartoon is that the crisis will

A) be controlled by Western democracies
B) be confined to the Middle East
C) eventually affect the entire world
D) totally destroy the Islamic religion

2) Before towns and cities can develop in a society, the society needs to establish

A) a democratic government
B) a writing system
C) an agricultural surplus
D) an educational system

3) Which statement *best* explains why democratic governments failed in many European nations after World War I?

A) The governments were unable to solve serious economic problems in these nations.
B) These nations were constantly threatened by attacks from the victors of the war.
C) The working classes were put in control of industrial production in these nations.
D) The United States openly interfered in European political affairs.

4) Which situation contributed most to the beginning of the Renaissance?

A) Strong rulers censored new ideas.
B) Europe became increasingly isolated from other regions.
C) The emphasis on religious uniformity increased.
D) A wealthy class that supported the arts emerged.

5)

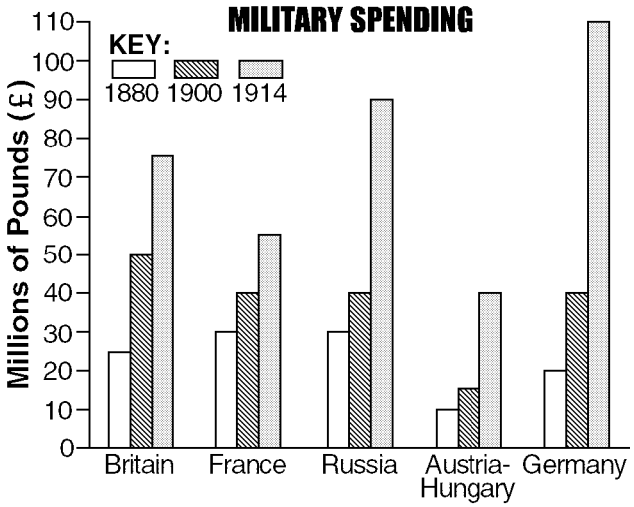

Which is an accurate statement based on the information in the graph?

A) In 1914, the five major European powers shown spent more on military programs than on any other program.
B) In 1914, Germany spent more money on its military than did the other European nations shown.
C) In 1914, Russia was the most militaristic of all the European nations shown.
D) In 1914, Austria-Hungary attempted to end the arms race in Europe.

6)

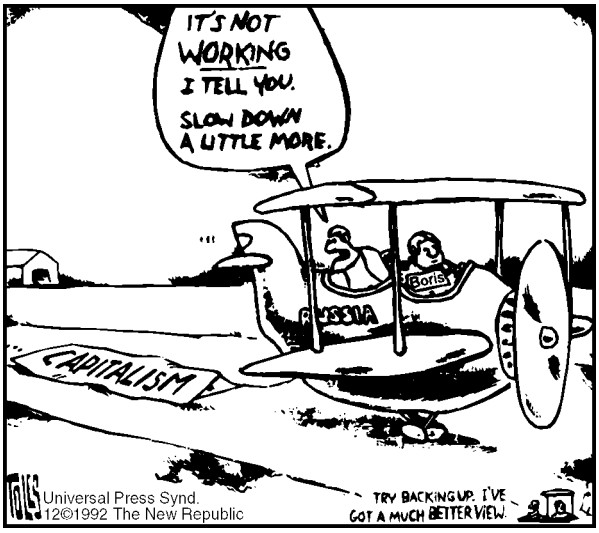

This 1992 cartoon refered to Russia's

A) constant fear of invasion from the West
B) tendency to establish totalitarian rule during a crisis
C) attempts to settle foreign policy disputes
D) difficulty in establishing economic reforms

7) **"Zionists Demand a Homeland"**
"Croatians Call for Self-Determination of Croatia"
"German Unification Completed"

These headlines reflect the concept of

A) Marxism
B) isolationism
C) militarism
D) nationalism

8) The teachings of Confucius encouraged people to

A) reject government authority
B) follow a code of moral conduct
C) put their own interests first
D) believe in reincarnation

9)

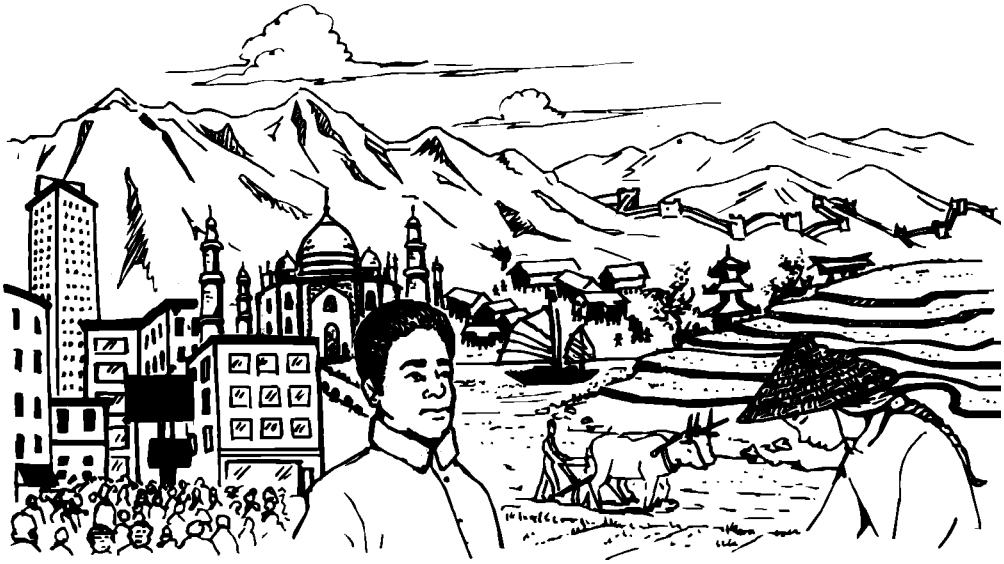

The illustration below shows details that reflect various features of Asian life.

Identify *three* details from the illustration and for each detail identified:

(1) Explain how it reflects a political, economic, or social feature in Asian life.
(2) Discuss why the feature has been important to the development of a specific nation of Asia.

10) "For oh," say the children, "We are weary,
And we cannot run or leap;
If we cared for any meadows, it were merely
To drop down in them and sleep....
And, underneath our heavy eyelids drooping
The reddest flower would look as pale as snow
For, all day, we drive the wheels of iron
In the factories, round and round."

This poem expresses concern for the

A) pollution of the environment by industrial waste
B) need for on-site day-care facilities in factories
C) increasing use of automation in factories
D) exploitation of children in factory jobs

11) In Africa, South Asia, and Latin America, people have moved from rural villages to urban areas to

A) find job opportunities in the cities
B) avoid the high cost of living in rural areas
C) escape the poor climates in rural areas
D) live among people of different ethnic backgrounds in the cities

12) According to Karl Marx, history is the record of the

A) wars and conflicts between national leaders
B) struggle between classes in society
C) increasing prosperity brought about by industrialization
D) granting of more political liberties to all people