Think Tank Scholar

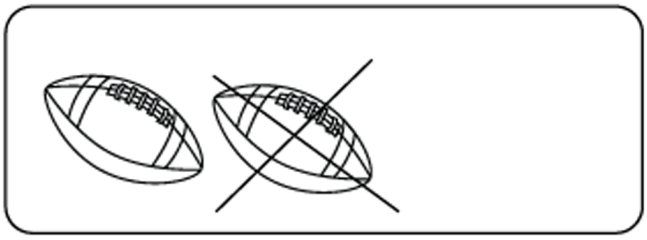

Solve the subtraction problems below.

2 - 1 =

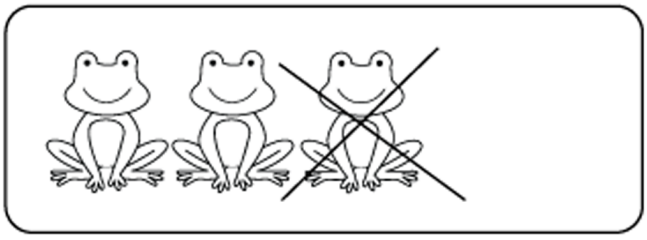

3 - 1 =

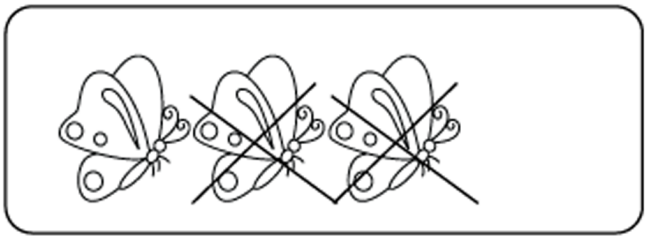

3 - 2 =

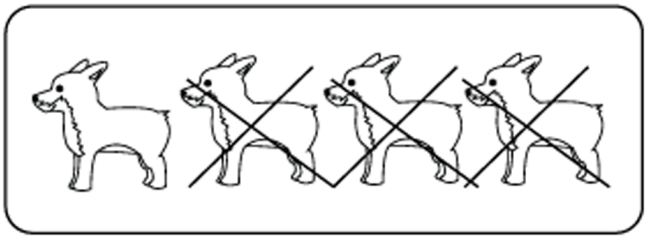

4 - 3 =

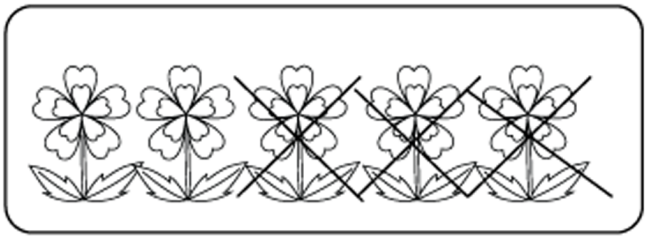

5 - 3 =

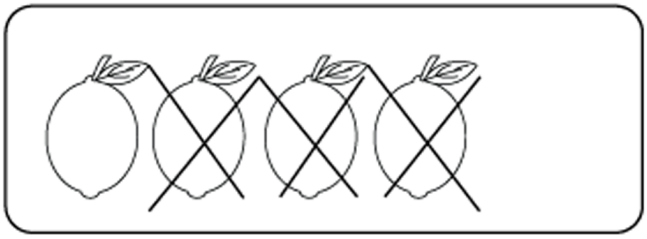

4 - 3 =

©2020 Think Tank Scholar, LLC