Think Tank Scholar

Solve the subtraction problems below.

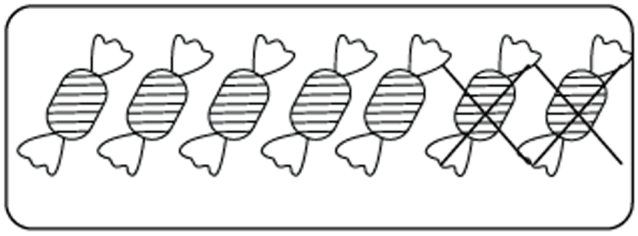

7 - 2 = ☐

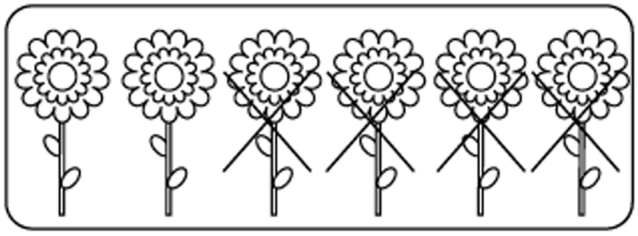

6 - 4 = ☐

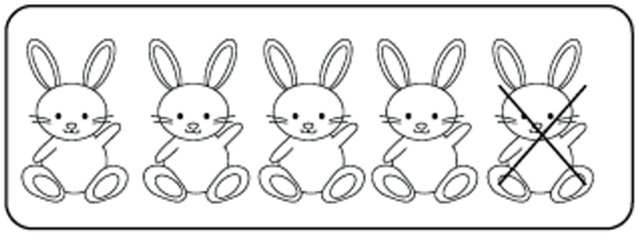

5 - 1 = ☐

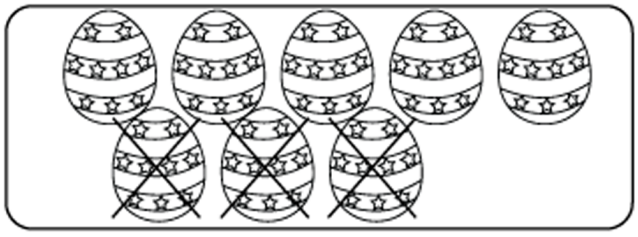

8 - 3= ☐

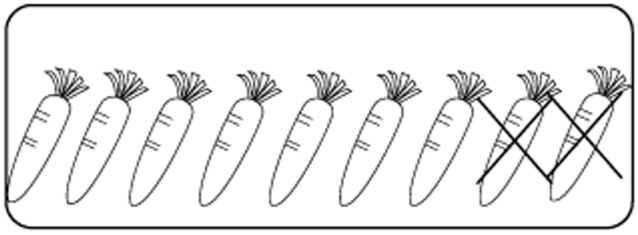

9 - 2= ☐

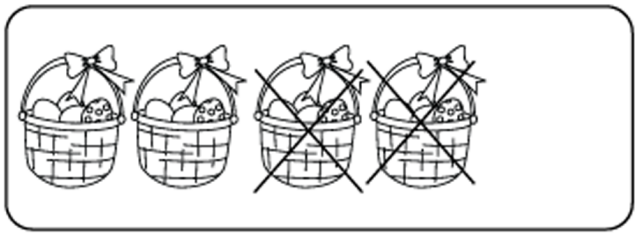

4 - 2= ☐

©2020 Think Tank Scholar, LLC