Name: _____ Date: _____

let's count SHAPES!

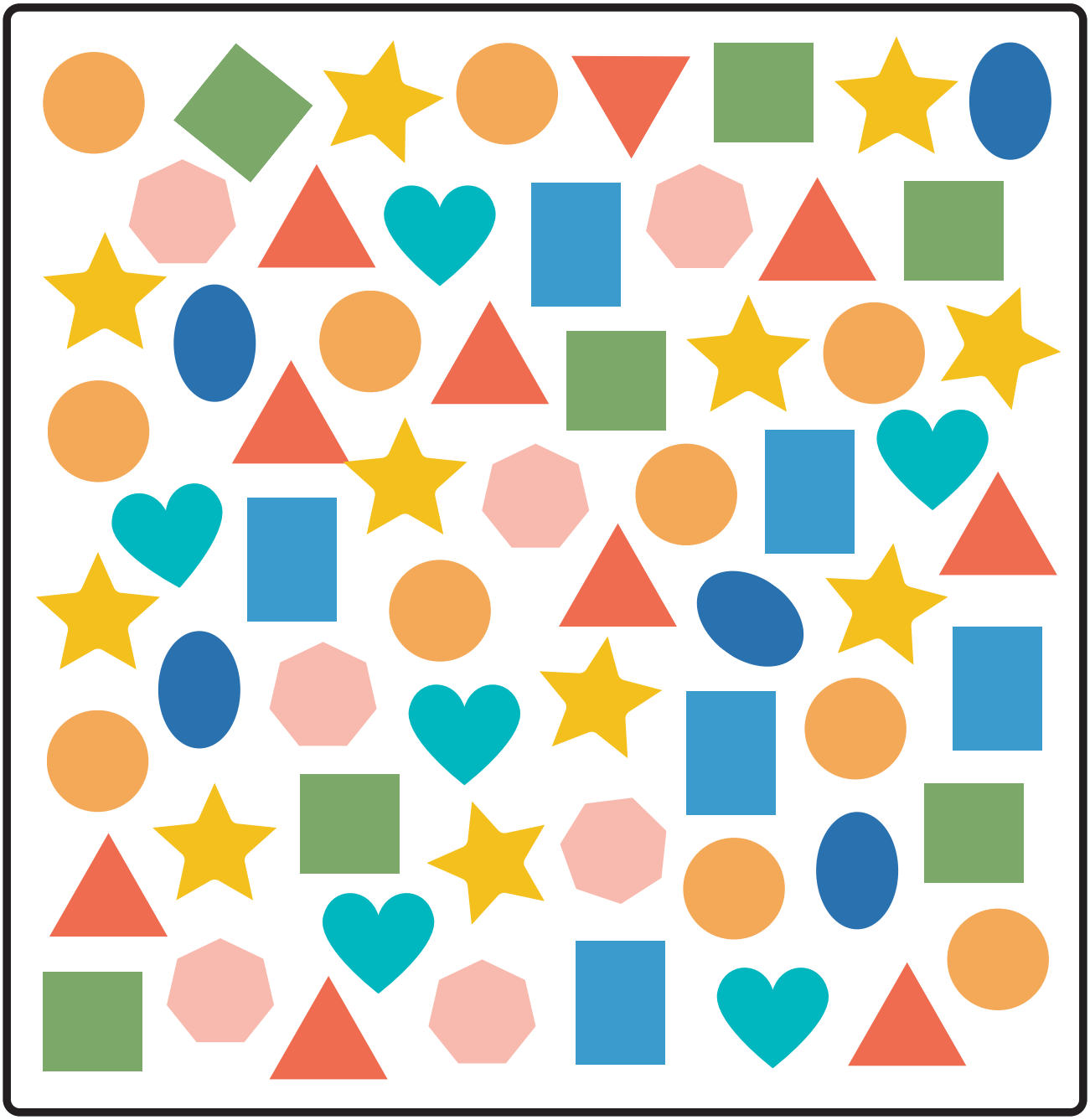

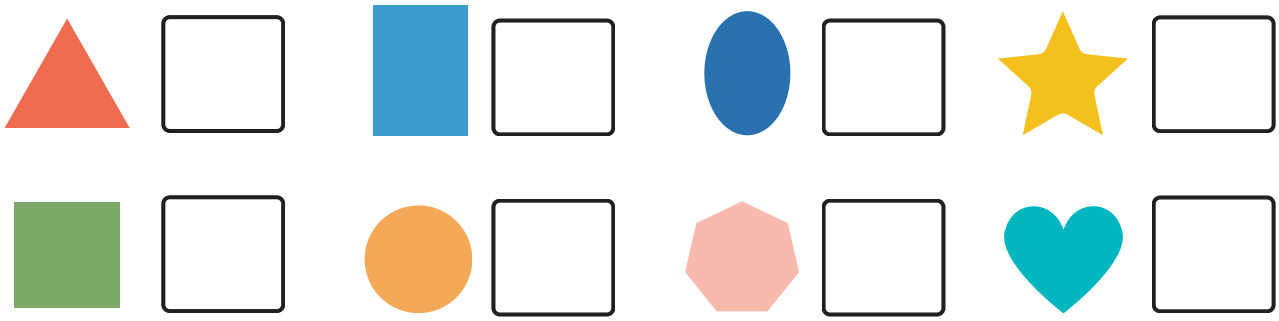

Count and write your answers in the chart below

Roy's Boys