Growing Journal

TABLE OF CONTENTS

Set Up 1

Week One 4

Week Two 7

Week Three 9

Week Four 11

Week Five 13

Harvest 15

GROW GARDEN SET UP

Draw and label the parts of your Grow Garden.

Create an instruction manual. Use words, pictures, or both to list the steps for setting up a Grow Garden.

Steps:

1

2

3

4

5

6

Steps:

7

8

9

10

11

12

JOURNAL WEEK 1

Type of Seeds planted: _____

Number of Seeds planted: _____

What was your favourite part of setting up the Grow Garden?

_____

_____

What was difficult? How would you change it next time?

_____

_____

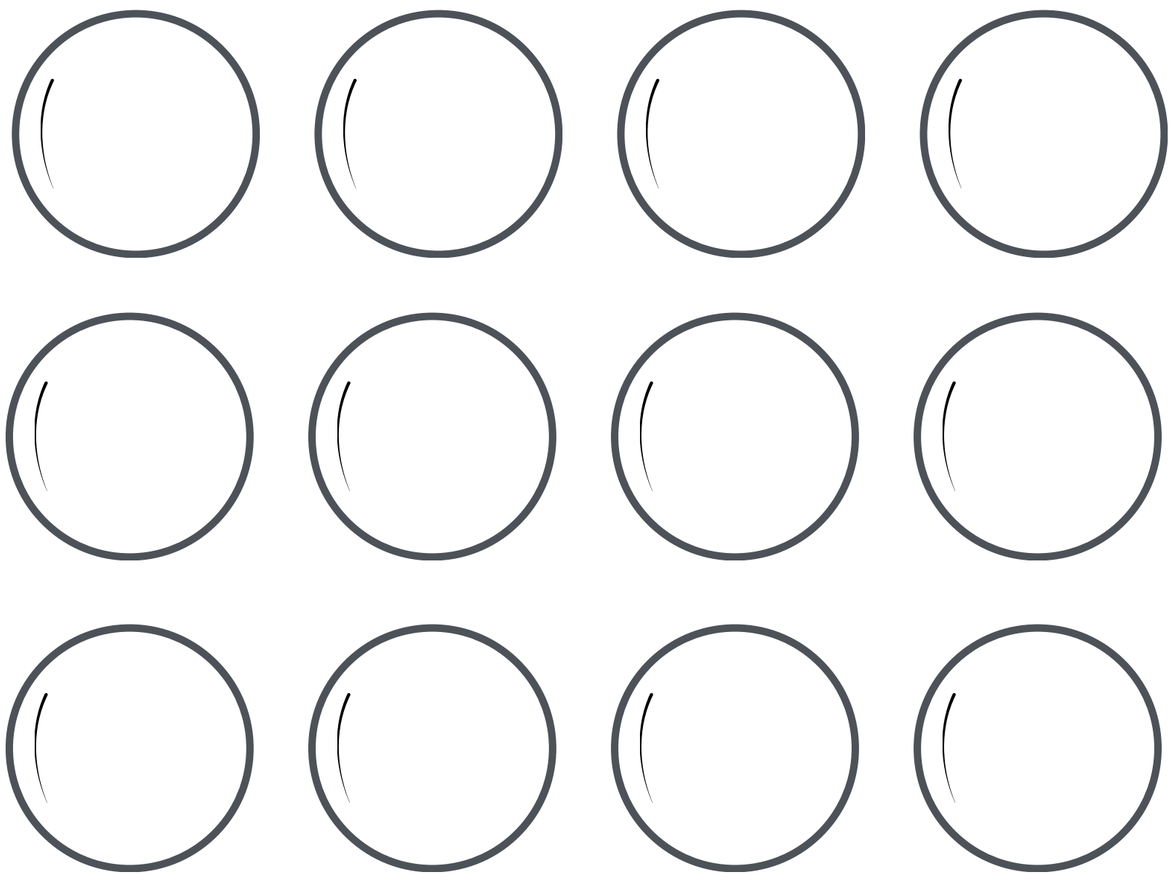

Colour the pot(s) you think will sprout the fastest.

Number of Sprouts: _____

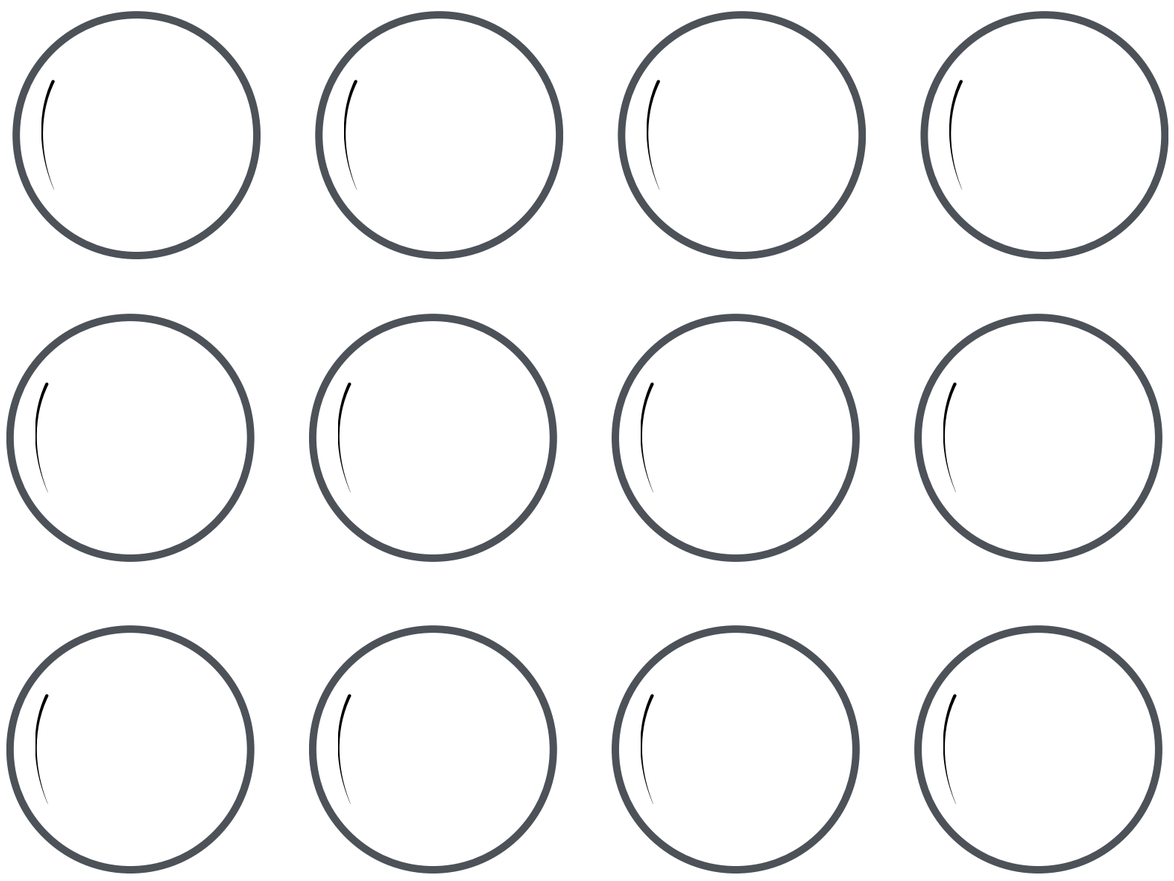

Colour the pot(s) you think will sprout the fastest.

Did anything surprise you about your garden this week?

_____

_____

_____

How many sprouts do you think your garden will have next week?

_____

Draw a picture of your garden and describe how the sprouts look.

JOURNAL WEEK 2

Number of Sprouts: _____

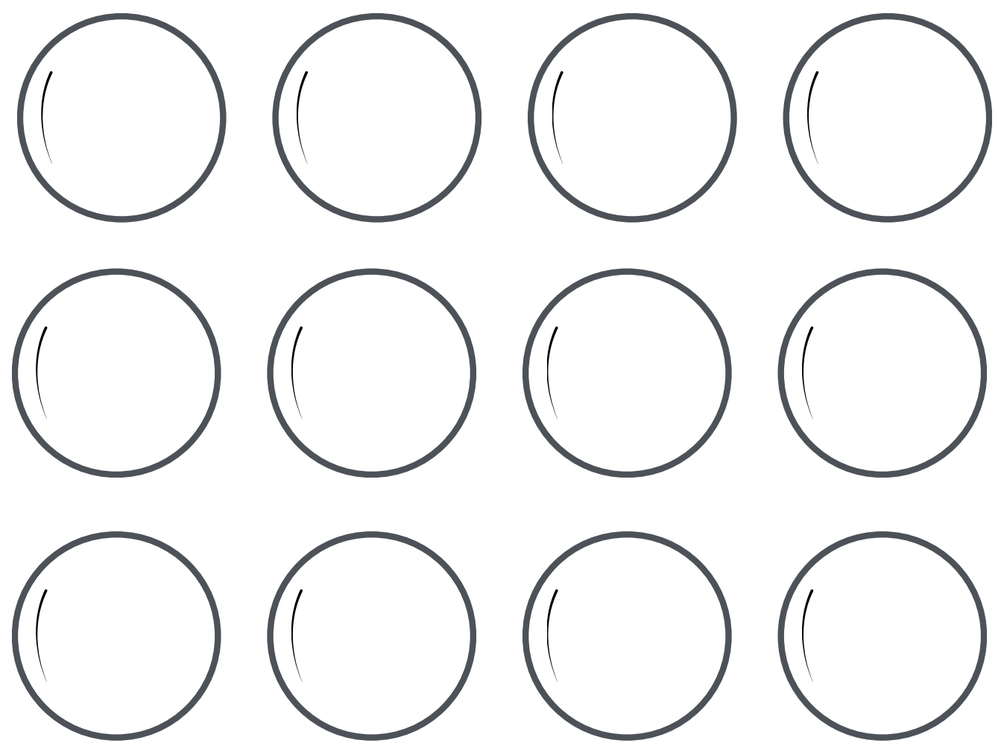

Colour the pots that have sprouts in them.

Colour the pots that have sprouts in them.

How tall is the highest sprout in your garden?

_____ mm

_____ cm

_____ m

How many leaves do you think your garden will have next week?

_____

Draw a picture of your garden and describe how the sprouts look.

JOURNAL WEEK 3

Number of Leaves: _____

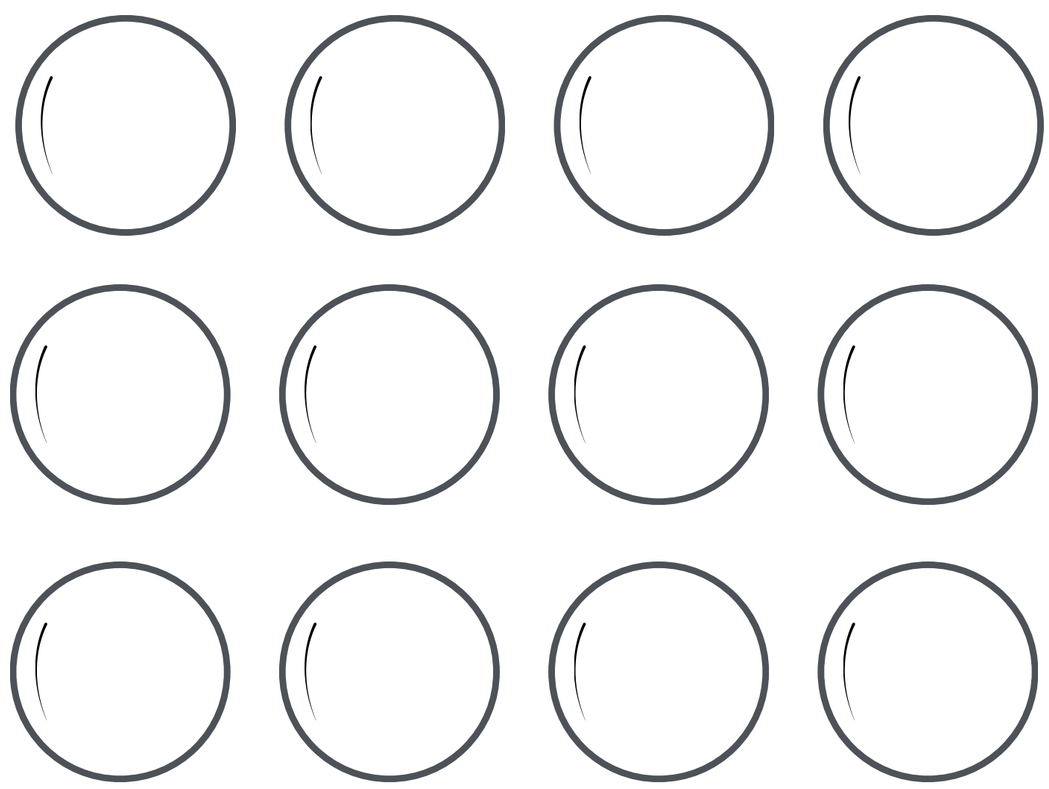

Colour the 4 pots with the most leaves in them.

Measure the height of the tallest plant in your garden.

_____ mm

_____ cm

_____ m

How tall do you think your plant will be next week?

_____

Draw a picture of your garden and describe how the sprouts look.

JOURNAL WEEK 4

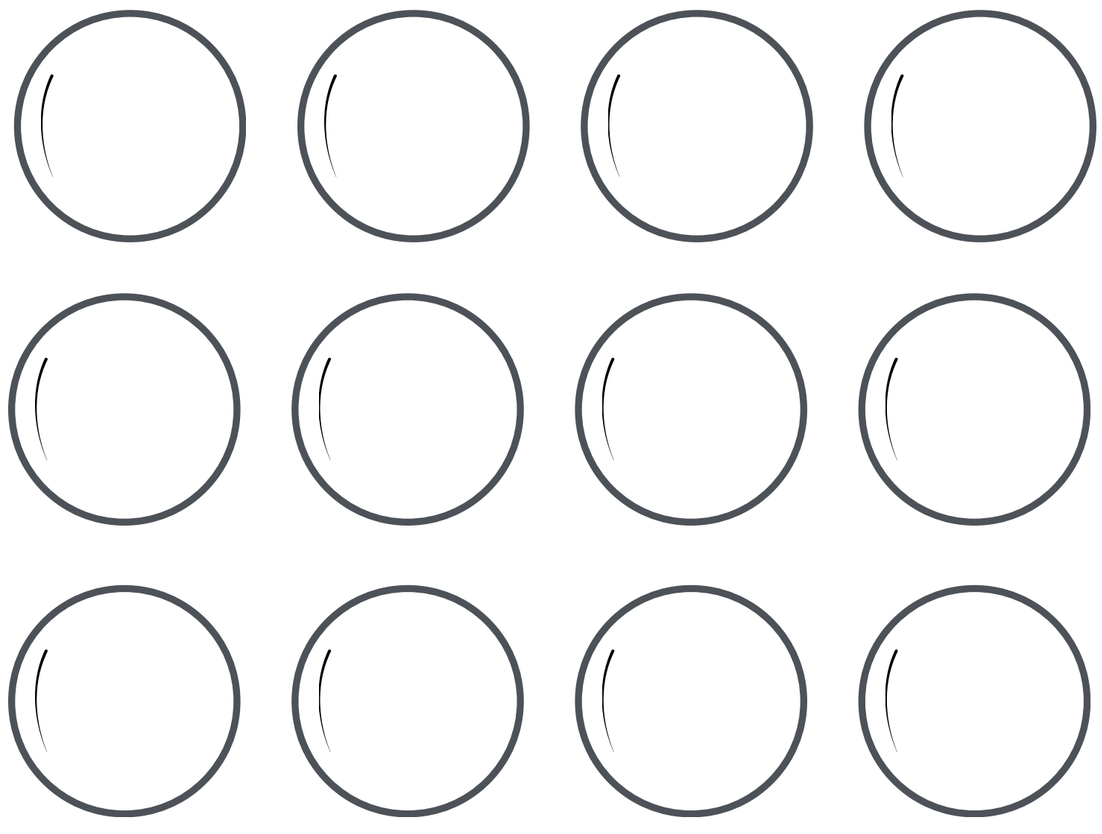

Colour the 2 pots with the plants you think are the healthiest.

Why do you think those plants are the healthiest?

_____

_____

_____

Measure the height of the tallest plant in your garden.

_____ mm

_____ cm

_____ m

Draw a picture of your garden and describe how the sprouts look.

JOURNAL WEEK 5

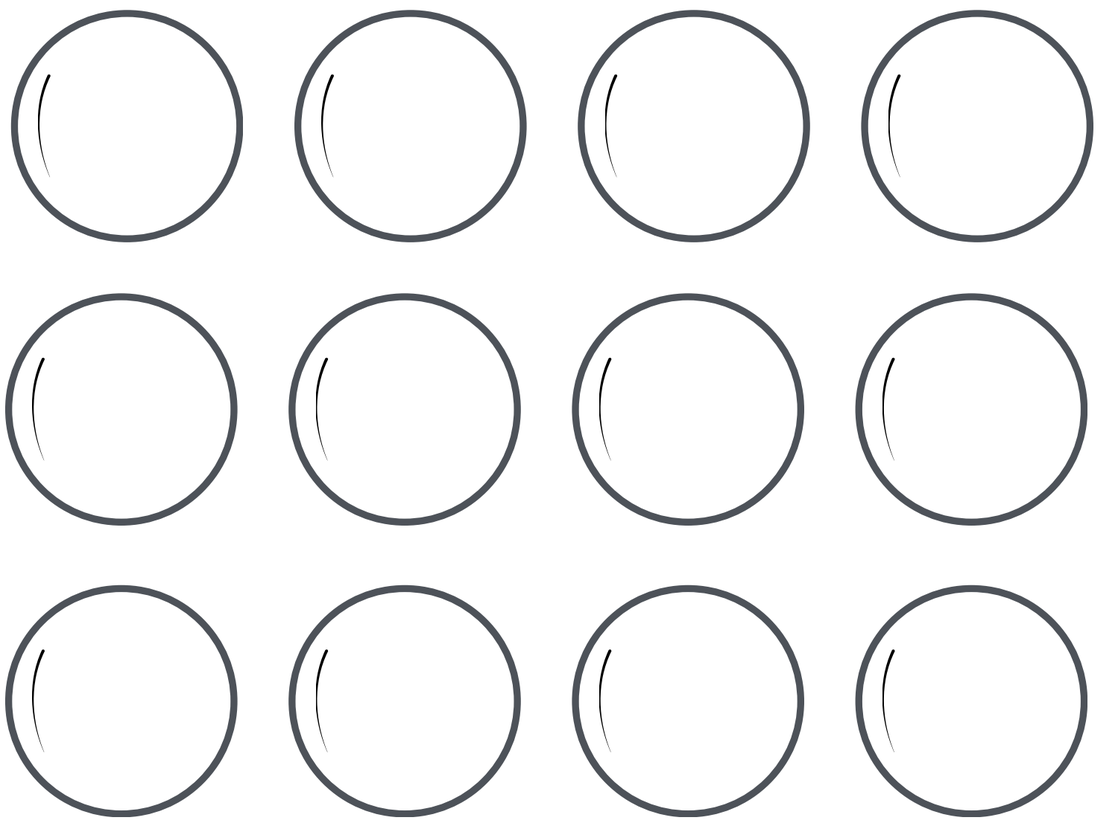

Colour the 2 pots with the plants you think are the healthiest.

Write the number of pots with plants in them as a fraction and a percentage.

$\frac{\square}{\square}$ OR _____ %

Measure the height of the tallest plant in your garden.

_____ mm

_____ cm

_____ m

Draw a picture of your garden and describe how the sprouts look.

GROW GARDEN HARVEST

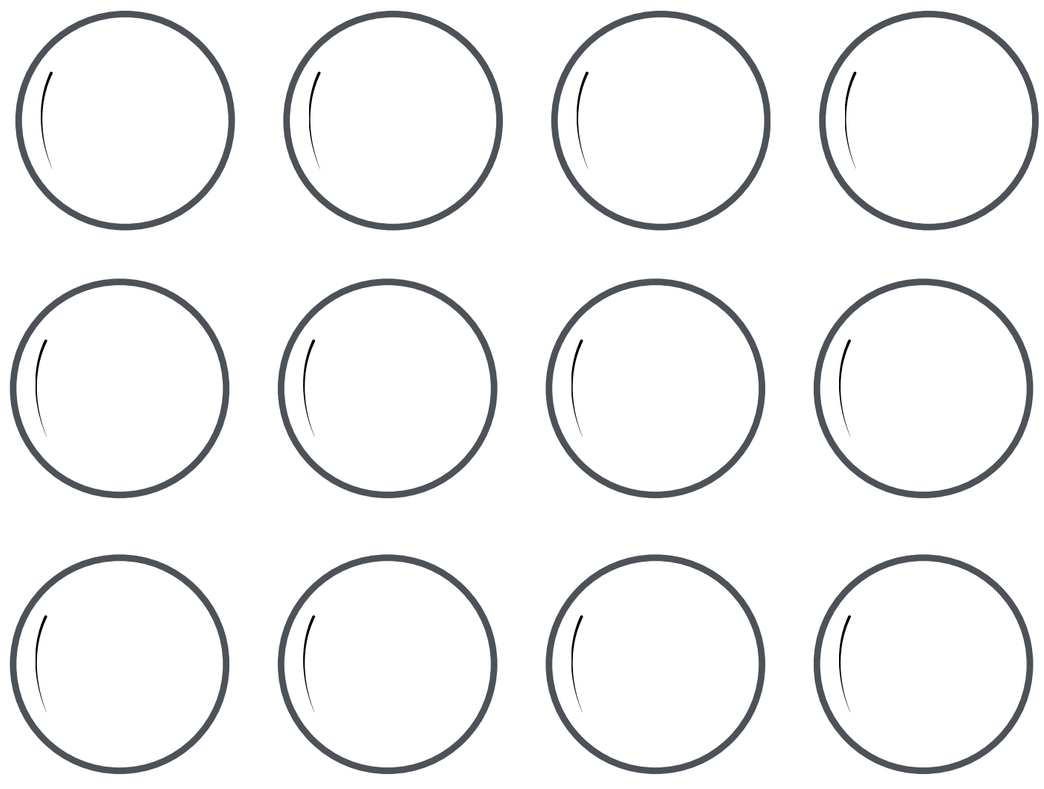

Colour the pot with the healthiest plant in it.

List 3 reasons you chose this plant as the healthiest.

1.

2.

3.

What are you going to do with your harvest?

Draw a picture of your garden and describe how the sprouts look.

@SucSeedCanada

www.SucSeed.ca