BrainSnack®

BRAIN BUSTING, MIND TWISTING, IQ CRUSHING PUZZLES

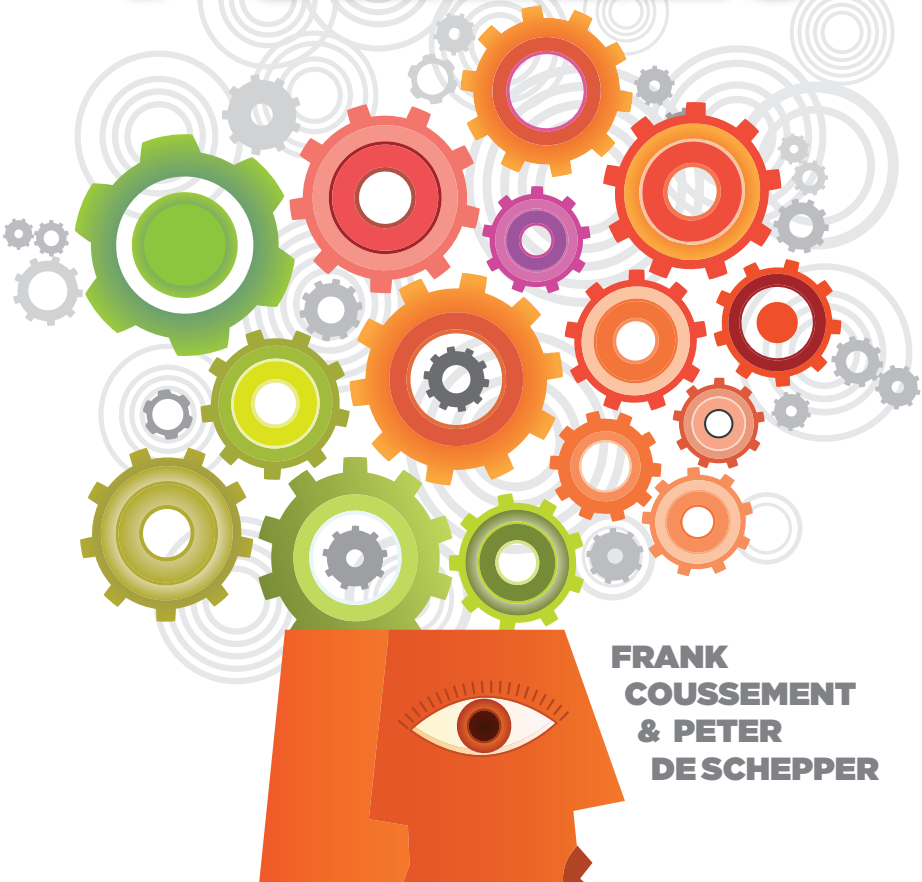

FRANK COUSSEMENT & PETER DE SCHEPPER

BrainSnack® Puzzles

1

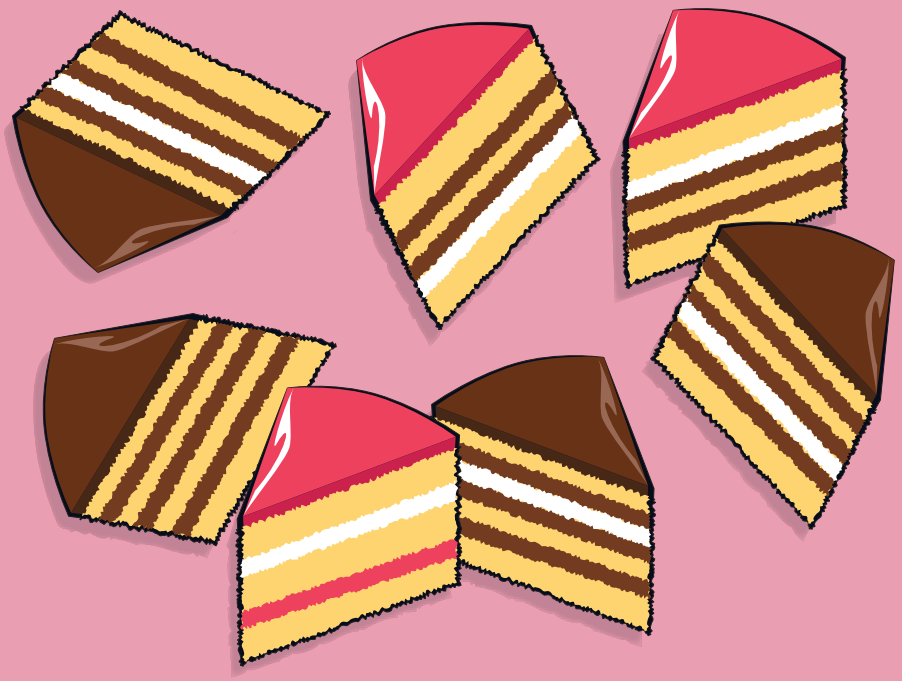

From how many different cakes do these pieces originate?

BrainSnack® Puzzles

2

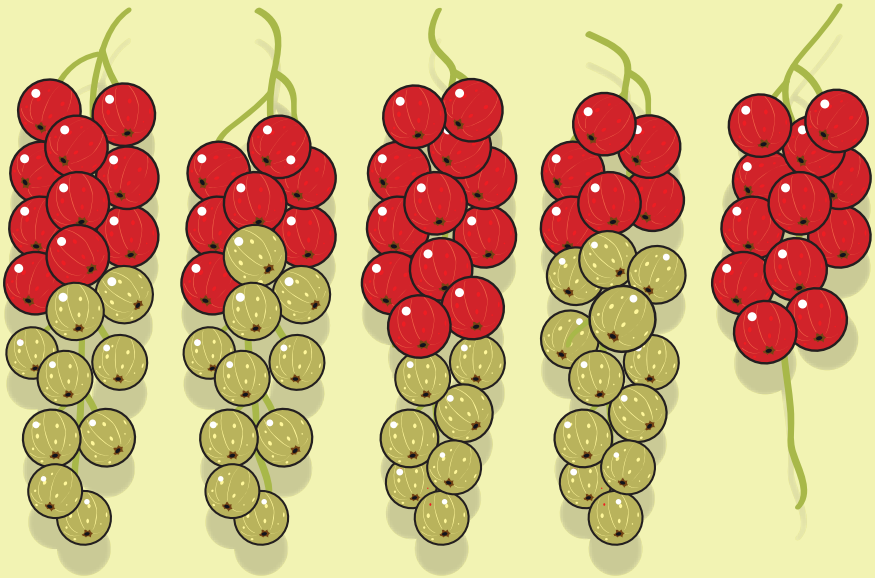

How many unripe berries
are missing from the last branch?

BrainSnack® Puzzles

3

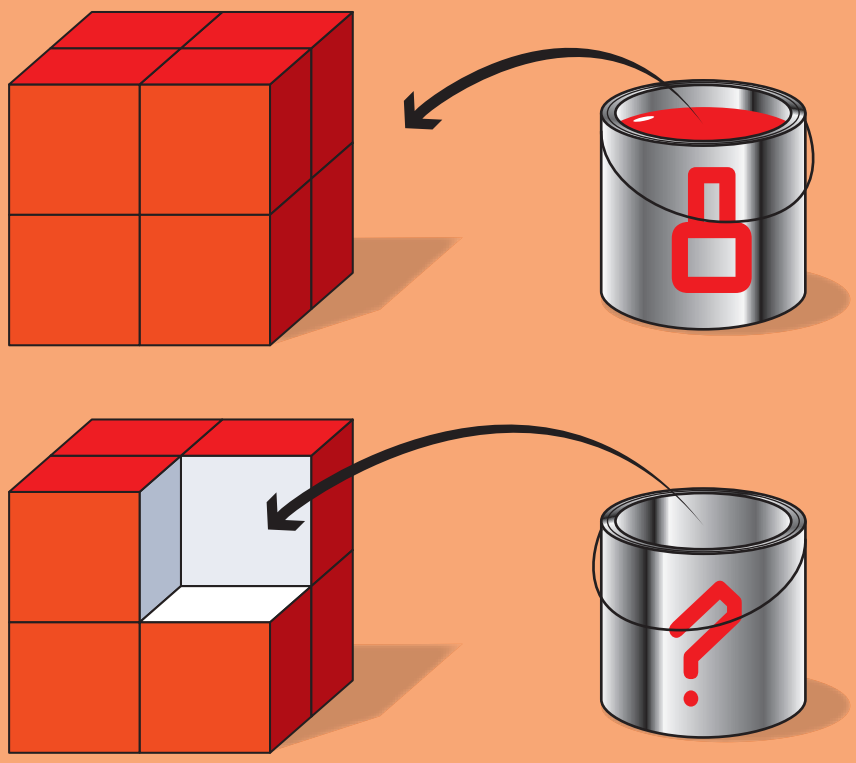

To paint the outside of this cube, you need eight gallons of paint.

How many gallons of paint do you need to paint the white part?

BrainSnack® Puzzles

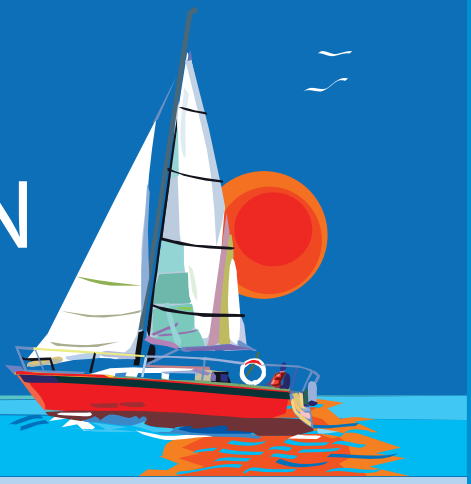

4

NEWPORT
EVERSOR
VOVINO
ORLEMAN
RIMIN?

What letter is missing from the name of the last port the yachtsman will enter?

BrainSnack® Puzzles

5

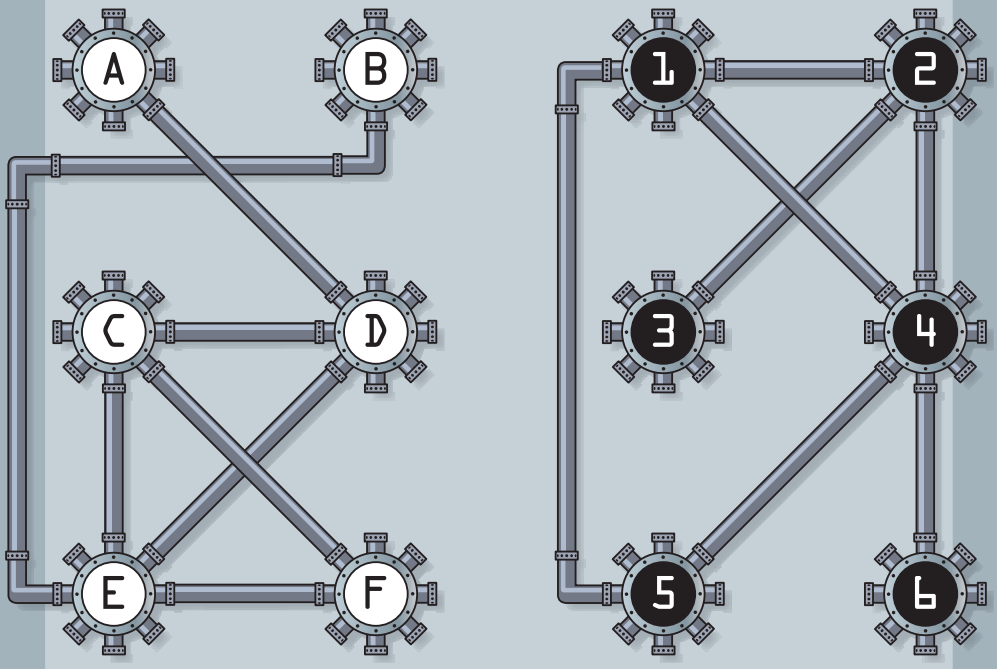

Replace every number on the right picture with a letter (A–F) so that the collectors of the pipes are linked in the same way as on the left picture (from A to D, B to E, etc.).

Answer like this: 1D2A3C4B5F6E.

BrainSnack® Puzzles

6

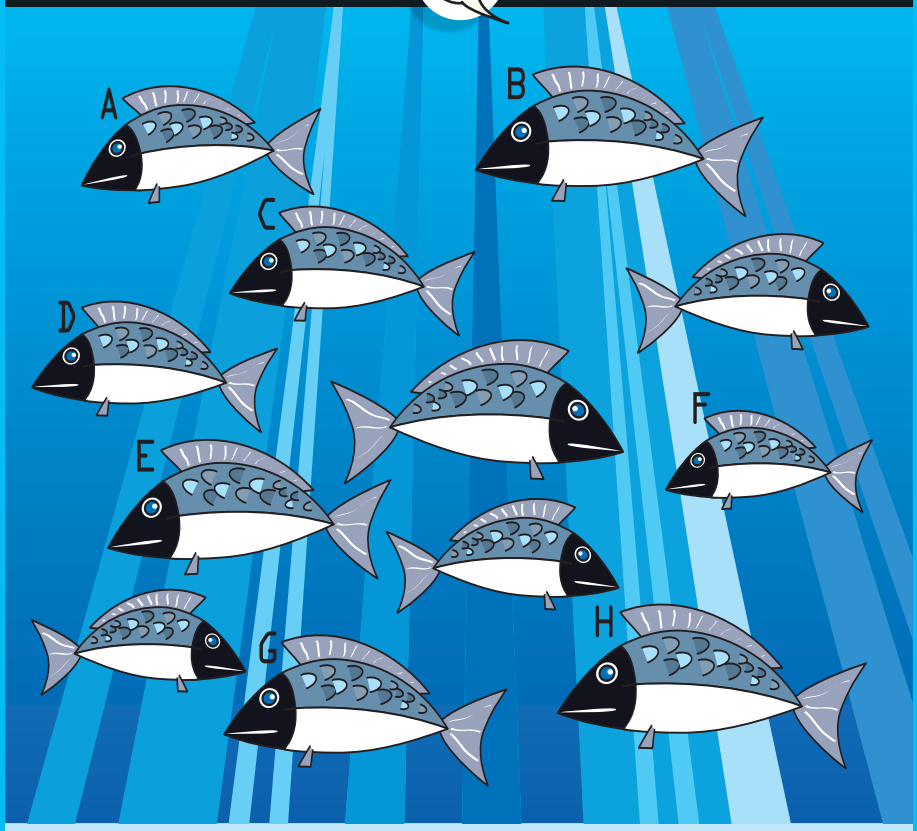

Which fish (A–H) is swimming in the wrong direction?