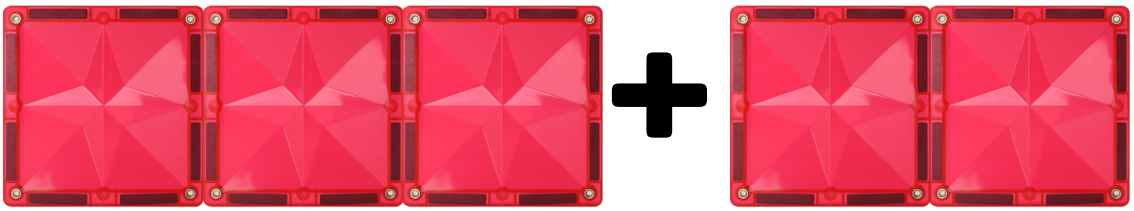

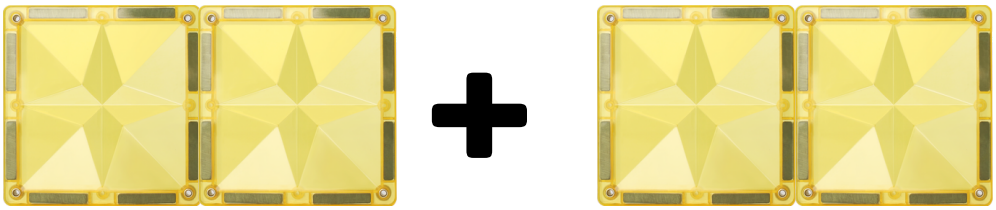

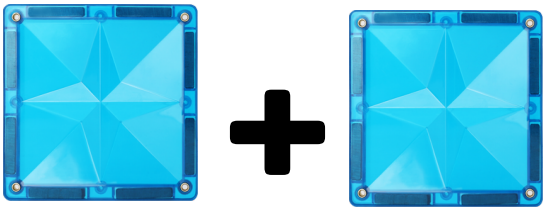

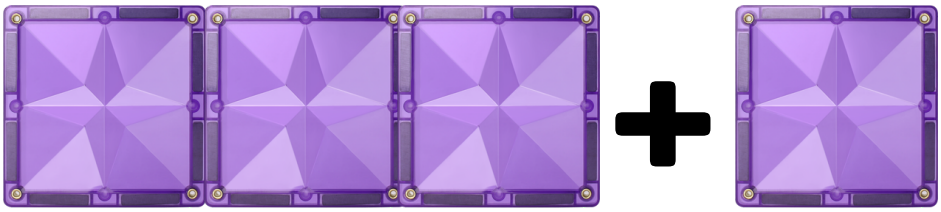

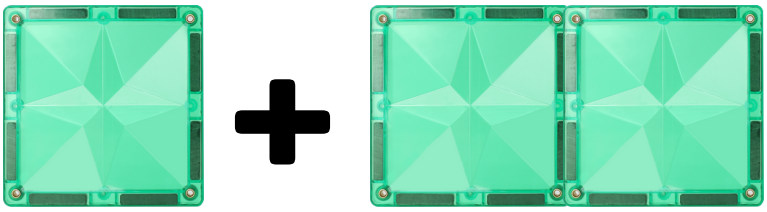

COBLO
MAGNETIC MAGIC

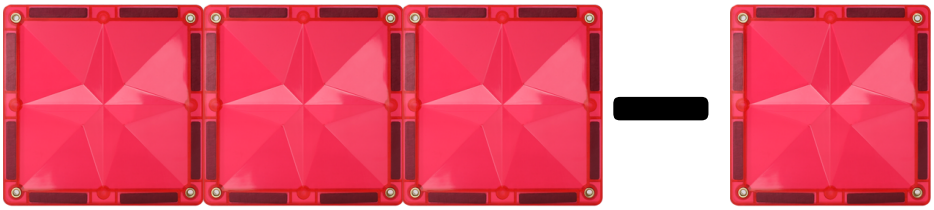

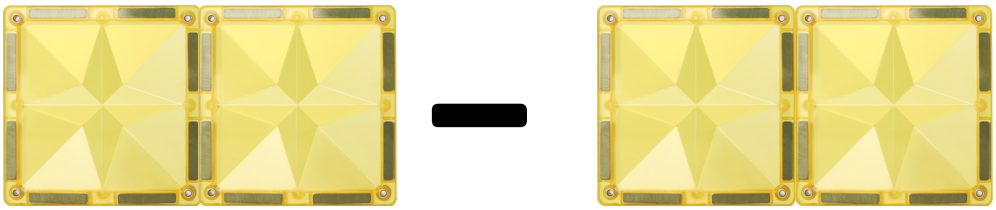

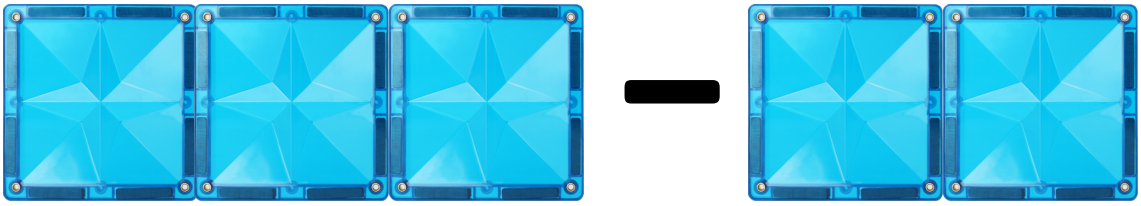

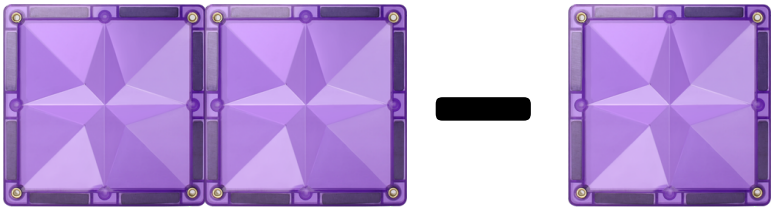

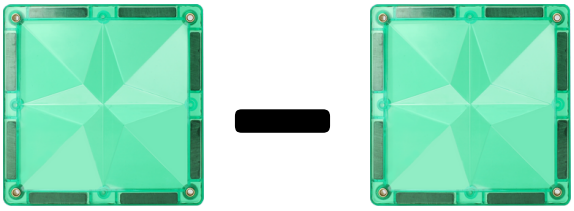

COBLO
MAGNETIC MAGIC

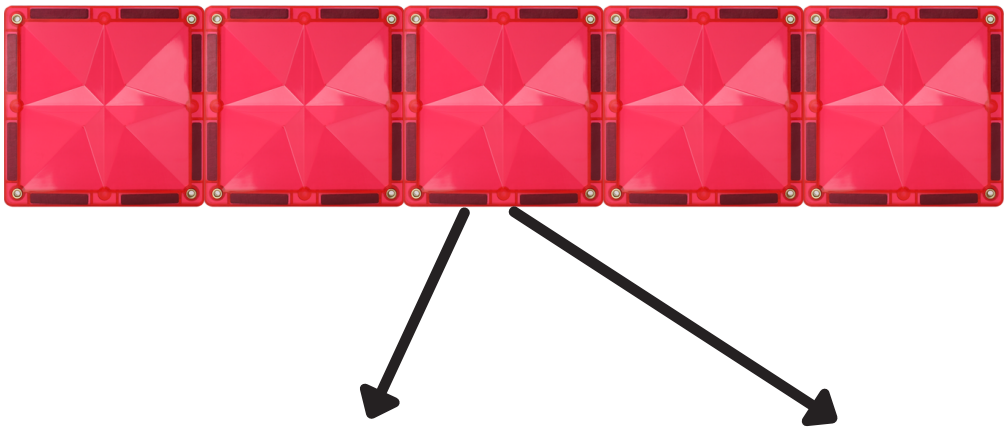

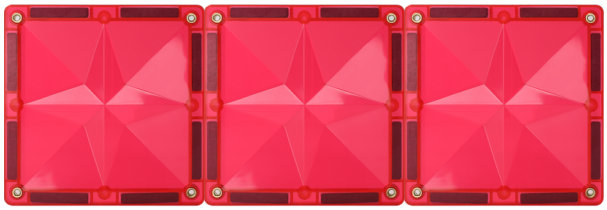

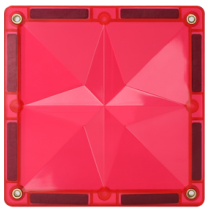

?

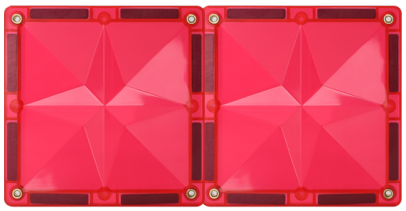

?

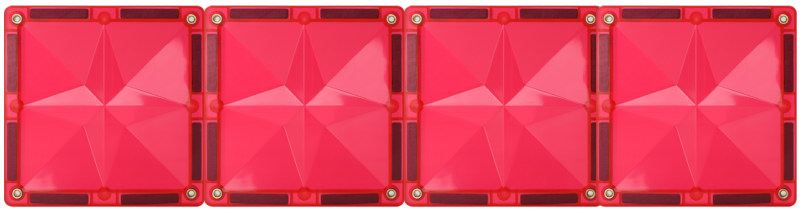

?

?

COBLO
MAGNETIC MAGIC

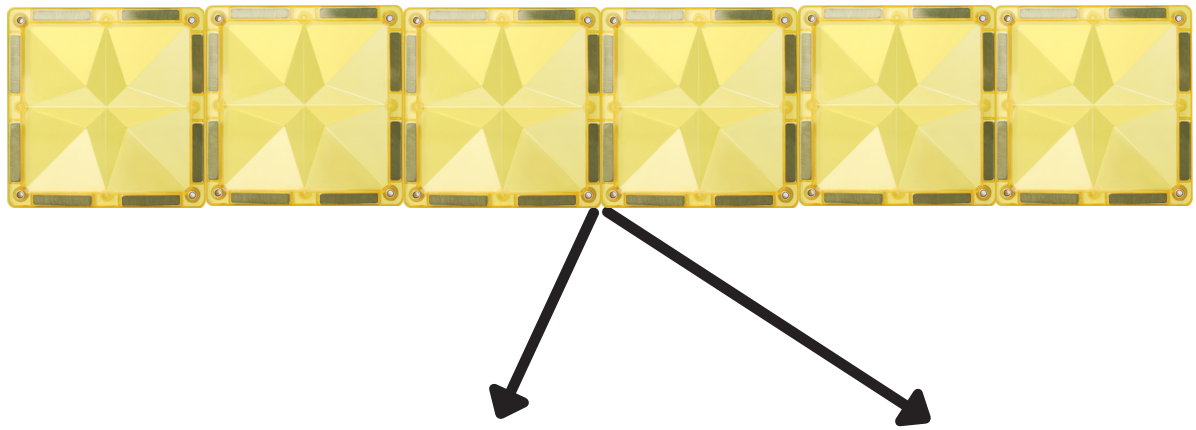

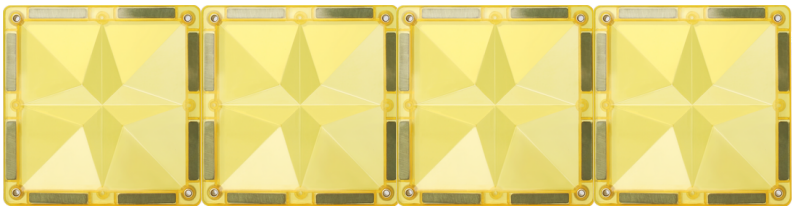

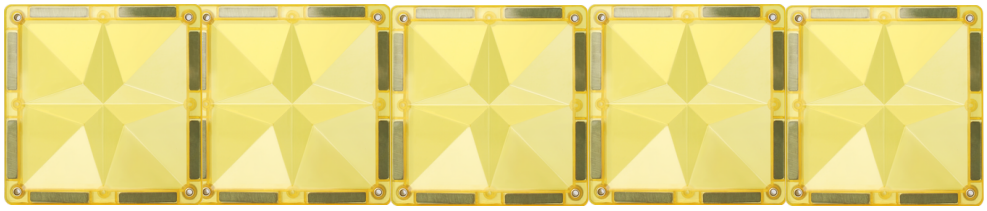

?

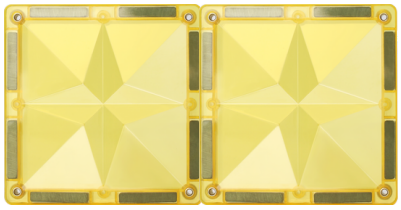

?

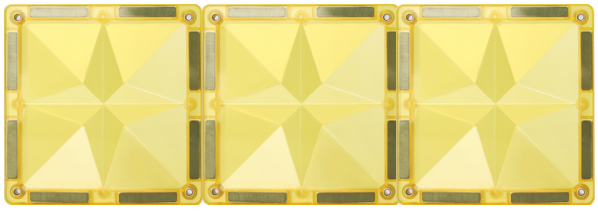

?

?

COBLO
MAGNETIC MAGIC

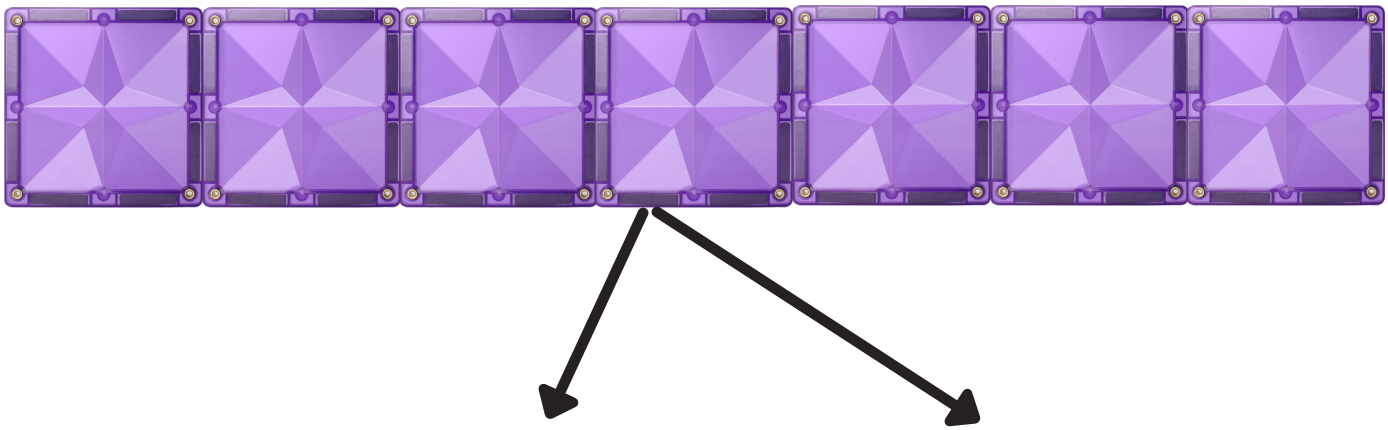

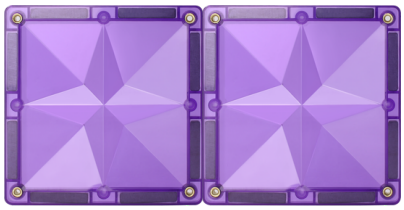

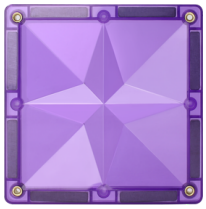

?

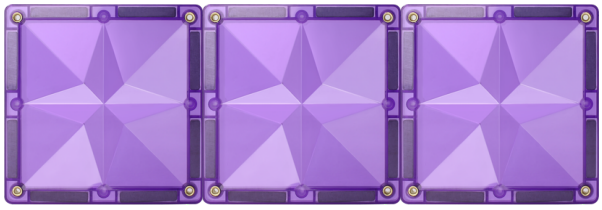

?

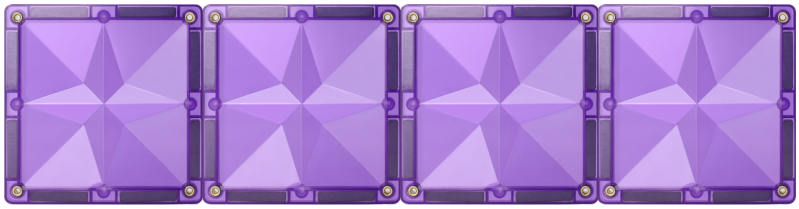

?

?

COBLO
MAGNETIC MAGIC

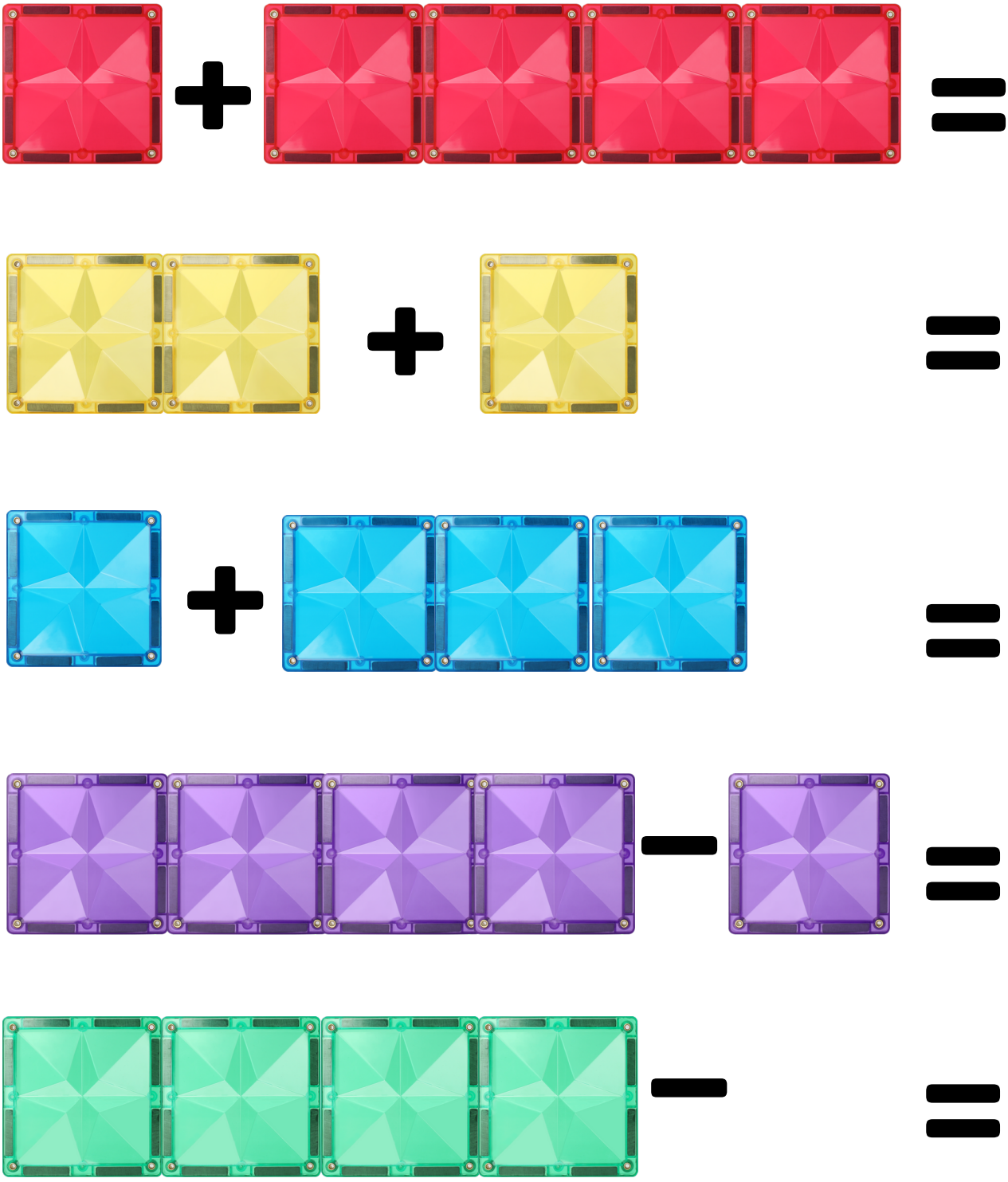

COBLO
MAGNETIC MAGIC

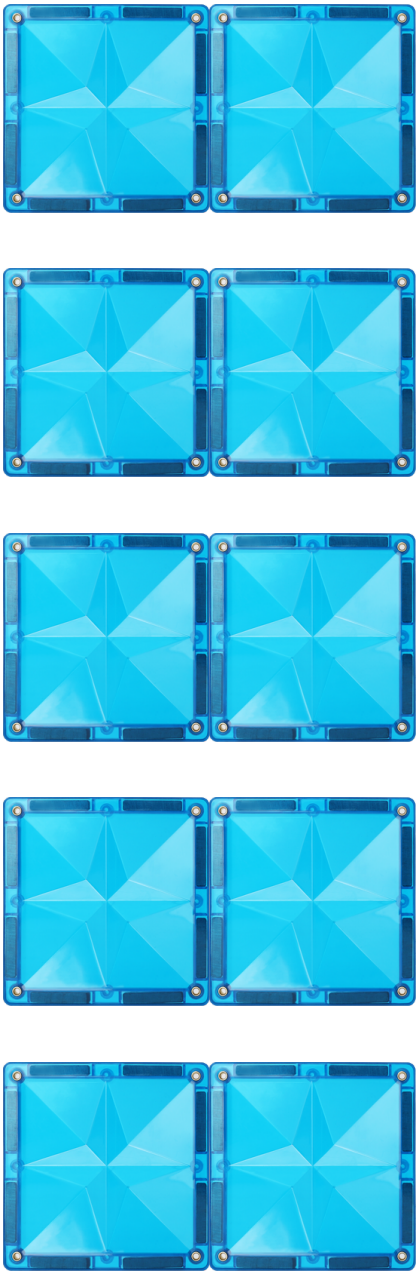

5x2=

COBLO
MAGNETIC MAGIC

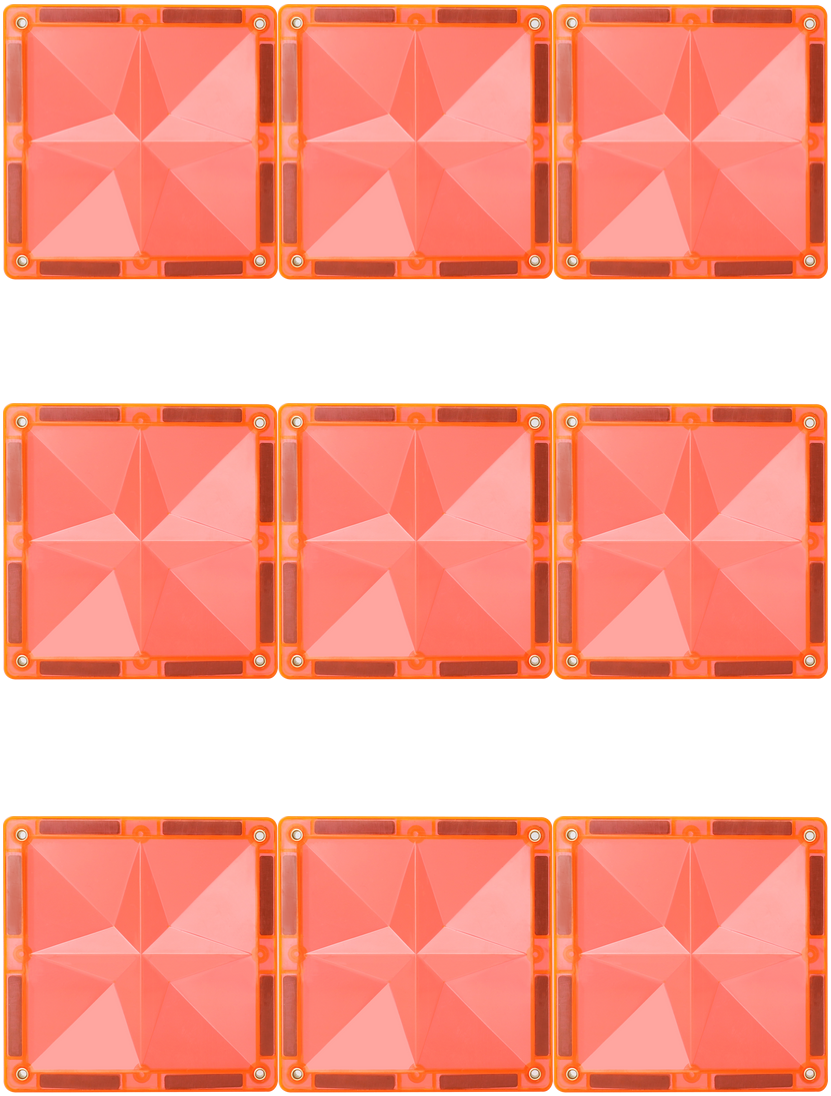

3x3=

COBLO
MAGNETIC MAGIC

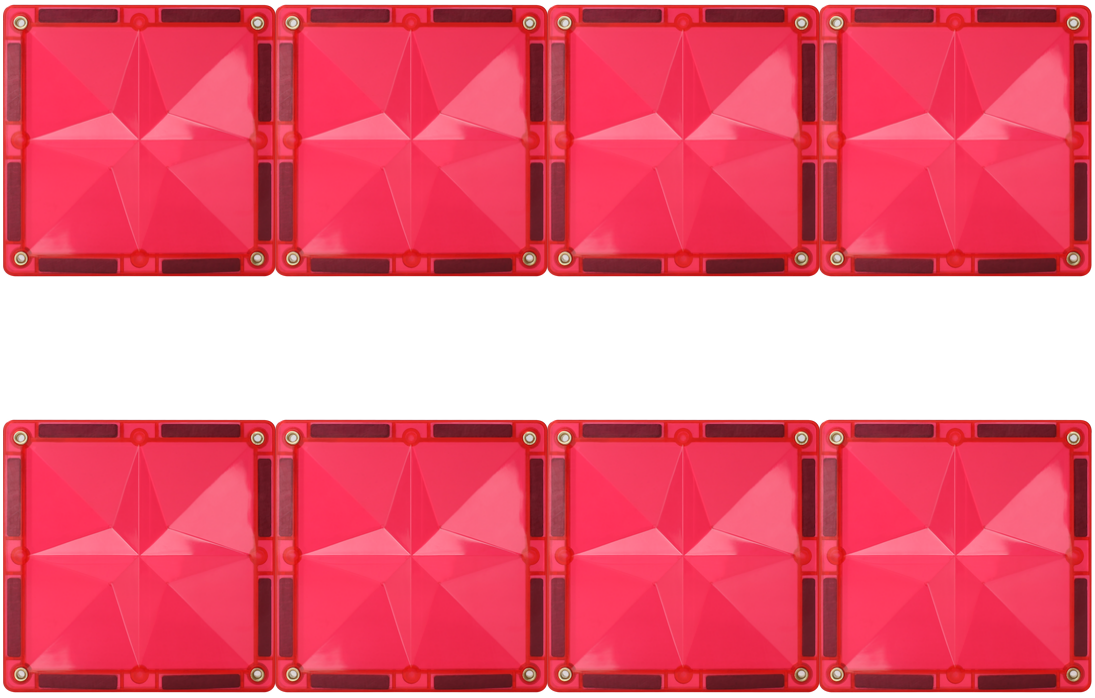

2x4=

COBLO
MAGNETIC MAGIC

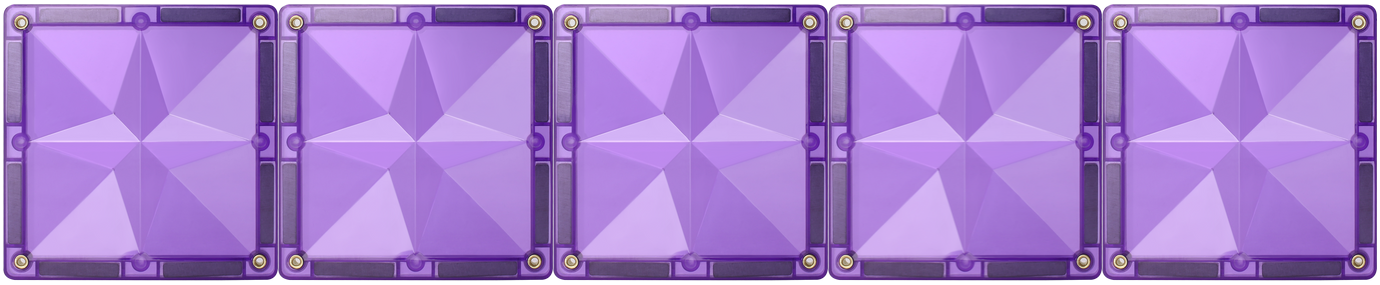

1x5=

COBLO
MAGNETIC MAGIC

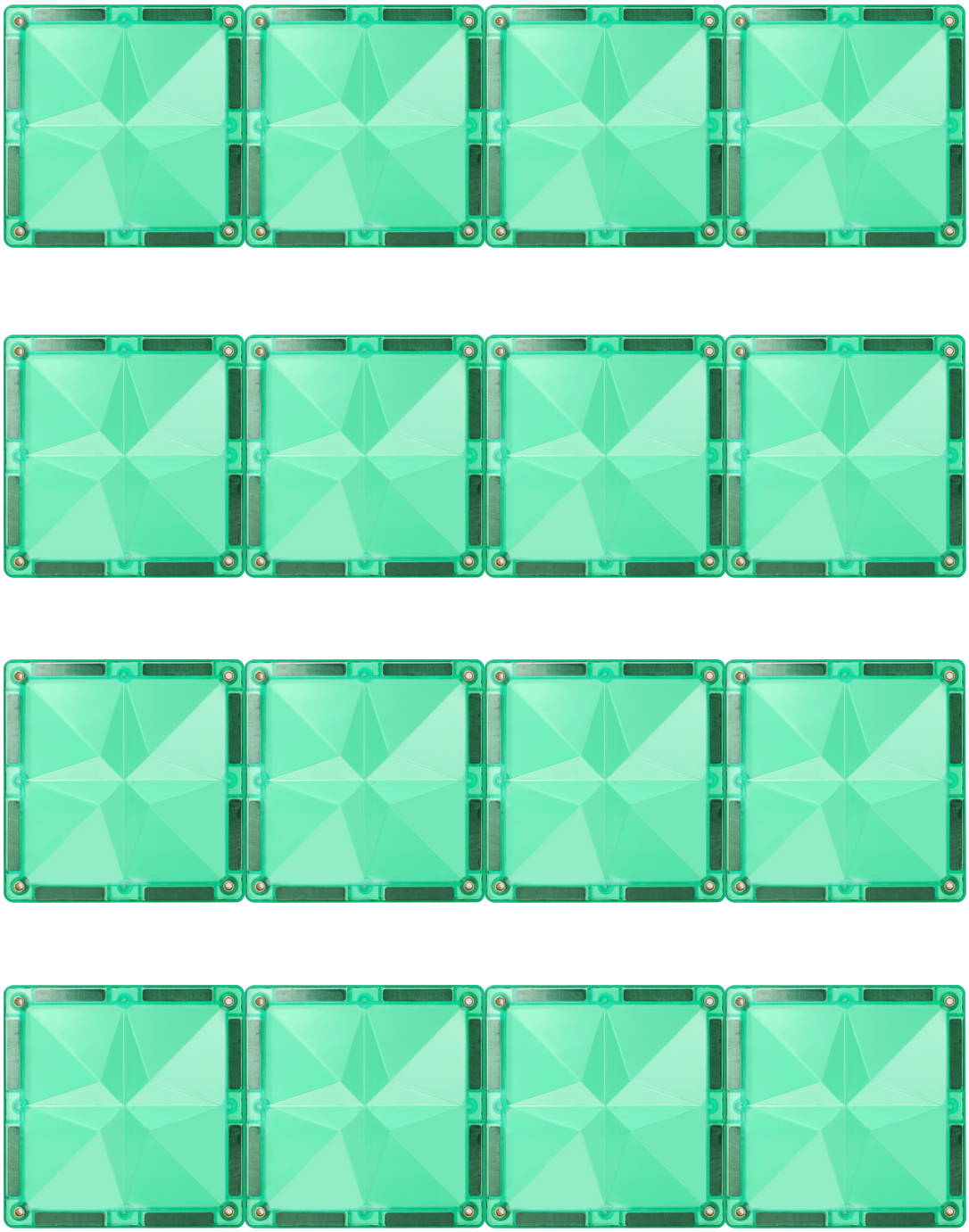

4x4=

COBLO
MAGNETIC MAGIC

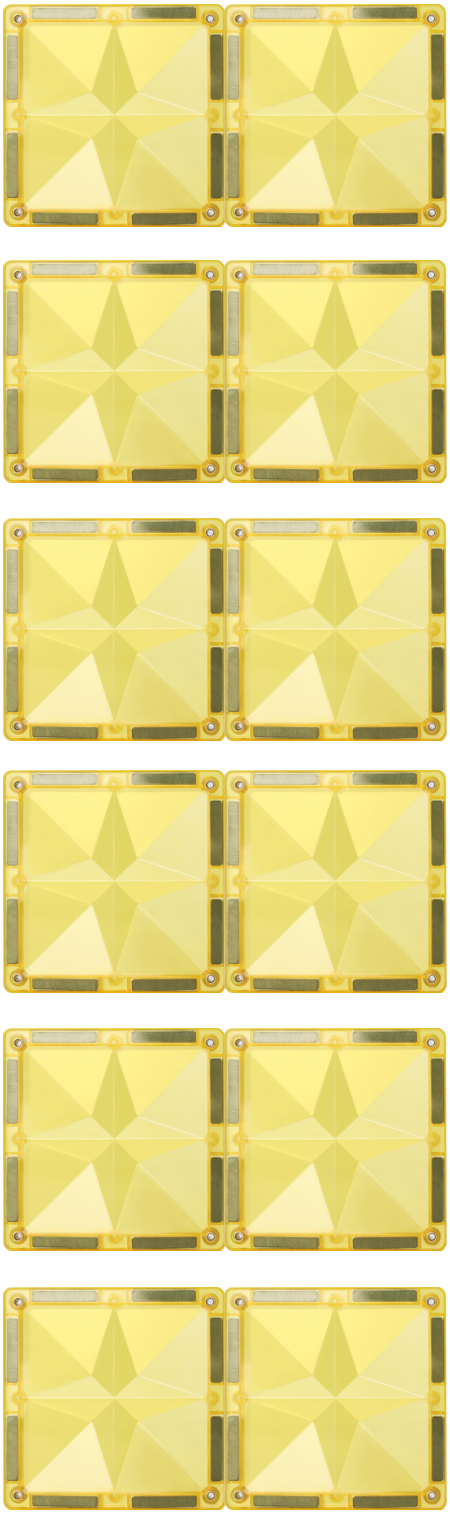

6x2=

COBLO
MAGNETIC MAGIC