Name:_____

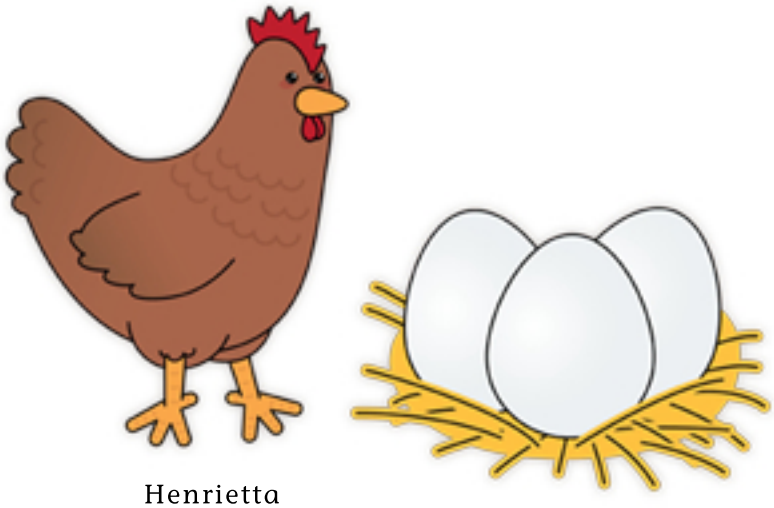

Henrietta the Hen always lays 3 eggs a day. How many eggs will she lay in 1 week?

Henrietta

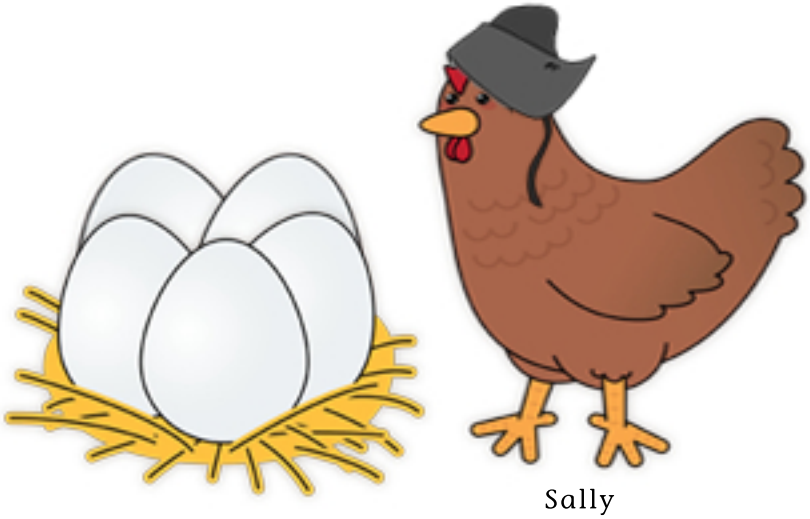

Sally the Hen lays 5 eggs every other day,because she spends half of her time hat shopping. What are the 2 possibilities of how many eggs she can lay in 1 week? Draw a picture to show how you got your answer.

Sally

Who lays more eggs in a week if they both start laying eggs on the same day?

Graphics from:
http://www.teacherspayteachers.com/Store/Lita-Lita

Graphics, Frames and/or Backgrounds by The Enlightened Elephant
http://www.teacherspayteachers.com/Store/The-Enlightened-Elephant

Who lays more eggs in a week if Henrietta doesn't lay eggs on day 1 and Sally does?

Who lays more eggs in 3 days, if they both start laying eggs on the same day?

The Farmer comes into the chicken coop after a few days and she sees 33 eggs were laid. How many were laid by Henrietta and how many were laid by Sally?

Name:_____

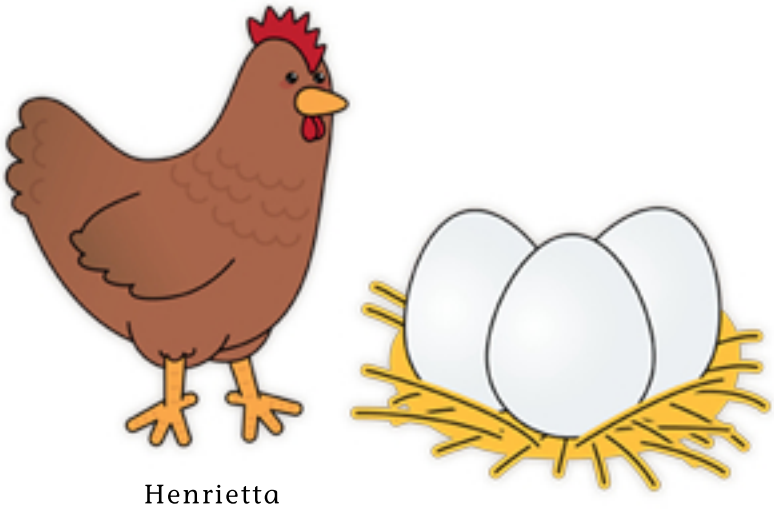

Henrietta the Hen always lays 3 eggs a day. How many eggs will she lay in 1 week?

Henrietta

3 eggs x 7 days = 21 eggs

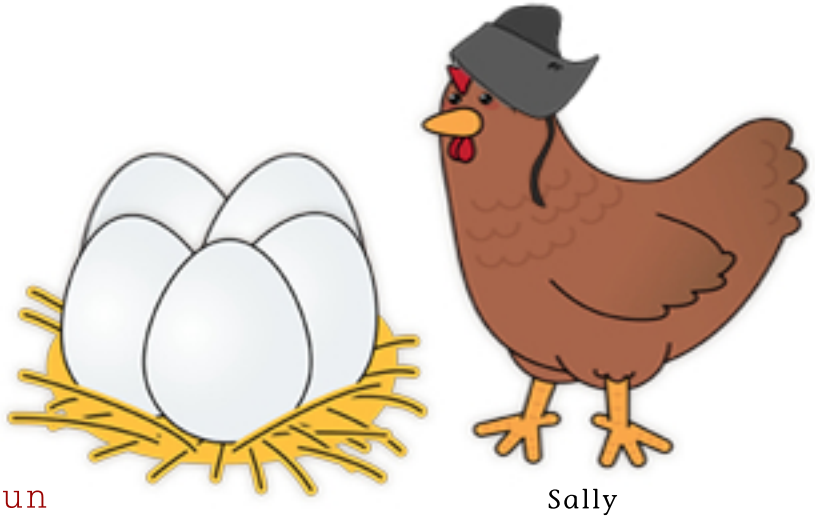

Sally the Hen lays 5 eggs every other day,because she spends half of her time hat shopping. What are the 2 possibilities of how many eggs she can lay in 1 week? Draw a picture to show how you got your answer.

Sally

mon	tues	wed	thurs	fri	sat	sun	
5		5		5		5	= 20 eggs
	5		5		5		= 15 eggs

Who lays more eggs in a week if they both start laying eggs on the same day?

7 days x 3 eggs = 21 eggs
4 days x 5 eggs = 20 eggs
21 > 20
Henrietta

Graphics from:
http://www.teacherspayteachers.com/Store/Lita-Lita

Graphics, Frames and/or Backgrounds by The Enlightened Elephant
http://www.teacherspayteachers.com/Store/The-Enlightened-Elephant

Who lays more eggs in a week if Henrietta doesn't lay eggs on day 1 and Sally does?

6 days x 3 eggs = 18
4 days x 5 eggs = 20
20 > 18
Sally

Who lays more eggs in 3 days, if they both start laying eggs on the same day?

Sally	5		5	= 10 eggs
Henrietta	3	3	3	= 9 eggs

10 > 9
Sally

The Farmer comes into the chicken coop after a few days and she sees 33 eggs were laid. How many were laid by Henrietta and how many were laid by Sally?

Days Henrietta only lays eggs: 3 eggs laid
Days Sally and Henrietta lays eggs: 8 eggs laid
Day 1: 33 - 8 = 25
Day 2: 25 - 3 = 22
Day 3: 22 - 8 = 14
Day 4: 14 - 3 = 11
Day 5: 11 - 8 = 3
Day 6: 3 - 3 = 0
6 days x 3 eggs = 18 eggs for Henrietta
6 days / 2 = 3 days Sally lays eggs
3 days x 5 eggs = 15 eggs for Sally
Henrietta: 18
Sally: 15