Count the objects in each box, and circle the correct number.

Name: _____

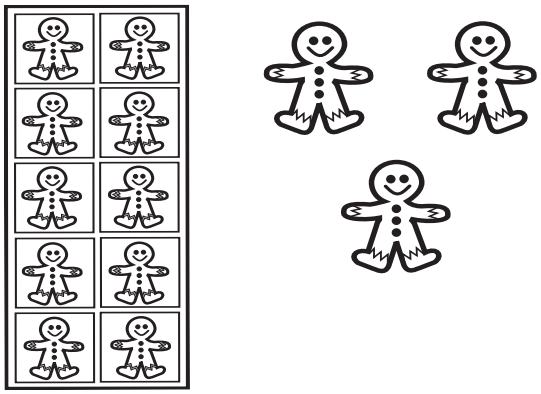

3 13 23

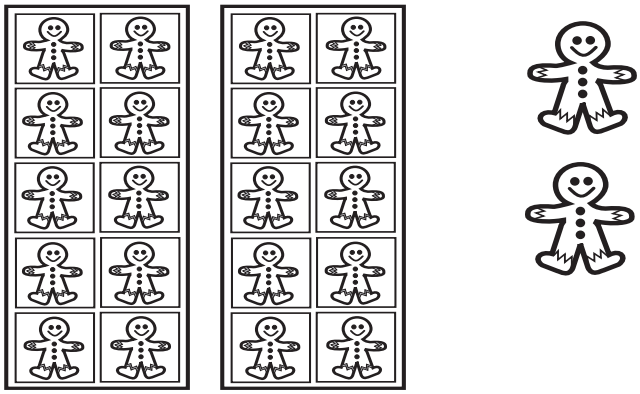

2 12 22

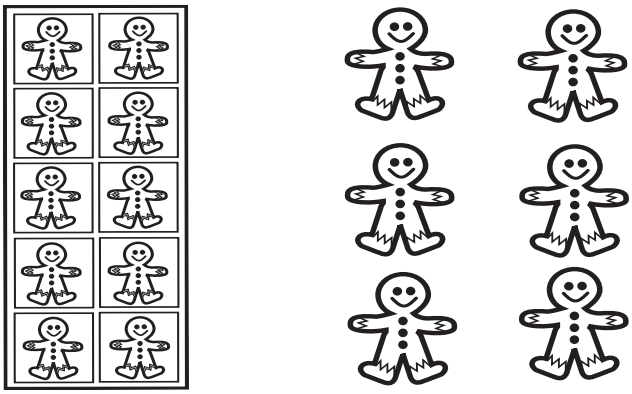

6 16 26

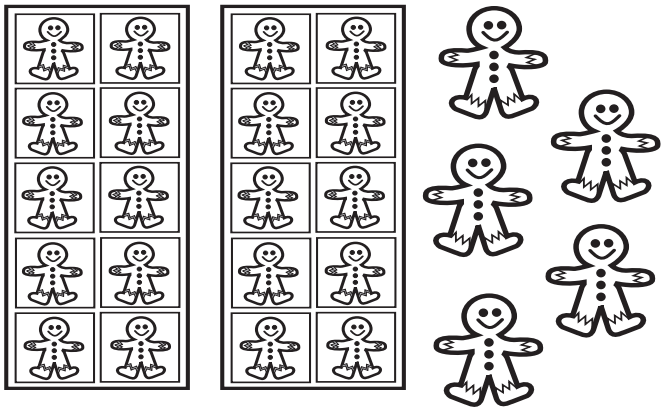

5 15 25

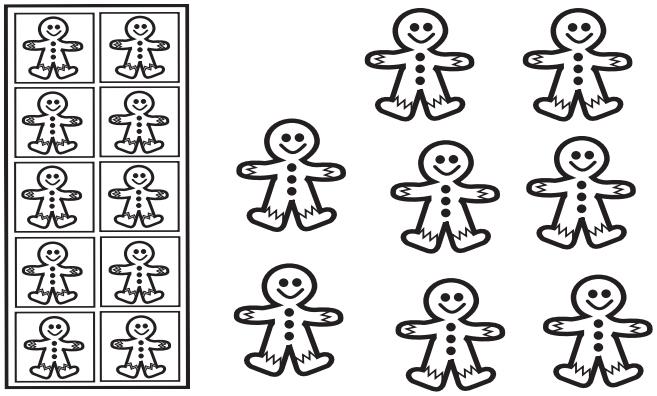

8 18 28

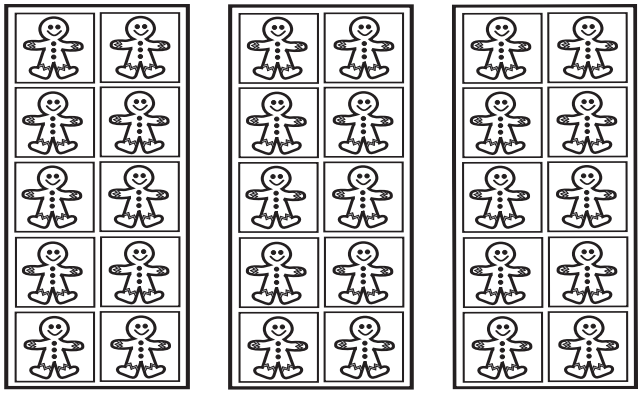

10 20 30

©2010 Heidi Butkus www.heidisongs.com