Butterfly Addition: Sums To Nine

Name: _____

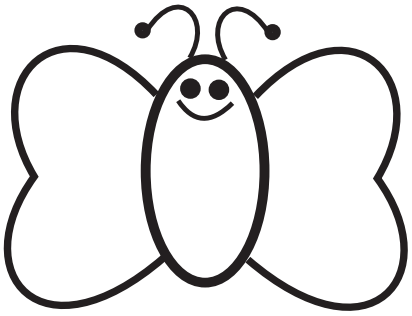

8
+ 1
_____

4
+ 5
_____
9

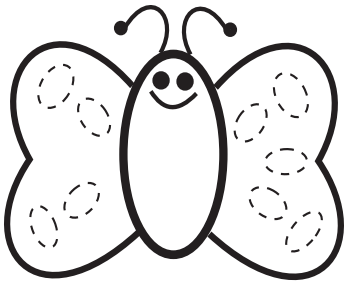

Draw 4 spots on one wing and 5 spots on the other.

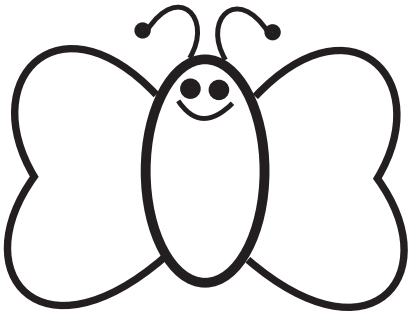

7
+ 2
_____

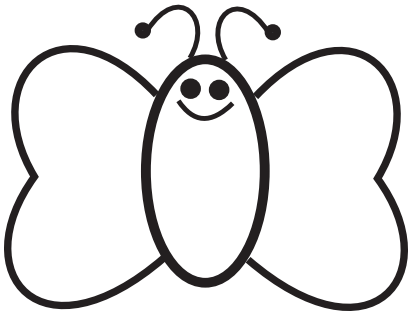

6
+ 1
_____

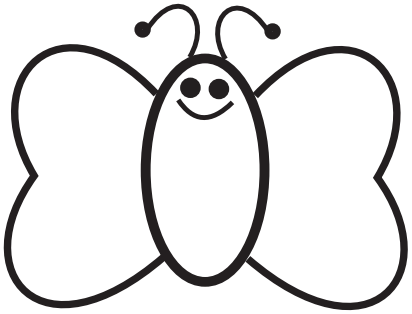

5
+ 3
_____

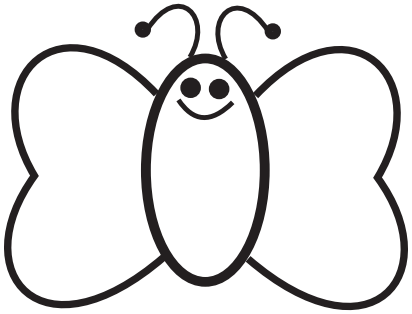

9
+ 0
_____

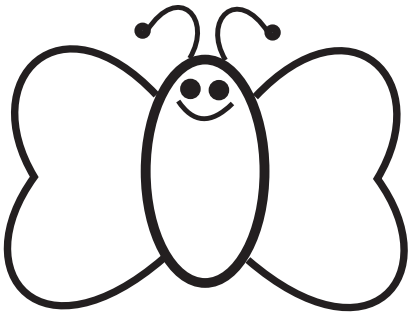

6
+ 3
_____

4
+ 4
_____

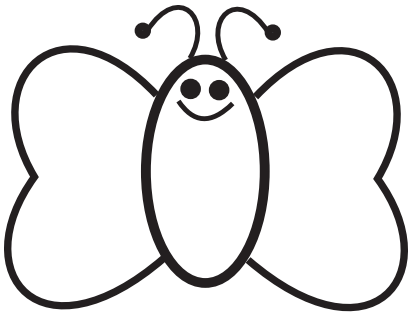

© 2011 Heidi Butkus www.heidisongs.com

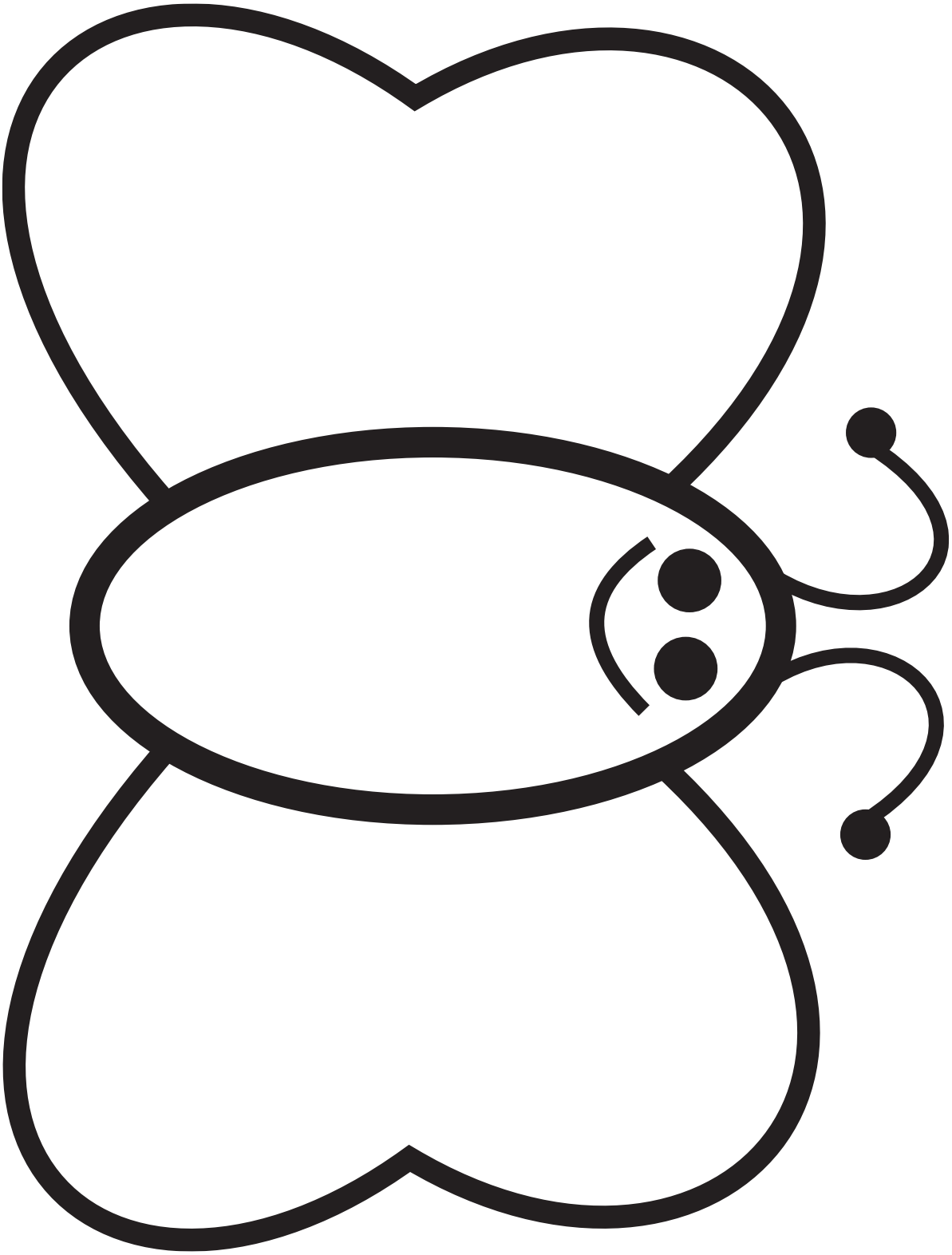

© 2011 Heidi Butkus www.heidisongs.com

Butterfly Addition: Sums To Six

Name: _____

2
+ 4
_____

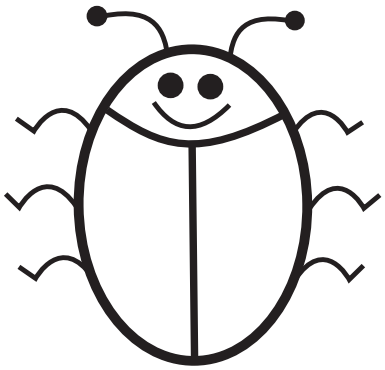

3
+ 3
_____

6

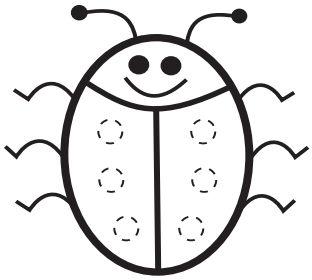

Draw 3 spots on one wing and 2 spots on the other.

5
+ 1
_____

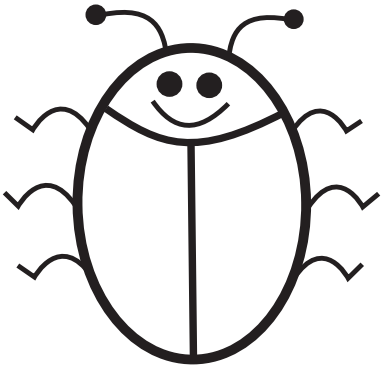

1
+ 4
_____

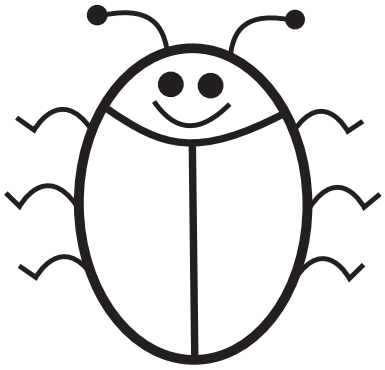

6
+ 0
_____

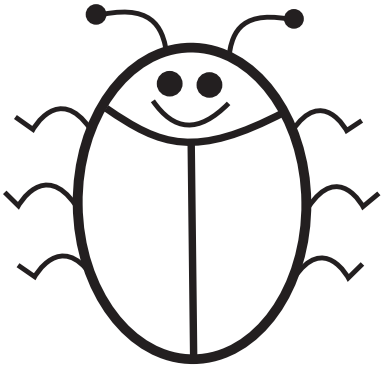

2
+ 2
_____

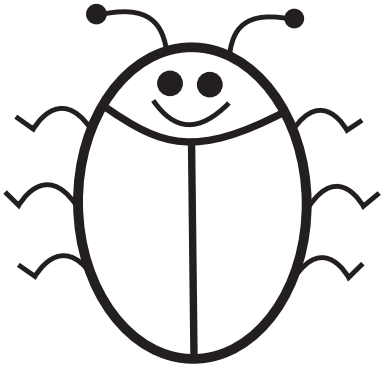

3
+ 1
_____

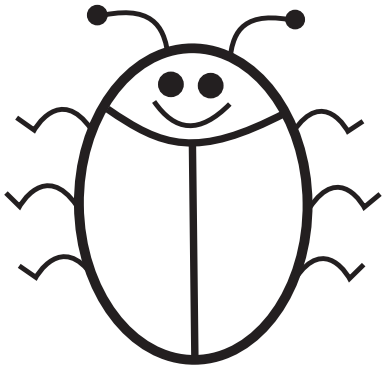

4
+ 2
_____

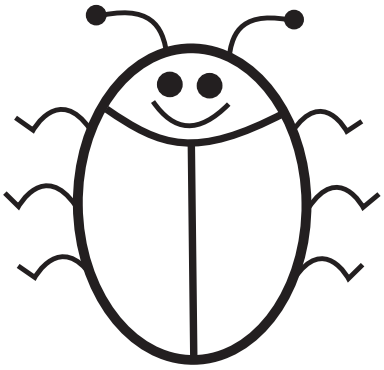

© 2011 Heidi Butkus www.heidisongs.com

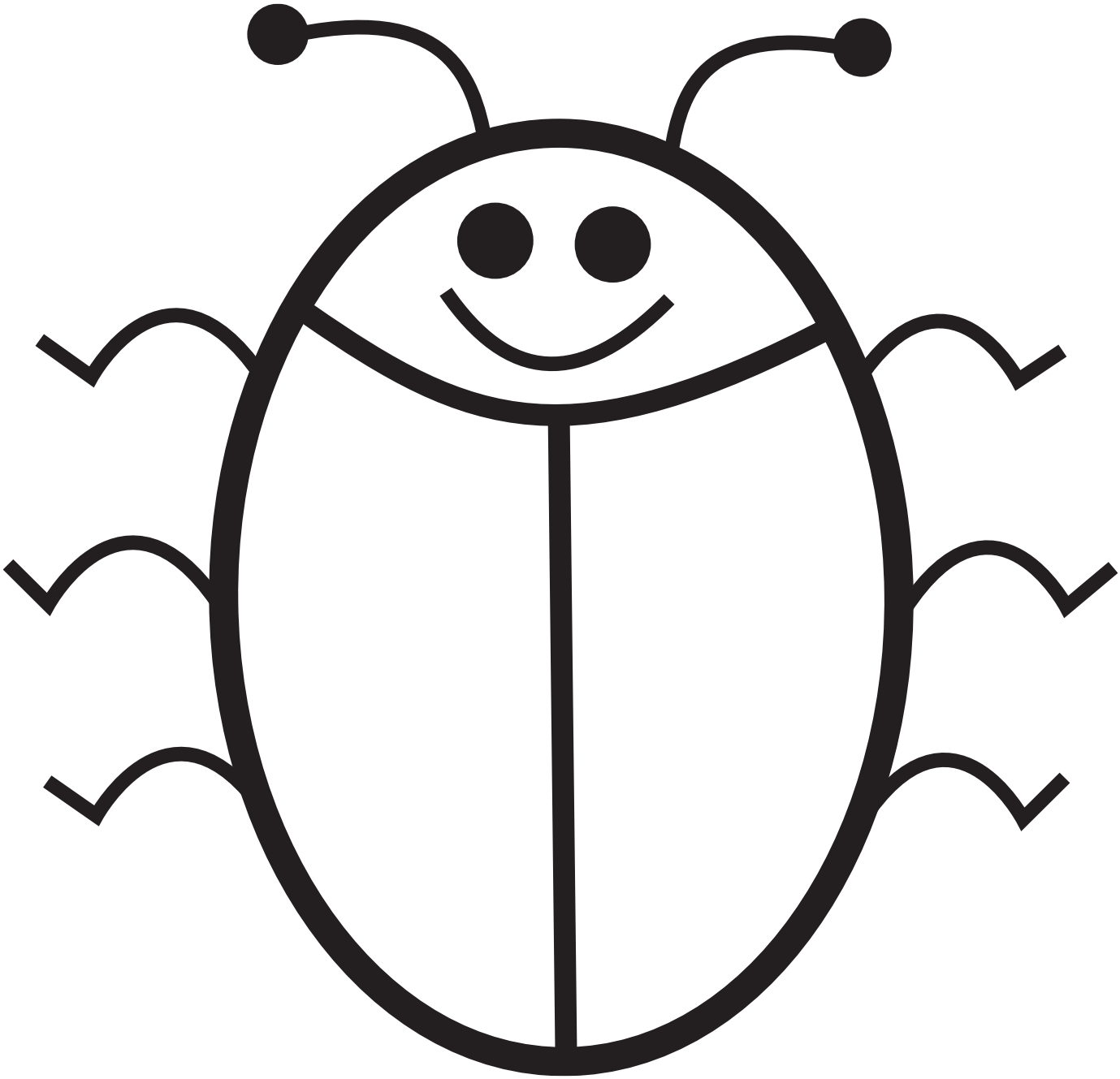

© 2011 Heidi Butkus www.heidisongs.com