GRADE 8

Mathematics

AB
SK MB
NT NU
EDITION

COMPLETE GRADE 8 MATH CURRICULUM

- questions ranging from easy to advanced
- step by step guided examples
- chapter tests included

DYNAMICMATH

LOOKING FOR MORE?

+ additional resources
+ guided video lessons

GET EXTRA SUPPORT
math-help.ca/more

DYNAMIC DC CLASSROOM

Copyright Dynamic Classroom Inc.

math-help.ca

ISBN: 978-1-988243-02-3

WHY DYNAMIC MATH?

Dynamic Math workbooks are written by teachers directly for each province. This ensures that you are getting the exact same material that is being taught in the classroom. Our teachers also produce engaging online content to further support and enhance learning.

MORE THAN JUST A BOOK!

math-help.ca

Access extra support online

Go to www.math-help.ca/more

- ✓ Increase understanding and improve your grades
- ✓ Get extra help with guided video lessons, and more
- ✓ Learn about our math program at math-help.ca/more

DYNAMIC DC CLASSROOM

Suite 207 8501 162nd Street
Surrey, BC V4N 1B2

604.592.9309

sales-inquiries@dynamic-classroom.ca

www.dynamic-classroom.ca

Contributing Authors: Alan R. Taylor, Ed.D. & Bill Kokoskin, M.A.

Copyright © 2020 Dynamic Classroom Inc. All rights reserved. Reproduction is strictly prohibited.
This resource guide is licensed to the end user for PERSONAL use only.

Photocopying for distribution is NOT permitted.

Dear Parents,

Helping kids understand and apply mathematics knowledge and skills is a collective responsibility of parents, teachers, and principals.

Students need to learn mathematics in a way that will serve them throughout their lives. Understanding mathematics can provide our students with many job and career opportunities.

This is why students need to know why mathematics works the way it does, how to use it with confidence and competence when solving problems.

Understanding mathematics enables us to:

- Solve problems, make sound decisions and perform calculations with ease
- Explain how we solved a problem and why we made a particular decision
- Understand patterns and trends so that we can make predictions
- Understand Financial Literacy to manage time and money
- Handle everyday situations that involve numbers and feel confident

Before your child can learn mathematics, he or she needs to believe in his or her ability to do so. That's where you come in!

Parents, you are your child's first role model for learning. When you engage with your child in a supportive, relaxed atmosphere, your child will enjoy exploring the world of mathematics.

Dynamic Math is committed to helping parents and students. We understand that not everyone learns the same way, and not everyone feels the same about math. This is why we are continually working to create math resources that help students of all abilities, while supporting the many learning styles and varying levels of enthusiasm towards math.

From our clear concise instructions and straightforward guided examples to our additional practice material and tests, there's something to suit everyone. Combined with our video tutorials, students will be able to get a tutor-like experience from anywhere and at a fraction of the cost of standard tutoring or after-school help programs.

Table of Contents
Grade 8 Mathematics

	Page
Chapter 1 – Number Concepts	
1.1 Rational and Irrational Numbers	2
1.2 Two and Three Term Ratios	7
1.3 Percent	11
1.4 Square Root Concept	17
1.5 Square Roots and Calculators	20
1.6 Rates	23
1.7 Scientific Notation	27
Chapter 2 – Number Operations	
2.1 Operations with Fractions	35
2.2 Operations with Decimals, Integers, and Other Radicals	52
2.3 Rate, Ratio and Proportion	70
2.4 Percent Problems	72
Chapter 3 – Patterns	
3.1 Variables and Relations	82
3.2 Graphing with Tables of Values	89
3.3 Translating Between Written and Algebraic Expressions	92
3.4 Generalizing Patterns and Problem-Solving	95
Chapter 4 – Equations	
4.1 First-Degree Equations	104
4.2 First-Degree Equations: Different Forms	108
Chapter 5 – Problem Solving	
5.1 Using Diagrams to Solve Problems	125
5.2 Finding Relationships	129
5.3 Organizing Information	133
5.4 Interpreting Results	137
Chapter 6 – Measurement	
6.1 The Pythagorean Relationship	144
6.2 Areas and Perimeters of Quadrilaterals and Circles	149
6.3 Areas of Composite Figures	155
6.4 Volume of Solid Objects	161
6.5 Surface Area and Volume of a Prism	164
6.6 Surface Area and Volume of a Cylinder	169

	Page
Chapter 7 – Tesselations	
7.1 Drawing Tessellations	177
7.2 Transformations of Tessellations	183
Chapter 8 – 3-D Objects and 2-D Shapes	
8.1 Isometric Dot Paper	201
8.2 3-Dimension Rod Designs in 2-Dimensions	205
Chapter 9 – Presentation of Data	
9.1 Questions for Investigation, Using Existing Data	219
9.2 Appropriate Methods of Collecting Data	221
9.3 Displaying Data	223
9.4 Advantages and Disadvantage of Types of Graphs	229
9.5 Misrepresentation and Misinterpretation of Data	235
Chapter 10 – Probability	
10.1 Probability of an Independent Event	245
10.2 Probability of Two Independent Events	248
Answers to Exercises and Chapter Tests	254

CHAPTER 1
NUMBER CONCEPTS

1.1 Rational and Irrational Numbers

1.2 Two and Three Term Ratios

1.3 Percent

1.4 Square Root Concept

1.5 Square Roots and Calculators

1.6 Rates

1.7 Scientific Notation

If you need additional help, there are more resources available at math-help.ca/more.

It is unlawful to photocopy or reproduce content without permission from Dynamic Classroom Inc.
This guide is licensed to the end user for PERSONAL use only. All rights reserved.

1.1 Rational and Irrational Numbers

Rational Numbers

A **rational number** is any number that can be written in the form $\frac{a}{b}$ where a and b are integers and $b \neq 0$. This includes the natural numbers (the counting numbers: 1, 2, 3, …), the whole numbers (add 0 to the counting numbers to get 0, 1, 2, 3, …), and integers (add the negatives of counting numbers to the set to get ..., -2, -1, 0, 1, 2, …). Natural, whole, and integer numbers are rational since each can be written in the form $\frac{a}{b}$ ($1 = \frac{1}{1} = \frac{2}{2}$, $-3 = \frac{-3}{1}$, $0 = \frac{0}{4}$).

<u>Examples of Rational Numbers:</u>

All fractions and mixed numbers, both positive and negative

Examples: $\frac{2}{3}$, $\frac{-3}{4}$, $\frac{5}{2}$, $-3\frac{1}{4}$ (note: $\frac{0}{7} = 0$ is rational, but $\frac{7}{0}$ is **not rational** since it is not defined when the denominator equals 0).

All integers

Examples: -11, -3, 0, 1, 5, 68

All terminating and repeating decimals, both positive and negative

Examples: 0.8, -0.32, $0.\overline{3}$, $7.\overline{12}$

Irrational Numbers

A number that cannot be written as the quotient ($\frac{a}{b}$) of two integers is called an **irrational number**.

<u>Examples of Irrational Numbers:</u>

Numbers that are roots of whole numbers that cannot be simplified to obtain a rational number

Examples: $\sqrt{2}$, $\sqrt{5}$, $\sqrt{11}$ ($\sqrt{9}$ is <u>rational</u> since it is equal to 3)

Numbers whose decimal representation does not repeat in a pattern

Examples: 0.1357421… ($0.\overline{3}$ is rational since it repeats a pattern and is equal to $\frac{1}{3}$)

Special numbers such as π

It is unlawful to photocopy or reproduce content without permission from Dynamic Classroom Inc.
This guide is licensed to the end user for PERSONAL use only. All rights reserved.

Real Numbers

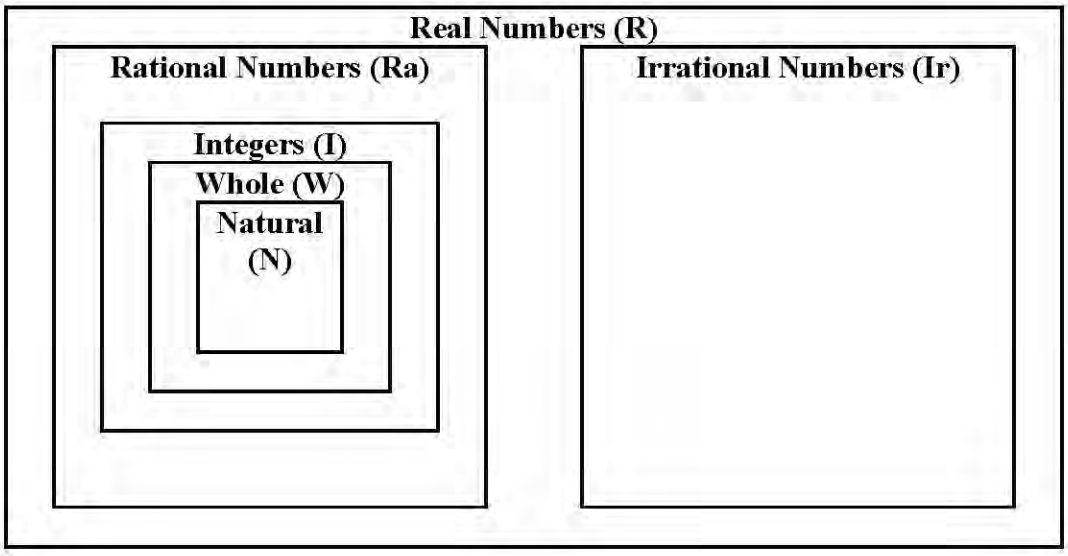

Real numbers consist of the set of all rational and all irrational numbers. The diagram below shows the relationship among the sets of numbers discussed so far.

Sets of rational numbers include the following:

Natural numbers: N = $\{1, 2, 3, 4, \ldots\}$

Whole numbers: W = $\{0, 1, 2, 3, 4, \ldots\}$

Integers: I = $\{\ldots -3, -2, -1, 0, 1, 2, 3, 4, \ldots\}$

Rational numbers: Ra = All of the above <u>plus</u> any other number that can be written in the form $\frac{a}{b}$, b $\neq 0$

Identifying Rational and Irrational Numbers

Rational numbers can be shown in several different formats.

1. Natural numbers, whole numbers, and integers

   Examples: 2, -23, 0, 5001, -673

2. Fractions, mixed numbers, or improper fractions

   Examples: $\frac{2}{7}$, $-\frac{3}{5}$, $1\frac{1}{4}$, $\frac{7}{5}$, $-2\frac{1}{10}$, $-\frac{8}{3}$

3. Decimals (terminating or repeating)

   Examples: 0.8, -0.25, $0.22\overline{3}$, $2.\overline{61}$

It is unlawful to photocopy or reproduce content without permission from Dynamic Classroom Inc.
This guide is licensed to the end user for PERSONAL use only. All rights reserved.

Examples with Solutions

1. Put a check mark (√) if the number belongs to the set of numbers

Set of Numbers

	Number	N	W	I	Ra	R
1.	3	√	√	√	√	√
2.	-10			√	√	√
3.	$\frac{11}{3}$				√	√
4.	0.9				√	√
5.	$0.\overline{7}$				√	√
6.	π					√
7.	$1\frac{5}{8}$				√	√
8.	1.25				√	√
9.	0		√	√	√	√
10.	$\sqrt{9}$	√	√	√	√	√

Note: N = Natural Numbers, W = Whole Numbers, I = Integers, Ra = Rational Numbers, R = Real Numbers

Comparing and Ordering Rational Numbers

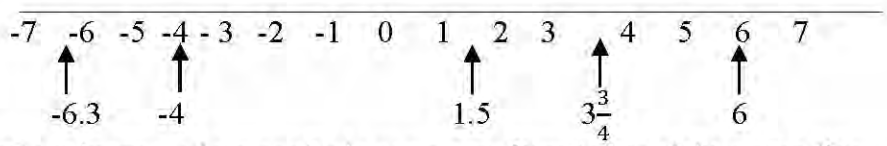

Each rational number corresponds to a point on the number line. Several examples are shown below.

Numbers **increase** in magnitude as you go from left to right on the line.

Examples: $1 < 3$, $2.1 < 4$; $-7 < -6$; and $2 > 1.8$; $-3 > -5$; $-1 > -10.5$

To compare the magnitudes of rational numbers where one is written in decimal and the other in common fraction form, write both either in decimal or else in common fraction form and then compare.

It is unlawful to photocopy or reproduce content without permission from Dynamic Classroom Inc.
This guide is licensed to the end user for PERSONAL use only. All rights reserved.

Examples with Solutions

1. Compare 0.1 with $\frac{3}{20}$.

   Convert both to fractions first. Change 0.1 to $\frac{1}{10}$. The common denominator is 20, so $\frac{1}{10} = \frac{2}{20}$.

   $\frac{2}{20} < \frac{3}{20}$ or $0.1 < \frac{3}{20}$

2. Compare 3.15 with $3\frac{1}{11}$.

   Convert both to decimals first. Change $3\frac{1}{11}$ to a decimal $\rightarrow$ $3.\overline{09}$.

   $3.15 > 3.\overline{09}$ or $3.15 > 3\frac{1}{11}$.

Exercises 1.1

Put a check mark (√) if the number belongs to the set of numbers

Set of Numbers

	Number	N	W	I	Ra	R
1.	7					
2.	-18					
3.	$\frac{7}{8}$					
4.	0.36					
5.	$0.\overline{5}$					
6.	$\sqrt{6}$					
7.	$2\frac{3}{4}$					
8.	-5.6					
9.	$\frac{0}{8}$					
10.	$\sqrt{16}$					

It is unlawful to photocopy or reproduce content without permission from Dynamic Classroom Inc.
This guide is licensed to the end user for PERSONAL use only. All rights reserved.

11. Locate the following numbers on the number line: 3.1, $2\frac{5}{8}$, $-\frac{13}{12}$, $-\sqrt{6}$, $-\sqrt{16}$

-4 -3 -2 -1 0 1 2 3 4

12. Arrange the following numbers from smallest to largest.

a. –0.57, -0.507, -5.07, -5.70

b. 3.4, $-\frac{11}{3}$, -3.4, -3.5

c. $-\frac{3}{8}$, $-\frac{2}{3}$, - 0.6, -0.4

13. Put the correct symbol (>, =, <) between each pair of numbers.

a. 0.15 ☐ $\frac{7}{40}$

b. -1.8 ☐ $-\frac{9}{5}$

c. -2.8 ☐ $-\frac{13}{5}$

Extra for Experts

14. Express each term in common fraction form (as a quotient of two integers).

a. 0.17

b. $-0.\overline{5}$

c. $-1\frac{2}{3}$

d. 3.07

15. Which rational number is greater?

a. $-0.\overline{6}$ or -0.6?

b. -0.25 or $-\frac{1}{3}$?

c. $-\frac{2}{3}$ or $-\frac{4}{5}$?

It is unlawful to photocopy or reproduce content without permission from Dynamic Classroom Inc.
This guide is licensed to the end user for PERSONAL use only. All rights reserved.

1.2 Two and Three Term Ratios

Ratios and Proportions

When you make orange juice from concentrate, the instructions usually ask you to combine 3 cans of water with 1 can of frozen concentrate. In this case, the ratio of cans of water to cans of concentrate is 3 to 1. In reverse, the ratio of cans of concentrate to cans of water is 1 to 3.

Equivalent ratios are pairs of numbers, written as ratios, that are equal to each other.

Example: The ratio of 3 to 1 is equivalent to the ratio of 6 to 2 since $\frac{3}{1} = \frac{6}{2}$. This could also be written as 3:1 = 6:2.

Equivalent ratios can be formed by multiplying or dividing the terms by the same non-zero number.

Example: $\frac{2}{5} = \frac{6}{15}$ (multiplying by 3); $\frac{2}{5} = \frac{-4}{-10}$ (multiplying by -2); $\frac{2}{5} = \frac{1}{10}$ (dividing by 2)

When one ratio is equal to another, it forms a proportion.

Examples with Solutions

1. Write a ratio equivalent to $\frac{3}{4}$.

   $\frac{3}{4} = \frac{top}{bottom}$, multiply the top and the bottom by the same non-zero number.

   $\frac{3}{4} = \frac{6}{8} = \frac{9}{12} = \frac{12}{16} = \frac{15}{20} \ldots$

2. Write a ratio equivalent to $\frac{36}{20}$ in lowest terms.

   Divide the top and the bottom by the greatest common factor (GCF), which is 4.

   $\frac{36}{20} = \frac{9}{5}$, in lowest terms.

Finding Missing Terms in Proportions

A **proportion** consists of one ratio that is set equal to another.

Example: $\frac{3}{4}$, $\frac{15}{20}$, and 18:24 are all equivalent ratios.

When one ratio is set equal to an equivalent ratio, it forms a proportion.

Examples: $\frac{3}{4} = \frac{15}{20}$, $\frac{5}{x} = \frac{30}{12}$

It is unlawful to photocopy or reproduce content without permission from Dynamic Classroom Inc.
This guide is licensed to the end user for PERSONAL use only. All rights reserved.

Note that $\frac{3}{4} = \frac{15}{20} \rightarrow 3 \times 20 = 4 \times 15$ (the numerator of the first ratio times the denominator of the second ratio is equal to the denominator of the first ratio times the numerator of the second ratio.

Example: $\frac{2}{5} = \frac{x}{15} \rightarrow 2(15) = 5x$. Solving, $x = 6$.

If more than one term is missing in a proportion consisting of three ratios, break the question into two simpler ones. Sometimes these are shown as numerator ratios equal to denominator ratios as shown below.

Example: $3 : 6 : y = x : 14 : 28$

$$\frac{3}{x} = \frac{6}{14} = \frac{y}{28} \rightarrow \frac{3}{x} = \frac{6}{14} \text{ and } \frac{6}{14} = \frac{y}{28}$$

$$\rightarrow 6x = 3(14) \text{ and } 14y = 6(28)$$

$$\rightarrow x = 7 \quad \text{and} \quad y = 12$$

Examples with Solutions

1. Find the missing term in the proportion $\frac{x}{4} = \frac{15}{12}$.

   $12x = 4(15)$

   $x = \frac{4(15)}{12} = 5$

2. Find the missing term in the proportion $\frac{8}{x} = \frac{5}{6}$.

   $6(8) = 5x$

   $x = \frac{6(8)}{5} = \frac{48}{5} = 9.6$

3. Solve for x and y in the proportion $\frac{3}{x} = \frac{9}{12} = \frac{y}{60}$.

   $9x = 3(12)$ and $12y = 9(60)$

   $x = 4$ and $y = 45$

It is unlawful to photocopy or reproduce content without permission from Dynamic Classroom Inc.
This guide is licensed to the end user for PERSONAL use only. All rights reserved.

Exercises 1.2

1. Write an equivalent ratio in lowest terms.

   a. $8 : 24$

   b. $\frac{14}{35}$

   c. 24 to 9

   d. $100 : 50 : 25$

   e. $\frac{0.5}{0.4}$

2. Solve for the missing term in each proportion.

   a. $4 : 5 = x : 25$

   b. $\frac{20}{16} = \frac{5}{x}$

   c. $\frac{x}{5} = \frac{7}{1}$

   d. $x : 2 = 2 : 1$

   e. $\frac{x}{2.5} = \frac{4}{10}$

3. Determine the missing term.

   a. $\frac{48}{72} = \frac{x}{9}$

   b. $x : 7 = 192 : 84$

   c. $1.2 : 2.0 = x : 3.0$

   d. $\frac{0.9}{0.6} = \frac{x}{2}$

It is unlawful to photocopy or reproduce content without permission from Dynamic Classroom Inc.
This guide is licensed to the end user for PERSONAL use only. All rights reserved.

e. $\frac{6}{11} = \frac{20}{x}$

4. Find the unknown values in each proportion.

a. $\frac{3}{x} = \frac{9}{15} = \frac{y}{45}$

b. $\frac{x}{4} = \frac{5}{y} = \frac{20}{16}$

c. $9 : 8 : 2 = x : 40 : y$

d. $15 : 10 : 25 = 45 : x : y$

e. $x : y : 49 = 4 : 5 : 7$

Extra for Experts

5. Find the unknown values in each proportion.

a. $x : 3 : 5 = 6 : y : 15$

b. $x : 6 : 8 = 36 : y : 24$

c. $3x : 5 = 6 : 10$

d. $7 : 4 : 3 = x : 18 : y$

e. $9 : 7 : x = 15 : y : 2$

It is unlawful to photocopy or reproduce content without permission from Dynamic Classroom Inc.
This guide is licensed to the end user for PERSONAL use only. All rights reserved.

ANSWERS TO EXERCISES AND CHAPTER TESTS

It is unlawful to photocopy or reproduce content without permission from Dynamic Classroom Inc.
This guide is licensed to the end user for PERSONAL use only. All rights reserved.

CHAPTER 1

Exercises 1.1 (page 5)

		Set of Numbers				
	No.	**N**	**W**	**I**	**Ra**	**R**
1.	7	√	√	√	√	√
2.	-18			√	√	√
3.	$\frac{7}{8}$				√	√
4.	0.36				√	√
5.	$0.\overline{5}$				√	√
6.	$\sqrt{6}$					√
7.	$2\frac{3}{4}$				√	√
8.	-5.6				√	√
9.	$\frac{0}{8}$		√	√	√	√
10.	$\sqrt{16}$	√	√	√	√	√

11.

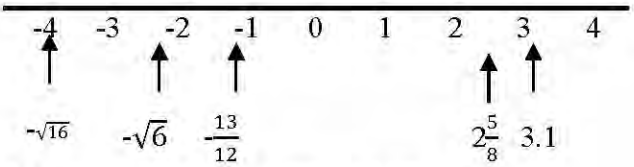

12. a) -5.70, -5.07, -0.57, -0.507
b) $-\frac{11}{3}$, -3.5, -3.4, 3.4 **c)** $-\frac{2}{3}$, -0.6, -0.4, $-\frac{3}{8}$
13. a) < **b)** = **c)** < **14. a)** $\frac{17}{100}$ **b)** $-\frac{5}{9}$ **c)** $-\frac{5}{3}$
d) $3\frac{7}{100} = \frac{307}{100}$ **15. a)** -0.6 It is to the right of $-0.\overline{6}$ on the number line. b) -0.25
c) $-\frac{2}{3}$ (change to $-\frac{10}{15}$ and $-\frac{12}{15}$)

Exercises 1.2 (page 9)
1. a) 1 : 3 **b)** $\frac{2}{5}$ **c)** 8 to 3 **d)** 4 : 2 : 1 **e)** $\frac{5}{4}$
2. a) $x = 20$ **b)** $x = 4$ **c)** $x = 35$ **d)** $x = 4$
e) $x = 1$ **3. a)** $x = 6$ **b)** $x = 16$ **c)** $x = 1.8$
d) $x = 3$ **e)** $x = 36$ **4. a)** $x = 5, y = 27$
b) $x = 5, y = 4$ **c)** $x = 45, y = 10$
d) $x = 30, y = 75$ **e)** $x = 28, y = 35$
5. a) $x = 2, y = 9$ **b)** $x = 12, y = 18$ **c)** $x = 1$
d) $x = 31.5, y = 13.5$ **e)** $x = 1.2, y = 11$

Exercises 1.3 (page 14)
1. a)

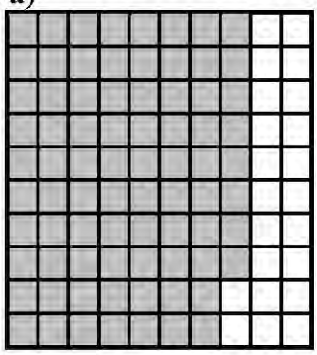

b)

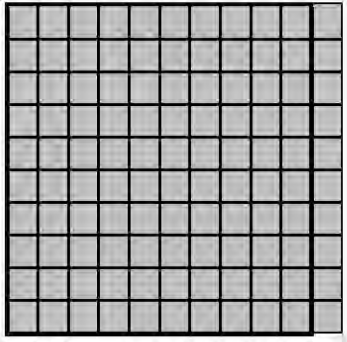

c)

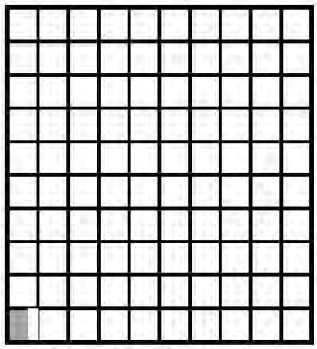

2. a) 4% **b)** 118%
3.

	Ratio	Fraction	Decimal	Percent
a)	3 : 8	$\frac{3}{8}$	0.375	37.5%
b)	6 : 5	$\frac{6}{5}$	1.2	120%
c)	39 : 100	$\frac{39}{100}$	0.39	39%
d)	7 : 100	$\frac{7}{100}$	0.07	7%
e)	11 : 3	$\frac{11}{3}$	$3.\overline{6}$	$366.\overline{6}\%$
f)	17 : 6	$2\frac{5}{6}$	$2.8\overline{3}$	$283.\overline{3}\%$
g)	51 : 10	$5\frac{1}{10}$	5.1	510%

It is unlawful to photocopy or reproduce content without permission from Dynamic Classroom Inc.
This guide is licensed to the end user for PERSONAL use only. All rights reserved.

Dynamic Math Resources

Dynamic Classroom has created resources that align with the provincial curriculum for Grades 3 to 12. The following resources are available in Alberta, Saskatchewan, Manitoba and Atlantic Canada.

Math Workbooks

ELEMENTARY
Grade 3 Mathematics
Grade 4 Mathematics
Grade 5 Mathematics
Grade 6 Mathematics
Grade 7 Mathematics

HIGH SCHOOL
Grade 8 Mathematics
Grade 9 Mathematics
Grade 10 Foundations and Pre-Calculus
Grade 11 Pre-Calculus
Grade 12 Pre-Calculus

Orders can be placed online at www.dynamicmath.ca.

Video Subscriptions

Access to all videos for Grades 4-10	Monthly - $9.95 per month
	6 Months - $49.95
	12 Months - $79.95

Orders for videos can be placed online at www.dynamicmath.ca.

If you would like to order Dynamic Math resources for your school, please email us at:
info@dynamic-classroom.ca

DYNAMIC DC CLASSROOM

Resources from Dynamic Classroom

AB, SK, MB and Atlantic Canada

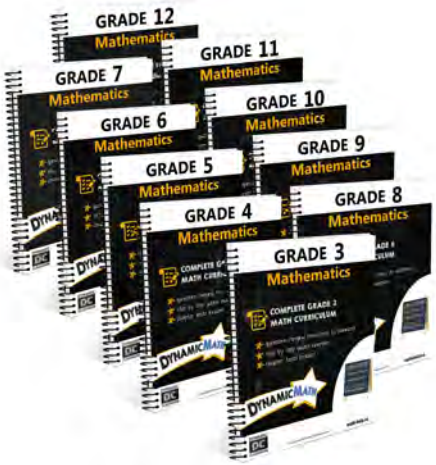

Order Books - https://www.math-help.ca/dynamic-math-store

Enhance learning and results!

VIDEO

Dynamic Math Videos

Get Started with a free trial
https://www.math-help.ca/math-videos

Coming Soon!

Grade 3

Ontario

Grade 9
Ontario

French Editions Gr 4 - 8

BC

AB/SK/MB

Atlantic Canada

K to Grade 2

BC

AB/SK/MB

Atlantic Canada

Sign up for your free account! https://www.math-help.ca/free

www.ClassroomReady.com - Reading Comprehension

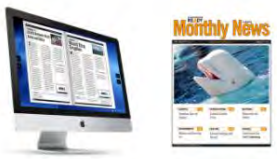

Monthly News

Available in both English and French for Grades 3-5, Grades 5-7, and Grades 8-10.

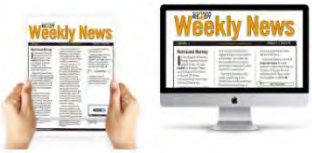

Weekly News

Available in English for Grades 5-7 and Grades 8-10.

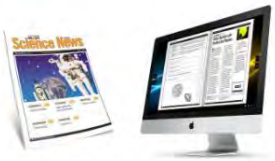

Science News

Available in English for Grades 3-5, Grades 5-7, and Grades 8-10.

MORE THAN JUST A BOOK!

Guided video lessons that align directly with the curriculum. Learn more and gain access at: **math-help.ca/videos**

Extra content available online. Visit our website for all the resources and updates: **math-help.ca/more**

Students learn more and get better grades with the full Dynamic Math program. Get started today!

LEARN MORE » math-help.ca/more

"My son would never have passed grade 10 without Dynamic Math. Thank you!

My daughter loves your math books because she can work through them on her own. We'll definitely be buying the next grade in the fall.

I was so happy to finally find a math workbook that was exactly what my son was doing in class."

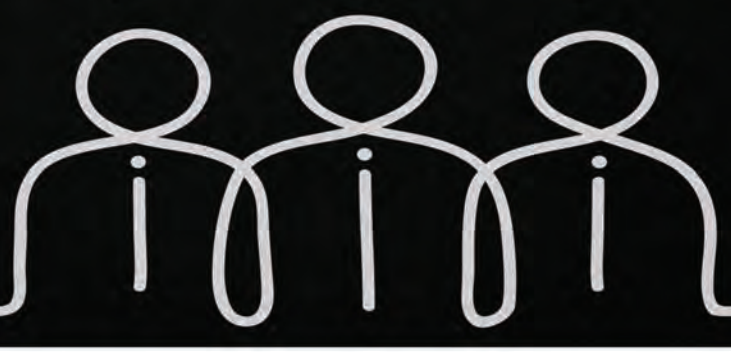

DYNAMIC DC CLASSROOM

Grade 8 Mathematics

$34.95 CAD

ISBN 978-1-988243-02-3

9 781988 243023