GRADE 10

Mathematics

PRE-CALCULUS

AB
SK MB
NT NU
EDITION

COMPLETE GRADE 10 MATH CURRICULUM

- questions ranging from easy to advanced
- step by step guided examples
- chapter tests included

DYNAMICMATH

LOOKING FOR MORE?

+ additional resources
+ guided video lessons

GET EXTRA SUPPORT
math-help.ca/more

DYNAMIC DC CLASSROOM

Copyright Dynamic Classroom Inc.

math-help.ca

ISBN: 978-1-988243-04-7

WHY DYNAMIC MATH?

Dynamic Math workbooks are written by teachers directly for each province. This ensures that you are getting the exact same material that is being taught in the classroom. Our teachers also produce engaging online content to further support and enhance learning.

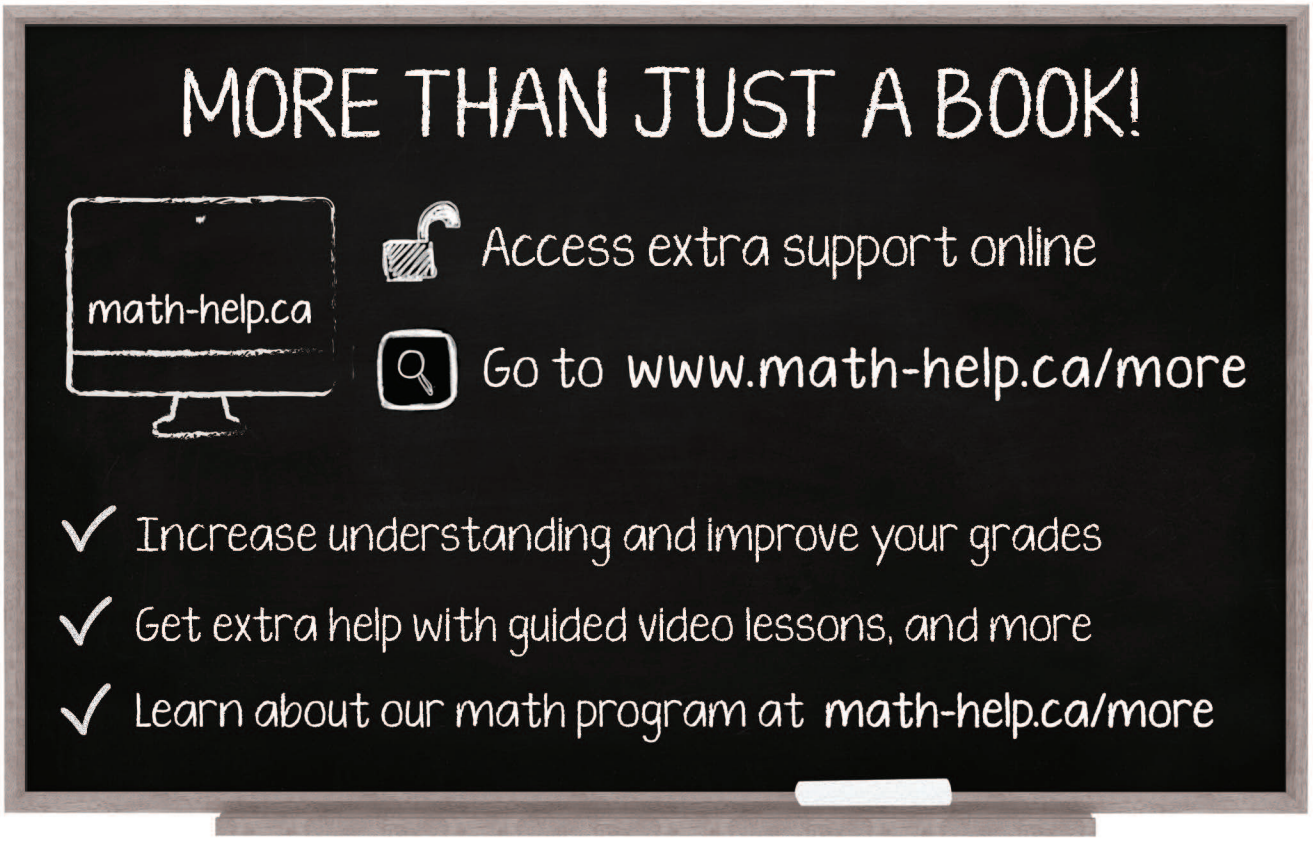

DYNAMIC CLASSROOM

Suite 207 8501 162nd Street
Surrey, BC V4N 1B2

604.592.9309

sales-inquiries@dynamic-classroom.ca

www.dynamic-classroom.ca

Contributing Authors: Alan R. Taylor, Ed.D. & Bill Kokoskin, M.A.

Copyright © 2020 Dynamic Classroom Inc. All rights reserved. Reproduction is strictly prohibited.
This resource guide is licensed to the end user for PERSONAL use only.

Photocopying for distribution is NOT permitted.

Dear Parents,

Helping kids understand and apply mathematics knowledge and skills is a collective responsibility of parents, teachers, and principals.

Students need to learn mathematics in a way that will serve them throughout their lives. Understanding mathematics can provide our students with many job and career opportunities.

This is why students need to know why mathematics works the way it does, how to use it with confidence and competence when solving problems.

Understanding mathematics enables us to:

- Solve problems, make sound decisions and perform calculations with ease
- Explain how we solved a problem and why we made a particular decision
- Understand patterns and trends so that we can make predictions
- Understand Financial Literacy to manage time and money
- Handle everyday situations that involve numbers and feel confident

Before your child can learn mathematics, he or she needs to believe in his or her ability to do so. That's where you come in!

Parents, you are your child's first role model for learning. When you engage with your child in a supportive, relaxed atmosphere, your child will enjoy exploring the world of mathematics.

Dynamic Math is committed to helping parents and students. We understand that not everyone learns the same way, and not everyone feels the same about math. This is why we are continually working to create math resources that help students of all abilities, while supporting the many learning styles and varying levels of enthusiasm towards math.

From our clear concise instructions and straightforward guided examples to our additional practice material and tests, there's something to suit everyone. Combined with our video tutorials, students will be able to get a tutor-like experience from anywhere and at a fraction of the cost of standard tutoring or after-school help programs.

Grade 10 Mathematics
Table of Contents

	Page
Chapter 1 – Linear Measure & Proportional Reasoning	
1.1 The SI and Imperial Systems of Measure	2
1.2 Units of Length in SI and Imperial Systems	4
1.3 Converting Units of Length Within Each System	8
1.4 Units of Measure – Estimating Length With Referents	13
1.5 Solving Problems Involving Linear Measure	17
1.6 Ratio and Proportional Reasoning	22
1.7 Converting Systems of Measure Using Unit Analysis	25
1.8 Converting Systems of Measure Using Proportional Reasoning	27
Chapter 2 – Surface Area and Volume	
2.1 Review of Area and Perimeter of Quadrilaterals and Circles	35
2.2 Surface Area and Volume of a Prism	40
2.3 Surface Area and Volume of a Pyramid	46
2.4 Surface Area and Volume of a Cylinder	52
2.5 Surface Area and Volume of a Cone	55
2.6 Surface Area and Volume of a Sphere	58
Chapter 3 – Trigonometric Ratios	
3.1 The Pythagorean Relationship (Review)	66
3.2 The Trigonometric Ratios	71
3.3 Finding Sides and Angles of Triangles	75
3.4 Solving Problems Using Trigonometry	78
3.5 Solving More Problems Using Trigonometry	81
Chapter 4 – Factors, Irrationals, and Powers of Numbers	
4.1 Multiples and Factors	891
4.2 Least Common Multiple and Greatest Common Factor	95
4.3 The Real Number System	100
4.4 The Root of a Number	106
4.5 Simplifying Radicals	117
4.6 Review of Laws of Exponents	122
4.7 Laws of Exponents for Rationals	127
4.8 Applications of Rational Exponents	132

	Page
Chapter 5 – Multiplying and Factoring Polynomials	
5.1 Constant Terms, Coefficients, and Variables in Polynomial Expressions	141
5.2 Addition and Subtraction of Polynomials	145
5.3 Multiplying Polynomials by Monomials	147
5.4 Dividing Polynomials by Monomials	150
5.5 Multiplying Polynomials	153
5.6 Common Factors	158
5.7 Factoring Trinomials of the Form $x^2 + bx + c$	160
5.8 Factoring Trinomials of the Form $ax^2 + bx + c$	164
5.9 Factoring the Difference of Squares	167
5.10 Solving Quadratic Equations by Factoring	169
Chapter 6 – Relations and Functions	
6.1 Graphs	178
6.2 Relations	182
6.3 Representing Data Using Function Models	193
6.4 Defining a Function	197
6.5 Domain and Range of a Function	202
6.6 Determining Rules or Relationships in Data	208
6.7 Function Notation and Relations	216
Chapter 7 – Linear Relations	
7.1 Characteristics of a Linear Relation	230
7.2 Slope of a Line	235
7.3 Slopes of Parallel Lines	239
7.4 Slopes of Perpendicular Lines	242
7.5 Graphing Using Tables of Values	245
7.6 Standard Form and Slope-Intercept Form	251
7.7 Using the Slope-Intercept Form and Slope-Point Form	259
Chapter 8 – Systems of Linear Equations in 2 Variables	
8.1 Solving a System by Graphing	274
8.2 Solving a System by Substitution	281
8.3 Solving a System by Elimination	283
8.4 Word Problems Involving 2 Equations in 2 Unknowns	286
8.5 Problems Involving Systems of Equations	289
Answers to Exercises and Chapter Tests	296

STUDENT REFERENCE SHEET
Selected Mathematical Formulae and Tables of Conversions

Conversions

Common Imperial
- 1 foot = 12 inches
- 1 yard = 36 inches
- 1 yard = 3 feet
- 1 mile = 5280 feet
- 1 mile = 1760 yards
- 1 pound = 16 ounces
- 1 ton = 2000 pounds

Imperial/Metric
- 1 inch ≈ 2.54 cm
- 1 foot ≈ 0.3048 m
- 1 yard ≈ 0.9144 m
- 1 mile ≈ 1.609 km
- 1 pound ≈ 0.454 kg
- 1 ounce ≈ 28.35 g

Metric
- 1 cm = 10 mm
- 1 m = 100 cm
- 1 km = 1000 m
- 1 t = 1000 kg
- 1 kg = 1000 g

Area and Circumference
- Area of a Triangle: $A = \frac{1}{2}bh$
- Area of a Circle: $A = \pi r^2$
- Circumference of a Circle: $C = 2\pi r$

Straight Lines and Slope
- $y = mx + b$
- $Ax + By + C = 0$
- $y - y_1 = m(x - x_1)$
- Slope: $m = \frac{rise}{run} = \frac{\Delta y}{\Delta x} = \frac{y_2 - y_1}{x_2 - x_1}$

Right Triangles and Trig Ratios

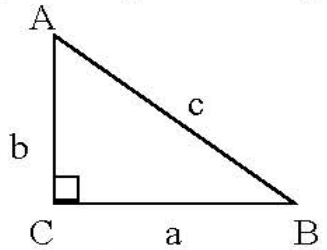

$c^2 = a^2 + b^2$

$$\text{Sin B} = \frac{\text{opposite}}{\text{hypotenuse}} = \frac{b}{c}$$

$$\text{Cosine B} = \frac{\text{adjacent}}{\text{hypotenuse}} = \frac{a}{c}$$

$$\text{Tangent B} = \frac{\text{opposite}}{\text{adjacent}} = \frac{b}{a}$$

Rectangular Solid

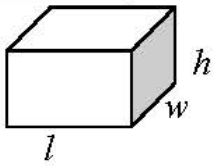

Surface Area = = $2lw + 2lh + 2wh$
Volume = lwh

Sphere

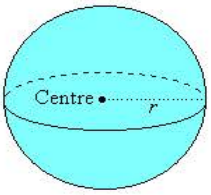

Surface Area = $4\pi r^2$
Volume = $\frac{4}{3}\pi r^3$

Cylinder

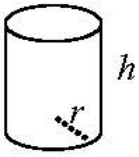

Surface Area = $2\pi rh + 2\pi r^2$
Volume = $\pi r^2 h$

Cone

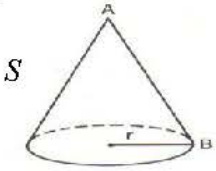

Surface Area = $\pi rS + \pi r^2$
Volume = $\frac{1}{3}\pi r^2 h$

Pyramid

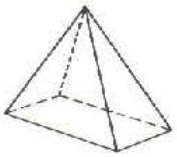

Surface Area = Area of Δ's + base
Volume = $\frac{1}{3}$(area of base)h

CHAPTER 1
LINEAR MEASUREMENT AND PROPORTIONAL REASONING

1.1 The SI and Imperial Systems of Measure

1.2 Units of Length in SI and Imperial Systems

1.3 Converting Units of Length Within Each System

1.4 Units of Measure – Estimating Length With Referents

1.5 Solving Problems Involving Linear Measure

1.6 Ratio and Proportional Reasoning

1.7 Converting Systems of Measure Using Unit Analysis

1.8 Converting Systems of Measure Using Proportional Reasoning

It is unlawful to photocopy or reproduce content without permission from Dynamic Classroom Inc.
This guide is licensed to the end user for PERSONAL use only. All rights reserved.

1.1 The SI and Imperial Systems of Measure

There are two main systems of measure used in North America. One is the **Imperial system** (sometimes called the British Engineering System) and the other is the **metric system**. In this chapter, we will work with units of length in both systems and use proportional reasoning to convert from one to the other.

More than one version of the metric system is used throughout the world. We will work with the most common version, called the International System of units, usually referred to as the **SI Metric system.** It is the modern form of the metric system, developed in 1960, and devised around the convenience of the number ten. It is the world's most widely used system of measurement, both in everyday commerce and in science.

Until recently, the imperial system of measure was used most often in Canada, Britain, and the United States, while much of the rest of the world used the metric system. In recent years, Canada has been converting from imperial to metric. For example, we see distance referred to as miles in some cases and in kilometres in others. As a result, we need to be familiar with both systems.

The **Imperial system** of measure involves common units of length, such as the inch, foot, yard, and mile. Liquid measures of volume in this system include the teaspoon, tablespoon, cup, quart, and gallon. Mass (weight) includes the ounce, pound, and ton. In the **SI Metric system,** the most common units of length include the metre, centimetre, and kilometre. Common liquid measures of volume are the litre, millilitre, and kilolitre. Units of mass include the gram, milligram, kilogram, and tonne.

A summary of the most common units is shown in the table below. In the rest of this chapter we will be working with units of length in both systems.

Common Measures in Imperial	Common Measures in SI Metric
Length ▪ inch, foot, yard, and mile	Length ▪ centimetre (cm), metre (m), and kilometre (km)
Liquid Volume ▪ teaspoon, tablespoon, cup, quart, and gallon	Liquid Volume ▪ millilitre (ml), litre (l), and kilolitre (kl)
Mass ▪ ounce, pound, and ton	Mass ▪ milligram (mg), gram (g), and kilogram (kg)

It is unlawful to photocopy or reproduce content without permission from Dynamic Classroom Inc.
This guide is licensed to the end user for PERSONAL use only. All rights reserved.

Linear Measures of Common Objects

Before converting from one unit of length to another, let's take a look at how some of these units compare to common everyday objects.

Common Object (The following objects are not shown to scale.)	Length in Imperial Measure	Length in SI Metric Measure
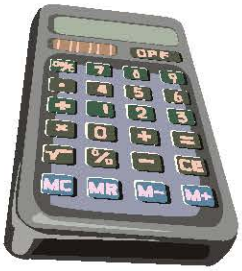 Typical Hand-Held Calculator	Width About 3 inches Length About 5.5 inches	Width About 7.5 cm Length About 14 cm
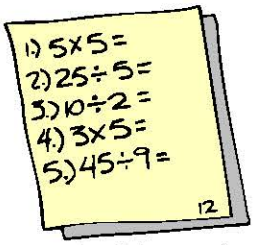 A page in this text book	Width About 8.5 inches Length About 11 inches	Width About 21.5 cm Length About 28 cm
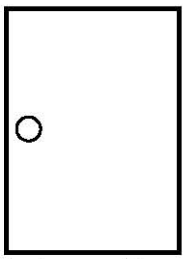 Bedroom Door	Width About 2.5 feet Height About 6.5 feet	Width About 75 cm Height About 200 cm (or 2 m)
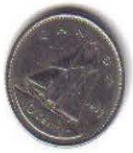 Dime	Diameter About 0.6 inches	Diameter About 1.5 cm

It is unlawful to photocopy or reproduce content without permission from Dynamic Classroom Inc.
This guide is licensed to the end user for PERSONAL use only. All rights reserved.

1.2 Units of Length in SI and Imperial Systems

Linear Measure (or Length)

Length is a measure involving only one dimension. Linear measure is the measurement of distances between two points or along a curved line. (How long a figure is or the distance around an object.)

Examples:

How many hand widths is the height of a horse?
How many footsteps long is a living room?
How many inches long is it around your waist?
How many metres of fencing are needed to enclose your back yard?

Units of Linear Measure in the SI Metric System

The basic unit of length in SI is the **metre (m)**. You can think of the following measures of length in terms of one metre

- about half the height of a door
- the width of a twin bed
- the perimeter of this page

Commonly used metric units of length are the **metre** (m), **centimetre** (cm), **millimetre** (mm), and **kilometre** (km). Following are some examples comparing these lengths.

- A metre is about the width of a front door.
- The width of this page is about 20 cm.
- A millimetre is about the thickness of a dime.
- A kilometre is about length of the perimeter of the school yard.

Te **centimetre (cm**) is one hundredth of a metre. The following objects can be thought of in terms of length in centimetres.

- The length of your thumb nail is a little more than 1 cm.
- The length of a pen is about 15 cm.
- The length of a small paper clip is about 3 cm.
- The width of a penny is about 2 cm.

The **kilometre (km)** is equal to 1000 metres. The following distances can be thought of in terms of a kilometre.

- the length of 9 or 10 football fields
- length of a brisk 10-minute walk

It is unlawful to photocopy or reproduce content without permission from Dynamic Classroom Inc.
This guide is licensed to the end user for PERSONAL use only. All rights reserved.

Units of Linear Measure in the Imperial System

The most common units of linear measure in the Imperial system are the inch, foot, yard, and mile.

You can think of these measures in the following ways:

- Your thumb is about 2 inches long.
- A pen is about 6 inches long.
- A tall man is about 6 feet tall.
- The length of this page is a little less than 1 foot.
- The width of the front door of the school is about 1 yard.
- The distance (length) around the school yard is about 1 mile.

Use of measuring devices

The most common instruments used to measure length are the ruler, yard (or metre) stick, and the tape measure. Notice that most rulers show length in both measurement systems (SI Metric and Imperial)

In cases where we want the distance around a circular object, we could use either a flexible tape measure or a piece of string. If a piece of string were used, it would be wrapped around the object and then straightened out and measured with a ruler.

Exercises 1.2

1. Use a ruler to measure the length of each of the following objects to (i) the nearest centimetre and (ii) the nearest inch.

   a.

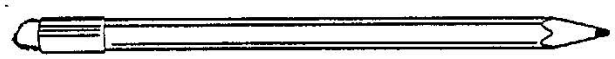

(i). _____ cm (ii). _____ inches

   b.

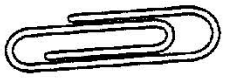

(i). _____ cm (ii). _____ inches

It is unlawful to photocopy or reproduce content without permission from Dynamic Classroom Inc.
This guide is licensed to the end user for PERSONAL use only. All rights reserved.

c.

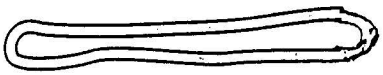

(i). _____ cm (ii). _____ inches

2. Use a ruler to measure the dimensions of the following figures.

a.

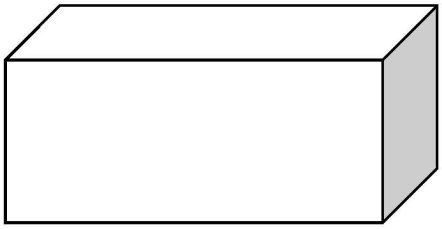

(i). To the nearest centimetre

Length = _____ cm

Width = _____ cm

Height = _____ cm

(ii). To the nearest half inch

Length = _____ inches

Width =_____ inches

Height = _____ inches

b.

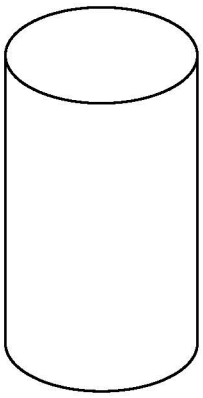

(i). To the nearest centimetre

Height = _____ cm

Diameter = _____ cm

(ii). To the nearest half inch

Height = _____ inches

Diameter = _____ inches

It is unlawful to photocopy or reproduce content without permission from Dynamic Classroom Inc.
This guide is licensed to the end user for PERSONAL use only. All rights reserved.

3. Draw a three-dimensional outline of a shoebox with the following dimensions: length 6 cm, width 4 cm, and height 3 cm.

4. Draw a three-dimensional outline of a soup can with the following dimensions: height = 4 cm and diameter = 2 cm.

It is unlawful to photocopy or reproduce content without permission from Dynamic Classroom Inc.
This guide is licensed to the end user for PERSONAL use only. All rights reserved.

1.3 Converting Units of Length Within Each System

The SI Metric System

Since the metric system is based on place values of 10, we begin with a metre and either multiply or divide by powers of 10 to get other units of length.

1 kilometre (1 km) = 1000 metres (1000 m)

1 metre (1 m) = 100 centimetres (100 cm)

1 centimetre (1 cm) = 10 millimetres (10 mm)

Examples:

To go from metres to centimetres, multiply by 100.

5 m = 5 × 100 = 500 cm

23 m = 23 × 100 = 2300 cm

1.2 m = 1.2 × 100 = 120 cm

To go from centimetres to metres, divide by 100.

650 cm = 650 ÷ 100 = 6.5 m

12 cm = 12 ÷ 100 = 0.12 m

7.8 cm = 7.8 ÷ 100 = 0.078 m

To go from kilometres to metres, multiply by 1000.

7 km = 7 × 1000 = 7000 m

2.5 km = 2.5 × 1000 = 2500 m

0.6 km = 0.6 × 1000 = 600 m

To go from metres to kilometres, divide by 1000.

25000 m = 25 km

1300 m = 1.3 km

425 m = 0.425 km

Keep in mind the following place value chart for metric measures of length.

Unit of Measure	kilo 1000 km	hecto 100 hm	deca 10 dam	**unit 1 m**	deci $\frac{1}{10}$ dm	centi $\frac{1}{100}$ cm	milli $\frac{1}{1000}$ mm
Length				**metre**			

It is unlawful to photocopy or reproduce content without permission from Dynamic Classroom Inc.
This guide is licensed to the end user for PERSONAL use only. All rights reserved.

Examples: Convert each of the following from one metric unit to another.

1. 7.5 m = __ cm — Each metre is equal to 100 cm, so 7.5 m = 7.5 × 100 = 750 cm.
2. 25 cm = ___ m — Each centimetre is $\frac{1}{100}$ of a metre, so 25 cm = 25 ÷ 100 = 0.25 m.
3. 3 km = ___ m — Each kilometre is equal to 1000 m, so 3 km = 3 × 1000 = 3000 m.
4. 335 m = ___ km — Each metre is equal to $\frac{1}{1000}$ of a kilometre, so 335 m = 335 ÷ 1000 = 0.335 km.
5. 7.2 cm = ___ mm — Each centimetre is equal to 10 millimetres, so 7.2 cm = 7.2 × 10 = 72 mm.
6. 9 mm = ___ cm — Each millimetre is equal to $\frac{1}{10}$ centimetre, so 9 mm = 9 ÷ 10 = 0.9 cm.

The Imperial System

In the SI Metric system, we could either multiply or divide by powers of 10 to convert from one unit to another. This is not the case with the Imperial system. We need to memorize different relationships between different measures.

The following chart shows the relationships among the most common linear measures:

1 foot = 12 inches	1760 yards = 1 mile
3 feet = 1 yard	5280 feet = 1 mile

Examples: Convert each of the following from one Imperial unit to another.

1. 5 feet = ___ inches — 1 foot equals 12 inches, so 5 ft = 5 × 12 = 60 inches
2. 48 inches = ___ feet — 1 inch equals $\frac{1}{12}$ of a foot, so 48 inches = 48 ÷ 12 = 4 feet
3. 3.5 miles = ___ feet — 1 mile = 5280 feet, so 3.5 miles = 3.5 × 5280 = 18 480 feet
4. 5.4 yards = ___ inches — 1 yard = 3 feet = 3 × 12 = 36 inches, so 5.4 yards = 5.4 × 36 = 194.4 inches
5. 90 inches = ___ yards — 1 inch = $\frac{1}{36}$ of a yard, so 90 inches = 90 ÷ 36 = 2.5 yards

It is unlawful to photocopy or reproduce content without permission from Dynamic Classroom Inc.
This guide is licensed to the end user for PERSONAL use only. All rights reserved.

6. 1.2 miles = ___ yards	1 mile = 1760 yards, so 1.2 miles = 1.2 × 1760 = 2112 yards
7. 16 368 feet = ___ miles	1 foot = $\frac{1}{5280}$ miles, so 16 368 feet = 16 368 ÷ 5280 = 3.1 miles

Exercises 1.3

1. Convert each of the following units of length.

a. 3 km = ___ m

b. 5 m = ___ cm

c. 20 cm = ___ mm

d. 3 mm = ___ cm

e. 200 cm = ___ m

f. 500 m = ___ km

g. 25 m = ___ mm

h. 230 mm = ___ cm

i. 810 m = ___ km

j. 4.5 km = ___ cm

k. 0.2 m = ___ cm

l. 450 m = ___ cm

m. 300 cm = ___ m

n. 275 cm = ___ m

o. 2500 m = ___ km

p. 7.2 km = ___ m

q. 0.015 km = ___ m

r. 15 cm = ___ mm

It is unlawful to photocopy or reproduce content without permission from Dynamic Classroom Inc.
This guide is licensed to the end user for PERSONAL use only. All rights reserved.

s. 250 mm = ___ cm

t. 6500 mm = ___ cm

u. 515 cm = ___ m

v. 34 m = ___ cm

2. Change each of the following lengths to inches.

a. 3 feet = _____ inches

b. 2.5 yards = _____ inches

c. 1 mile = _____ inches

d. 8 feet and 2 inches = _____ inches

3. Change each of the following lengths to feet.

a. 2.5 yards = _____ feet

b. 42 inches = _____ feet

c. 2.5 miles = _____ feet

d. 2 1 yards and 3 feet = _____ feet

4. Change each of the following lengths to yards.

a. 12 feet = _____ yards

b. 72 inches = _____ yards

c. 3.5 miles = _____ yards

d. 10 feet and 24 inches = _____ yards

5. Change each of the following lengths to miles.

a. 3520 yards = _____ miles

b. 15 840 feet = _____ miles

It is unlawful to photocopy or reproduce content without permission from Dynamic Classroom Inc.
This guide is licensed to the end user for PERSONAL use only. All rights reserved.

6. The distance around a track is 440 yards. How many feet is this?

7. The water at the end of a pier is 3.2 m deep. How many centimetres deep is it?

8. The length of Sarah's back yard is 10.5 yards. How many inches long is it?

9. The height of a set of steps is 1.8 m. How many millimetres high is it?

10. It is 3.5 miles from Olivio's house to the shopping mall. How many yards away is the mall from his house?

11. The length of Mr. Chow's garden is 12 paces and the width is 5 paces. Each pace is 30 inches in length.

    a. How many inches long is the garden?

    b. How many feet wide is the garden?

    c. How many yards long is the garden?

    d. About what percent of the length is the width of the garden?

It is unlawful to photocopy or reproduce content without permission from Dynamic Classroom Inc.
This guide is licensed to the end user for PERSONAL use only. All rights reserved.

ANSWERS TO

EXERCISES AND

CHAPTER TESTS

It is unlawful to photocopy or reproduce content without permission from Dynamic Classroom Inc.
This guide is licensed to the end user for PERSONAL use only. All rights reserved.

CHAPTER 1

Exercises 1.2 (page 5)
1. a) (i) 8 (ii) 3 **b)** (i) 3 (ii) 1 **c)** (i) 5 (ii) 2
2. a) (i) Length = 5, Width = 1, Height = 2
(ii) Length = 2, Width = 0.5, Height = 1
b) (i) Height = 4, Diameter = 3
(ii) Height = 1.5, Diameter = 1 **3.** Draw a rectangular prism with given dimensions.
4. Draw a cylinder with given dimensions.

Exercises 1.3 (page 10)
1. a) 3000 **b)** 500 **c)** 200 **d)** 0.3 **e)** 2 **f)** 0.5
g) 25 000 **h)** 23 **i)** 0.81 **j)** 450 000 **k)** 20
l) 45 000 **m)** 3 **n)** 2.75 **o)** 2.5 **p)** 7200
q) 15 **r)** 150 **s)** 25 **t)** 650 **u)** 5.15 **v)** 3400
2. a) 36 **b)** 90 **c)** 63 360 **d)** 98 **3. a)** 7.5
b) 3.5 **c)** 13 200 **d)** 66 **4. a)** 4 **b)** 2 **c)** 6160
d) 4 **5. a)** 2 **b)** 3 **6.** 1320 feet **7.** 320 cm
8. 378 inches **9.** 1800 mm **10.** 6160 yards
11. a) 360 inches **b)** 12.5 feet **c)** 10 yards
d) about 42%

Exercises 1.4 (page 14)
1. a) (i) metres (ii) feet **b)** (i) centimetres
(ii) inches **c)** (i) kilometres (ii) miles
d) (i) centimetres or millimetres (ii) inches
e) (i) metres (ii) feet **f)** (i) metres (ii) feet
g) (i) centimetres or metres (ii) inches or feet
h) (i) kilometres (ii) miles **i)** (i) millimetres
(ii) inches **j)** (i) centimetres (ii) inches
k) (i) kilometres (ii) miles **l)** (i) kilometres
(ii) miles **2. a)** SI: $4 \times 3.5 = 14$ m
Imperial: $4 \times 11.4 = 45.6$ ft.
b) SI: $0.5 \times 3.5 = 1.75$ m
Imperial: $0.5 \times 11.4 = 5.7$ ft.
3. a) SI: $0.5 \times 1.7 = 0.85$ m
Imperial: $0.5 \times 5.5 = 2.75$ ft.
b) SI: $2.5 \times 1.7 = 4.25$ m
Imperial: $2.5 \times 5.5 = 13.75$ ft.
4. a) SI: $3 \times 2.5 = 7.5$ m
Imperial: $3 \times 8.1 = 24.3$ ft.
b) SI: $4.4 \times 2.5 = 11$ m
Imperial: $4.4 \times 8.1 = 35.64$ ft.
4. a) SI: $6 \times 2.5 = 15$ m
Imperial: $6 \times 8.1 = 48.6$ ft.

Exercises 1.5 (page 18)
1. a) 15 **b)** 24 **c)** 18 inches **d)** 21 cm
2. a) about 12.56 feet **b)** about 7.85 cm
3. $(8.5 + 200) \times 2 = 417$ cm
4. $(72 + 3) \times 2 = 150$ inches **5.** 20.8 cm
6. $(5 + 3.6) \times 2 = 17.2$ m
7. $76.7 \times 12.5 = \$958.75$ **8.** 1.8 cm
9. $(8 \times 3.14) \times 6.50 = \$163.28$ **10.** 20 cm
11. $2 \div 4 = 0.5$; $0.5 \times 36 = 18$ inches
12. $132 \div 33 = 4$; 4 days
13. $5(60 + 60 + 20 \times 3.14) = 5(182.8) = 914$ m
14. 2.7 m 15. $2.4 \times 5 = 12$ inches
16. $33 \div 6 = 5.5$ cm **17.** $x + x + x + 3 = 39$
$x = 12$; Longest side = 15 inches
18. $2(40.5 + 16.5) \times 7.75 = \$883.50$

Exercises 1.6 (page 24)
1. a) 7.5 **b)** 28 **c)** 47.222… **d)** 375 **e)** 2.1
2. 75 letters **3.** 5880 patients **4.** 50 teachers
5. 90 bags **6.** 21 adults **7.** 56.25 hours
8. 490 km

Exercises 1.7 (page 26)
1. a) 12.7 **b)** 10.922 **c)** 88.9 **d)** 31.75
2. a) 5.85 **b)** 17.55 **c)** 2.925 **d)** 0.2925
3. a) 9.66 **b)** 3.703 **c)** 241.5 **d)** 1.288
4. a) 28.52 **b)** 93 **c)** 5.89 **d)** 0.465
5. a) 0.156 **b)** 167.64 **c)** 640.08 **d)** 160 934.4
e) 312 000 **f)** 97.5

Exercises 1.8 (page 28)
1. a) 19.5 **b)** 39.37 **c)** 43.4 **d)** 24.633
e) 457.2 **f)** 1755 **2.** 88.55 **3.** 157.48
4. \$28.67 **5.** 117 in., 9.75 feet **6.** \$381
7. 13.716 m

Chapter 1 Test (page 30)
1. (i) 8 cm, 3 cm (ii) 3 inches, 1 inch
2. 3.1 cm **3.** \$1026 **4. a)** 370 **b)** 3200 **c)** 0.5
d) 0.75 **e)** 17 000 **f)** 1.25 **5. a)** 6 **b)** 432
c) 26 400 **d)** 0.5 **e)** 225 **f)** 528 **6.** 8.845 km
7. 9 ft or 3 yard **8.** \$3135 **9.** 2.2 m
10. 3.85 m **11. a)** 2.025 **b)** 900
12. 1200 cones **13.** \$22.50 **14. a)** 127 **b)** 5.85
c) 40.25 **d)** 930 **e)** 2.76 **f)** 1341.12 **g)** 6.1
h) 1560 **15.** 381 cm **16.** \$32

It is unlawful to photocopy or reproduce content without permission from Dynamic Classroom Inc.
This guide is licensed to the end user for PERSONAL use only. All rights reserved.

Dynamic Math Resources

Dynamic Classroom has created resources that align with the provincial curriculum for Grades 3 to 12. The following resources are available in Alberta, Saskatchewan, Manitoba and Atlantic Canada.

Math Workbooks

ELEMENTARY
Grade 3 Mathematics
Grade 4 Mathematics
Grade 5 Mathematics
Grade 6 Mathematics
Grade 7 Mathematics

HIGH SCHOOL
Grade 8 Mathematics
Grade 9 Mathematics
Grade 10 Foundations and Pre-Calculus
Grade 11 Pre-Calculus
Grade 12 Pre-Calculus

Orders can be placed online at www.dynamicmath.ca.

Video Subscriptions

Access to all videos for Grades 4-10	Monthly - $9.95 per month
	6 Months - $49.95
	12 Months - $79.95

Orders for videos can be placed online at www.dynamicmath.ca.

If you would like to order Dynamic Math resources for your school, please email us at:
info@dynamic-classroom.ca

Resources from Dynamic Classroom

AB, SK, MB and Atlantic Canada

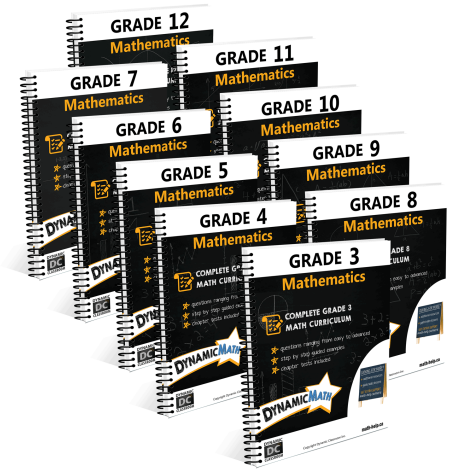

Order Books - https://www.math-help.ca/dynamic-math-store

Enhance learning and results!

VIDEO

Dynamic Math Videos

Get Started with a free trial
https://www.math-help.ca/math-videos

Coming Soon!

Grade 3

Ontario

Grade 9
Ontario

French Editions Gr 4 - 8

BC

AB/SK/MB

Atlantic Canada

K to Grade 2

BC

AB/SK/MB

Atlantic Canada

Sign up for your free account! https://www.math-help.ca/free

www.ClassroomReady.com - Reading Comprehension

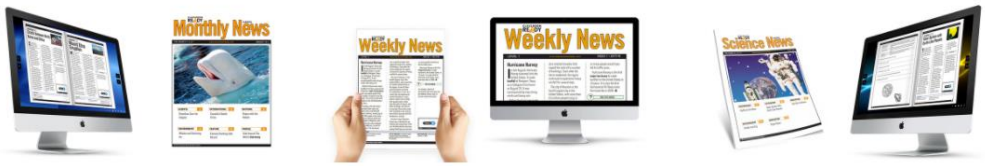

Monthly News

Available in both English and French for Grades 3-5, Grades 5-7, and Grades 8-10.

Weekly News

Available in English for Grades 5-7 and Grades 8-10.

Science News

Available in English for Grades 3-5, Grades 5-7, and Grades 8-10.

MORE THAN JUST A BOOK!

Guided video lessons that align directly with the curriculum. Learn more and gain access at: math-help.ca/videos

Extra content available online. Visit our website for all the resources and updates: math-help.ca/more

Students learn more and get better grades with the full Dynamic Math program. Get started today!

LEARN MORE » math-help.ca/more

"My son would never have passed grade 10 without Dynamic Math. Thank you!

My daughter loves your math books because she can work through them on her own. We'll definitely be buying the next grade in the fall.

I was so happy to finally find a math workbook that was exactly what my son was doing in class."

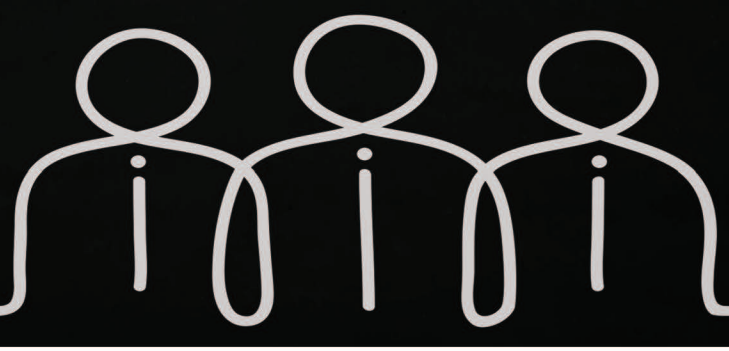

DYNAMIC DC CLASSROOM

Grade 10 Mathematics

$34.95 CAD

ISBN 978-1-988243-04-7

9 781988 243047