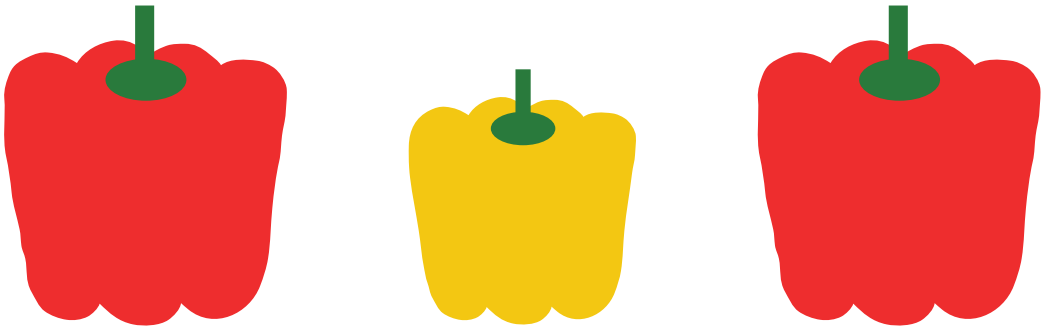

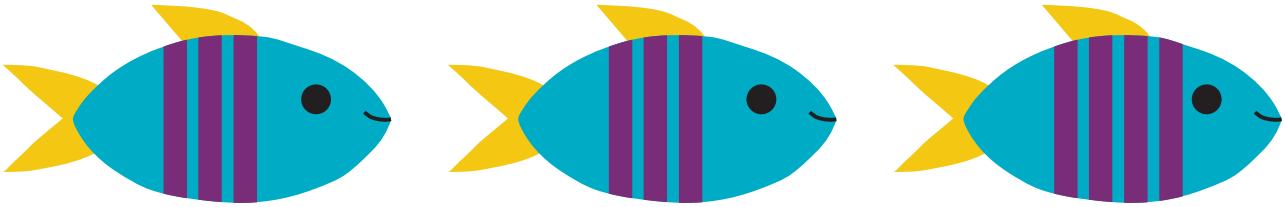

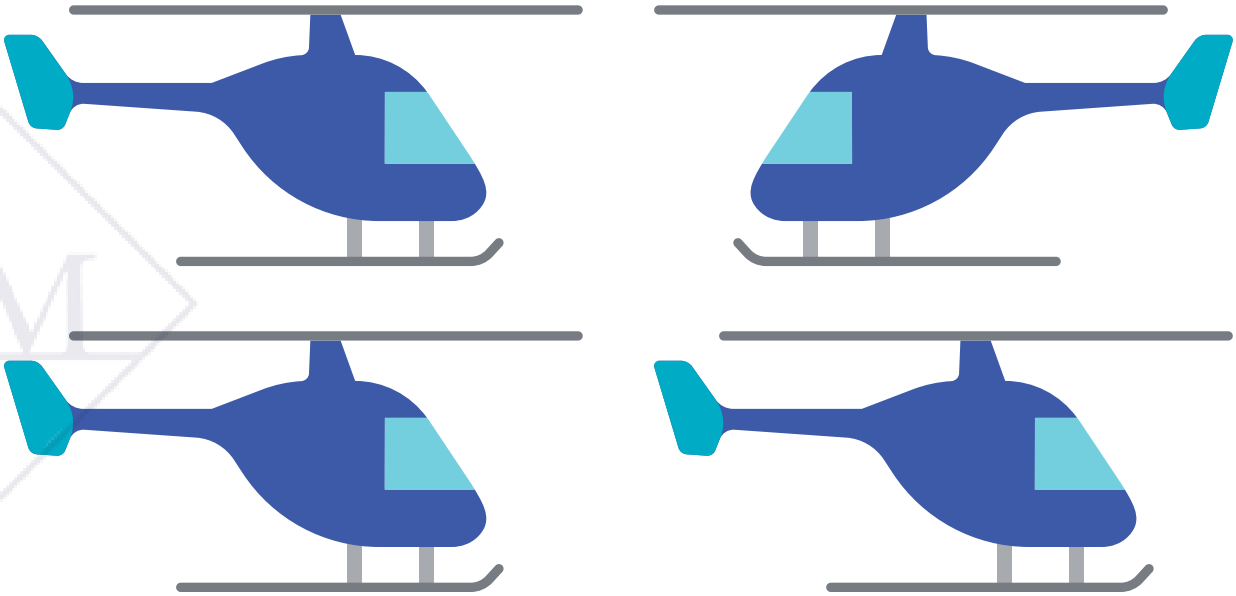

Cross out the one that is different.

Name: _____ Date: _____

Test 15

Chapter 9 Addition

(5 points each)

Complete the number bonds.
Complete the number sentences.

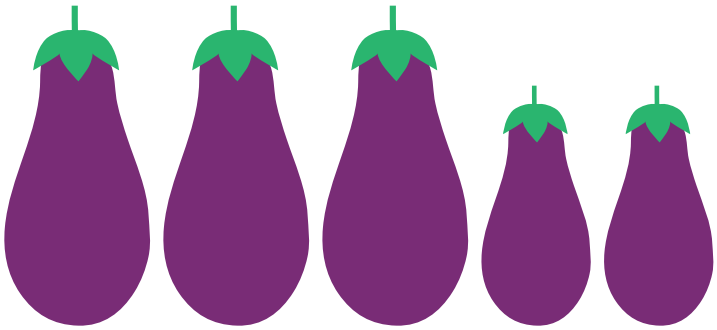

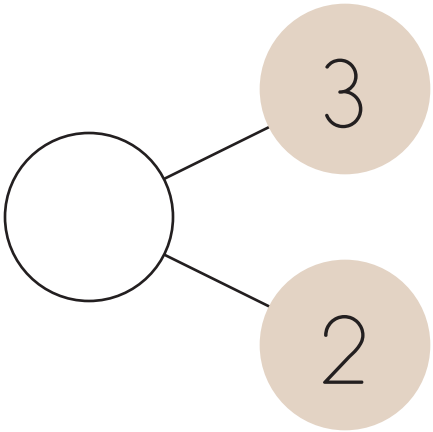

☐ = 3 + 2

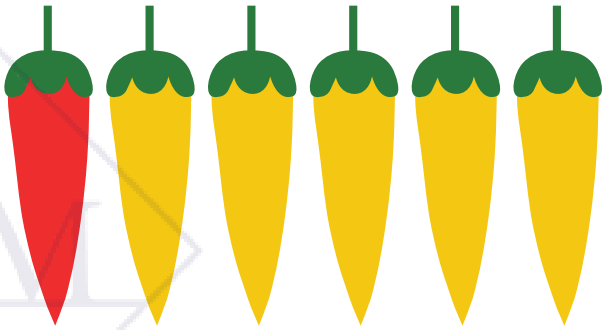

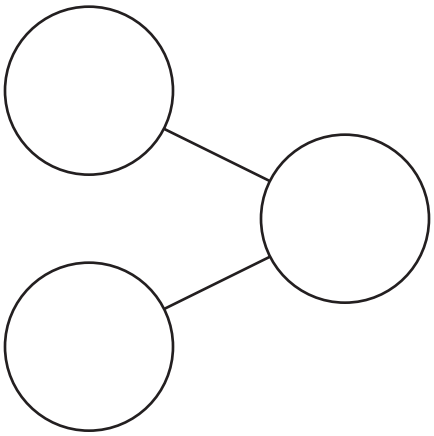

☐ + ☐ = ☐

Complete the number sentences.

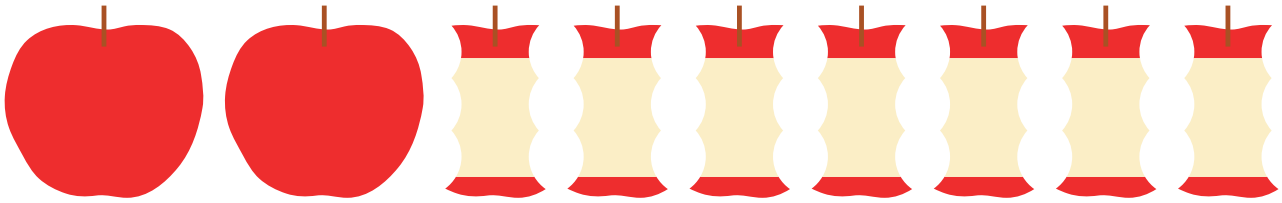

$\square - \square = 2$

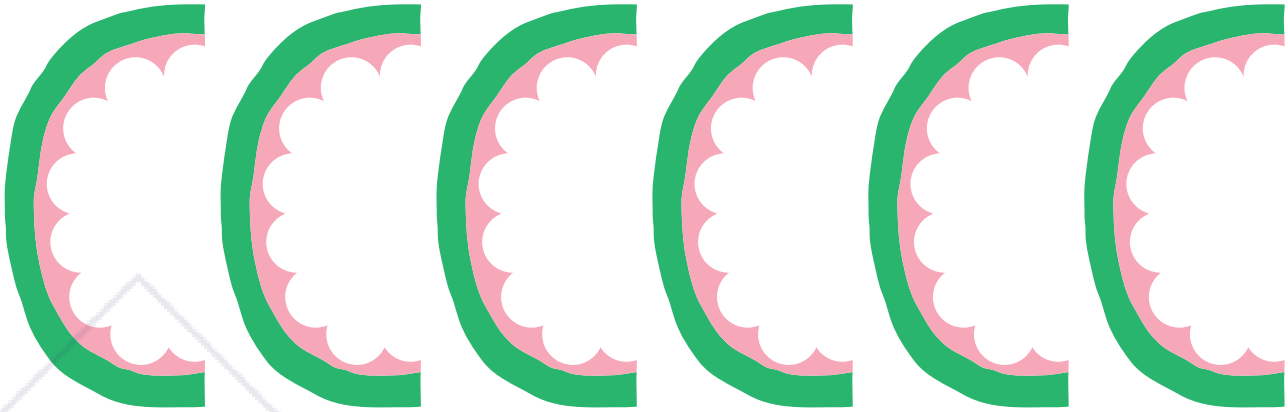

$\square - \square = 0$

Count.
Write the numbers.

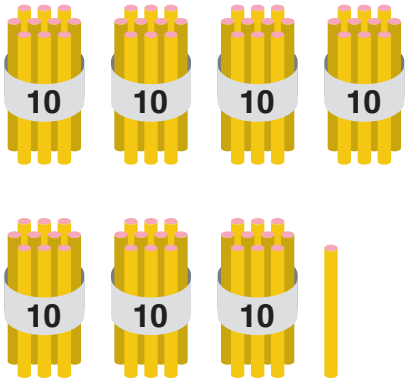

Tens	Ones

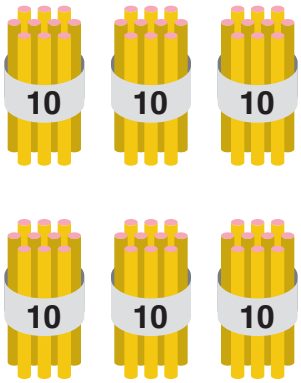

Tens	Ones

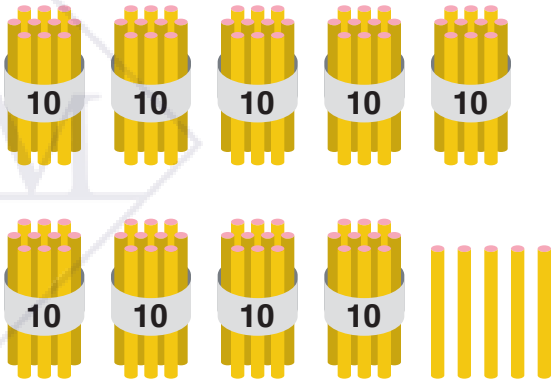

Tens	Ones

Circle the correct time.

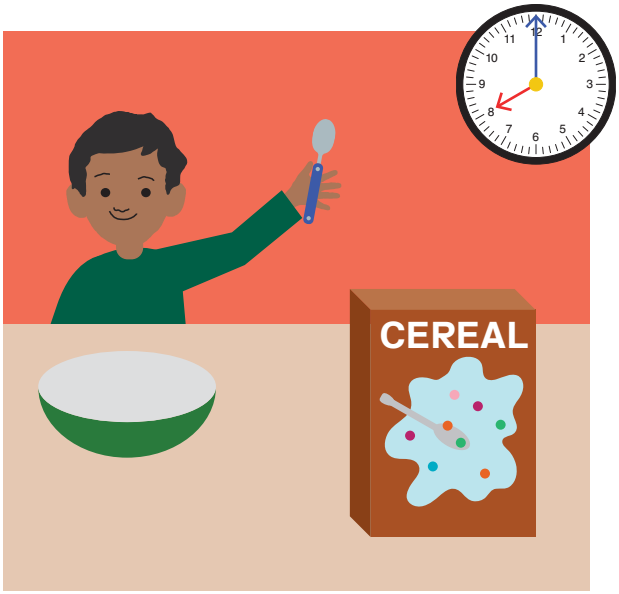

7 o'clock 8 o'clock

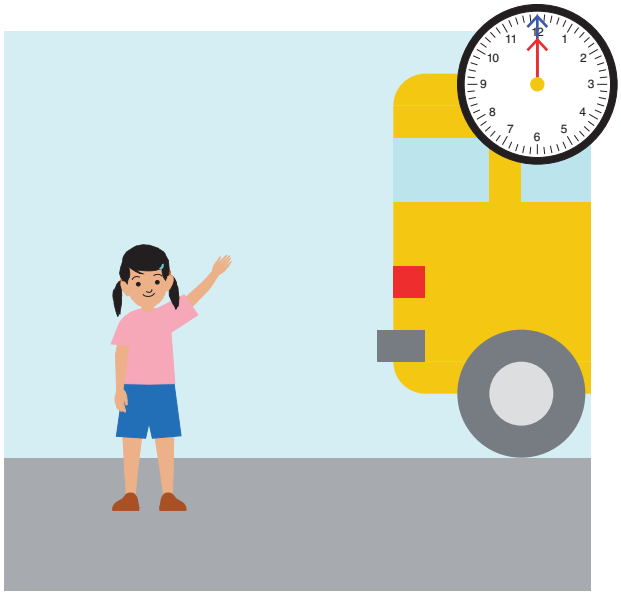

12 o'clock 1 o'clock

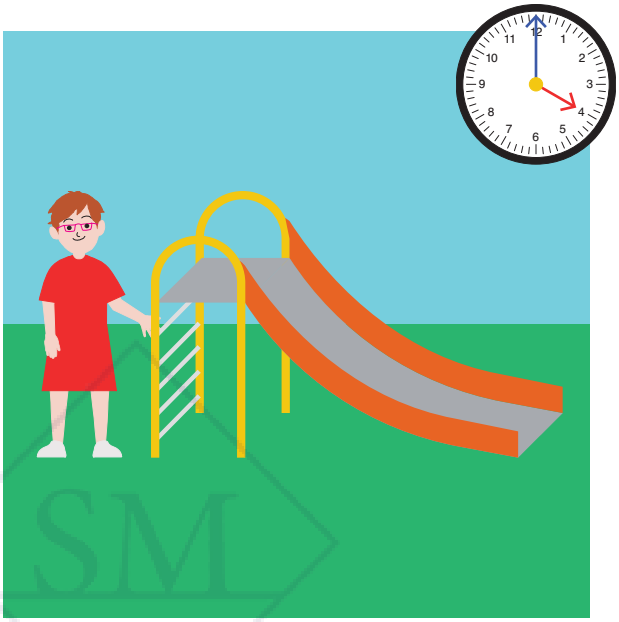

8 o'clock 4 o'clock

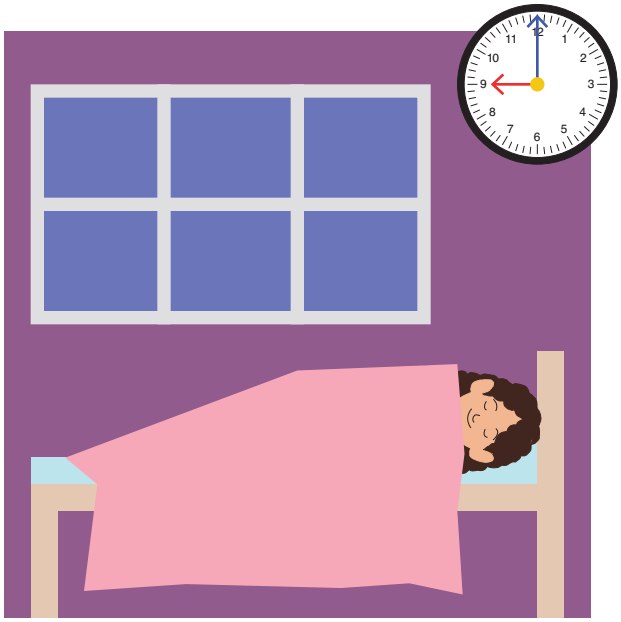

3 o'clock 9 o'clock