# GRADE 9

# Mathematics

## COMPLETE GRADE 9 MATH CURRICULUM

BC EDITION

- questions ranging from easy to advanced
- step by step guided examples
- chapter tests included

DYNAMIC MATH

LOOKING FOR MORE?
+ additional resources
+ guided video lessons
GET EXTRA SUPPORT
math-help.ca/more

DYNAMIC DC CLASSROOM

Copyright Dynamic Classroom Inc.

math-help.ca

# THE DYNAMIC MATH PROGRAM

## BOOKS

The Dynamic Math workbooks cover the mathematics curriculum for Grades 4 to 12. The books are grade and province specific, covering the same material that is taught in the classroom.

+

## VIDEO LESSONS

Does your child need more help? We have a growing library of math video lessons that will help your child with over-the-shoulder instruction. It's like having your very own "tutor in your pocket"!

math-help.ca/videos

+

## EXTRA ONLINE CONTENT

Our math instructors are always looking for ways to help students achieve greater success in math. Make sure to visit our website where you can find extra resources and the latest updates.

math-help.ca/more

## TEACHERS

Teachers and schools can buy class sets of the Dynamic Math books to use in their classrooms as workbooks or textbooks. Since the books are specifically aligned with the curriculum in each province, they are a great resource for schools.

CALL TO DISCUSS OPTIONS FOR YOUR CLASSROOM

1-604-592-9309

 ISBN: 978-1-988243-14-6

## WHY DYNAMIC MATH?

Dynamic Math workbooks are written by teachers directly for each province. This ensures that you are getting the exact same material that is being taught in the classroom. Our teachers also produce engaging online content to further support and enhance learning.

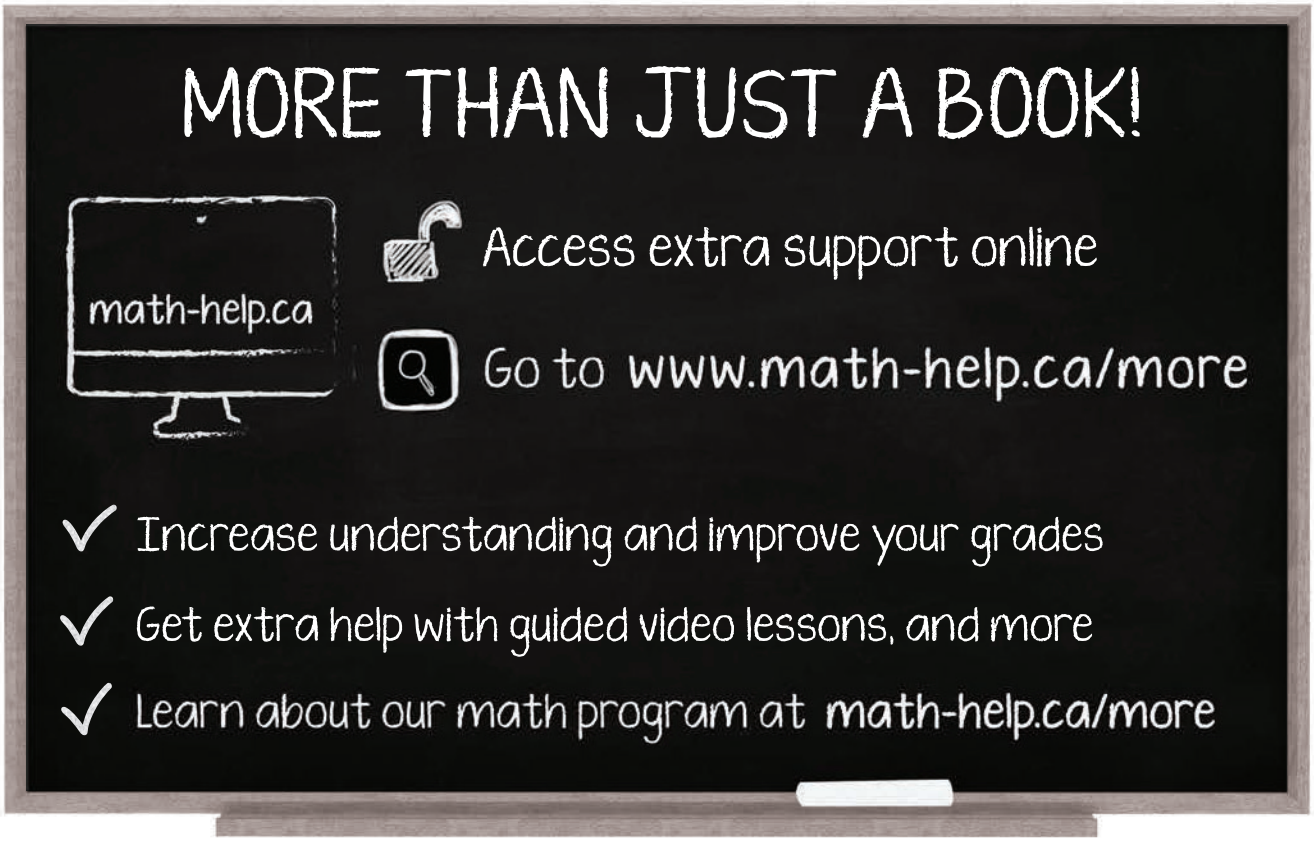


DYNAMIC DC CLASSROOM

Suite 207 8501 162nd Street
Surrey, BC V4N 1B2

604.592.9309

sales-inquiries@dynamic-classroom.ca

www.dynamic-classroom.ca

**Contributing Authors:** Alan R. Taylor, Ed.D. & Bill Kokoskin, M.A.

Copyright © 2020 Dynamic Classroom Inc. All rights reserved. Reproduction is strictly prohibited.
This resource guide is licensed to the end user for PERSONAL use only.

Photocopying for distribution is NOT permitted.

Dear Parents,

Helping kids understand and apply mathematics knowledge and skills is a collective responsibility of parents, teachers, and principals.

Students need to learn mathematics in a way that will serve them throughout their lives. Understanding mathematics can provide our students with many job and career opportunities.

This is why students need to know why mathematics works the way it does, how to use it with confidence and competence when solving problems.

Understanding mathematics enables us to:

- Solve problems, make sound decisions and perform calculations with ease
- Explain how we solved a problem and why we made a particular decision
- Understand patterns and trends so that we can make predictions
- Understand Financial Literacy to manage time and money
- Handle everyday situations that involve numbers and feel confident

Before your child can learn mathematics, he or she needs to believe in his or her ability to do so. That's where you come in!

Parents, you are your child's first role model for learning. When you engage with your child in a supportive, relaxed atmosphere, your child will enjoy exploring the world of mathematics.

Dynamic Math is committed to helping parents and students. We understand that not everyone learns the same way, and not everyone feels the same about math. This is why we are continually working to create math resources that help students of all abilities, while supporting the many learning styles and varying levels of enthusiasm towards math.

From our clear concise instructions and straightforward guided examples to our additional practice material and tests, there's something to suit everyone. Combined with our video tutorials, students will be able to get a tutor-like experience from anywhere and at a fraction of the cost of standard tutoring or after-school help programs.

# Table of Contents
# BC Grade 9 Mathematics


| | | Page |
|---|---|---|
| **Unit 1 – Number Concepts** | | |
| 1.1 | The Real Number System | 2 |
| 1.2 | Square Root of a Number | 10 |
| 1.3 | Powers, Bases, and Coefficients | 20 |
| 1.4 | Laws of exponents | 26 |
| **Unit 2 – Number Operations** | | |
| 2.1 | Operations with Rational Numbers | 41 |
| 2.2 | Working with Percent (Review) | 55 |
| 2.3 | Calculations Using Scientific Notation | 58 |
| 2.4 | Evaluating Exponential Expressions with Numerical Bases | 61 |
| 2.5 | Using Laws of Exponents to Simplify Expressions with Variable Bases | 63 |
| **Unit 3 – Expressions, Equations and Graphs** | | |
| 3.1 | Translating Words and Algebraic Expressions | 72 |
| 3.2 | Generalizing Patterns in Problem Solving | 75 |
| 3.3 | Modeling Situations Represented by First Degree Expressions | 78 |
| 3.4 | Tables of Values and Linear Equations | 82 |
| 3.5 | Graphs and Linear Relationships | 90 |
| **Unit 4 – Variables, Equations, and Inequalities** | | |
| 4.1 | Solving and Verifying First-Degree Equations | 104 |
| 4.2 | Solving First Degree Inequalities Algebraically | 114 |
| 4.3 | Using Equations to Solve Problems | 120 |
| 4.4 | Using Inequalities to Solve Problems | 124 |
| **Unit 5 – Polynomials** | | |
| 5.1 | Constant Terms, Coefficients, and Variables in Polynomials | 133 |
| 5.2 | Simplifying Polynomials | 137 |
| 5.3 | Addition and Subtraction of Polynomials | 139 |
| 5.4 | Multiplying Polynomials by Monomials | 142 |
| 5.5 | Dividing a Polynomial by a Monomial | 146 |

| | | Page |
|---|---|---|
| **Unit 6 – Comparing Figures** | | |
| 6.1 | Congruent Triangles | 155 |
| 6.2 | Similar Triangles | 162 |
| 6.3 | Similar Polygons | 167 |
| 6.4 | Converting Linear Units | 171 |
| 6.5 | Enlargements and Reductions | 173 |
| 6.6 | Scale Diagrams | 176 |
| **Unit 7 – Probability and Statistics** | | |
| 7.1 | Review of Probability | 187 |
| 7.2 | Probability of Independent Events | 191 |
| 7.3 | Populations and Samples | 194 |
| 7.4 | Conducting a Survey/Collecting Data | 200 |
| 7.5 | Misuse of Statistics and Probability | 203 |
| **Unit 8 – Financial Literacy** | | |
| 8.1 | Budgeting | 217 |
| 8.2 | Balancing a Budget | 220 |
| 8.3 | Transactions | 223 |
| 8.4 | Savings and Interest | 228 |
| 8.5 | Banking | 232 |
| **Unit 9 – Curricular Competencies** | | |
| 9.1 | Communicating | 241 |
| 9.2 | Representing | 246 |
| 9.3 | Connecting | 251 |
| 9.4 | Reasoning | 256 |
| **Answers to Exercises and Unit Tests** | | 261 |

**ABORIGINAL APPLICATIONS end of Units 1, 2, 3, 4, 6, 7, 9**

# UNIT 1
# NUMBER CONCEPTS

1.1 The Real Number System

1.2 Square Root of a Number

1.3 Powers, Bases, and Coefficients

1.4 Laws of Exponents

$\sqrt{7}$ $\pi$ $2^3$

If you need additional help, there are more resources available at math-help.ca/more.

It is unlawful to photocopy or reproduce content without permission from Dynamic Classroom Inc.
This guide is licensed to the end user for PERSONAL use only. All rights reserved.

## 1.1 The Real Number System

The system of **real numbers** consists of a collection of smaller sets of numbers that has evolved over several centuries. It began with numbers used to count objects, which were used for trading. It was then extended and refined as a need for numbers to represent parts of objects and locations on the number line became important. Below is a discussion of the sets of numbers that make up the real number system. Each of these sets builds on those contained in the preceding set.

### Natural Numbers

**Natural numbers** can be thought of as counting numbers. They can be used to identify how many objects are in a collection. Since a collection of objects has at least one item, the natural numbers begin with the number 1 and then continue to represent additional objects in the set. Counting numbers can be listed as follows: 1, 2, 3, 4, 5, 6, 7, 8, …

### Whole Numbers

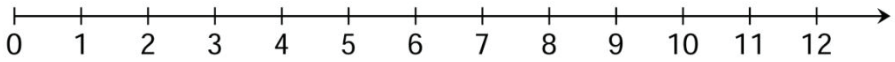

**Whole numbers** consist of the natural numbers with the addition of the number 0. Although 0 does not represent an object in a set, it is an important addition to the number system. Whole numbers can be listed as follows: 0, 1, 2, 3, 4, 5, 6, 7, 8, … They correspond to locations on the number line as follows:

### Integers

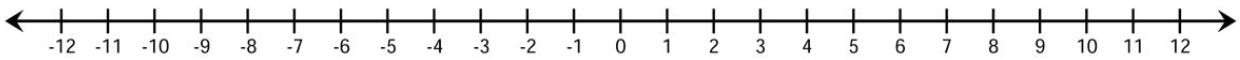

The set of **integers** builds on the set of whole numbers by adding the negative values of each. It includes numbers such as -1, -2, -3, -4, -5, … (Note: There is no negative value for 0.) Negative values of whole numbers are used in many situations, such as to represent a minus temperature (-22° C), distance below sea level (-8 m below the sea), or a golf score that is under par (-4 strokes under par). Integers correspond to locations on the number line as follows.

It is unlawful to photocopy or reproduce content without permission from Dynamic Classroom Inc.
This guide is licensed to the end user for PERSONAL use only. All rights reserved.

**Rational Numbers**

The set of **rational numbers** builds on the set of integers by including parts of the counting objects discussed earlier (such as, one-half of an item or quantity, or one quarter of a degree in temperature).

A **rational number** is any number that can be written in the form $\frac{a}{b}$ where a and b are integers and b $\neq 0$. This includes the natural numbers (1, 2, 3, …), the whole numbers (0, 1, 2, 3, …), and the integers (...-3, –2, -1, 0, 1, 2, 3 …). Natural, whole, and integer numbers are rational since each can be written in the form $\frac{a}{b}$ ($1 = \frac{2}{2}$, $-3 = -\frac{3}{1}$, $0 = \frac{0}{4}$).

The set of rational numbers begins to fill in many locations on the number line, but there still remain locations that do not have corresponding numbers associated with them.

<u>Examples of Rational Numbers</u>:

All fractions and mixed numbers, both positive and negative

$\frac{2}{3}$, $-\frac{3}{4}$, $\frac{5}{2}$, $-3\frac{1}{4}$ Note: $\frac{0}{7} = 0$ is rational but $\frac{7}{0}$ is **not rational** since it is not defined when the denominator equals 0.

All integers

(-11, -3, 0, 1, 5, 68)

All terminating and repeating decimals, both positive and negative

0.8, -0.32, $0.\overline{3}$ , $7.\overline{12}$

**Irrational Numbers**

To complete our system of real numbers, it is necessary to add an additional set. These additional numbers are called **irrational numbers**. Irrational numbers are any numbers that cannot be written as the quotient of two integers $\frac{a}{b}$, where b $\neq 0$.

<u>Examples of Irrational Numbers</u>:

Numbers that are roots of whole numbers that <u>cannot</u> be simplified to obtain a rational number

$\sqrt{2}$, $\sqrt{5}$, $\sqrt{11}$ (Note: $\sqrt{9}$ is <u>rational</u> since it is equal to 3.)

Numbers whose decimal representation does not repeat in a pattern

0.1357421… (Note: $0.3\overline{33}$ is <u>rational</u> since it repeats a pattern and is equal to $\frac{1}{3}$.)

Special numbers such as $\pi$ (which is equal to 3.1415927…)

It is unlawful to photocopy or reproduce content without permission from Dynamic Classroom Inc.
This guide is licensed to the end user for PERSONAL use only. All rights reserved.

**Real Numbers**

The set of **real numbers** consists of all rational and irrational numbers. All locations on a number line correspond to a real number. We can think of the set of real numbers as filling all locations on the number line.

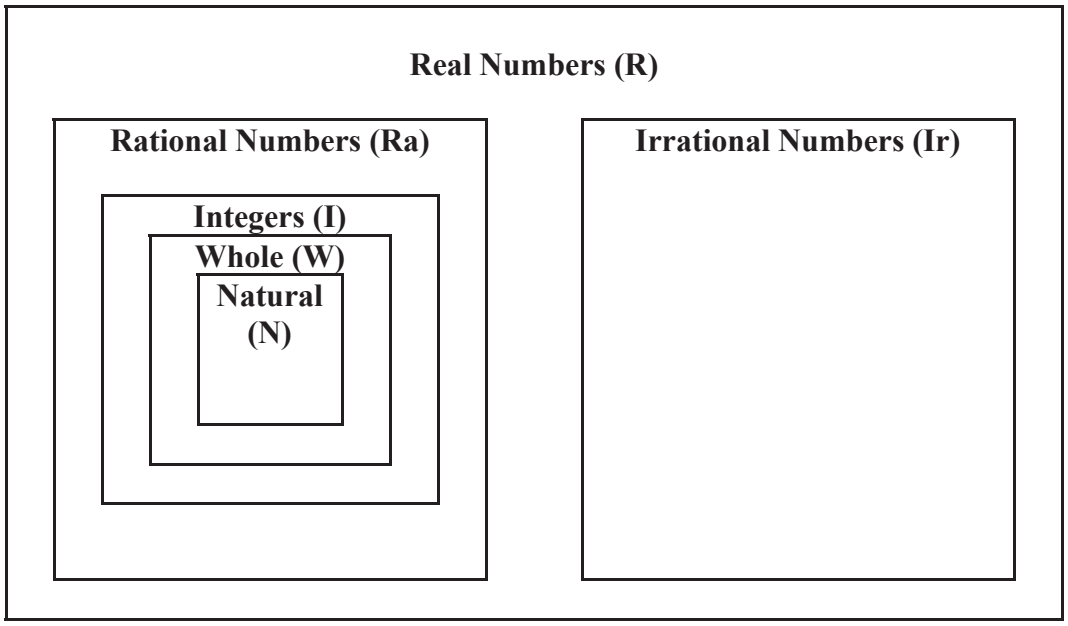

The diagram below shows the relationship between the sets of numbers discussed so far.

Note:

As shown in the above diagram, the set of rational numbers includes the following.

Natural Numbers: N = $\{1,2,3,4,\ldots\}$

Whole Numbers: W = $\{0,1,2,3,4,\ldots\}$

Integers: I = $\{\ldots -3,-2,-1,0,1,2,3,4,\ldots\}$

Rational: Ra = All of the above plus any other number that can be written in the form $\frac{a}{b}$, b $\neq 0$

All rational and all irrational numbers make up the set of real numbers.

It is unlawful to photocopy or reproduce content without permission from Dynamic Classroom Inc.
This guide is licensed to the end user for PERSONAL use only. All rights reserved.

**Identification of Rational and Irrational Numbers**

Rational numbers can be shown in several different formats, as long as they can be rewritten in the form $\frac{a}{b}$, b $\neq 0$.

1. Natural numbers, whole numbers, and integers
   Examples: 7, -43, 0, 2761, - 403
2. Proper fractions, mixed numbers, or improper fractions
   Examples: $\frac{3}{11}$, $-\frac{2}{9}$, $3\frac{1}{4}$, $\frac{7}{5}$, $-8\frac{1}{10}$, $-\frac{7}{3}$
3. Decimals (terminating or repeating)
   Examples: 0.8, -0.25, $0.22\overline{3}$, $2.\overline{61}$

Irrational numbers cannot be shown as common fractions.

1. Decimals that do not terminate or repeat in a pattern (0.12323569…)
2. Roots of numbers that are not rational ($\sqrt{2}, \sqrt{11}, -3\sqrt{5}$, …
3. Special numbers like $\pi$

## Examples with Solutions

Identify which of the following are rational and which are irrational numbers. Give a reason for your answer.

| | Rational or Irrational? | Reason |
|---|---|---|
| 1. -1.25 | Rational | It can be written as $-\frac{125}{100}$ or $-\frac{5}{4}$ |
| 2. 0.6010347… | Irrational | The decimal doesn't terminate or repeat the same pattern. |
| 3. $-\sqrt{25}$ | Rational | It can be written as -5. |
| 4. 0.1111 … | Rational | It repeats the same pattern and can be written as $\frac{1}{9}$. |
| 5. $\sqrt{13}$ | Irrational | The decimal version doesn't repeat the same pattern<br>$\sqrt{13}$ = 3.6055513… |
| 6. 4.01 | Rational | It has a terminating decimal. It could be written as $4\frac{1}{100}$ or $\frac{401}{100}$. |
| 7. $-7\frac{1}{2}$ | Rational | It could be written as $\frac{-15}{2}$. |
| 8. $2125\frac{1}{4}$ | Rational | It could be written as $\frac{8501}{4}$. |

It is unlawful to photocopy or reproduce content without permission from Dynamic Classroom Inc.
This guide is licensed to the end user for PERSONAL use only. All rights reserved.

| | | |
|---|---|---|
| 9. 2.333… | Rational | The decimal repeats the same pattern and is equal to $2\frac{1}{3}$ or $\frac{7}{3}$. |
| 10. 5.0100382… | Irrational | The decimal doesn't terminate or repeat the same pattern. |

**Comparing and Ordering Rational Numbers**

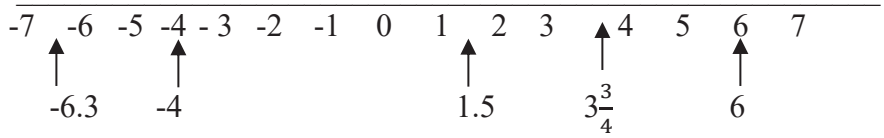

Each rational number corresponds to a point on the number line. Below are several examples.

Numbers **increase i**n size as you go from left to right on the line.

$1 < 3$; $2.1 < 4$; $-7 < -6$; and $2 > 1.8$; $-3 > -5$ ; $-1 > -10.5$

Examples: To compare the size of rational numbers when one is written in decimal and the other in common fraction form, write both either in decimal or in common fraction form and then compare.

1. Compare 0.1 with $\frac{3}{20}$ (convert both to fractions first).

   Change 0.1 to $\frac{1}{10}$.

   The common denominator is 20, $\therefore \frac{1}{10} = \frac{2}{20}$.

   $\frac{2}{20} < \frac{3}{20}$ or $0.1 < \frac{3}{20}$

2. Compare 3.15 with $3\frac{1}{11}$ (convert both to decimals first).

   Change $3\frac{1}{11}$ to a decimal $\rightarrow 3.\overline{09}$.

   $3.15 > 3.\overline{09}$ or $3.15 > 3\frac{1}{11}$

It is unlawful to photocopy or reproduce content without permission from Dynamic Classroom Inc.
This guide is licensed to the end user for PERSONAL use only. All rights reserved.

## Exercises 1.1

Identify which of the following are rational and which are irrational numbers. Give a reason for your answer.

| | Rational or Irrational | Reason |
|---|---|---|
| 1. 0.013 | | |
| 2. $5\frac{1}{2}$ | | |
| 3. 7.0900134... | | |
| 4. 0.666… | | |
| 5. -10.001 | | |
| 6. $\sqrt{49}$ | | |
| 7. 0.122357… | | |
| 8. 0.212121… | | |
| 9. 210.013 | | |
| 10. $\sqrt{8}$ | | |
| 11. -5.999… | | |
| 12. 3.009 | | |
| 13. $-345\frac{1}{3}$ | | |

Use a check mark to indicate the set(s) to which each number belongs.

| | | Set of Numbers | | | | |
|---|---|---|---|---|---|---|
| | | N | W | I | Ra | Ir |
| 14. | 0.7 | | | | | |
| 15. | -45 | | | | | |
| 16. | $\frac{15}{7}$ | | | | | |
| 17. | 0.13243… | | | | | |

It is unlawful to photocopy or reproduce content without permission from Dynamic Classroom Inc.
This guide is licensed to the end user for PERSONAL use only. All rights reserved.

| | | N | W | I | Ra | Ir |
|---|---|---|---|---|---|---|
| 18. | $0.\overline{7}$ | | | | | |
| 19. | 2 | | | | | |
| 20. | $1\frac{5}{8}$ | | | | | |
| 21. | -160 | | | | | |
| 22. | 0 | | | | | |
| 23. | $\sqrt{81}$ | | | | | |
| 24. | 0.93 | | | | | |
| 25. | $\sqrt{15}$ | | | | | |

Note: N = Natural Numbers, W = Whole Numbers, I = Integers, Ra = Rational Numbers, Ir = Irrational Numbers

26. Locate the following numbers on the number line: 3.1, $2\frac{5}{8}$, $-\frac{13}{12}$, $-\sqrt{6}$, $-\sqrt{16}$

-4 -3 -2 -1 0 1 2 3 4

27. Arrange the following numbers from smallest to largest.

a. -0.57, -0.507, -5.07, -5.70

b. 3.4, $-\frac{11}{3}$, -3.4, -3.5

c. $-\frac{3}{8}$, $-\frac{2}{3}$, - 0.6, -0.4

28. Put the correct symbol ( >, =, <) between each pair of numbers.

a. 0.15 ☐ $\frac{7}{40}$

b. -1.8 ☐ $-\frac{9}{5}$

c. -2.8 ☐ $-\frac{13}{5}$

It is unlawful to photocopy or reproduce content without permission from Dynamic Classroom Inc.
This guide is licensed to the end user for PERSONAL use only. All rights reserved.

29. Express each term in common fraction form (as a quotient of two integers).

a. 0.17

b. $-0.\overline{5}$

c. $-1\frac{2}{3}$

d. 3.07

30. Which rational number is greater?

a. $-0.\overline{6}$ or -0.6?

b. -0.25 or $-\frac{1}{3}$?

c. $-\frac{2}{3}$ or $-\frac{4}{5}$?

<u>Extra for Experts</u>

31. List the set of all integers greater than -4 and less than $\frac{1}{2}$.

32. Is $\sqrt{\frac{4}{9}}$ rational or irrational? Give a reason for your answer.

33. Is the sum of the following numbers rational or irrational? Give a reason for your answer.
0.1 + 0.01 + 0.001

34. Is the sum of the following numbers rational or irrational? Give a reason for your answer.
0.333… + 0.666… + 0.999…

35. If the sum of 3.82 + 12<u>*ab*</u> is an integer, what digits must go in place of *ab*?

36. If the sum of $-12 + -8\frac{1}{2} + n$ is a natural number, what is the smallest number that can replace *n*?

It is unlawful to photocopy or reproduce content without permission from Dynamic Classroom Inc.
This guide is licensed to the end user for PERSONAL use only. All rights reserved.

# ABORIGINAL APPLICATIONS
## THE HUMMINGBIRD

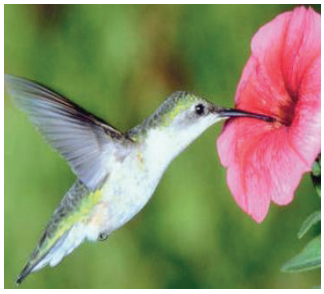

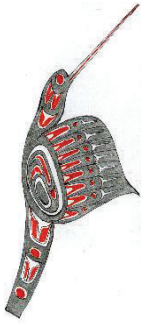

*Artist: T. Isaac*

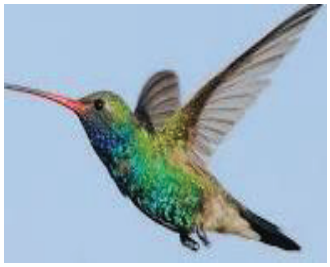

First Nations consider the hummingbird to be a symbol of joy and playfulness, as well as the ability to adapt. It represents the enjoyment of life and the lightness of being. Despite its tiny size, it can travel great distances and it is able to fly stationary as well as backwards. It provides one with encouragement to develop adaptability and resiliency, as well as to maintain an optimistic outlook.

Other symbolic meanings attributed to the hummingbird are independence, positivity, swiftness, and sensibility.

**Math Applications**

1. A hummingbird can flutter its wings up to 80 times per second. At this rate, how many times could it flutter its wings in one hour? Show your answer using a number greater than one and less than 10 that is multiplied by a power of 10.

2. A hummingbird's heart beats about 1300 times per minute. Write this number using a number greater than 1 and less than 10 multiplied by a power of 10, then raise the number to a power of two.

**Answers**

1. $80 \times 60 \times 60 = 288\,000$
   It flutters its wings up to $2.88 \times 10^5$ times per hour.

2. $1300 = 1.3 \times 10^3$
   $(1.3 \times 10^3)^2 = 1.3^2 \times 10^{2 \times 3} = 1.69 \times 10^6$

It is unlawful to photocopy or reproduce content without permission from Dynamic Classroom Inc.
This guide is licensed to the end user for PERSONAL use only. All rights reserved.

# ANSWERS TO EXERCISES AND UNIT TESTS

It is unlawful to photocopy or reproduce content without permission from Dynamic Classroom Inc.
This guide is licensed to the end user for PERSONAL use only. All rights reserved.

## UNIT 1

**Exercises 1.1** (page 7)

| | Rational/ Irrational | Reason |
|---|---|---|
| **1.** 0.013 | Rational | Can be written as 13/1000 |
| **2.** $5\frac{1}{2}$ | Rational | Can be written as 11/2 |
| **3.** 7.0900134... | Irrational | Decimal doesn't terminate or repeat |
| **4.** 0.666…. | Rational | Repeating decimal equal to $\frac{2}{3}$ |
| **5.** -10.001 | Rational | Can be written as $-\frac{10\,001}{1000}$ |
| **6.** $\sqrt{49}$ | Rational | Equal to 7 |
| **7.** 0.12231353… | Irrational | Decimal doesn't terminate or repeat |
| **8.** 0.212121… | Rational | Repeating decimal equal to $\frac{21}{99}$ |
| **9.** 210.013 | Rational | Terminating decimal |
| **10.** $\sqrt{8}$ | Irrational | Decimal value doesn't terminate or repeat 2.8284271… |
| **11.** -5.333… | Rational | Decimal repeats and can be written as $-\frac{16}{3}$ |
| **12.** 3.009 | Rational | Decimal terminates and can be written as 3009/1000 |
| **13.** $-345\frac{1}{3}$ | Rational | Can be written as $-\frac{1036}{3}$ |

| | Number | Set of Numbers | | | | |
|---|---|---|---|---|---|---|
| | | N | W | I | Ra | Ir |
| **14.** | 0.7 | | | | √ | |
| **15.** | -45 | | | √ | √ | |
| **16.** | $\frac{15}{7}$ | | | | √ | |
| **17.** | 0.13243… | | | | | √ |
| **18.** | $0.\overline{7}$ | | | | √ | |
| **19.** | 2 | √ | √ | √ | √ | |
| **20.** | $1\frac{5}{8}$ | | | | √ | |
| **21.** | -160 | | | √ | √ | |
| **22.** | 0 | | √ | √ | √ | |
| **23.** | $\sqrt{81}$ | √ | √ | √ | √ | |
| **24.** | 0.93 | | | | √ | |
| **25.** | $\sqrt{15}$ | | | | | √ |

**26.**

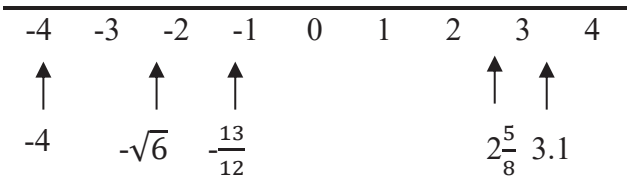


**27. a)** -5.70, -5.07, -0.57, -0.507
**b)** $-\frac{11}{3}$, -3.5, -3.4, 3.4 **c)** $-\frac{2}{3}$, -0.6, -0.4, $-\frac{3}{8}$
**28. a)** < **b)** = **c)** < **29. a)** $\frac{17}{100}$ **b)** $-\frac{5}{9}$ **c)** $-\frac{5}{3}$
**d)** $3\frac{7}{100} = \frac{307}{100}$ **30. a)** -0.6 (It is to the right of $-0.\overline{6}$ on the number line.) **b)** -0.25 **c)** $-\frac{2}{3}$ (change to $-\frac{10}{15}$ and $-\frac{12}{15}$) **31.** -3, -2, -1, 0
**32.** Rational; can be written as $\frac{2}{3}$
**33.** Rational; can be written as $\frac{111}{1000}$
**34.** Rational; can be written as 2 **35.** 18
**36.** $21\frac{1}{2}$

**Exercises 1.2** (page 15)
**1. a)** 3 **b)** 15 **c)** $\frac{5}{7}$ **d)** $\frac{9}{4}$ **e)** 0.9 **f)** 0.02
**2. a)** 2.6 **b)** 5.3 **c)** 8.4 **d)** 14.1 **3. a)** $x = \pm 6$
**b)** $x = \pm 7.1$ **c)** $x = \pm 0.9$ **d)** $x = \pm 0.25$
**e)** $x = \pm 200$ **4.** B, D, E **5. a)** ±9 **b)** ±7
**c)** ±0.3 **6. a)** 2.75 **b)** 11.38 **c)** 0.55
**7. a)** ±10.25 **b)** ±6.18 **c)** ±5.91 **d)** ±6.90
**8.** 7.42 cm **9. a)** 4.53 cm **b)** 0.57 m
**10.** 40.16 m **11. a)** 10.83 $cm^2$ **b.** 7.35 $cm^2$
**c)** 9.07 cm **12. a)** 942 $cm^3$ **b)** 1.82 cm

**Exercises 1.3** (page 23)
**1. a)** 8 **b)** 9 **c)** 64 **d)** 81 **e)** 25 **f)** 32 **g)** 216
**h)** 729 **i)** 125 **j)** 243 **2. a)** 25 **b)** 49 **c)** 16

It is unlawful to photocopy or reproduce content without permission from Dynamic Classroom Inc.
This guide is licensed to the end user for PERSONAL use only. All rights reserved.

# Resources from Dynamic Classroom

BC and Yukon

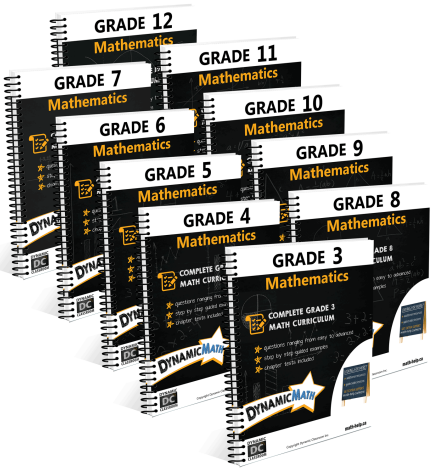


Order Books - https://www.math-help.ca/dynamic-math-store

Enhance learning and results!

| | |
|---|---|
| VIDEO | Dynamic Math Videos<br>Get Started with a free trial<br>https://www.math-help.ca/math-videos |

Coming Soon!

| **Grade 3** | **French Editions Gr 4 - 8** | **K to Grade 2** |
|---|---|---|
| Ontario | BC | BC |
| Grade 9 Ontario | AB/SK/MB | AB/SK/MB |
| | Atlantic Canada | Atlantic Canada |

Sign up for your free account! https://www.math-help.ca/free

www.ClassroomReady.com - Reading Comprehension

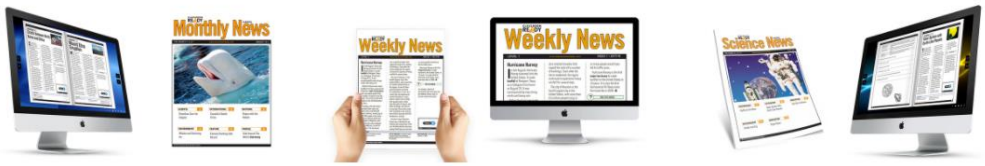


**Monthly News**

Available in both English and French for Grades 3-5, Grades 5-7, and Grades 8-10.

**Weekly News**

Available in English for Grades 5-7 and Grades 8-10.

**Science News**

Available in English for Grades 3-5, Grades 5-7, and Grades 8-10.

# Dynamic Math Resources

Dynamic Classroom has created resources that align with the provincial curriculum for Grades 3 to 12. The following resources are available in British Columbia.

## Math Workbooks

| ELEMENTARY |
| --- |
| Grade 3 Mathematics |
| Grade 4 Mathematics |
| Grade 5 Mathematics |
| Grade 6 Mathematics |
| Grade 7 Mathematics |

| HIGH SCHOOL |
| --- |
| Grade 8 Mathematics |
| Grade 9 Mathematics |
| Grade 10 Foundations and Pre-Calculus |
| Grade 11 Pre-Calculus |
| Grade 12 Pre-Calculus |

Orders can be placed online at www.dynamicmath.ca.

## Video Subscriptions

| | |
| --- | --- |
| Access to all videos for Grades 4-10 | Monthly - $9.95 per month |
| | 6 Months - $49.95 |
| | 12 Months - $79.95 |

Orders for videos can be placed online at www.dynamicmath.ca.

If you would like to order Dynamic Math resources for your school, please email us at:
**info@dynamic-classroom.ca**

# MORE THAN JUST A BOOK!

Guided video lessons that align directly with the curriculum. Learn more and gain access at: math-help.ca/videos

Extra content available online. Visit our website for all the resources and updates: math-help.ca/more

Students learn more and get better grades with the full Dynamic Math program. Get started today!

LEARN MORE » math-help.ca/more

*"My son would never have passed grade 10 without Dynamic Math. Thank you!*

*My daughter loves your math books because she can work through them on her own. We'll definitely be buying the next grade in the fall.*

*I was so happy to finally find a math workbook that was exactly what my son was doing in class."*

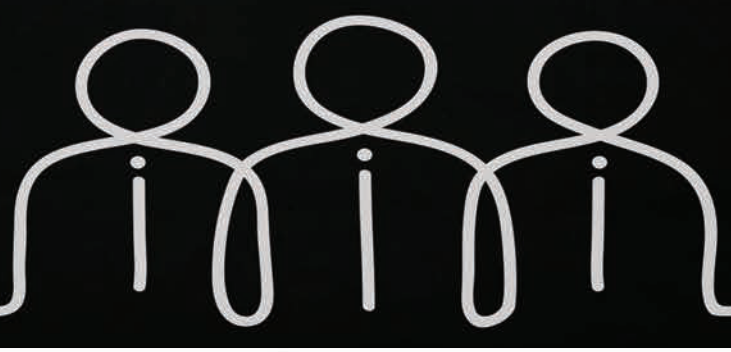

DYNAMIC DC CLASSROOM

BC Grade 9 Mathematics

SKU# 2894626

4 00028 94626 5

$34.95 CAD

ISBN 978-1-988243-14-6

9 781988 243146