How many?

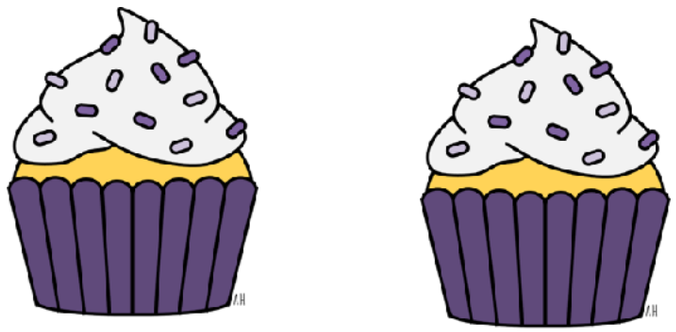

How many?

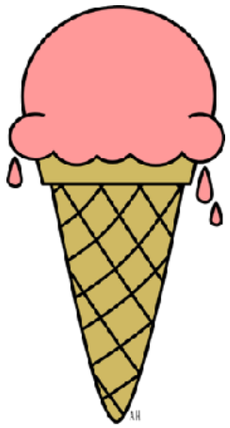

PREVIEW

How many?

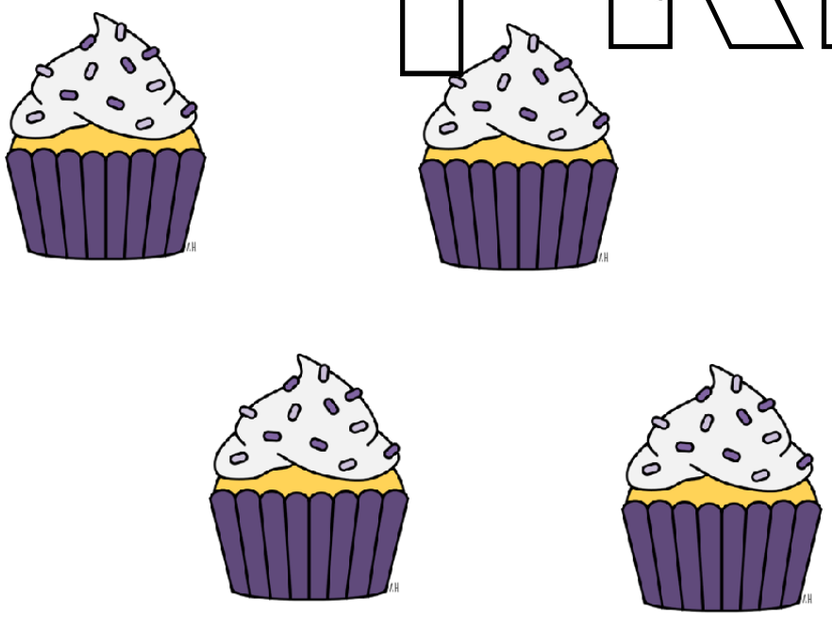

How many?

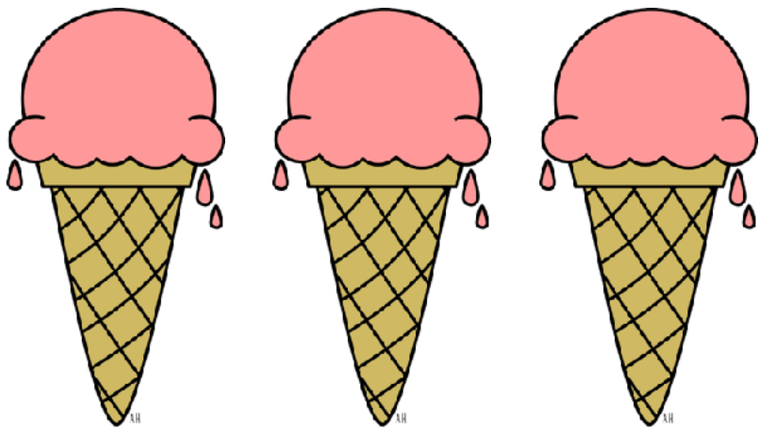

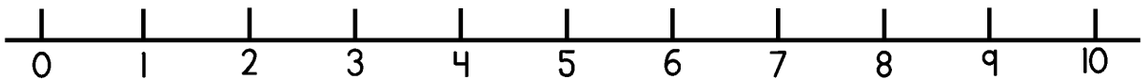

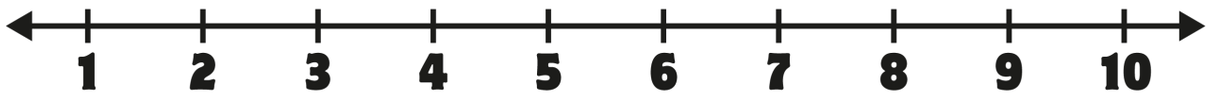

PREVIEW

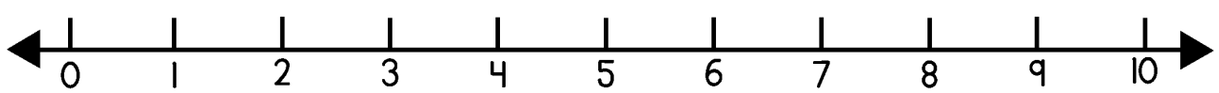

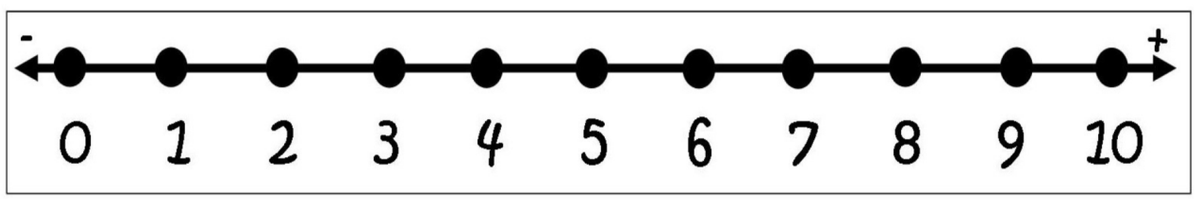

Name the numbers:

4	5	1	6	9
10	7	8	3	2

Name the numbers:

7	2	5	9	3
4	8	6	1	10

PREVIEW

Name the numbers:

3	7	1	6	10
9	8	2	5	4

Name the numbers:

5	2	7	9	1
3	6	4	10	8

5

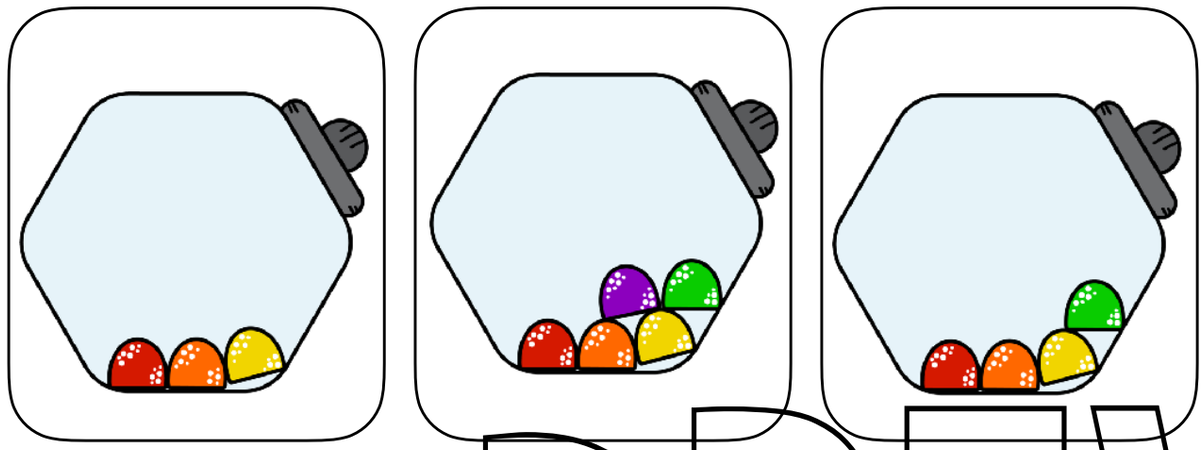

R8 (score I)

4

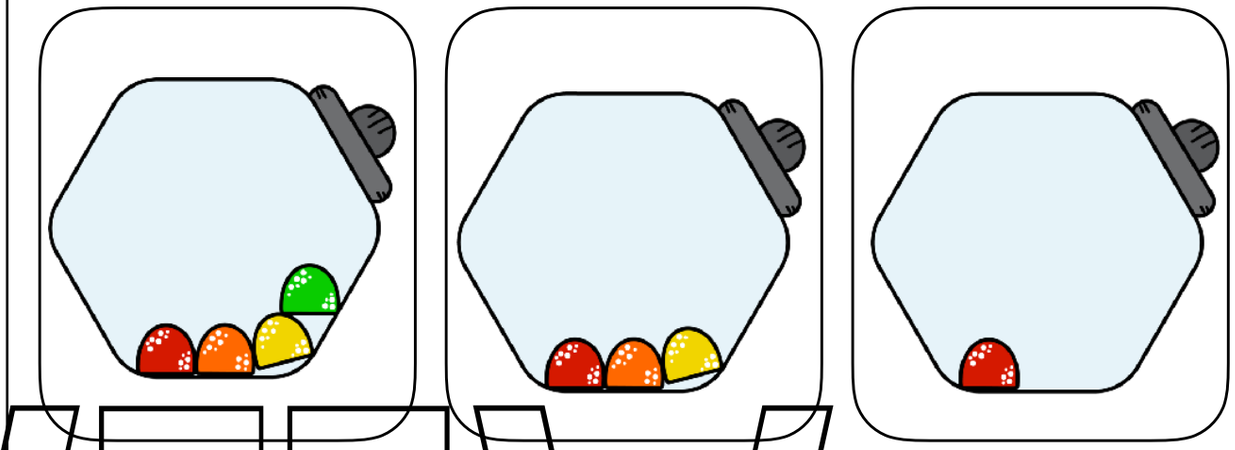

R8 (score I)

2

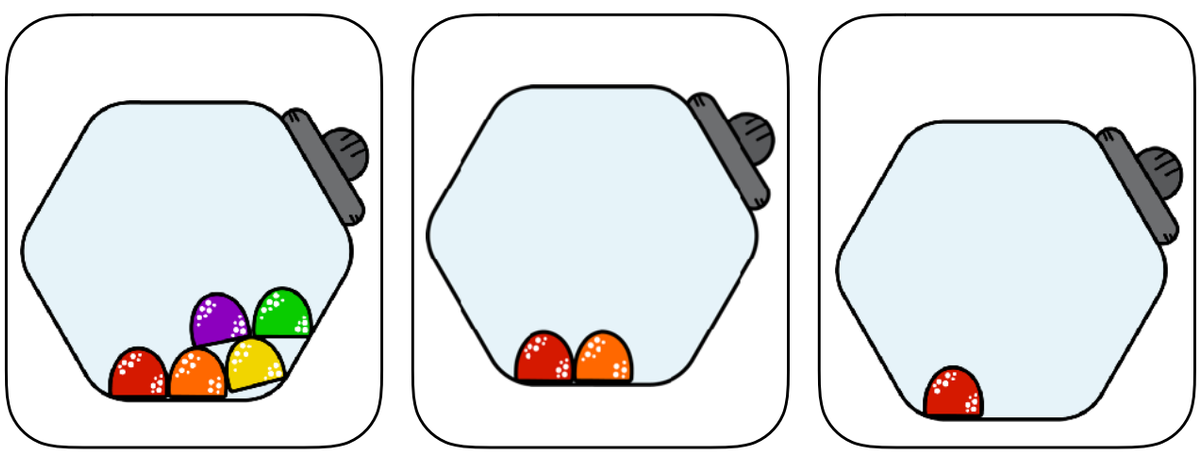

R8 (score I)

3

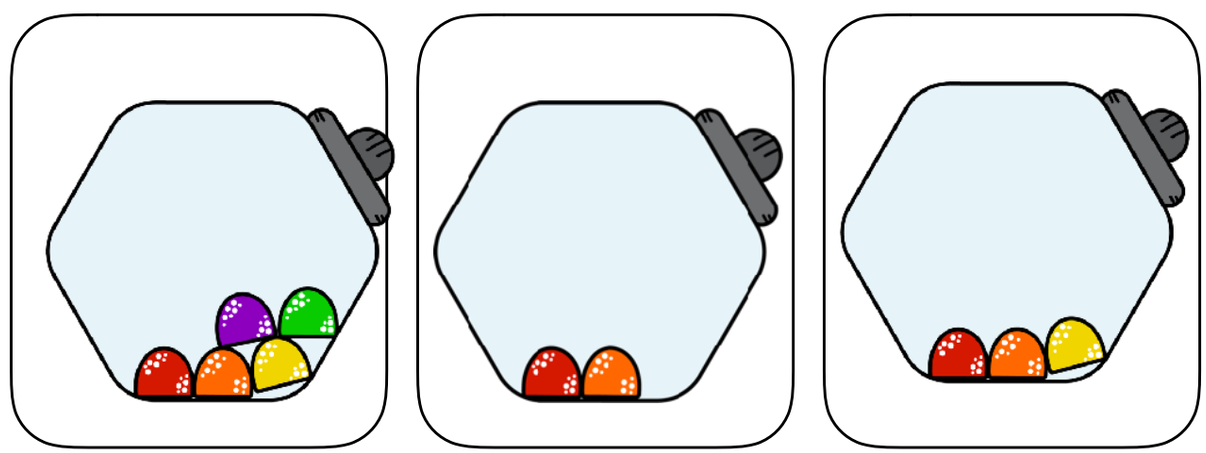

R8 (score I)

PREVIEW