VIKRAM

B

C-19

VIKRAM

GENERAL KNOWLEDGE

Question Papers

with Lesson Plan

CLASS - 1

Formative Assessment : I

Formative Assessment : II

Formative Assessment : III

Formative Assessment : IV

Summative Assessment : I

Summative Assessment : II

Summative Assessment : III

Total Pages : 32

Note : These Question Papers are meant for students, using Vikram Text Books and Summative Assessment Papers are also complement for schools. The price of Rs. 2/- against Formative Assessment Papers also charged nominally towards transportation and handling charges only and to avoid misusage/wastage.

Total : 1 Set **No. of Students : 1**

LESSON PLAN

CLASS : 1

	Months	Vikram General Knowledge Lessons
FA – I	June – July	Lessons : 1 – 5
FA – II	August	Lessons : 6 – 10
SA – I	September	Lessons : 1 – 14
FA – III	October – November	Lessons : 15 – 24
SA – II	December	Lessons : 1 – 28
FA – IV	January – February	Lessons : 29 – 38
	March	Revision
SA – III	April	Lessons : 1 – 43

C - 19

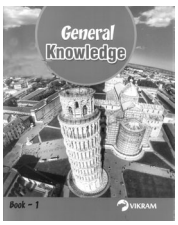

Vikram
Text Book - 1

FORMATIVE ASSESSMENT - I

Class - 1 :: Vikram General Knowledge

Syllabus :
Text Book : (1 to 5 Lessons)
Page No's : 7 - 11

25

Time : 1 Hour | Max.Marks: 25

Name : | Section : | Roll No.

A. Find the missing words to complete their names by help of pictures given below. [5 × 1 = 5 M]

1
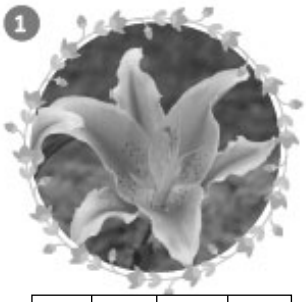

L		L	

2
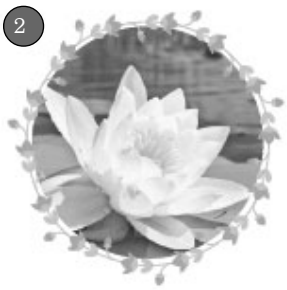

L	O		U	

3
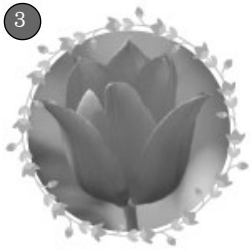

T		L		P

4
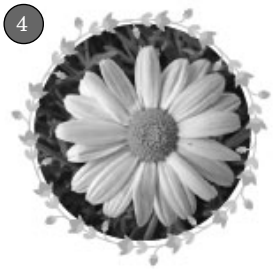

D	A		S	

5
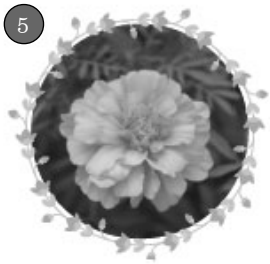

M	A			G			D

B. Look at the pictures and read their uses to identify these commonly used medicinal plants. You may take help from help box. [5 × 1 = 5 M]

Help Box : Amla, Garlic, Ginger, Aloe Vera, Basil

1.

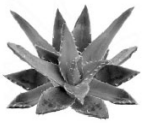

Its green leaves contain aloe gel. _____

2.

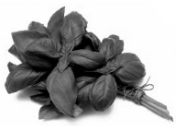

It helps in purifying blood. _____

3.

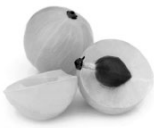

A very rich source of Vitamin C, iron and calcium, it is a health treasure. _____

4.

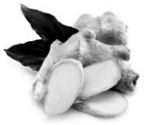

It has a long history of use for relieving digestive problems such as nausea, loss of appetite, motion sickness and pain.

5.

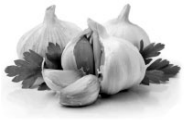

It is used for many conditions related to the heart and blood system.

C. Look at the pictures, read the hints and tick (✓) the correct answers.[5 × 1 = 5 M]

1.

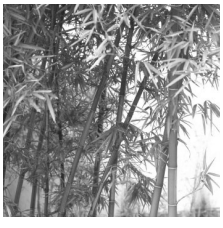

I am used to make a flute.

   a. Bamboo ☐

   b. Pine ☐

   c. Deodar ☐

2.

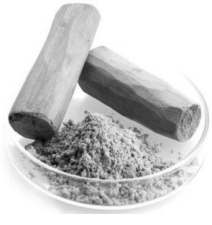

I am used for making perfume.

   a. Mango ☐

   b. Neem ☐

   c. Sandalwood ☐

3.

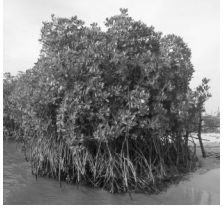

I am used as a fuel.

   a. Sheesham ☐

   b. Mangrove ☐

   c. Sal ☐

4.

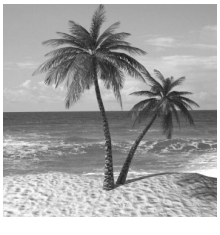

You get dates from me.

   a. Sundari tree ☐

   b. Palm tree ☐

   c. Semul tree ☐

5.

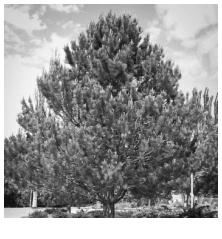

My wood is used for making furniture.

   a. Pine ☐

   b. Palm ☐

   c. Coconut ☐

D. Look at the pictures and name them. You can take the Help Box. [6 × 1 = 6 M]

Help Box : Broccoli, Corn, Radish, Potato, Onion, Carrot

1. 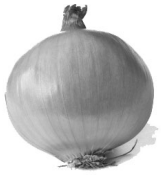

_____

2. 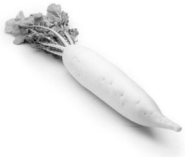

_____

3. 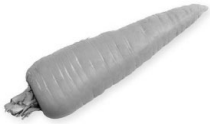

_____

4. 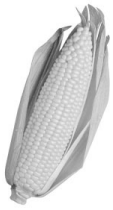

_____

5. 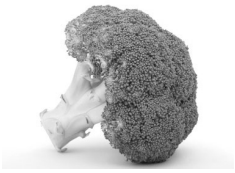

_____

E. Look at the pictures and name them. You may take help from the help box.

[4 × 1 = 4 M]

Help Box : Neem tree, Peepal tree, Banyan tree, Oak tree

1. 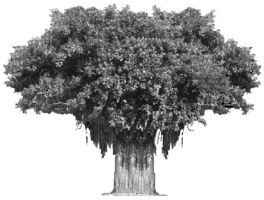

_____

2. 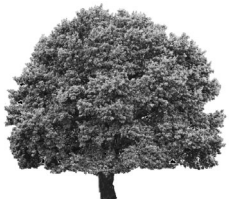

_____

3. 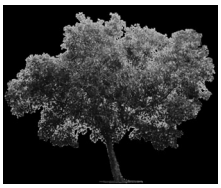

_____

4. 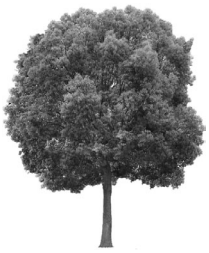

_____

❖❖❖❖❖

C - 19

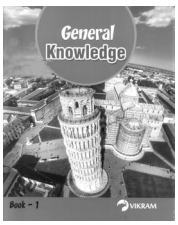

Vikram
Text Book - 1

FORMATIVE ASSESSMENT - II

Class - 1 :: Vikram General Knowledge

Syllabus :
Text Book : (6 to 10 Lessons)
Page No's : 12 - 17

25

Time : 1 Hour | Max.Marks: 25

Name : | Section : | Roll No.

A. Look at the pictures and read the clues to identify them. You can take help from help box. [6 × 1 = 6 M]

Help Box : Parrot, Peacock, Pigeon, Ostrich, Owl, wood pecker

1.

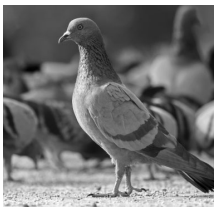

Symbol of Peace

_____

2.

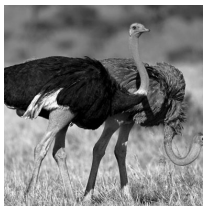

World Largest Bird

_____

3.

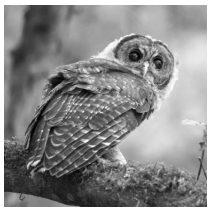

Best Night Vision Bird

_____

4.

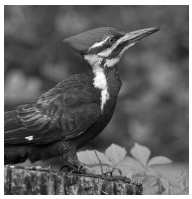

Pointed Beak

_____

5.

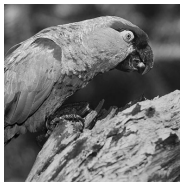

Green Chilli Lover

_____

6.

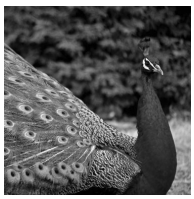

National Bird

_____

B. Match the animals with their homes. [5 × 1 = 5 M]

a)

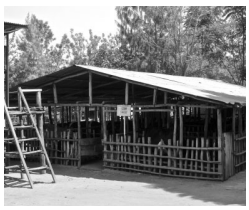

b)

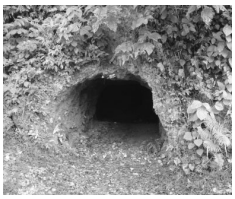

c)

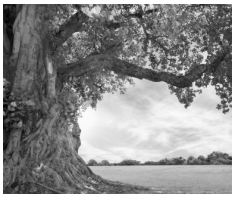

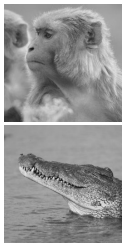

d)

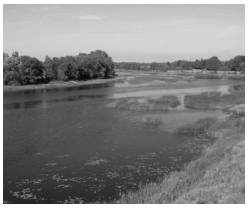

e)

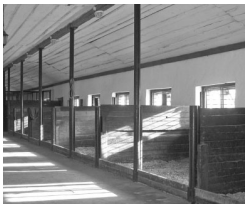

C. Unscramble the letters to name them with the help of provided pictures.

[5 × 1 = 5 M]

1. 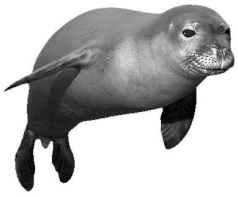

ALSE _____

2. 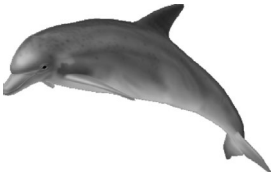

PLDOINH _____

3. 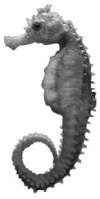

ESAROHES _____

4. 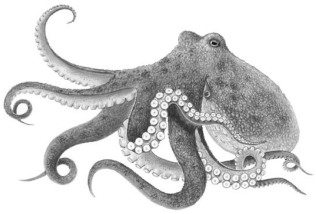

SCTOPOU _____

5. 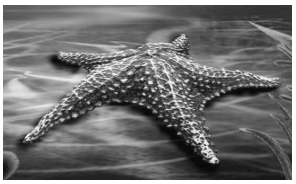

RSAT SIFH _____

D. Look at the pictures of roses and match them with their meaning. [4 × 1 = 4 M]

1. 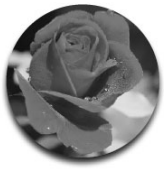

a. Purity

2. 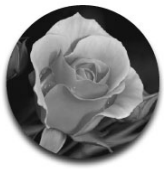

b. Friendship

3. 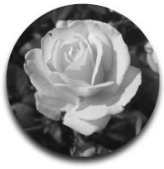

c. Love

4. 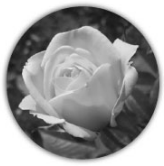

d. Thank you

E. Fill in the missing letters to complete the names of these animals. [5 × 1 = 5 M]

1. 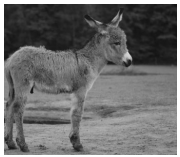

D		N		E	

2. 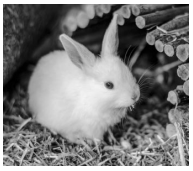

R		B		I	

3. 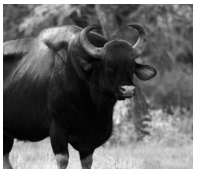

B		L	

4. 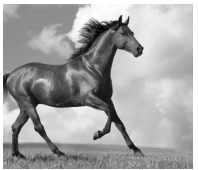

H		R		E

5. 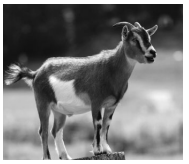

G		A	

C - 19

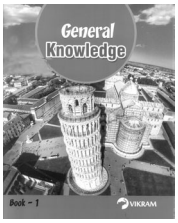

Vikram
Text Book - 1

FORMATIVE ASSESSMENT - III

Class - 1 :: Vikram General Knowledge

Syllabus :
Text Book : (15 to 24 Lessons)
Page No's : 22 - 34

25

Time : 1 Hour | Max.Marks: 25

Name : | Section : | Roll No.

A. Identify the pictures of some famous persons of India and name them. You may take help from help box. [4 × 1 = 4 M]

Help Box : Virat Kohli, Kalpana Chawla, Lata Mangeshkar, Sardar Singh

1. 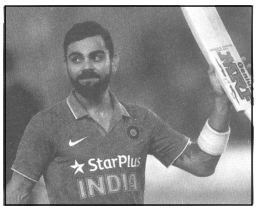

2. 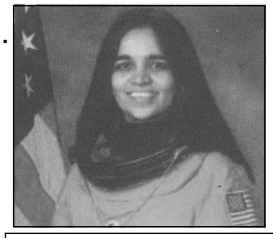

3. 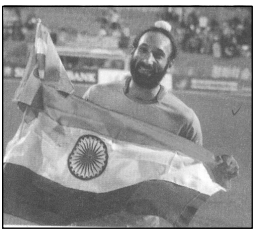

4. 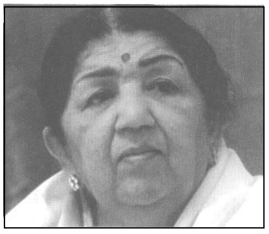

_____ _____ _____ _____

B. Look at the pictures and read the clues to identify these Indians. You can take help from help box. [4 × 1 = 4 M]

Help Box : Rabindranath Tagore, A.P.J. Abdul Kalam, Mahatma Gandhi, Indira Gandhi

1. 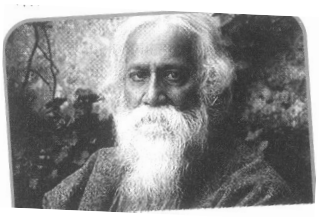

He wrote our National Anthem Jana-Gana-Mana.

_____

2. 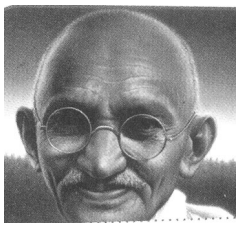

He is recognized as the Father of our country.

_____

3. 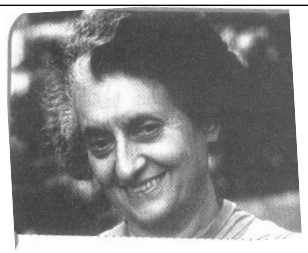

She was the first woman prime minister of India

_____

4. 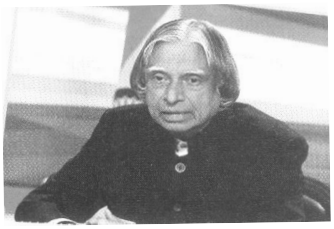

He was a scientist and writer. He was also the president of our country.

_____

C. **Write the names of the famous places in the world. You can take help from the help box.** **[5 × 1 = 5 M]**

Help Box : **Eiffel Tower, Niagara Water Falls, Great Pyramids, Statue of Liberty, Opera House**

1. 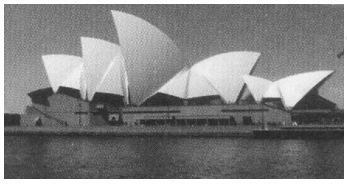

Country - Australia

Place - _____

2. 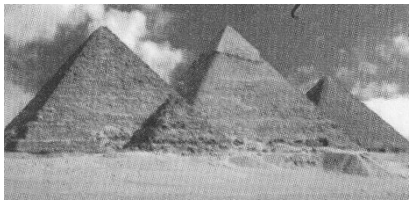

Country - Egypt

Place - _____

3. 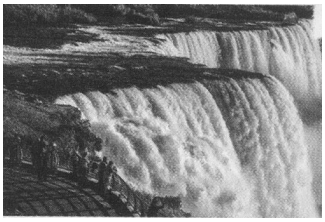

Country - United States

Place - _____

4. 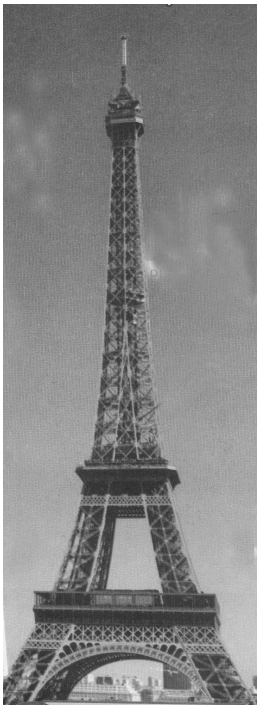

Country - France

Place - _____

5. 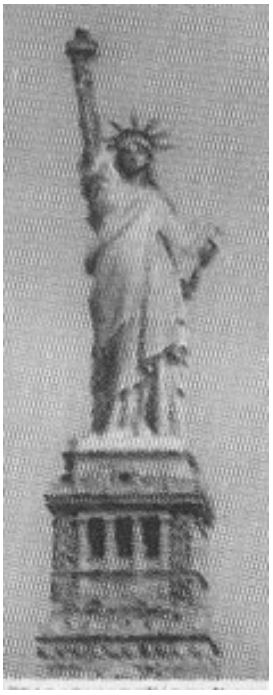

Country - USA

Place - _____

D. Match the name of countries with their respective picture. **[6 × ½ = 3 M]**

a. 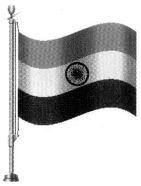

b. 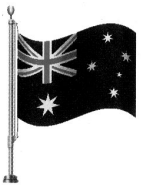

c. 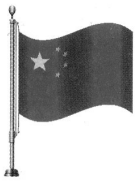

1. China
2. India
3. Australia
4. Japan
5. Italy
6. France

d. 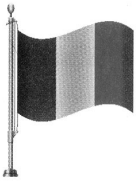

e. 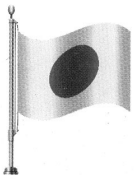

f. 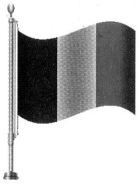

E. Look at the picture of wonders and write their names. You can take help from the help box. **[4 × 1 = 4 M]**

Help Box: Cristo Rendentor, Leaning Tower of Pisa, Great Wall of China, Taj Mahal.

1. 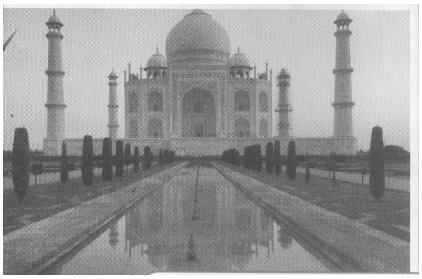

_____

2. 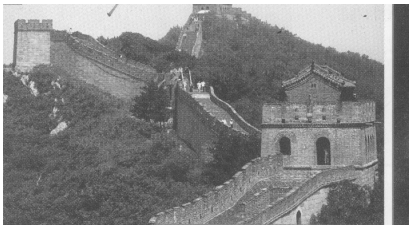

_____

3. 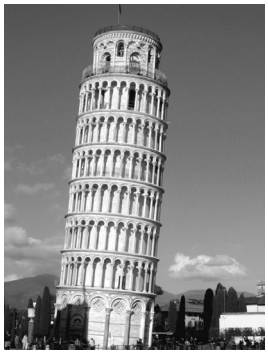

_____

4. 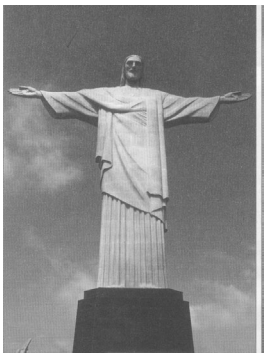

_____

F. Look at these pictures of your favourite stories. Write their names using the Help Box. **[5 × 1 = 5 M]**

Help Box: **Cinderella, Pinocchio, Blue Jackal, Little Red Riding Hood, Snow White and the Seven Dwarfs.**

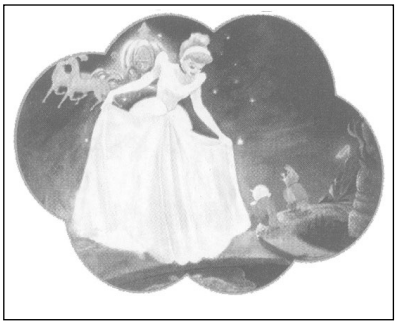

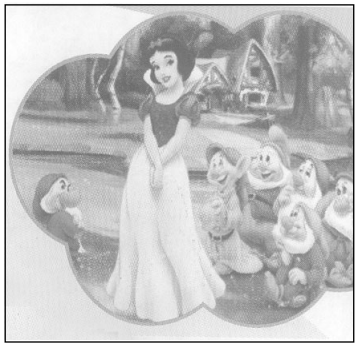

1. _____

2. _____

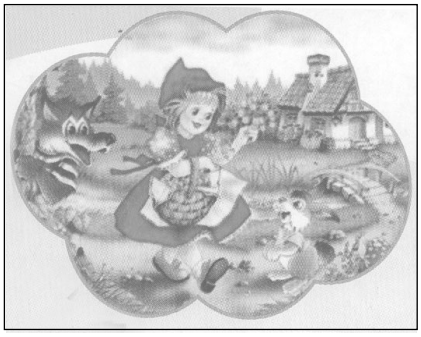

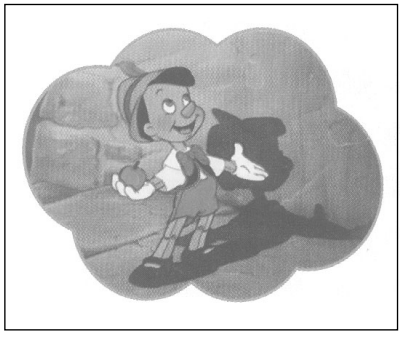

3. _____

4. _____

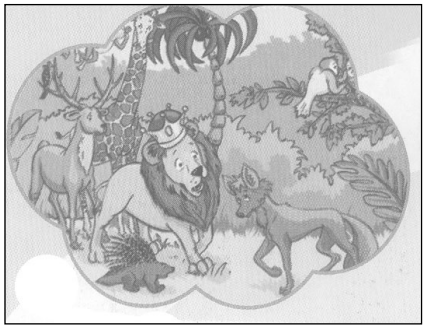

5. _____

❖ ❖ ❖ ❖ ❖

C - 19

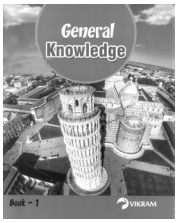

Vikram
Text Book - 1

FORMATIVE ASSESSMENT - IV

Class - 1 :: Vikram General Knowledge

Syllabus :
Text Book : (29 to 38 Lessons)
Page No.'s : 41 - 52

25

Time : 1 Hour **Max.Marks: 25**

Name : **Section :** **Roll No.**

A. Match the parts of computer with their uses and name them. You can use helpbox.

[5 × 1 = 5 M]

Help Box : Monitor, Joystick, Mouse, Printer, Keyboard

1. 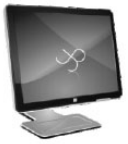 _____ We see pictures / writing on it.

2. 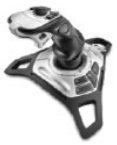 _____ It helps to playing games.

3. 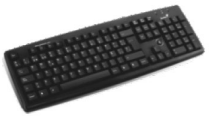 _____ It helps to input the data.

4. 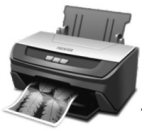 _____ It gives us the printouts of data.

5. 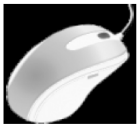 _____ It controls the movement of cursor.

B. These machines helps us to do many things. Can you name them ? You can use Help Box. **[6 × 1 = 6 M]**

Help Box : Mobile, Watch, AC, Television, Washing Machine, Camera

1. 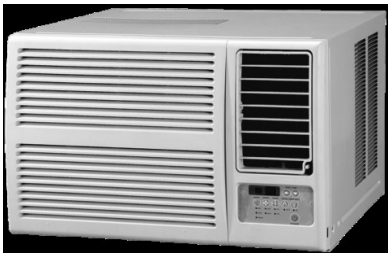

_____

2. 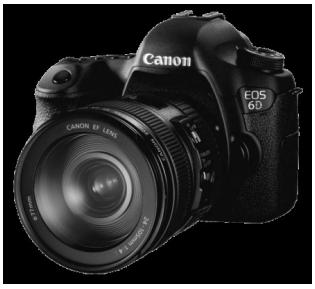

_____

3. 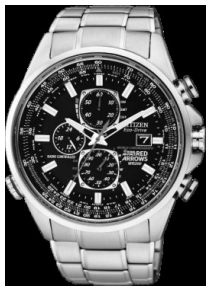

_____

4. 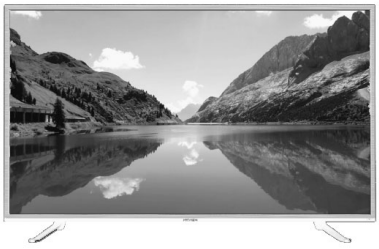

_____

5. 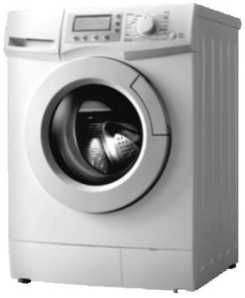

_____

6. 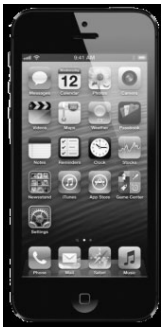

_____

C. Look at the pictures and write the name of folk dances using Help Box.

[4 × 1 = 4 M]

Help Box : Bhangra, Ghoomar, Garba, Bihu

1. 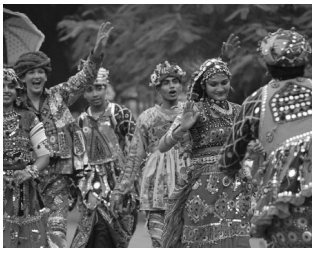

Gujarat : _____

2. 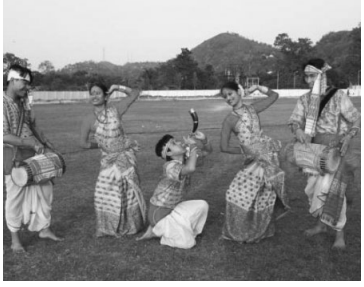

Assam : _____

3. 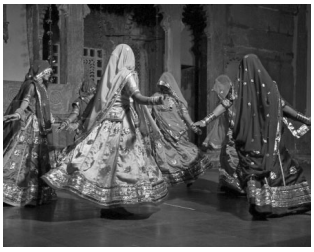

Rajasthan : _____

4. 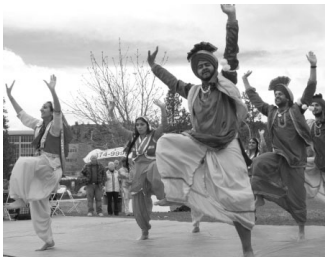

Punjab : _____

D. Name the game equipment and the games played with them. You can use Help Box. **[5 × 1 = 5 M]**

Help Box : Paddle, Bat, Foot ball, Skate, Shuttle Cock.

1. 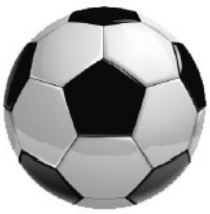

Game : Football

Equipment : _____

2. 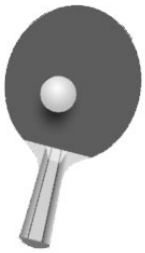

Game :Table Tennis

Equipment: _____

3. 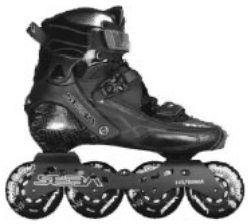

Game : Skating

Equipment :_____

4. 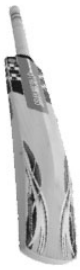

Game :Cricket

Equipment : _____

5. 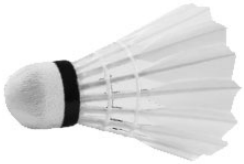

Game : Badminton

Equipment:_____

E. Test your Calender Knowledge by completing the following. **[5 × 1 = 5 M]**

Help Box : 7, 4, 12, 28 or 29, 30

1. A week has _____ days.
2. There are _____ weeks in a month.
3. There are _____ days in the month of February.
4. A month has generally _____ days.
5. There are _____ months in a year.

❖ ❖ ❖ ❖ ❖

C - 19

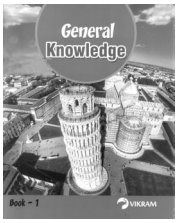

Vikram
Text Book - 1

SUMMATIVE ASSESSMENT - I

Class - 1 :: Vikram General Knowledge

Syllabus :
Text Book : (1 to 14 Lessons)
Page No's : 7 - 21

50

Time : 2½ Hours | Max.Marks: 50

Name : | Section : | Roll No.

A. Look at the pictures and name them. You can take help from help box.

[6 ×1 = 6 M]

Help Box : Cabbage, Radish, Broccoli, Beans, Tomato, Onion

1. 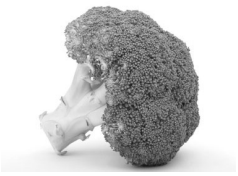

_____

2. 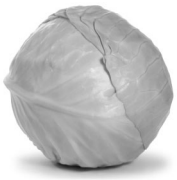

_____

3. 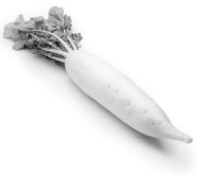

_____

4. 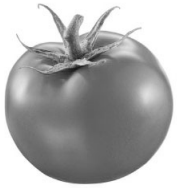

_____

5. 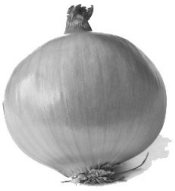

_____

6. 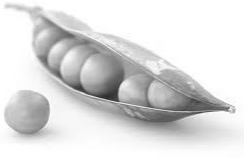

_____

B. Look at the pictures and name them. You can take the help from help box.

[6 × 1 = 6 M]

Help Box : Zebra, Giraffe, Cheetah, Kangaroo, Lion, Fox

1. 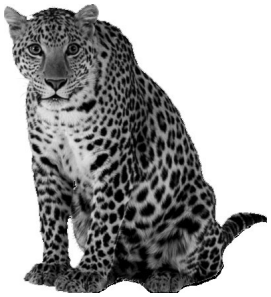

_____

2. 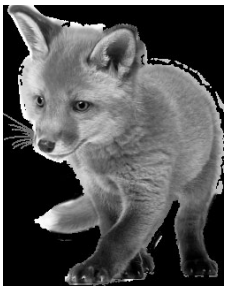

_____

3. 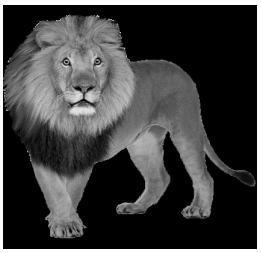

_____

4. 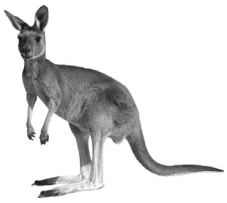

5. 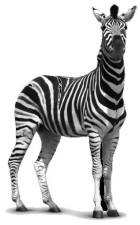

6. 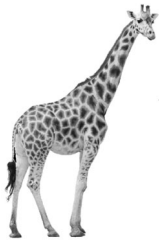

_____ _____ _____

C. Here are some information about national symbols of our country. Name them by using the help box. [6 × 1 = 6 M]

Help Box : Hockey, Banyan, Delhi, Bengal Tiger, Peacock, Lotus

National Game

1. 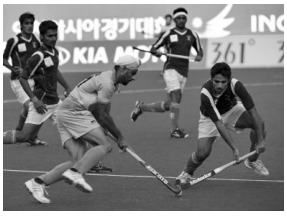

_____

National Bird

2. 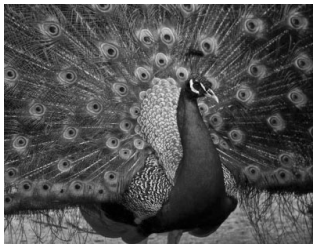

_____

Capital

3. 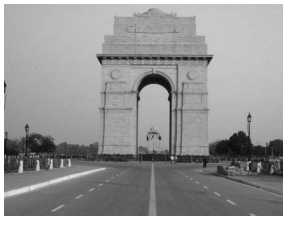

_____

National Flower

4. 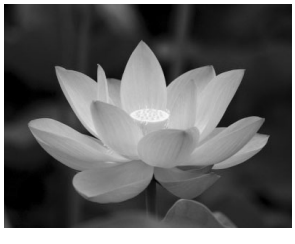

_____

National Tree

5. 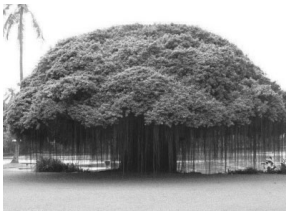

_____

National Animal

6. 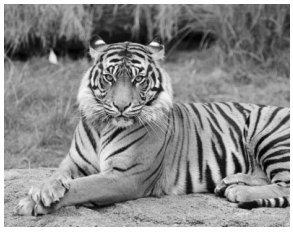

_____

D. Look at the pictures and read their uses to identify these commonly used medicinal plants. You can use help box. [5 × 1 = 5 M]

Help Box : Amla, Basil, Ginger, Mint, Aloe Vera

1.

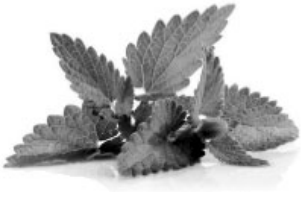

Beneficial for asthma patients.

_____

2.

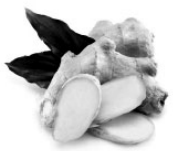

It has a long history of use for relieving digestive problems such as nausea, loss of appetite, motion sickness and pain.

_____

3.

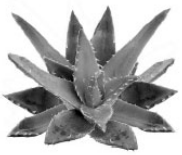

Its green leaves contain aloe gel.

_____

4.

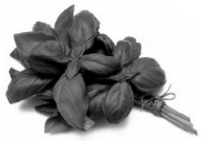

It helps in purifying blood.

_____

5.

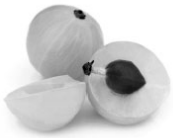

A very rich source of Vitamin C, iron and calcium, it is a health treasure.

_____

E. Look at the pictures and name them. You may take help box. [4 × 1 = 4 M]

Help Box : Coconut tree, Mango tree, Peepal tree, Neem tree

1. 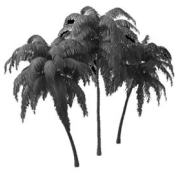

_____

2. 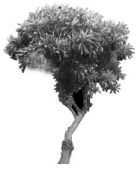

_____

3. 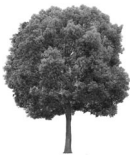

_____

4. 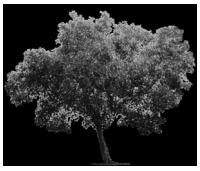

_____

F. Look at the pictures, read the hints and tick (✓) the correct answers.[5 × 1 =5M]

1. My wood is used for making furniture. 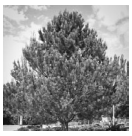

a. Pine ☐ b. Palm ☐ c. Coconut ☐

2. I am used for making perfume. 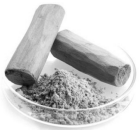

a. Mango ☐ b. Neem ☐ c. Sandal Wood ☐

3. You get dates from me. 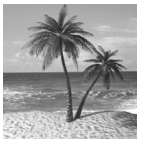

a. Sundari tree ☐ b. Palm tree ☐ c. Semul tree ☐

4. I am used as a fuel. 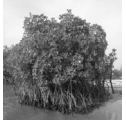

a. Sheesham ☐ b. Mangrove ☐ c. Sal ☐

5. I am used to make a flute. 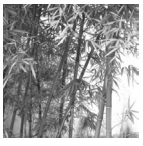

a. Bamboo ☐ b. Pine ☐ c. Deodar ☐

G. Match the animals with their homes. **[6 × 1 = 6 M]**

a) 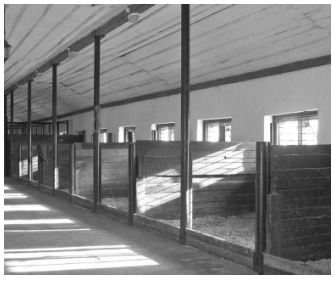

b) 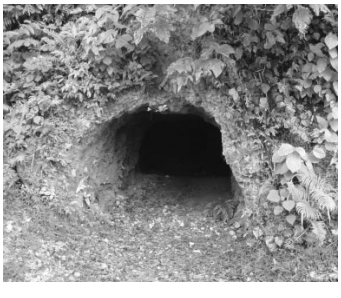

c) 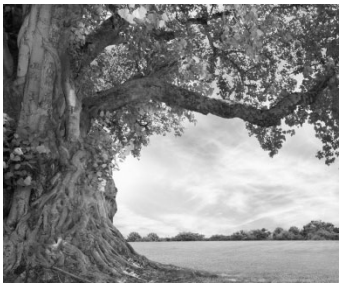

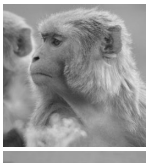

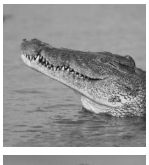

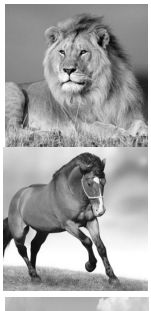

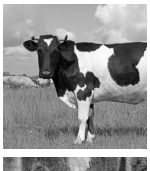

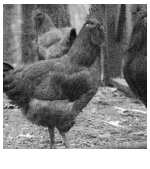

d) 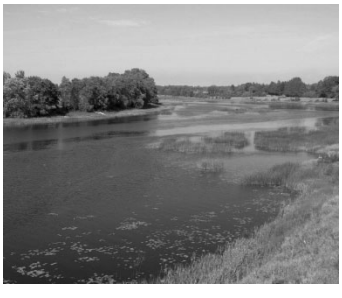

e) 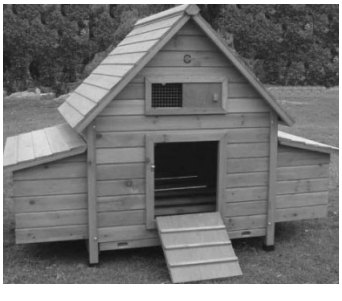

f) 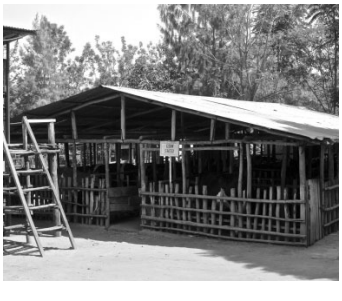

H. Look at the pictures of roses and match them with their meaning. [4 × 1 = 4 M]

1. 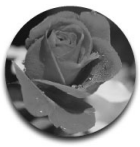

2. 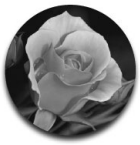

3. 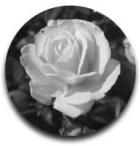

4. 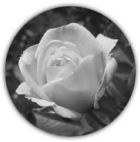

a. Purity

b. Friendship

c. Love

d. Thank You

I. Look at the pictures and read the clues to identify us. You may take help from the Help Box. [4 × 1 = 4 M]

Wood Pecker, Parrot, Owl, Peacock

1.

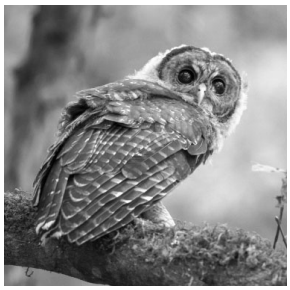

Best Night Vision Bird

_____

2.

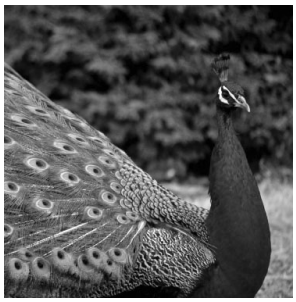

National Bird

_____

3.

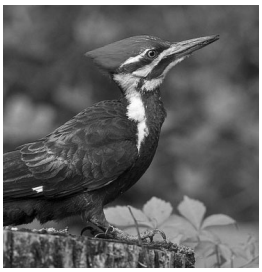

Pointed Beak

_____

4.

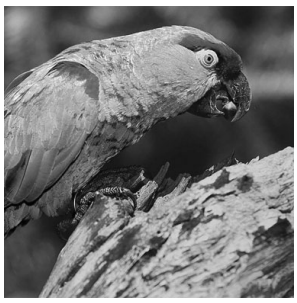

Green Chilli Lover

_____

J. Look at the pictures and name them. You can use help box. **[4 × 1 = 4 M]**

Help Box : Rajendra Prasad, Ram Nath Kovind, Pranab Mukherjee, A.P.J. Abdul Kalam

1. 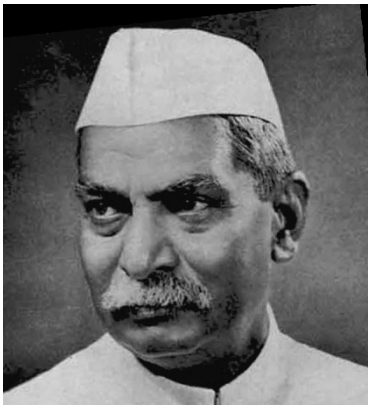

_____

2. 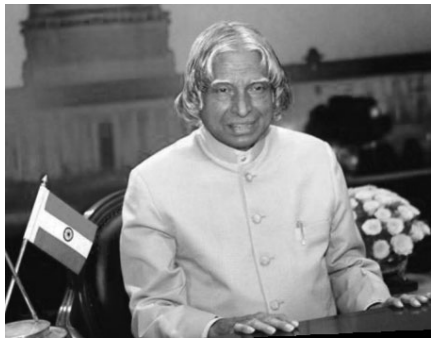

_____

3. 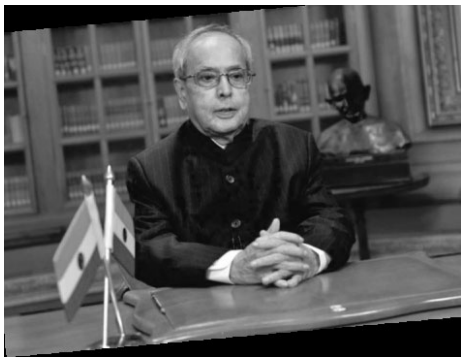

_____

4. 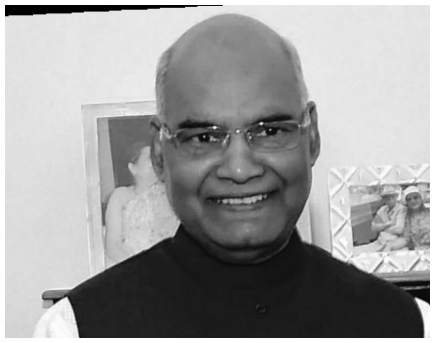

_____

❖ ❖ ❖ ❖ ❖

C - 19

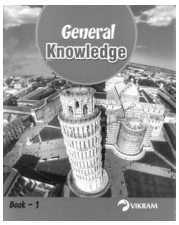

Vikram
Text Book - 1

SUMMATIVE ASSESSMENT - II

Class - 1 :: Vikram General Knowledge

Syllabus :
Text Book : (1 to 28 Lessons)
Page No's : 7 - 40

50

Time : 2½ Hours Max.Marks: 50

Name : Section : Roll No.

A. Read the clues and look at the pictures to name them. You can take help from help box. [4 × 1 = 4 M]

Help Box : Air Pollution, Water Pollution, Noise Pollution, Land Pollution

1. 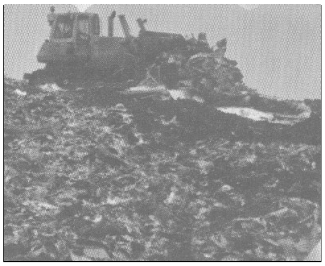

The cause of this pollution is throwing polythene bags here and there. _____

2. 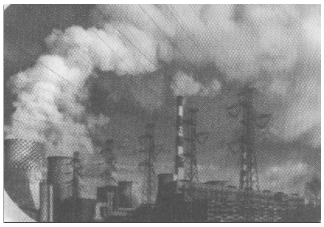

The cause of this pollution is smoke coming from factories in the air. _____

3. 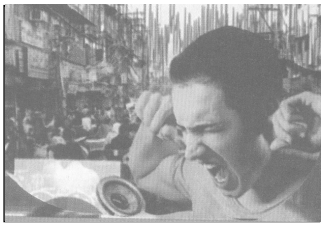

The cause of this pollution is loud sound of traffic and music systems.

_____

4. 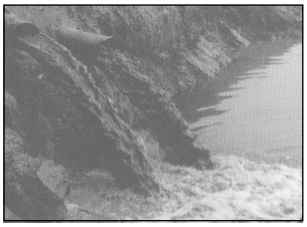

The cause of this pollution is throwing garbage in rivers.

_____

B. It's Seaside pictures.These things begin with the letter 'S'. Write the names of these things. [6 × 1 = 6 M]

1. 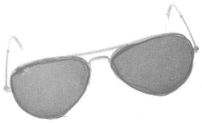

2. 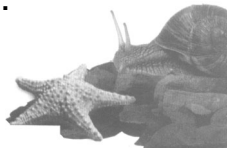

3. 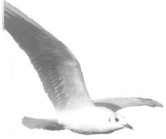

4. 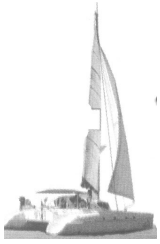

5. 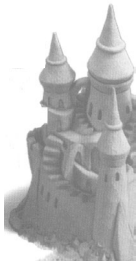

6. 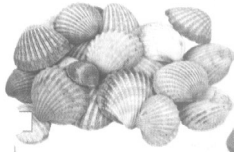

C. **Look at these pictures of your favourite stories. Write their names using the Help Box.** **[6 × 1 = 6 M]**

Help Box : The Turtle that fall off the stick, Goldilocks and the Three Bears, Snow White and The Seven Dwarfs, Cinderella, Pinocchio, Blue Jackal

1. 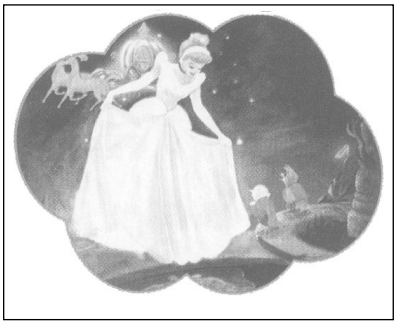

2. 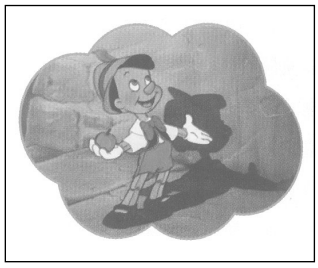

3. 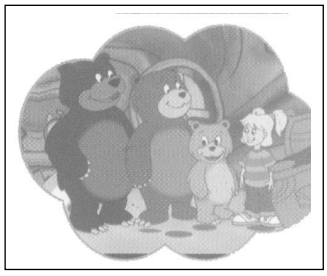

4. 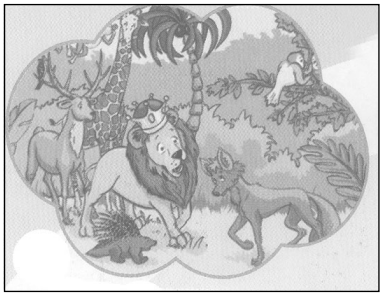

5. 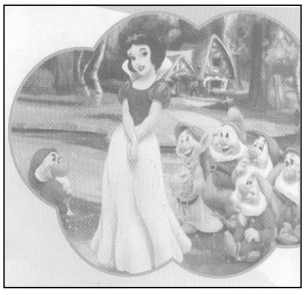

6. 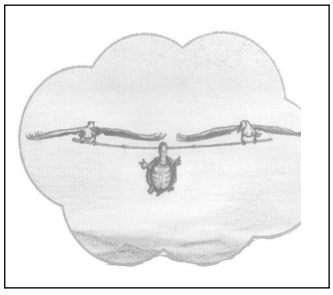

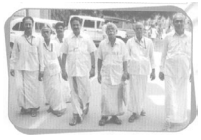

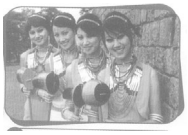

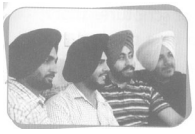

D. **Look at the pictures and write the languages to their related states. You can take help from the Help Box.** **[5 × 1 = 5 M]**

Help Box : Gujarati, Malayalam, Oriya, Tamil, Punjabi

1. _____ 2. _____ 3. _____

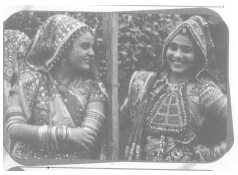

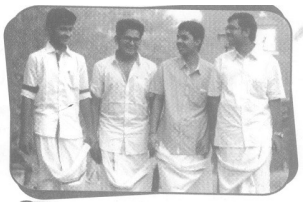

4. _____ 5. _____

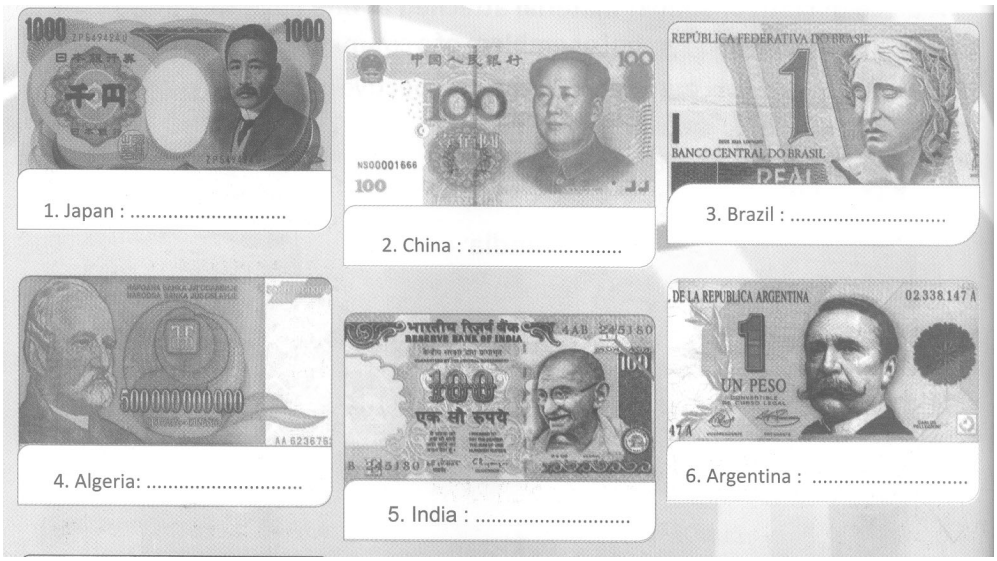

E. Look at the pictures, read the country name then specify the currency name. With the help of Help Box. [7 × 1 = 7 M]

Help Box : Euro, Rupee, Peso, Real, Yuan, Yen, Dinar

1. Japan : .....
2. China : .....
3. Brazil : .....
4. Algeria: .....
5. India : .....
6. Argentina : .....

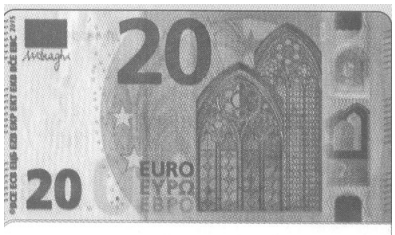

7. Europe : .....

F. Look at the pictures and read the clue to find this names. you may take help from Help Box. [4 × 1 = 4 M]

Help Box : Martin Luther King, George Washington, Nelson Mandela, Margaret Thatcher

1. 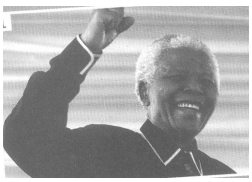

He became the President of South Africa. He received the Nobel Prize for Peace. _____

2. 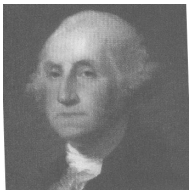

He was the first President of the United States of America.

_____

3. 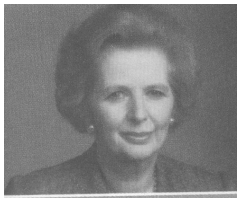

She known as the Iron lady, was the first woman is Europe to become the Prime Minister of a Country.

_____

4. 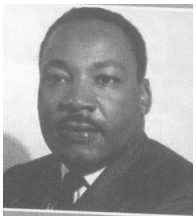

He fought for the rights of the African, American people in the United States of America.

_____

G. Write the name of the famous places in the world. You may take help from Help Box. **[4 × 1 = 4 M]**

Help Box : Eiffel Tower, Niagara Fall, Great Pyramids, Opera House

1. 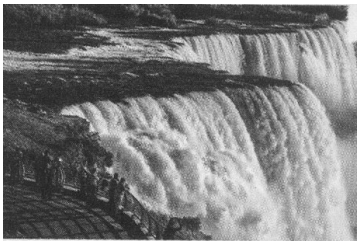

Country - United States

Place - _____

2. 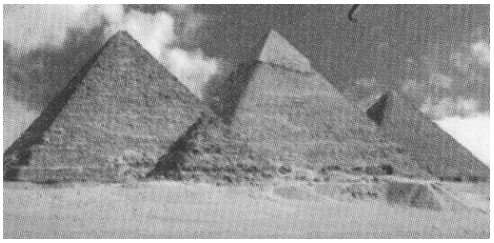

Country - Egypt

Place - _____

3. 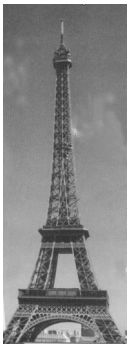

Country - France

Place - _____

4. 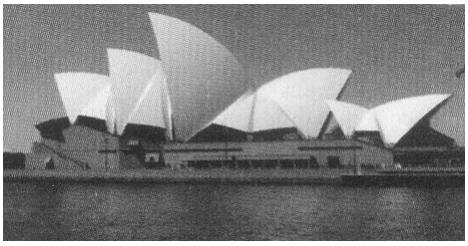

Country - Australia

Place - _____

H. Look at the pictures, read the hints and tick (✓) the correct answers.

[5 × 1 = 5M]

1.

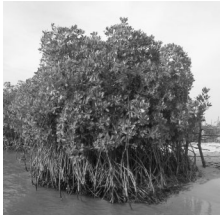

I am used as a fuel.

   a. Sheesham ☐

   b. Mangrove ☐

   c. Sal ☐

2.

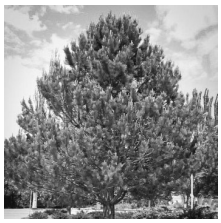

My wood is used for making furniture.

   a. Pine ☐

   b. Palm ☐

   c. Coconut` ☐

3.

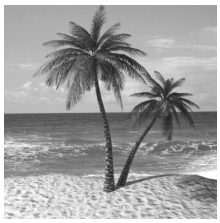

You get dates from me.

   a. Sundari tree ☐

   b. Palm tree ☐

   c. Semul tree ☐

4.

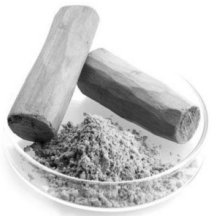

I am used for making perfume.

   a. Mango ☐

   b. Neem ☐

   c. Sandal wood ☐

5.

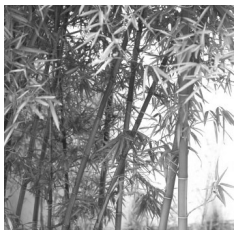

I am used to make a flute.

   a. Bamboo ☐

   b. Pine ☐

   c. Deodar ☐

I. Look at the pictures and name them. You can take help from Help Box.

[5 × 1 = 5M]

Help Box : Cheetah, Giraffe, Kangaroo, Panda, Zebra

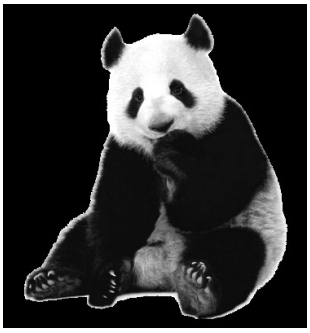

1 _____

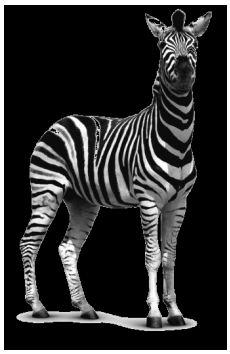

2 _____

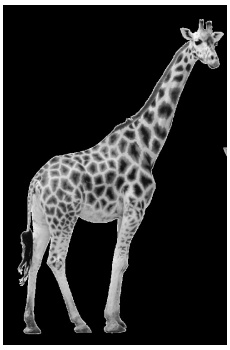

3 _____

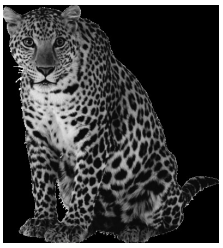

4 _____

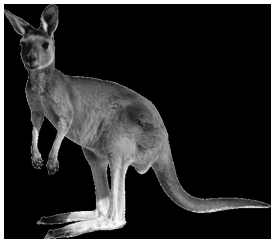

5 _____

J. Fill in the missing letters to complete the names of these animals. [8 × ½ = 4 M]

1. 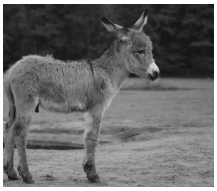

D		N		E	

2. 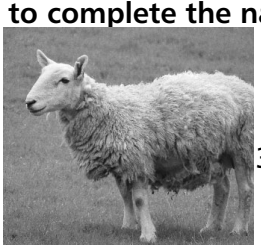

S		E		P

3. 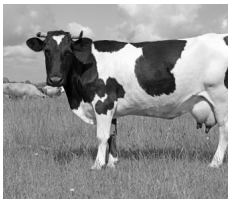

C	O	

4. 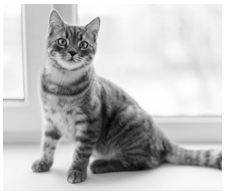

C		T

5. 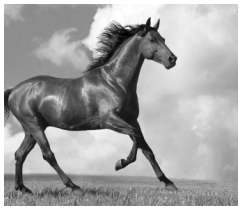

H		R		E

6. 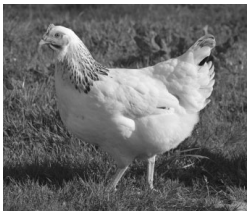

	E	N

7. 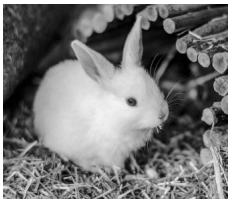

R		B		I	

8. 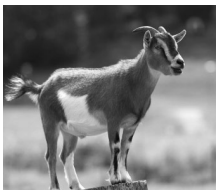

G		A	

C - 19

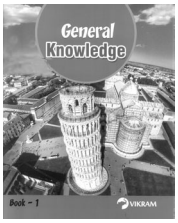

Vikram
Text Book - 1

SUMMATIVE ASSESSMENT - III

Class - 1 :: Vikram General Knowledge

Syllabus :
Text Book : (1 to 43 Lessons)
Page No's : 7 - 48

50

Time : 2½ Hours **Max.Marks: 50**

Name : **Section :** **Roll No.**

A. Read the clues to iden ..... tify my name. You can take help of the pictures. **[5 × 1 = 5 M]**

1.

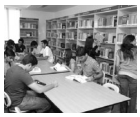

Find me ! I am the building with books stories who am I ?

_____

2.

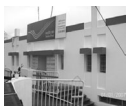

Find me ! I start with 'P' and end with 'E', but I have thousands of letters. Who am I ?

_____

3.

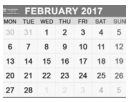

I have 28 days in a month. Which month I am ?

_____

4.

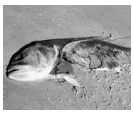

There is a kind of fish that can never swim. What is that ?

_____

5.

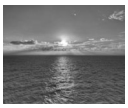

I am the biggest alphabet, as I contain the most water. Who am I ?

_____

B. Look at the pictures and write the correct names of the weather. You may take help from help box. **[7 × 1 = 7 M]**

Help Box : Rainy, Cold day, Stormy, Windy, Sunny, Snowy, Cloudy

1. 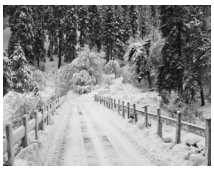

_____

2. 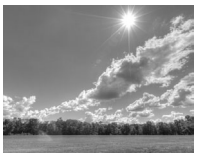

_____

3. 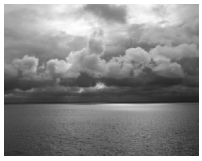

_____

4. 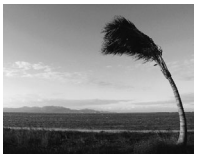

_____

5. 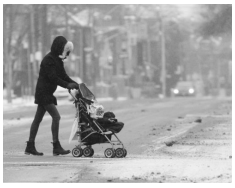

_____

6. 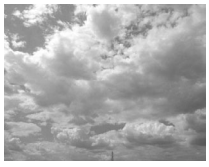

_____

7. 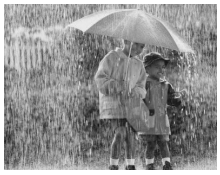

_____

C. Look at the pictures and complete the names of these instruments. You can take help from help box. **[6 × 1 = 6 M]**

Help Box : Harmonium, Shehnai, Guitar, Sitar, Tabla, Violin

1. 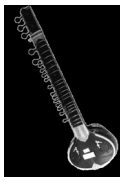

_____

2. 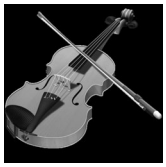

_____

3. 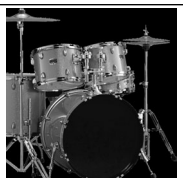

_____

4. 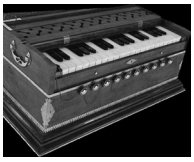

_____

D. Name the given equipment and the games played with them. You may take help from Help Box. **[6 × 1 = 6 M]**

Help Box : Paddle, Bat, Football, Recquet, Skate, Shuttle cock

1. 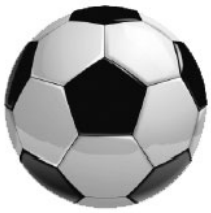

Game : Football

Equipment : _____

2. 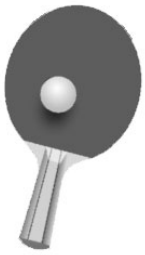

Game : Table Tennis

Equipment : _____

3. 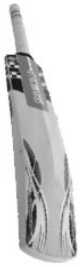

Game : Cricket

Equipment : _____

4. 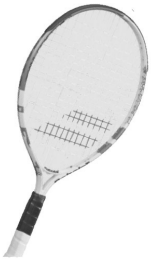

Game : Football

Equipment : _____

5. 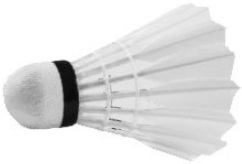

Game : Badminton

Equipment : _____

6. 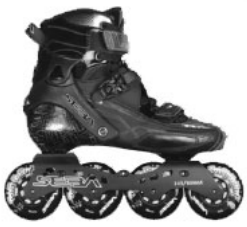

Game : Skating

Equipment _____

E. Look at the pictures and read the clues to identify us. You may take help from the Help Box. **[4 × 1 = 4 M]**

Help Box : Owl, Pigeon, Peacock, Ostrich

1.

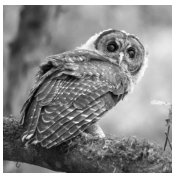

Pointed Beak

_____

2.

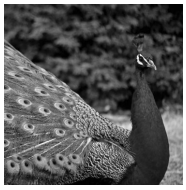

National Bird

_____

3.

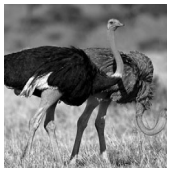

World Largest Bird

_____

4.

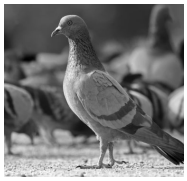

Symbol of Peace

_____

F. Look at the pictures of roses and match them with their meaning. **[4 × 1 = 4 M]**

1. 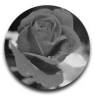
2. 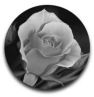
3. 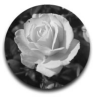
4. 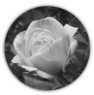

a. Purity

b. Friendship

c. Love

d. Thank you

G. Find the missing words to complete their names. **[6 × ½ = 3 M]**

1

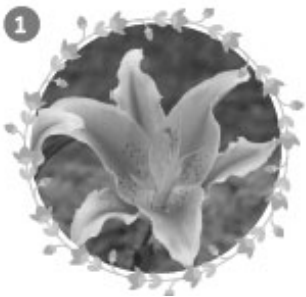

L			

2

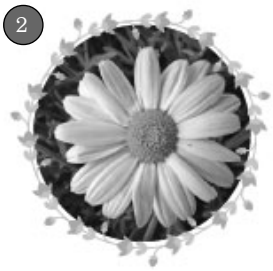

D	A		S	

3

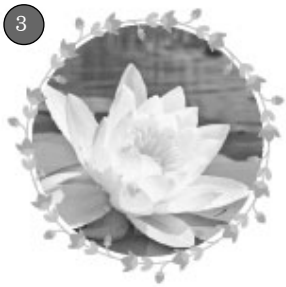

L	O		U	

4

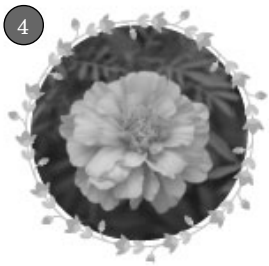

M	A			G			D

5

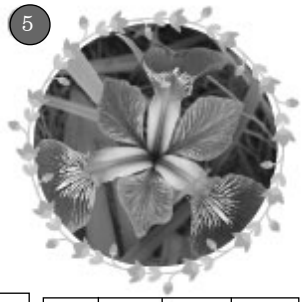

I		I	

6

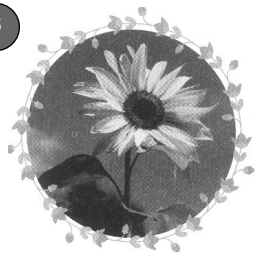

S	U		F	L			E	

H. Look at the pictures and name them. **[3 × 1 = 3 M]**

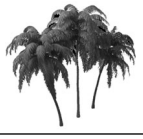

_____

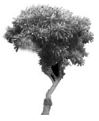

_____

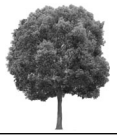

_____

I. Unscramble the letters to name them. With the help of pictures. **[4 × ½ = 2 M]**

1. 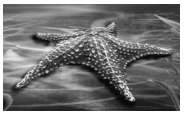

RSATSIFH

2. 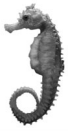

ESAROHES

3. 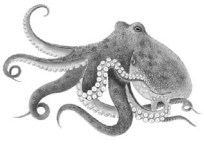

SCTOPOU

4. 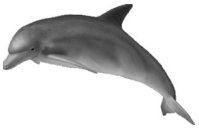

PLDOINH

J. Test your calendar knowledge by completing the following. **[4 × 1 = 4 M]**

1. After every four years, February has _____ days.
2. A period of _____ weeks is called fortnight.
3. The calendar year starts on January _____ and ends on December _____.
4. _____ years make a century.

K. Read the clues to identify who I am. Write our names in given space. You can use Help Box. **[6 × 1 = 6 M]**

Help Box : Sweeper, Doctor, Gardener, Farmer, Policeman, Carpenter

1. 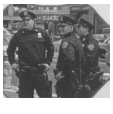

I help in catching thieves and keeping your neighbourhood safe. _____.

2. 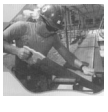

I make and repair wooden objects. _____.

3. 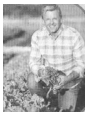

I grow crops like rice, wheat and pulses. _____.

4. 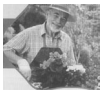

I grow lovely flowers and take care of plants. _____.

5. 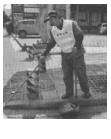

I sweep, collect the garbage, and keep your neighbourhood clean. _____

6. 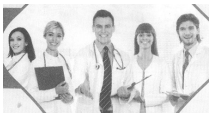

I help you get better when you fall sick._____.

❖❖❖❖❖