Vikram's LOTUS

C-19

B

G.K Champ Book - 4

Question Papers
with Lesson Plan

Formative Assessment : I
Formative Assessment : II
Formative Assessment : III
Formative Assessment : IV
Summative Assessment : I
Summative Assessment : II
Summative Assessment : III

Total Pages : 64

Note : These Question Papers are meant for students, using Lotus G.K. Books Summative Exam papers are as complement for schools. The price of Rs. 6/- against Formative Exam papers also charged nominally towards transportation and handling charges only and to avoid misusage / wastage.

Total : 3 Sets **No. of Students : 3**

LOTUS TEXT BOOK GENERAL KNOWLEDGE

LESSON PLAN : CLASS - 4

	Months	General Knowledge Chapters
FA - I	**June - July**	1. Amazing Animals, 2. Endangered Animals, 3. World of Birds, 4. Insectivorous Plants, 5. Different Insects, 6. Cat Family, 7. Invaluable Plants, 8. Leading Producer States of India.
FA-II	**August**	9. Art of Writing, 10. Indian Authors, 11. Fairy Tales, 12. Homophones, 13. Idioms and Phrases, 14. Cartoon Characters and their Creators, 15. Great Explorers, 16. Analogies.
SA-I	**September**	1. Amazing Animals, 2. Endangered Animals, 3. World of Birds, 4. Insectivorous Plants, 5. Different Insects, 6. Cat Family, 7. Invaluable Plants, 8. Leading Producer States of India, 9. Art of Writing, 10. Indian Authors, 11. Fairy Tales, 12. Homophones, 13. Idioms and Phrases, 14. Cartoon Characters and their Creators, 15. Great Explorers, 16. Analogies, 17. Exploring space, 18. Branches of Science, 19. Water, 20. Planets.
FA - III	**Oct - Nov**	21. Common Ailments, 22. Computer Quiz, 23. Doctors and Machines, 24. Science Quiz, 25. Famous Places in India, 26. Nicknamed People, 27. Great Indian Reformers, 28. Freedom Fighters, 29. Indian Presidents, 30. Wars in Medieval India, 31. Indian cities on Rivers, 32. Physical Features of India, 33. National Emblems of Different Countries.
SA - II	**December**	1. Amazing Animals, 2. Endangered Animals, 3. World of Birds, 4. Insectivorous Plants, 5. Different Insects, 6. Cat Family, 7. Invaluable Plants, 8. Leading Producer States of India, 9. Art of Writing, 10. Indian Authors, 11. Fairy Tales, 12. Homo Phones, 13. Idioms and Phrases, 14. Cartoon Characters and their Creatures, 15. Great Explorers, 16. Analogies, 17. Exploring Space, 18. Branches of Science, 19. Water, 20. Planets, 21. Common Ail ments, 22. Computer Quiz, 23. Doctors and Machines, 24. Science Quiz, 25. Famous places in India, 26. Nick named People, 27. Great Indian Reformers, 28. Freedom Fighters, 29. Indian President, 30. Wars in Medieval India, 31. Indian Cities on Rivers, 32. Physical Features of India, 33. National Emblems of Different Countries, 34. Different Languages around the World, 35. Great Emperors, 36. Currencies of the World, 37. Countries and their Parliaments, 38. Important Boundary Lines, 39. Women in Politics, 40. New Names.
FA - IV	**Jan - Feb**	41. Olympic Games, 42. Popular Musicians, 43. Famous Sportsmen, 44. Sports Terminology, 45. India in Olympic 2012, 46. Childrens Film, 47. Folk Dances of India, 48. Sports Puzzle. 49. Bank Logos, 50. Geographical Terms.
	March	**Revision**
SA - III	**April**	1. Amazing Animals, 2. Endangered Animals, 3. World of Birds, 4. Insectivorous Plants, 5. Different Insects, 6. Cat Family, 7. invaluable Plants, 8. Leading Producer States of India, 9. Art of Writing, 10. Indian Authors, 11. Fairy Tales, 12. Homophones, 13. Idioms and Phrases, 14. Cartoon Characters and their Creators, 15. Great Explorers, 16. Analogies, 17. Exploring space, 18. Branches of Science, 19. Water, 20. Planets, 21. Common Ailments, 22. Computer Quiz, 23. Doctors and Machines, 24. Science Quiz, 25. Famous Places in India, 26. Nick named People, 27. Great Indian Reformers, 28. Freedom Fighters, 29. Indian Presidents, 30. Wars in Medieval India, 31. Indian Cities on Rivers, 32. Physical Features of India, 33. National Emblems of Different Countries, 34. Different Languages around the World, 35. Great Emperors, 36. Currencies of the World, 37. Countries and Their Parlia ments, 38. Important Boundary Lines, 39. Women in Politics, 40. New Names, 41. Olympic Games, 42. Popular Musicians, 43. Famous Sportsmen, 44. Sports Terminology, 45. India in Olympics 2012, 46. Children's Film, 47. Folk Dances of India, 48. Sports Puzzle, 49. Bank Logos, 50. Geographical Terms, 51. Natural Disasters, 52. Physically Challenged, 53. Be Optimistic, 54. Prioritise Your Work, 55. The Three R's, 56. Brain Strainer, 57. Think Quick, 58. Mind - blowing Riddles, 59. Activity, 60. Brain Teasers.

C - 17
Lotus GK
Text book

Syllabus:
(Chapters : 1 – 8)
Pg. No. 5 – 12

FORMATIVE ASSESSMENT - I

Class - 4 :: Lotus General Knowledge

Time : 1 Hour | Max. Marks : 25

25

Name : **Class :** **Section :** **Roll No.**

I. Recognise amazing animals using the 'Help Box'. **[5 × 1 = 5]**

1. 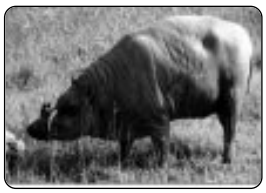

---

2. 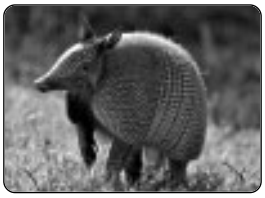

---

3. 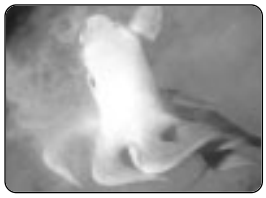

---

4. 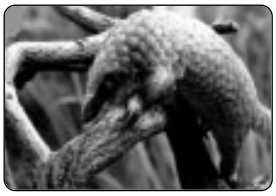

---

5. 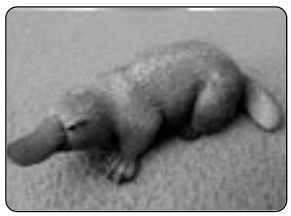

Help Box

Pangolin, Dumbo Octopus, Armadillo, Babirusa, Duck - billed platypus.

II. Write the names of the birds in the blank spaces using the 'Help Box'. **[5 × 1 = 5]**

1. 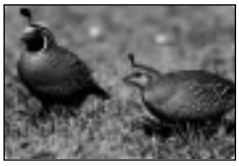

.....

2. 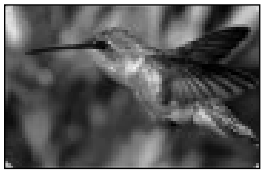

.....

3. 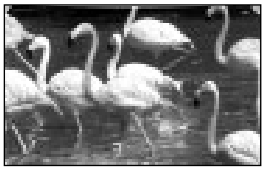

.....

4. 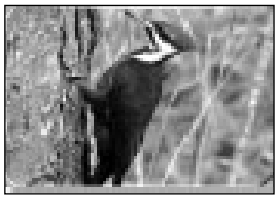

.....

5. 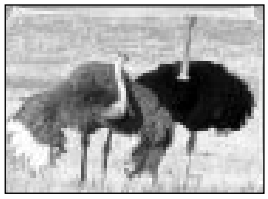

.....

Help Box

Hummingbird, Ostrich, Flamingo,Quail, Woodpecker.

III. Write the names of the following plants. Use the 'Help Box'. **[4 × 1 = 4]**

1. 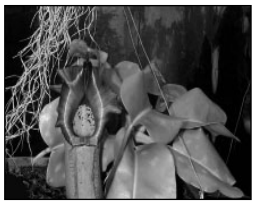

This plant is floating on water and it is hairy in structure, which traps insects.

---

2. 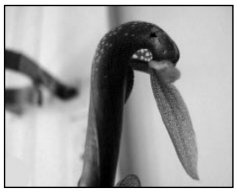

This attracts insects with a sweet smell, captures and kills them.

---

3. 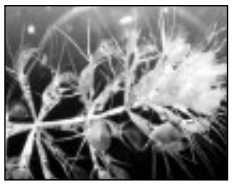

This plant is named after the Italian scientist Ulisse Aldrovandi.

---

4. 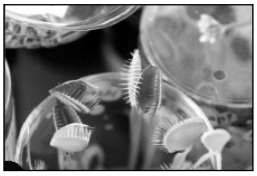

It catches its prey with a trapping structure formed by its leaves.

Help Box

Cobra plant, Venus Flytrap
Aldrovanda, Pitcher plant.

IV. Recognise them reading the hints and fill in the blanks using the 'Help Box'. **[4 × 1 = 4]**

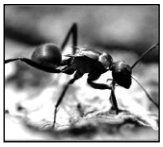

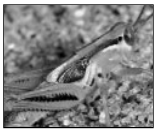

1. ---------- lives in large social group.
2. Glow worm is another name of ----------
3. ---------- has brightly coloured wings.
4. The insects which destroy vegetation : ----------

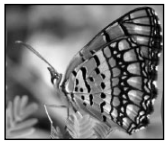

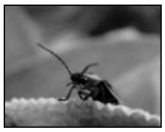

Help Box

Locust, Firefly,
Ant, Butterfly.

V. Fill in the blanks with the names of plants using the 'Help Box'. **[7 × 1 = 7]**

1. A blue dye is produced from the leaves of this plant ----------
2. Medicines are made from this herb for stomach disorders, cough drops, mouthwash etc. ----------
3. The oil from the pods of this plant is used in ice creams and milkshakes. ----------
4. It is found in most of houses of Hindus. The leaves of this plant cure cold and cough. ----------
5. Seeds of this plant are crushed to make cooking oil. ----------
6. We use the sap of this tree to make tyres, erasers, slippers etc. ----------
7. We get quinine drug from this plant which is used for curing malaria. ----------

Help Box

Mint, Venilla, Rubber, Tulsi, Cinchona, Indigo, Mustard.

✯ ✯ ✯ ✯ ✯

C - 17
Lotus GK
Text book

Syllabus:
(Chapters : 9 – 16)
Pg. No. 13 – 20

FORMATIVE ASSESSMENT - II

Class - 4 :: Lotus General Knowledge

Time : 1 Hour **Max. Marks : 25**

25

Name : **Class :** **Section :** **Roll No.**

I. Choose the names of the authors using the 'Help Box' and write them in the space provided. **[5 × 1 = 5]**

Books	Authors
1. Discovery of India	----------
2. Gitanjali	----------
3. Godan	----------
4. The Ramayana	----------
5. The Blue Umbrella	----------

Help Box

Rabindranath Tagore, Munshi Premchand, Valmiki, Jawaharlal Nehru, Ruskin Bond.

II. Fill in the blanks with the characters of fairy tales. **[5 × 1 = 5]**

1. In which fairy tale the king had a palace built up of porcelain and it was delicate ? ----------
2. Who was so tiny that she could sleep in a walnut shell ? ---------
3. Whom did elves help ? ----------
4. How many dwarfs did snow white meet ? ----------
5. In which fairy tale a girl is lost in imaginary world ? ---------

Help Box

Shoemaker, Alice in Wonderland, The Nightingale, Seven, Thumbelina.

III. Fill in the blanks with appropriate homophones. **[5 × 1 = 5]**

1. Every nation wants --------- and prosperity. [piece / peace]
2. Meenu bought this saree in a ---------. [sail / sale]

3. The teacher gave less homework to -------- the burden on the students.

[lesson / lessen]

4. Can you give me an ---------- of a student who has passed the high school examination at the age of ten ? [instant / instance]

5. Rohit will be home in an ----------. [our / hour]

IV. Given below are some important idioms and phrases. Match them with their meanings correctly. [5 × 1 = 5]

1. To break the ice	a. In a state of decline
2. To bury the hatchet	b. To break the silence
3. At a low ebb	c. To increase anger
4. To add fuel to the fire	d. In perfect order
5. Apple pie order	e. To forget a quarrel

V. Write the names of creators of these cartoon characters. Use the Help Box. [5 × 1 = 5]

1. 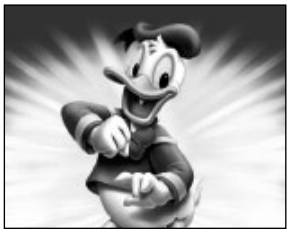

---

2. 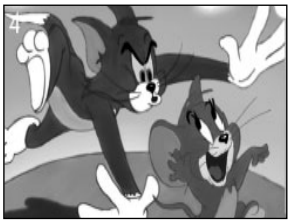

---

3. 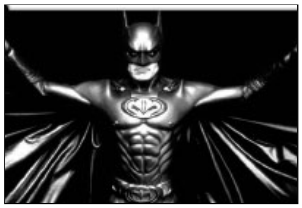

---

4. 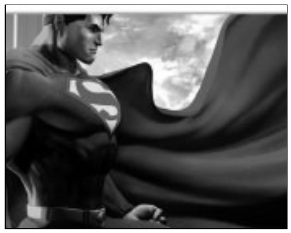

---

5. 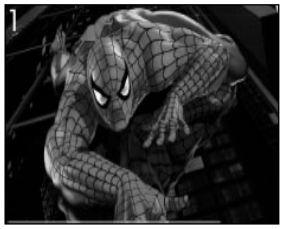

Help Box

Jerry Siegel and Joe Shuster, Walt Disney, Stan Lee and Steve, Bob Kane, William Hanna and Joseph Barbera.

✯ ✯ ✯ ✯ ✯

C - 17
Lotus GK
Text book

Syllabus:
(Chapters : 21 – 33)
Pg. No. 25 – 37

FORMATIVE ASSESSMENT - III

Class - 4 :: Lotus General Knowledge

Time : 1 Hour | Max. Marks : 25

25

Name : | Class : | Section : | Roll No.

I. Choose the correct answers and (✓) mark in the boxes. **[5 × 1 = 5]**

1. What is the Thar Desert also known as ?
   a) The Great Indian Desert ☐ b) The Desert ☐
   c) The Desert of India ☐
2. Which of these lakes is not in India ?
   a) Sambhar lake ☐ b) Chilika lake ☐
   c) Baikal lake ☐
3. Which of the following is the largest glacier in India ?
   a) Shafat Glacier ☐ b) Gangotri Glacier ☐
   c) Siachen Glacier ☐
4. How much time does the earth take to complete a rotation on its axis ?
   a) 365 days ☐ b) 30 days ☐
   c) 24 hours ☐
5. Which one of the following is a search engine ?
   a) Adobe Acrobat ☐ b) Google ☐
   c) Firefox ☐

II. Match the following cities with the rivers on the bank which they are situated.

[5 × 1 = 5]

Cities	Rivers
1) Vijayawada	Musi
2) Agra	Yamuna
3) Allahabad	Ganga
4) Hyderabad	Godavari
5) Nasik	Krishna

III. Match the statements to the related freedom fighters. Pictures with names have been given as clue. **[5 × 1 = 5]**

1. 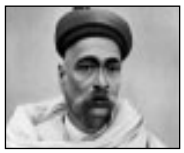
2. 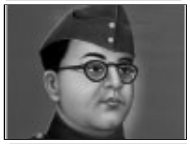
3. 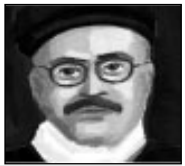
4. 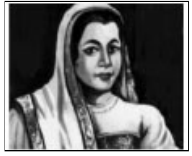
5. 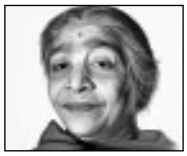

1. He said, "Given me blood, and I promise your freedom."
2. The Nightingale of India, who participated in the Civil Disobedience Movement.
3. He said 'Swaraj is my birthright and I Shall have it."
4. She unfurled the flag of Indian Independence in a conference in Stuttgart, Germany.
5. He is considered the political guru of Mahatma Gandhi.

IV. Write the names of the Presidents of India with the 'Help Box'. **[5 × 1 = 5]**

1. 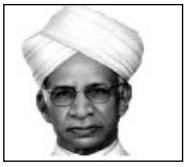
2. 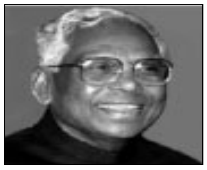
3. 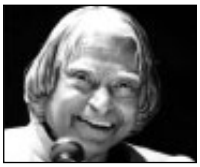
4. 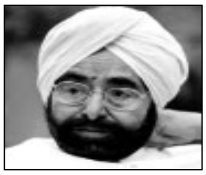
5. 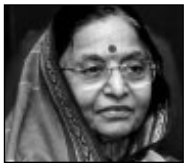

--- --- --- --- ---

Help Box

Pratiba Patil, Dr. APJ Abdul Kalam, KR Narayanan, Giani Zail Singh, Dr. Sarvepalli RadhaKrishnan.

V. Name your doctor using the 'Help Box'. **[5 × 1 = 5]**

1) A person who treats illness and disorder of the mind. ----------
2) A person who tests your eyes. ----------
3) A person who treats heart diseases. ----------
4) A person who carries out operations. ----------
5) A person who treats skin diseases. ----------

Help Box

Psychiatrist, Surgeon, Cardiologist, Optician, Dermatologist.

✯ ✯ ✯ ✯ ✯

C - 17
Lotus GK
Text book

Syllabus:
(Chapters : 41 – 50)
Pg. No. 45 – 54

FORMATIVE ASSESSMANT - IV

Class - 4 :: Lotus General Knowledge

Time : 1 Hour | Max. Marks : 25

25

Name : Class : Section : Roll No.

I. Recognise these famous Indian musicians and write their names using the 'Help Box'. **[5 × 1 = 5]**

1) 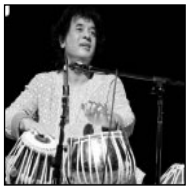
---

2) 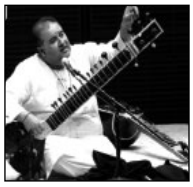
---

3) 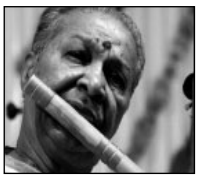
---

4) 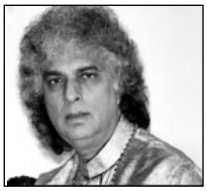
---

5) 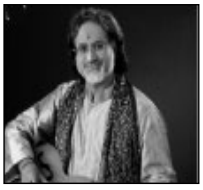

Help Box

Shivkumar Sharma, Pt. Hariprasad Chaurasia, Ustad ZakirHussain, Shujaat Khan, Vishwa Mohan Bhatt.

II. Here is a list of the medalists who brought laurels to the country. Tick (✓) the correct evens in which they won medals. **[5 × 1 = 5]**

1)

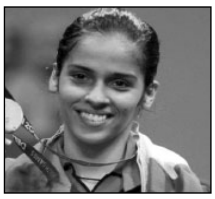

Saina Nehwal won the bronze medal in London Olympics 2012 in

- Lawn Tennis ☐
- Badminton ☐
- Table Tennis ☐

2)

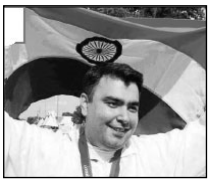

Gagan Narang won the bronze medal in London Olympics 2012 in

- 10m Air Rifile ☐
- 25m Rapid Fire Pistol ☐
- 50m Rifle Prone ☐

3)

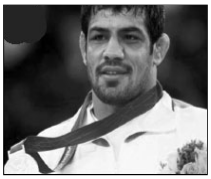

Sushil Kumar won the silver medal in London Olympics 2012 in

- Boxing ☐
- Cycling ☐
- Wrestling ☐

4)

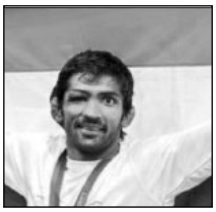

Yogeswar Dutt won the bronze medal in London Olympic 2012 in

- Wrestling ☐
- High Jump ☐
- Boxing ☐

5)

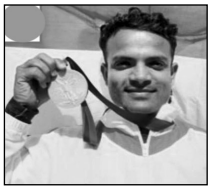

Vijaykumar won the silver medal in London Olympics 2012 in

- 10m Air Pistol ☐
- 25m Rapid Fire Pistol ☐
- 50m Rifle Prone ☐

III. Recognise the film with the poster and 'Help Box'. **[5 × 1 = 5]**

1) 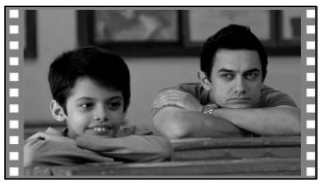

---

2) 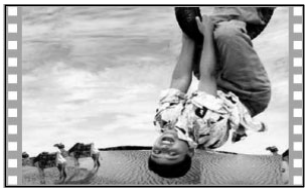

---

3) 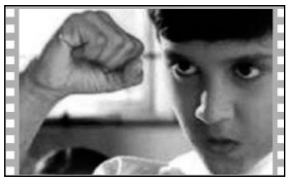

---

4) 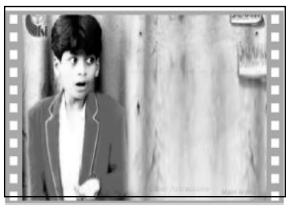

---

5) 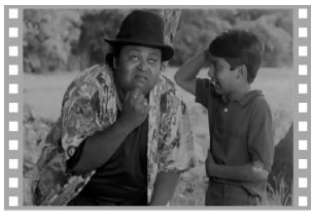

Help Box

Bandu Boxer, Heda Honda, Taare Zameen Par, Karamati Coat, Kabhi Pass Kabhi Fail.

IV. Logos of banks are given. Please write their names with the Help Box. **[5 × 1 = 5]**

1) 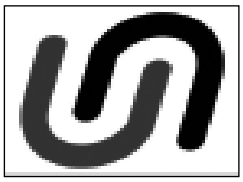

---

2) 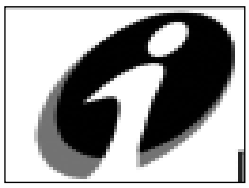

---

3) 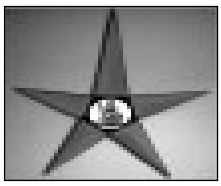

---

4) 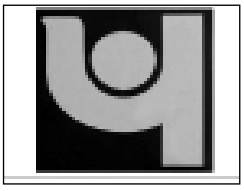

---

5) 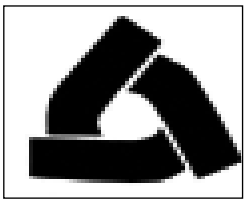

Help Box

Punjab National Bank, ICICI Bank, Bank of India, Allahabad Bank, Union Bank of India.

V. Match the following sports men with their games. **[5 × 1 = 5]**

1) Serena Williams	Hockey.
2) Pankaj Advani	Billiards.
3) Dhyan Chand	Lawn Tennis.
4) Sunil Gavaskar	Athletics
5) Vikas Gowda	Cricket.

✯ ✯ ✯ ✯ ✯

C - 17
Lotus GK
Text book

Syllabus:
(Chapters : 1 – 20)
Pg. No. 5 – 24

SUMMATIVE ASSESSMENT - I

Class - 4 :: Lotus General Knowledge

Time : 2½ Hrs | Max. Marks : 50

50

Name : **Class :** **Section :** **Roll No.**

I. Recognise the figures with the using 'Help Box'. **[10 × 1 = 10]**

1) 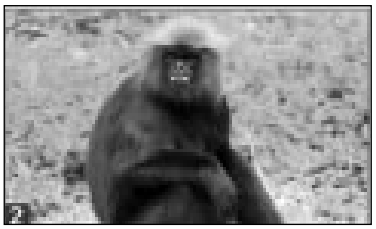

---

2) 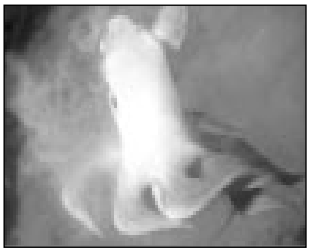

---

3) 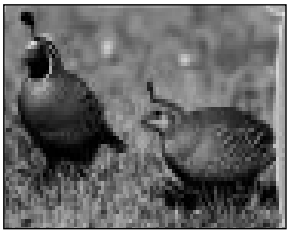

---

4) 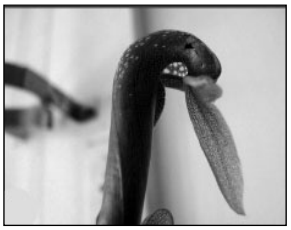

---

5) 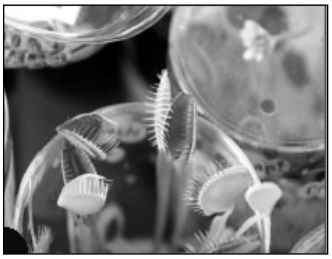

---

6) 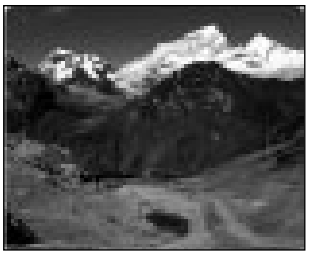

---

7) 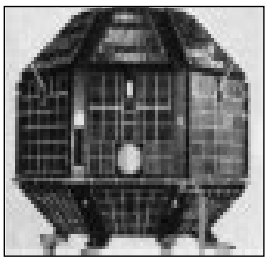

---

8) 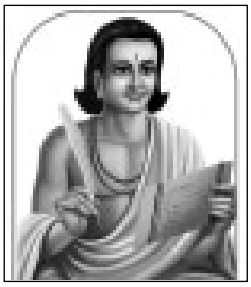

---

9) 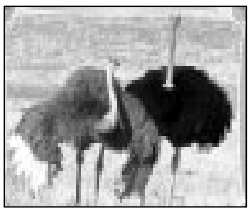

10) 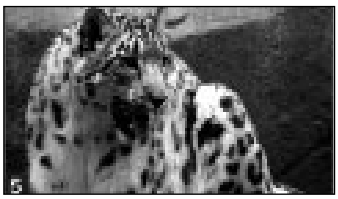

--- ---

Help Box

Dumbo Octopus, Nilgiri Langur, Quail, Cobra Plant ,Kalidas, Andes, Bhaskara, Venus Flytrap, Snow Leopard, Ostrich.

II. Name a crop that is mainly grown in the following states in the respective box. Use the 'Help Box.' **[5 × 1 = 5]**

1) Grown in Maharashtra

2) Grown in West Bengal

3) Grown in Kashmir

4) Grown in Andhra pradesh

5) Grown in Karnataka

Help Box

Apple, Coffee, Jute, Tobacco, Jowar

III. Match the idioms and phrases with their meanings. **[5 × 1 = 5]**

1) To break the ice	To break the silence
2) To cast a spell	To attract or fascinate
3) By fits and starts	To follow another's opinion.
4) In black and white	In writing.
5) To toe the line	Irregularly.

IV. Choose the correct answer and put mark (✓) in the boxes. [10 × 1 = 10]

1. Water vaporizes at ..... degrees Celsius.

   a) Zero ☐ b) fifty ☐ c) hundred ☐

2. The longest river in the world is the ----------

   a) Ganga ☐ b) Amazon ☐ c) Nile ☐

3. Water covers ..... of the earth surface.

   a) 75% ☐ b) 71% ☐ c) 66% ☐

4. Angel Falls, the highest waterfall in the world, is located in

   a) Canada ☐ b) Venezuela ☐ c) Peru ☐

5. ---------- can drink salt water.

   a) Human beings ☐ b) Dogs ☐ c) Sea birds ☐

6. The ocean that contains the deepest trench on earth is the ..... .

   a) Indian Ocean ☐ b) Atlantic Ocean ☐ c) Pacific Ocean ☐

7. Most of the earth's water is stored in ..... .

   a) ocean ☐ b) lakes ☐ c) rivers ☐

8. Water freezes at ..... degrees Celsius.

   a) zero ☐ b) hundred ☐ c) fifty ☐

9. Less than ..... of the water supply on earth can be used as drinking water.

   a) 10% ☐ b) 1% ☐ c) 70% ☐

10. Frozen water is ..... water in the liquid form.

    a) heavier than ☐ b) lighter than ☐ c) the same weight is ☐

V. Fill in the Blanks. [10 × 1 = 10]

1. The planet closest to the sun is ---------- .
2. ---------- is an object that moves around a planet.
3. ---------- a British Sailor, who went arround the world, mapping Australia and the Antarctica and Arctic regions.

4. 'Quit India' is to Mahatma Gandhi as 'Aram Haram Hai' is to ---------- .

5. Ved Vyas is to Mahabharata as Bana Bhatt is to ---------- .

6. Seeds of this plant are crushed to make cooking oil ----------.

7. Lotus temple is to New Delhi as Charminar is to ----------.

8. A lion is to den as a dog is to ---------- .

9. The coldest place in the solar system is ----------.

10. Which little girl wore a red cloak when she went to meet her grandmother ?

    ----------.

VI. There are different branches of science. Write the names of branches using the 'Help Box'. **[5 × 1 = 5]**

1) Science of heavenly bodies .....

2) Study of insects .....

3) Study of bones .....

4) Study of sound .....

5) Study of animals .....

Help Box

Acoustics, Zoology, Astronomy, Entomology, Osteology

V. Answer the following questions . **[5 × 1 = 5]**

1) Name the first Indian satellite launched into space ?

2) Who created the cartoon character Pikachu ?

3) The sap of which tree is used to make tyres, erasers, slippers, etc. ?

4) Who wrote 'Discovery of India' ?

5) The leaves of which plant are used to make blue dye ?

☆ ☆ ☆ ☆ ☆

C - 17
Lotus GK
Text book

Syllabus:
(Chapters : 1 – 40)
Pg. No. 5 – 44

SUMMATIVE ASSESSMANT - II

Class - 4 :: Lotus General Knowledge

Time : 2½ Hrs | Max. Marks : 50

50

Name : **Class :** **Section :** **Roll No.**

I. Recognise the figures with the using 'Help Box' . **[10 × 1 = 10]**

1) 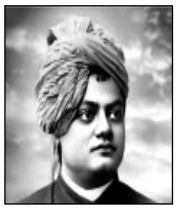

---

2) 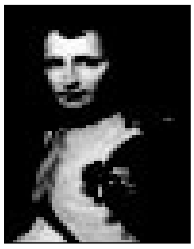

---

3) 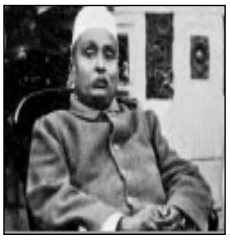

---

4) 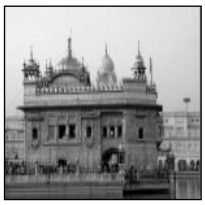

---

5) 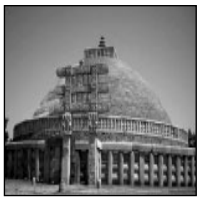

---

6) 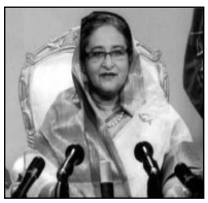

---

7) 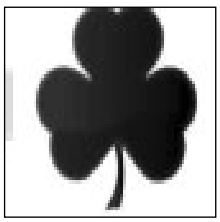

---

8) 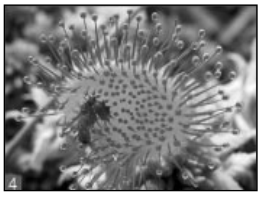

---

9) 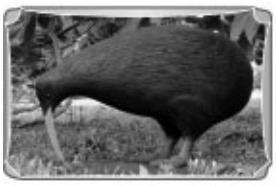

---

10) 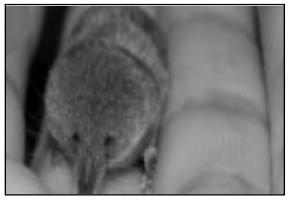

Help Box

Sheikh Hasina, Napoleon Bonaparte, Lala Lajpat Rai, Golden Temple

Sanchi Stupa, Swami Vivekananda, Shamrock, Drosera, Etruscan shrew, Kiwi

II Match the great persons with their nick names : **[5 × 1 = 5]**

1)	Jawaharlal Nehru	Nightingale of India
2)	Mahatma Gandhi	Chacha
3)	Vallabhbhai Patel	Son of Soil
4)	Sarojini Naidu	Father of the Nation
5)	Lal Bahadur Shastri	Iron Man of India

III Identify the following social reformers and write their namees in the given spaces. Use the 'Help Box'. **[5 × 1 = 5]**

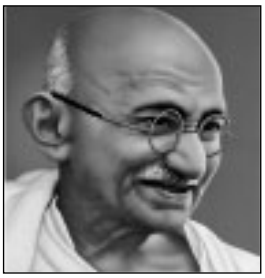

1. He fought for the rights of untouchables.

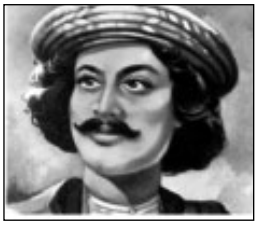

2. Popularly known as the Father of Indian Renaissanace. He worked to abolish sati practice in India.

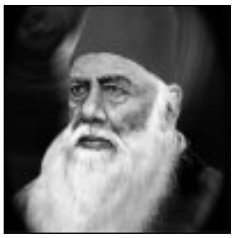

3. He propagated modern education in Muslim Society.

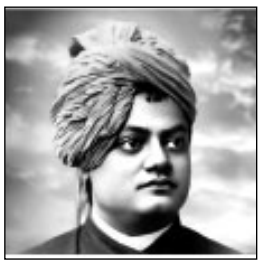

4. Popularly known as the Intellectual Monk of India. He brought spiritual awakening among Indians.

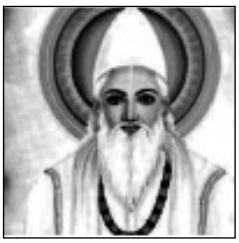

5. He preached against idol worship.

Help Box

Raja Rammohan Roy, Kabir Das, Mahatma Gandhi, Swami Vivekananda, Sir Sayed Ahmad Khan.

IV. Choose the correct answer and put mark (✓) in the boxes. [10 × 1 = 10]

1. Which key do we press to capitalize a letter ?

   a) Shift ☐ b) Ctrl ☐ c) Insert ☐

2. What is a URL ?

   a) Computer game ☐ b) Group of web users ☐
   c) Address of web page ☐

3. Name the two parts of an e-mail id in the right order.

   a) Username and domain name ☐ b) Domain name and username ☐
   c) Username and password ☐

4. An online journal where an individual, group or corporation presents a records of activities, thoughts or beliefs is called:

   a) Weblog or blog ☐ b) search engine ☐ c) Broadband ☐

5. The part of computer that allows computers to transmit data over telephone or cable lines is

   a) CPU ☐ b) Modem ☐ c) Keyboard ☐

6. Which water animal comes up to the water surface to breathe in ?

   a) Dolphin ☐ b) Octopus ☐ c) Whale ☐

7. Which of the following plants is climber ?

   a) Watermelon ☐ b) Grapevine ☐ c) Rose ☐

8. The roots of which of the following plants are used as vegetables ?

   a) Ginger ☐ b) Spinach ☐ c) Tomato ☐

9. The leaves of which of the following plants are used as vegetables ?

   a) Radish ☐ b) Cabbage ☐ c) Cucumber ☐

10. Very delicate plants that creep on ground are called

    a) Herbs ☐ b) Shrubs ☐ c) Creepers ☐

V. Fill in the Blanks. **[10 × 1 = 10]**

1) The Ganga is to India as the Huang Ho is to ---------- .
2) ---------- a British Sailor, Who went around the world, mapping Australia and the Antarctica and Arctic regions.
3) Finland is to Parliament as Colombia is to ---------- .
4) ---------- is an object that moves around a planet.
5) Lotus Temple is to New Delhi as Charminar is to ---------- .
6) The Himalayas are to Asia as the Andes are to ---------- .
7) Vihwanathan Anand is to chess as M.C. Mary Kom is to ---------- .
8) The planet known as the evening star is ---------- .
9) Golden temple situated in ---------- city.
10) Tamil is to Tamil Nadu as Telugu is to ---------- .

VI. There are different branches of science. Write the names of branches using the 'Help Box'. **[5 × 1 = 5]**

1) Branch of medicine dealing with skin .....
2) Study of birds .....
3) Science of diet and nutrition .....
4) Study of fruits and seeds .....
5) Study of earthquakes .....

Help Box

Ornithology, Dietecics, Horticulture, Dermatology, Seismology

VII. Write the answers for the following questions : **[5 × 1 = 5]**

1) What is the meaning of idiom 'To break the ice' ?
2) When was the second battle of Panipat fought ?
3) Which trees are used to make cricket bat ?
4) Who created the cartoon character 'Pikachu' ?
5) What is the national emblem of united kingdom ?

☆ ☆ ☆ ☆ ☆

C - 17
Lotus GK
Text book

Syllabus:
(Chapters : 1 – 60)
Pg. No. 5 – 64

SUMMATIVE ASSESSMENT - III

Class - 4 :: Lotus General Knowledge

Time : 2½ Hrs | Max. Marks : 50

50

Name : **Class :** **Section :** **Roll No.**

I. Recognise the figures with the using 'Help Box' . **[10 × 1 = 10]**

1) 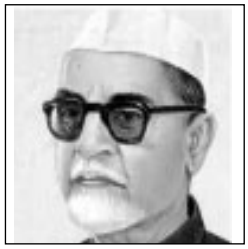

---

2) 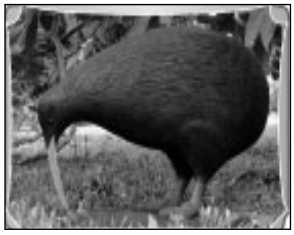

---

3) 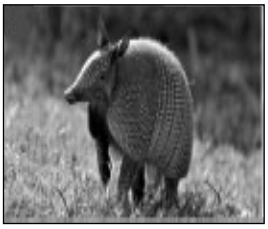

---

4) 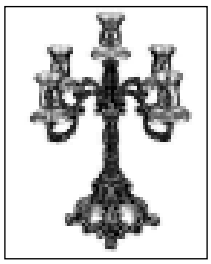

---

5) 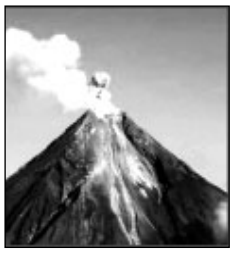

---

6) 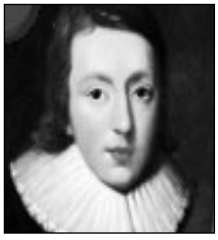

---

7) 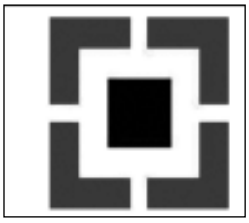

---

8) 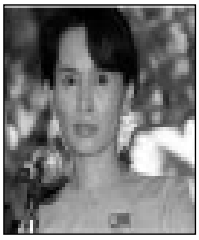

---

9) 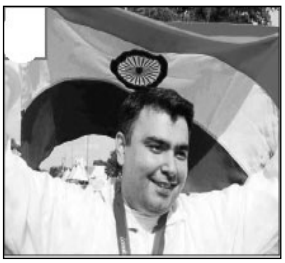

10) 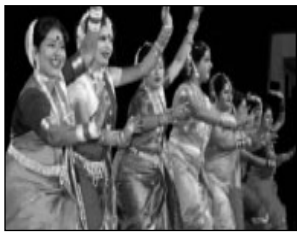

--- ---

Help Box

Armadillo, Dr. Zakir Hussain, Candela brum, John Milton, Volcano, HDFC Bank, Aung San Suu Kyi, Gagan Narang, Lavani.

II. Match the terms to their sports. **[5 × 1 = 5]**

1)	Hattrick, Crease, Fine Leg	Swimming
2)	Bird, Deuce, Smash	Cricket
3)	Battery, Diamond, Pullout	Baseball
4)	Free style, Heave, Rebouts	Badminton
5)	Butterfly, Break Stroke, Freestyle	Wrestling

III. Their are different branches of science. Write the names of branches using the 'Help Box'. **[5 × 1 = 5]**

1) Study of bones ---
2) Study of insects ---
3) Study of sound ---
4) Study of animals ---
5) Science of heavenly bodies ---

Help Box

Entomology, Acoustics, Zoology, Osteology, Astronomy

IV. Choose the correct answer and put (✓) in the boxes. **[10 × 1 = 10]**

1. One which does not belongs to the group ?

a) Sofa ☐ b) Cycle ☐ c) Bed ☐

2. Which of these is a major plateau in India ?

a) Potwar Plateau ☐ b) Baghelkhand Plateau ☐

c) Colorado Plateau ☐

3. Which of these islands is NOT a part of India ?

a) Seychelles ☐ b) Lakshadweep ☐ c) Andamans ☐

4. What are the Sundarbans ?

a) River ☐ b) Delta ☐ c) Islands ☐

5. Which of the following rivers is the main tributary of river Ganga ?

a) Yamuna ☐ b) Kosi ☐ c) Mahanadi ☐

6. Which state is also known as the 'Spice Garden of India' ?

a) Kerala ☐ b) Uttar Pradesh ☐ c) Odisha ☐

7. The river Gomati is a tributary of which river ?

a) Ganga ☐ b) Indus ☐ c) Brahmaputra ☐

8. Earth is surrounded by layer of air called

a) Atmosphere ☐ b) Biosphere ☐ c) Hemisphere ☐

9.

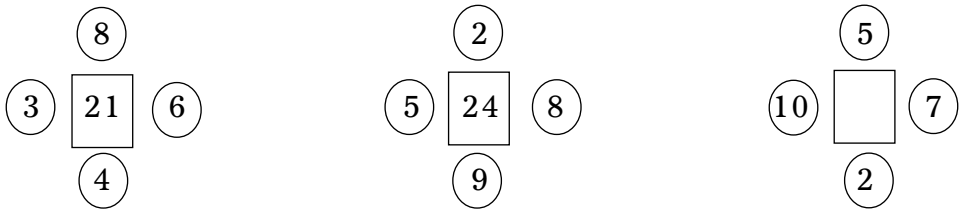

Insert the missing number.

a) 24 ☐ b) 25 ☐ c) 20 ☐

10. Which rivers/s flow/s into the Bay of Bengal ?

a) Mahanadi ☐ b) Kaveri ☐ c) Both ☐

V. Fill in the blanks. **[10 × 1 = 10]**

1) The coldest place in the solar system is ..... .

2) The Planet closest to the sun is ..... .

3) The biggest planet in our solar system is ..... .

4) The planet with rings of ice and dust is ..... .

5) ..... is an object that moves around a planet.

6) Lotus Temple is to New Delhi as Charminar is to ---------- .

7) Tamil is to Tamil Nadu as Telugu is to ---------- .

8) The Himalayas are to Asia as the Andes are to ---------- .

9) Vihwanathan Anand is to chess as M.C. Mary Kom is to ---------- .

10) The Ganga is to India as the Huang Ho is to ---------- .

VI. Name your doctor using the 'Help Box'. **[5 × 1 = 5]**

1) A person who tests your eyes. ----------

2) A person who treats illness and disorder of the mind. ----------

3) A person who treats heart diseases. ----------

4) A person who treats skin diseases ----------

5) A person who carries out operations. ----------

Help Box

Optician, Cardiologist, Dermatologist, Psychiatrist, Surgeon.

VII. Answer the following questions : **[5 × 1 = 5]**

1) What is the Principal language of Japan ?

2) What is the full form of CD ?

3) Which part of our body is affected by Goitre ?

4) What is the name of the SriLanka's Parliament ?

5) Which bank is known as the banker's bank ?

✯ ✯ ✯ ✯ ✯