Vikram's LOTUS

C-19

B

G.K Champ Book - 2

Question Papers
with Lesson Plan

Formative Assessment : I
Formative Assessment : II
Formative Assessment : III
Formative Assessment : IV
Summative Assessment : I
Summative Assessment : II
Summative Assessment : III

Total Pages : 48

Note : These Question Papers are meant for students, using Lotus G.K. Books Summative Exam papers are as complement for schools. The price of Rs. 4/- against Formative Exam papers also charged nominally towards transportation and handling charges only and to avoid misusage / wastage.

Total : 2 Sets **No. of Students : 2**

LOTUS TEXT BOOK GENERAL KNOWLEDGE

LESSON PLAN : CLASS - 2

	Months	General Knowledge Chapters
FA - I	**June - July**	1. A House, 2. Family Ties, 3. Good Habits, 4. Traffic Signs, 5. Sense Organs, 6. Electronic Gadgets, 7. Know your Body, 8. Our Helpers.
FA-II	**August**	9. Delicious Food, 10. Be Safe, 11. Wing Friends, 12. Animal Friends, 13. Baby Animals, 14. Insects, 15. Helpful Animals, 16. Animal Homes.
SA-I	**September**	1. A House, 2. Family Ties, 3. Good Habits, 4. Traffic Signs, 5. Sense Organs, 6. Electronic Gadgets, 7. Know Your Body, 8. Our Helpers, 9. Delicious Food, 10. Be Safe 11. Wing Friends, 12. Animal Friends, 13. Baby Animals, 14. Insects, 15. Helpful Animals, 16. Animal Homes, 17. Aquatic Animals, 18. Sounds of Birds, 19. Animals' Favourite Food, 20. Sweet Fruits.
FA - III	**Oct - Nov**	21. Plant Life, 22. Weather Events, 23. The Rainbow, 24. Landforms, 25. Beautiful Flowers, 26. Swings and slides, 27. It is played in...., 28. Famous Players, 29. Sports Time, 30. Sports Signs, 31. Musical Instruments, 32. Rhyme Time, 33. Rhyming Words.
SA - II	**December**	1. A House, 2. Family Ties, 3. Good Habits, 4. Traffic Signs, 5. Sense Organs, 6. Electronic Gadgets, 7. Know Your Body, 8. Out Helpers, 9. Delicious Food, 10. Be Safe, 11. Wing Friends, 12. Animal Friends, 13. Baby Animals, 14. Insects, 15. Helpful Animals, 16. Animal Homes, 17. Aquatic Animals, 18. Sounds of Birds, 19. Animals' Favourite Food, 20. Sweet Fruits, 21. Plant Life, 22. Weather Events, 23. The Rainbow, 24. Landforms, 25. Beautiful Flowers, 26. Swings and slides, 27. It is played in ...., 28. Famous Players, 29. Sports Signs, 30. Sports Signs, 31. Musical Instruments, 32. Rhyme Time, 33. Rhyming Words, 34. Forming Words, 35. Grouping Things, 36. Word Power, 37. Spot the Difference, 38. Think on Your Own, 39. Time, 40. Tickle Your Brain.
FA - IV	**Jan - Feb**	41. Places of Worship, 42. National Flag, 43. Holy People, 44. Indian Dances, 45. Beautiful India, 46. Festivals of India, 47. World Famous Structures, 48. Countries and Capitals, 49. People in News, 50. Our Neighbouring Countries.
	March	**Revision**
SA - III	**April**	1. A House, 2. Family Ties, 3. Good Habits, 4. Traffic Signs, 5. Sense Organs, 6. Electronic Gadgets 7. Know Your Body, 8. Our Helpers, 9. Delicious Food, 10. Be Safe, 11. Wing Friends, 12. Animal Friends 13. Baby Animals, 14. Insects, 15. Helpful Animals, 16. Animal Homes, 17. Aquatic Animals, 18. Sounds of Birds, 19. Animals' Favourite Food, 20. Sweet Fruits, 21. Plant Life, 22. Weather Events, 23. The Rainbow, 24. Landforms, 25. Beautiful Flower, 26. Swings and Slides, 27. It is Played in... 28. Famous Players, 29. Sports Time, 30. Sports Signs, 31. Musical Instruments 32. Rhyme Time, 33. Rhyming Words, 34. Forming Words, 35. Grouping Things, 36. Word Power, 37. Spot the Difference, 38. Think on Your Our, 39. Time, 40. Tickle Your Brain, 41. Places of Worship, 42. National Flag, 43. Holy people, 44. Indian Dances, 45. Beautiful India, 46. Festivals of India, 47. World Famous Structures, 48. Countries and Capitals, 49. People in News, 50. Our Neighbouring Countries, 51. Seven New Wonders of the World, 52. Currencies, 53. Important Days, 54. Knowing Brands, 55. Useful Tools, 56. Cartoon Friends, 57. Old Names of Cities, 58. Our Holy Books.

C - 17
Lotus G.K
Text book

Syllabus:
(Lessons : 1 – 8
Pg. No's. 5 – 13)

FORMATIVE ASSESSMENT - I

Class - 2 :: Lotus General Knowledge

Time : 1 Hour | Max. Marks : 25

25

Name : **Class :** **Section :** **Roll No.**

I. Answer the following questions. **[6 × 1 = 6]**

1. What do we call our father's father ?
2. Where should we take our dinner ?
3. How many sense organs do we have ?
4. Who invented television ?
5. When should we write a 'Thank you' note ?
6. What does a doctor use to check patient's heartbeat ?

II. Look at these pictures and write sense organ they are using. **[5 × 1 = 5]**

1. 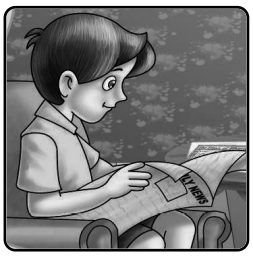

_____

2. 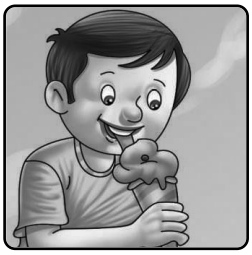

_____

3. 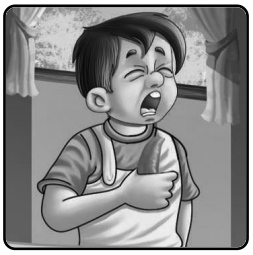

_____

4. 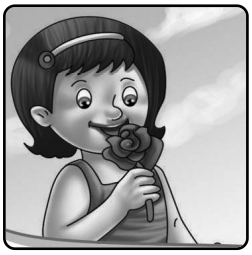

_____

5. 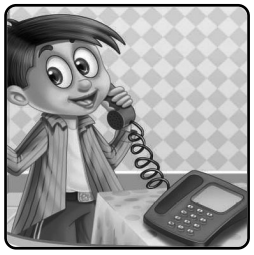

_____

Help Box

Nose, Eyes,
Skin, Tongue,
Ears

III. Traffic signs are for our safety. If we follow these, we can avoid accidents. Match the following traffic signs with their names. **[8 × 1 = 8]**

1.	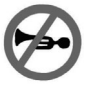	a)	Left Turn
2.	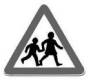	b)	No parking
3.	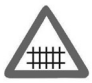	c)	No horn
4.	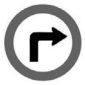	d)	Right turn
5.	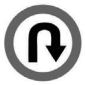	e)	U – Turn
6.	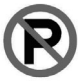	f)	Railway crossing
7.	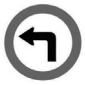	g)	School ahead
8.	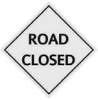	h)	Road closed

IV. Read the clues and name the parts of body in the boxes using the 'Help Box'. **[6 × 1 = 6]**

Help Box

Nose, Ear, Tongue, Eye, Mouth, Knee

1. It has lashes, lids and brows. ☐☐☐ 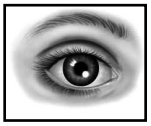
2. It helps to taste the things. ☐☐☐☐☐☐ 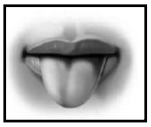
3. You can smell and breathe with it. ☐☐☐☐ 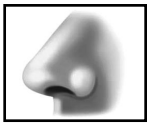
4. You can bend your legs from here. ☐☐☐☐ 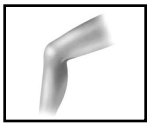
5. Teeth and a tongue are inside it. ☐☐☐☐☐ 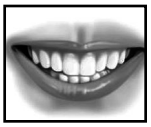
6. You can hear with it. ☐☐☐ 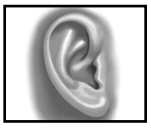

★ ★ ★ ★ ★

C - 17
Lotus G.K
Text book

Syllabus:
(Lessons : 9 – 16
Pg. No's. 14 – 21)

FORMATIVE ASSESSMENT - II

Class - 2 :: Lotus General Knowledge

25

Time : 1 Hour | Max. Marks : 25

Name : **Class :** **Section :** **Roll No.**

I. Answer the following questions. **[6 × 1 = 6]**

1. What is a baby of an owl called ?
2. Which is the largest bird ?
3. Where does a hen live in ?
4. Which is the largest animal on land ?
5. Which animal has a hump on its back ?
6. Which insect causes Malaria ?

II. Identify these birds. **[5 × 1 = 5]**

1. 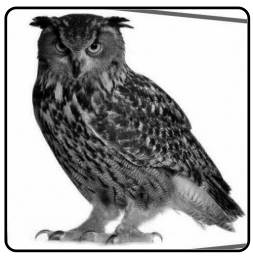

_____

2. 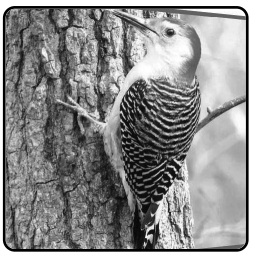

_____

3. 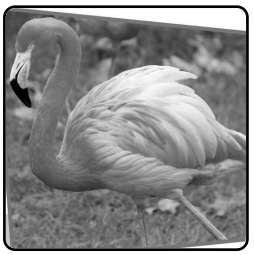

_____

4. 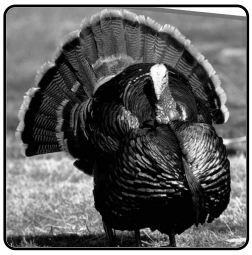

_____

5. 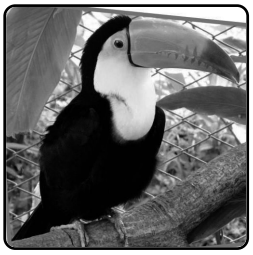

_____

Help Box

Turkey,
Flamingo, Toucan,
woodpecker, owl.

III. Some animals help us to carry load. Name these animals. **[4 × 1 = 4]**

1. 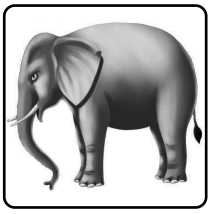

2. 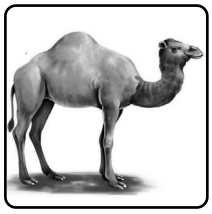

3. 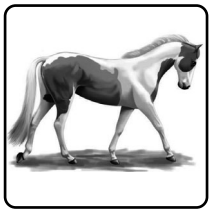

4. 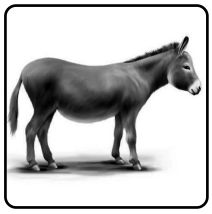

_____ _____ _____ _____

IV. Fill in the blanks. **[7 × 1 = 7]**

1. A 'dog' lives in a .....
2. A 'rabbit' lives in a .....
3. A 'bird' lives in a .....
4. A 'cow' lives in a .....
5. A 'fish' lives in a .....
6. A 'horse' lives in a .....
7. A 'lion' lives in a .....

V. Tick (✓) the objects that are safe and can be used by the children and cross (✕) the others which are not safe for them. **[3 × 1 = 3]**

1. 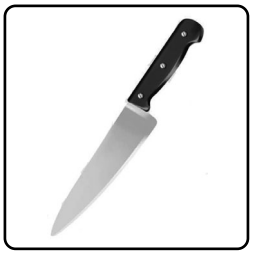

2. 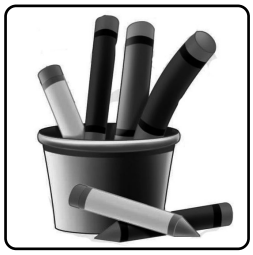

3. 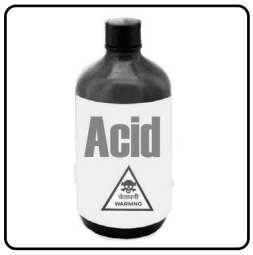

☐ ☐ ☐

✯ ✯ ✯ ✯ ✯

C - 17
Lotus GK
Text book

Syllabus:
(Lessons : 21 – 33
Pg. No's. 26 – 38)

FORMATIVE ASSESSMENT - III

Class - 2 :: Lotus General Knowledge

Time : 1 Hour **Max. Marks : 25**

25

Name : **Class :** **Section :** **Roll No.**

I. Answer the following questions. **[10 × 1 = 10]**

1. Which flower always faces the sun ?
2. What is a place which is surround by water called ?
3. What colour do you find in the rainbow after the colour green ?
4. What is the name of this picture ? 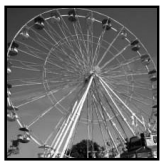
5. Which tree is called the 'tree of thousand uses' ?
6. Write two rhyming words of 'Hare' .
7. With which sport is leander paes associated ?
8. Who is called the Master Blaster ?
9. Where did Jack and Jill go ?
10. How many players are there in each team of hockey ?

II. Look at the pictures of Indian sports stars and Identify them. **[5 × 1 = 5]**

1. 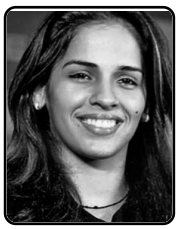
_____

2. 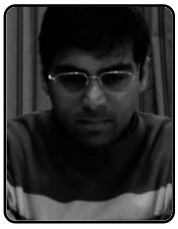
_____

3. 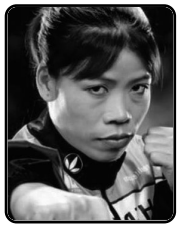
_____

4. 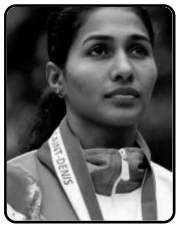
_____

5. 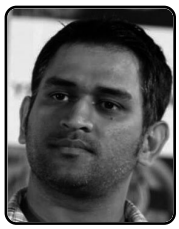
_____

III. Name the fields in which these games / sports are played. **[5 × 1 = 5]**

1. 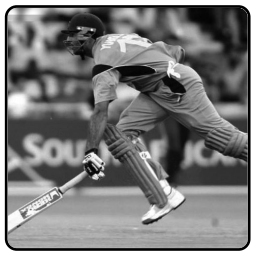

_____

2. 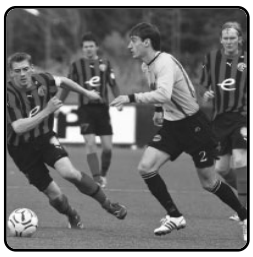

_____

3. 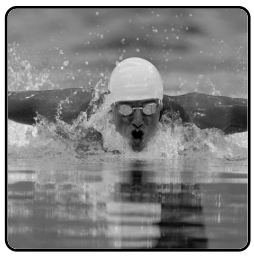

_____

4. 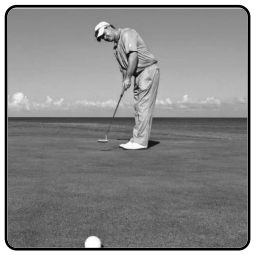

_____

5. 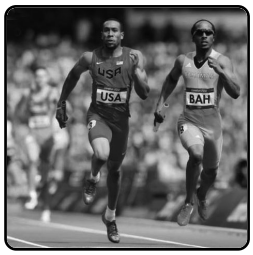

_____

Help Box

Field, Pool,

Course, Track, Pitch

IV. Match the players with their sports. **[5 × 1 = 5]**

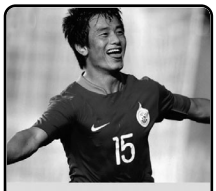
Baichung Bhutia

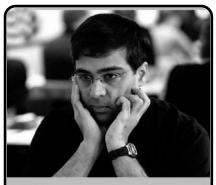
Vishwanathan Anand

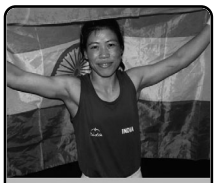
Mary Kom

Hockey

Football

Cricket

Chess

Boxing

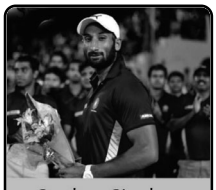
Sardara Singh

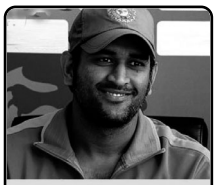
Mahendra Singh Dhoni

✯ ✯ ✯ ✯ ✯

C - 17
Lotus G.K
Text book

Syllabus:
(Lessons : 41 – 50
Pg. No's. 47 – 56)

FORMATIVE ASSESSMENT - IV

Class - 2 :: Lotus General Knowledge

Time : 1 Hour | Max. Marks : 25

25

Name : **Class :** **Section :** **Roll No.**

I. Answer the following questions. **[8 × 1 = 8]**

1. Where is Eiffel Tower located ?
2. In India, which religion has the maximum followers ?
3. Where is Gateway of India located ?
4. Where is 'Sun Temple' located ?
5. How many spokes are there in the wheel of our National Flag ?
6. What is the capital of Afghanistan ?
7. Which is the smallest country ?
8. What is the full name of Hillary Clinton ?

II. Write which religions these holy people belong to : **[5 × 1 = 5]**

1.

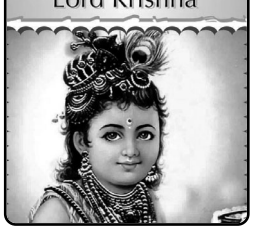

Lord Krishna

_____

2.

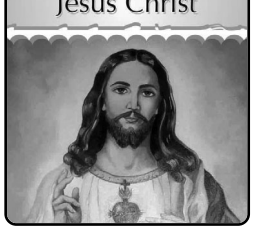

Jesus Christ

_____

3.

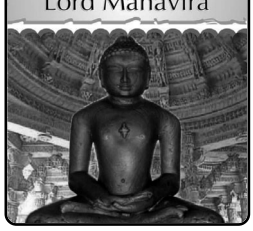

Lord Mahavira

_____

4.

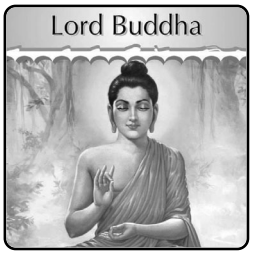

Lord Buddha

_____

5.

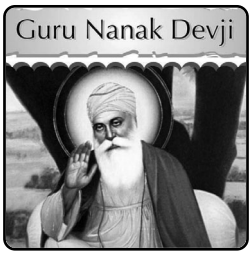

Guru Nanak Devji

_____

Help Box

Hinduism, Jainism, Christianity, Buddhism, Sikhism

III. Fill in the blanks. **[7 × 1 = 7]**

1. ..... is celebrated by Muslims. It is celebrated just after the holy month of Ramzan.
2. ..... is a world famous festival. It is the birthday celebration of Jesus Christ.
3. The Muslims offer their prayer five times each day. What is it called ? .....
4. ..... is the birthday of Guru Nanak. It is celebrated by Sikhs.
5. ..... is the major festival of Kerala. It is celebrated on the arrival of harvest season.
6. ..... is the festival of Colours.
7. ..... is celebrated in the memory of Sri Rama's return to Ayodhya after defeating Ravana.

Help Box

Holi, Onam, Gurupurab, Namaz, Eid-ul-Fitr, Christmas, Diwali

IV. Here is the list of some countries. Match them with their capitals. **[5 × 1 = 5]**

Countries		Capitals
1. Japan	( )	a) Islamabad
2. Nepal	( )	b) Tokyo
3. China	( )	c) Kathmandu
4. Pakistan	( )	d) Colombo
5. Sri Lanka	( )	e) Beijing

✯ ✯ ✯ ✯ ✯

C - 17
Lotus G.K
Text book

Syllabus:
(Chapters : 1 – 20
Pg. No's : 5 – 25)

SUMMATIVE ASSESSMENT - I

Class - 2 :: Lotus General Knowledge

Time : 2 ½ Hours | Max. Marks : 50

50

Name : Class : Section : Roll No.

I. Answer the following questions. **[10 × 1 = 10]**

1. Which is the largest animal in land ?
2. What is the favourite food of a panda ?
3. Which animal has a hump on its back ?
4. Which insect causes Malaria ?
5. Which fruit is the king of Fruits ?
6. How many sense organs do we have ?
7. How many bones are there in an adult human body ?
8. Who invented television ?
9. What does the red signal tell us ?
10. Rasgulla is the favourite dish of which place ?

II. Almost all insects have six legs. write the name of these insects. **[8 × 1 = 8]**

1. 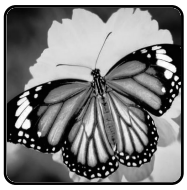 _____

2. 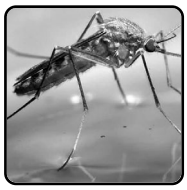 _____

3. 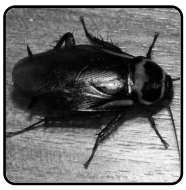 _____

4. 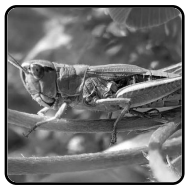 _____

5. 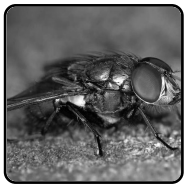 _____

6. 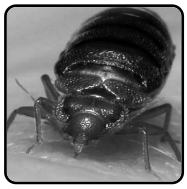 _____

7. 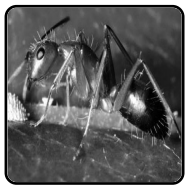 _____

8. 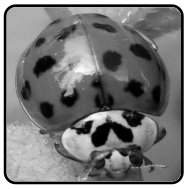 _____

Help Box

Mosquito, Beddug, Cockroach, Grasshopper, Ladybird, Butterfly, Ant, Housefly

III. See all the babies carefully and write the names of animals whose babies are these. **[8 × 1 = 8]**

I am a puppy.

1. 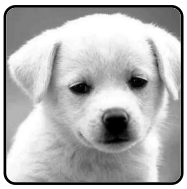

_____

I am a foal.

2. 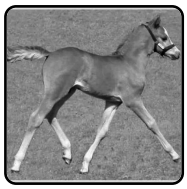

_____

I am a kitten.

3. 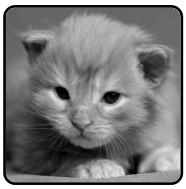

_____

I am a lamb.

4. 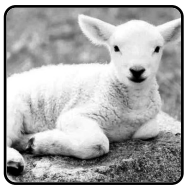

_____

I am a cub.

5. 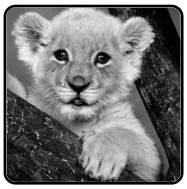

_____

I am a duckling.

6. 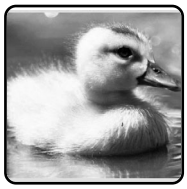

_____

I am a kid.

7. 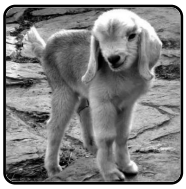

_____

I am a calf.

8. 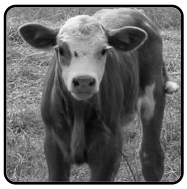

_____

Help Box

Duck, Goat, Sheep, Lion, Horse, Cat, Dog, Cow

IV. Identify these birds. **[7 × 1 = 7]**

1. 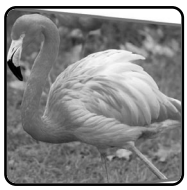

_____

2. 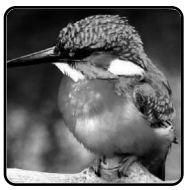

_____

3. 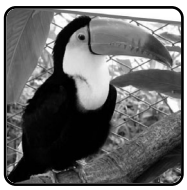

_____

4. 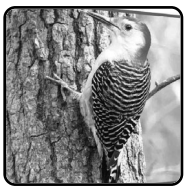

_____

5. 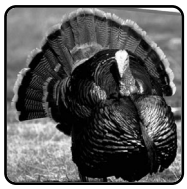

_____

6. 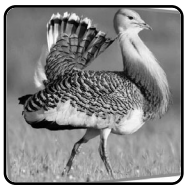

_____

7. 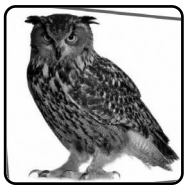

_____

Help Box

Toucan, Flamingo, Turkey, Bustard, Woodpecker, Owl, Great Kingfisher

V. Fill in the blanks. **[7 × 1 = 7]**

1) A 'dog' lives in a _____
2) A 'cow' lives in a _____
3) A 'horse' lives in a _____
4) A 'bird' lives in a _____
5) A 'rabbit' lives in a _____
6) A 'lion' lives in a _____
7) A 'fish' lives in a _____

VI. Traffic signs are for our safety. If we follow these, we can avoid accidents. Match the following traffic signs with their names. **[8 × 1 = 8]**

1. 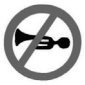 a) Left Turn
2. 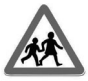 b) Railway crossing
3. 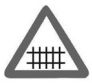 c) No horn
4. 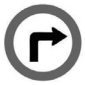 d) Right turn
5. 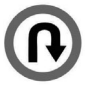 e) U – Turn
6. 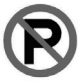 f) No parking
7. 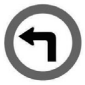 g) School ahead
8. 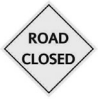 h) Road closed

VII. Tick (✓) the objects that are safe and can be used by the children and cross (✕) the others which are not safe for them. **[2 × 1 = 2]**

1. 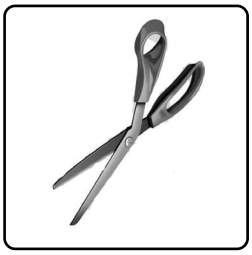 ☐

2. 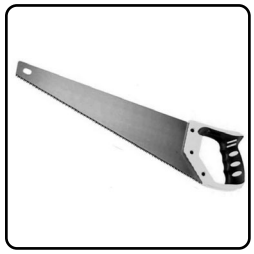 ☐

✯ ✯ ✯ ✯ ✯

C - 17
Lotus G.K
Text book

Syllabus:
(Chapters : 1 – 40
Pg. No's : 5 – 46)

SUMMATIVE ASSESSMENT - II

Class - 2 :: Lotus General Knowledge

Time : 2 ½ Hours | Max. Marks : 50

50

Name : Class : Section : Roll No.

I. Answer the following questions. **[10 × 1 = 10]**

1. Where did Jack and Jill go ?
2. Which vegetable is the king of vegetables ?
3. What is the sum total of numbers 1 to 10 ?
4. What word can be made from the jumbled letters "fiernd" ?
5. How many seconds make 1 hour ?
6. Which fruit is the king of fruits ?
7. How many players are there in each team of hockey ?
8. What is a place which is surround by water called ?
9. Which is the largest bird ?
10. Who is called the Master Blaster ?

II. Tick (✓) the right option. **[8 × 1 = 8]**

1. Swimming is to pool as cooking is to .....

   a) School ☐ b) Kitchen ☐ c) Garden ☐

2. Teacher is to school as doctor is to .....

   a) Hospital ☐ b) Police station ☐ c) Post office ☐

3. Pear is to fruit as potato is to .....

   a) Dryfruit ☐ b) Fruit ☐ c) Vegetable ☐

4. Happy is to sad as hot is to .....

   a) Cold ☐ b) Warm ☐ c) Dirty ☐

5. Milk is to cow as eggs are to .....

a) Monkey ☐ b) Hen ☐ c) Bat ☐

6. Sachin Tendulkar is to cricket as Sania Mirza is to .....

a) Baseball ☐ b) Basketball ☐ c) Lawn Tennis ☐

7. Open is to close as near is to .....

a) Far ☐ b) Big ☐ c) Tall ☐

8. Little is to small as large is to .....

a) Short ☐ b) Huge ☐ c) Medium ☐

III. Write the names of these flowers. **[9 × 1 = 9]**

1. 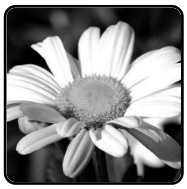

_____

2. 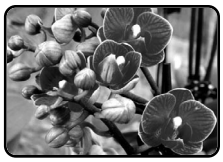

_____

3. 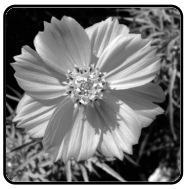

_____

4. 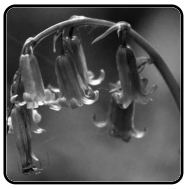

_____

5. 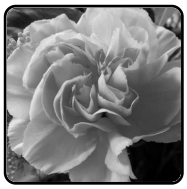

_____

6. 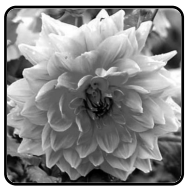

_____

7. 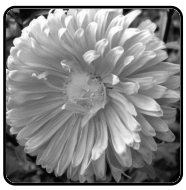

_____

8. 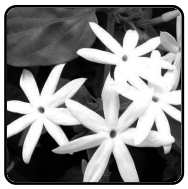

_____

9. 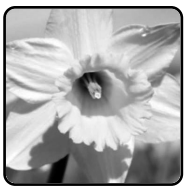

_____

Help Box

Jasmine, Aster, Orchid, Daisy, Daffodil, Bluebell, Dahlia, Carnation, Cosmos.

IV. Fill in the blanks using the 'Help Box'. **[6 × 1 = 6]**

1. A land rumbling noise during a storm .....
2. An instrument used for measuring rain is .....
3. Little drops of water found on leaves and flowers in a cold night .....

4. A violent tropical storm in which the air goes round and round.....

5. Water droplets falling from the clouds on the ground is called .....

6. The season during which it rains the most .....

Help Box

Rain, Cyclone, Thunder, Monsoon, Rain guage, Dew

V. Write the names of the following activities using the 'Help Box' **[6 × 1 = 6]**

1. 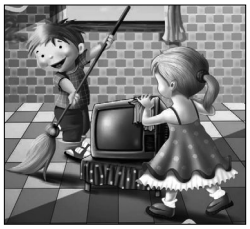

_____

2. 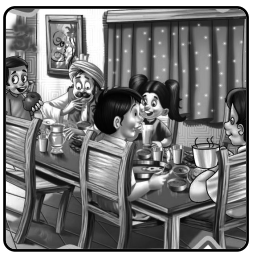

_____

3. 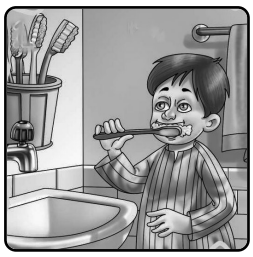

_____

4. 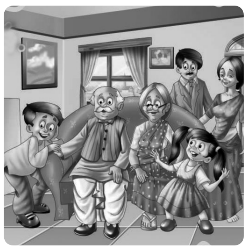

_____

5. 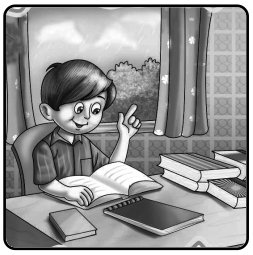

_____

6. 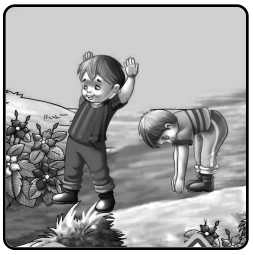

_____

Help Box

Clean your room, Brush twice a day, Eat together

Develop good study habits, Exercise regularly, care for grand parents.

VI. Look at the pictures and unjumble the letters to get the correct names of the swings and slides shown below. **[4 × 1 = 4]**

1. 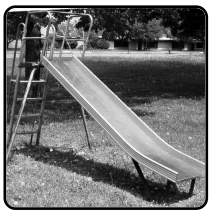

D I S L E

2. 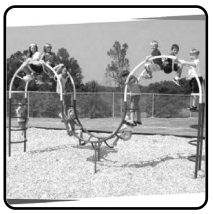

N I S W G

3. 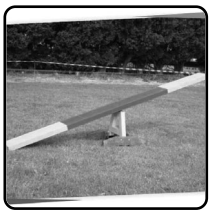

E S E A S W

4. 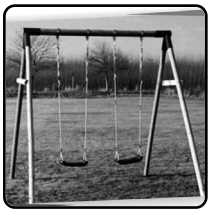

B L C I M E R

VII. India is famous for its variety of food. we all love delicious food. Match the following dishes with the places where these are liked the most. [5 × 1 = 5]

1.	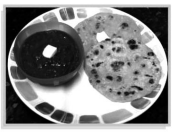	Makki ki Roti Sarso Ka Saag	•	• a) Tamil Nadu.
2.	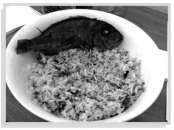	Rice and Fish	•	• b) West Bengal
3.	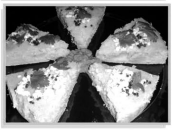	Dhokla	•	• c) Rajasthan
4.	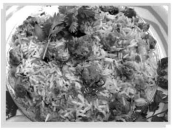	Biryani	•	• d) Gujarat
5.	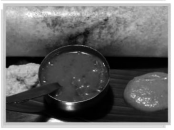	Idli Dosa	•	• e) Hyderabad
6.	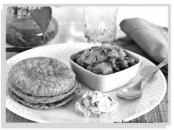	Puri Bhaji	•	• f) Uttar Pradesh
7.	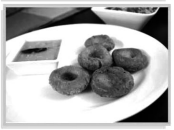	Bati-churma	•	• g) Punjab

VIII. Given below are few words. Add a letter to each one of them to form a new word. Take help from the picture clues. [2 × 1 = 2]

1. 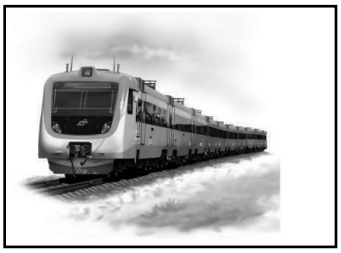

Rain

☐ ☐ ☐ ☐ ☐

2. 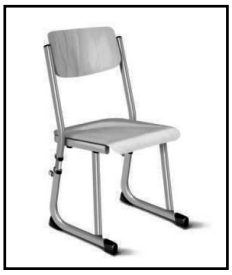

Hair

☐ ☐ ☐ ☐ ☐

☆ ☆ ☆ ☆ ☆

C - 17
Lotus G.K
Text book

Syllabus:
(Chapters : 1 – 58)
Pg. No's : 5 – 64)

SUMMATIVE ASSESSMENT - III

Class - 2 :: Lotus General Knowledge

Time : 2 ½ Hours | Max. Marks : 50

50

Name : Class : Section : Roll No.

I. Answer the following questions. **[10 × 1 = 10]**

1. Which is the smallest country ?
2. Dairy Milk is the brand name of which item ?
3. Which instrument is used to check the purity of milk ?
4. What is the full name of Hillary Clinton ?
5. What is the new name of Orissa ?
6. Write two rhyming words of 'Hare'.
7. What is the currency of Sri Lanka ?
8. How many spokes are there in the wheel of our National Flag ?
9. Where is 'Sun Temple' located ?
10. When do we celebrate Republic Day ?

II. Tick (✓) the right option. **[7 × 1 = 7]**

1. ..... is the major festival of Kerala. It is celebrated on the arrival of harvest season.
2. ..... is a world famous festival. It is the birthday celebration of Jesus Christ.
3. ..... is celebrated in the memory of Sri Rama's return to Ayodhya after defeating Ravana.
4. ..... is the festival of colours.
5. The Muslims offer their prayer five times each day. What is it called ? .....

6. ..... is the birthday of Guru Nanak. It is celebrated sikhs.

7. ..... is celebrated by Muslims. It is celebrated just after the holy month of Ramzan.

Help Box

Holi, Onam, Gurupurab, Namaz, Eid-ul-Fitr, Christmas, Diwali.

III. Look at the pictures of the seven new wonders of the world and write their names. use 'Help Box'. **[7 × 1 = 7]**

1. 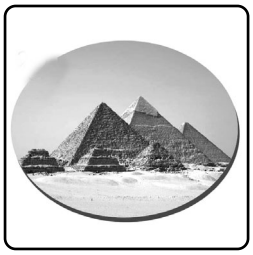

_____

2. 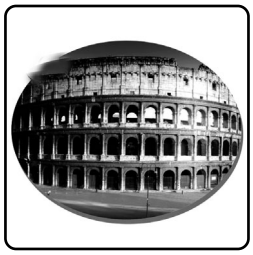

_____

3. 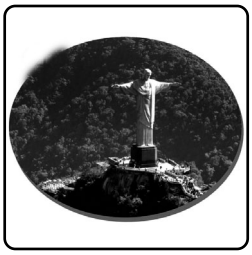

_____

4. 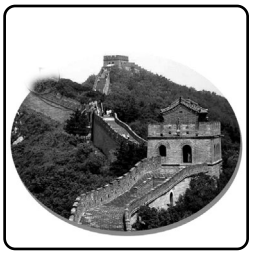

_____

5. 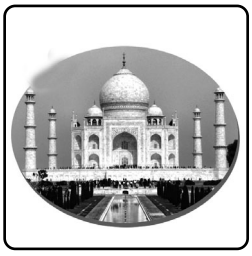

_____

6. 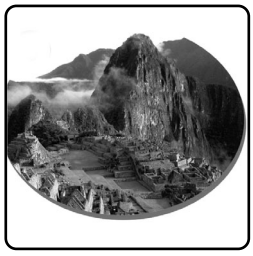

_____

7. 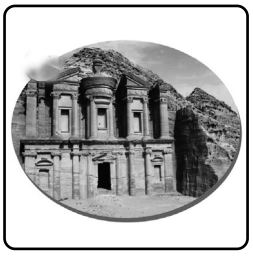

_____

Help Box

Pyramid of Giza, Machu Picchu, Roman Colosseum, Great wall of China, Ruins of Petra, Taj Mahal, Statue of Christ the Redeemer.

IV. Write where these world famous structures are located. **[5 × 1 = 5]**

1. 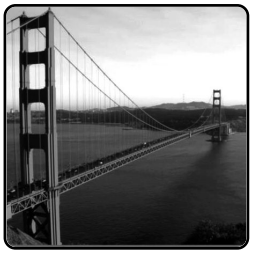

Golden Gate Bridge

_____

2. 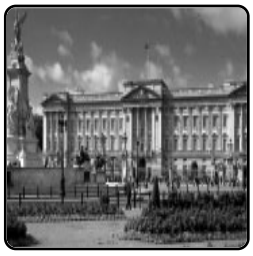

Buckingham Palace

_____

3. 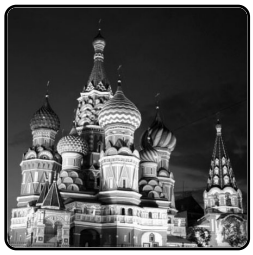

Red Square

_____

4. 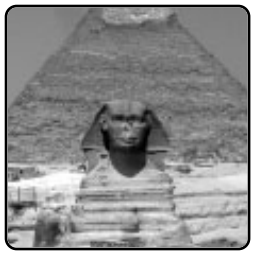

Great sphinx of Giz

_____

5. 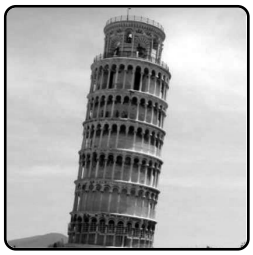

Leaning Tower of Pisa

_____

Help Box

Egypt, USA,

England, Russia, Italy.

V. Write the names of folk dances of each state by using the 'Help Box'.[5 × 1 = 5]

1) Gujarat _____

2) Rajasthan _____

3) Uttar Pradesh _____

4) Punjab _____

5) Odisha _____

6) Assam _____

7) West Bengal _____

8) Andhra Pradesh _____

Help Box

Bihu, Kathak, Garba, Chhau, Kuchipudi, Odissi, Bhangra, Ghoomar.

VI. Tick (✓) the objects that are safe and can be used by the children and cross (x) the others which are not safe for them. **[10 × 1 = 10]**

1. 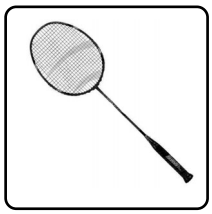

2. 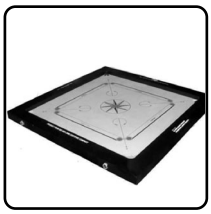

3. 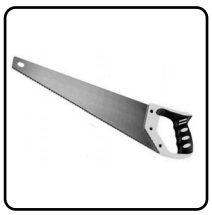

4. 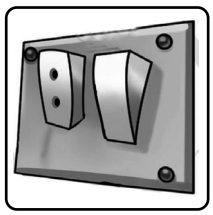

5. 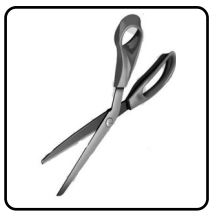

6. 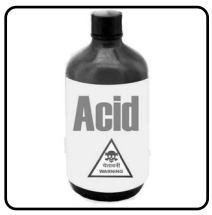

7. 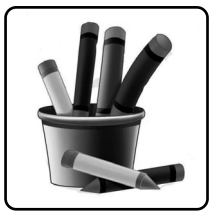

8. 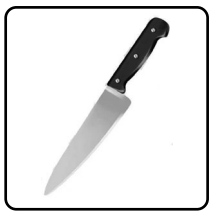

9. 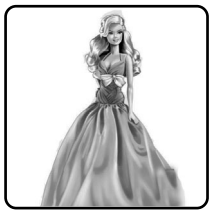

10. 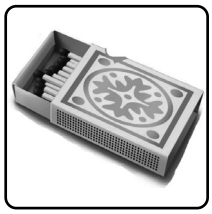

VII. Tick (✓) the right option. **[3 × 1 = 3]**

1. Milk is to cow as eggs are to .....

   a) Monkey ☐ b) Hen ☐ c) Bat ☐

2. Open is to close as near is to .....

   a) Far ☐ b) Big ☐ c) Tall ☐

3. Happy is to sad as hot is to .....

   a) Cold ☐ b) Warm ☐ c) Dirty ☐

VIII. There are some important days which we celebrate every year. Write their names in the boxes. **[3 × 1 = 3]**

1.

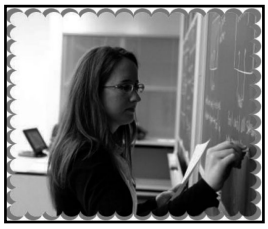

We celebrate this day to give respect to the teachers.

☐☐☐☐☐☐☐ ' ☐ DAY

2.

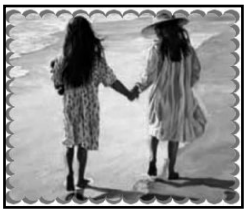

We dedicate this day to our friends

☐☐☐☐☐☐☐☐☐☐ DAY

3.

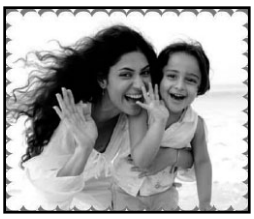

We celebrate it to honour our mothers and their motherhood.

☐☐☐☐☐ ' ☐ DAY

✯ ✯ ✯ ✯ ✯