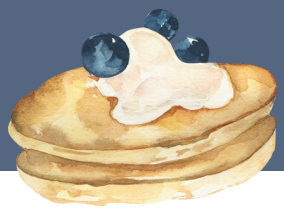

BLUEBERRY PANCAKES

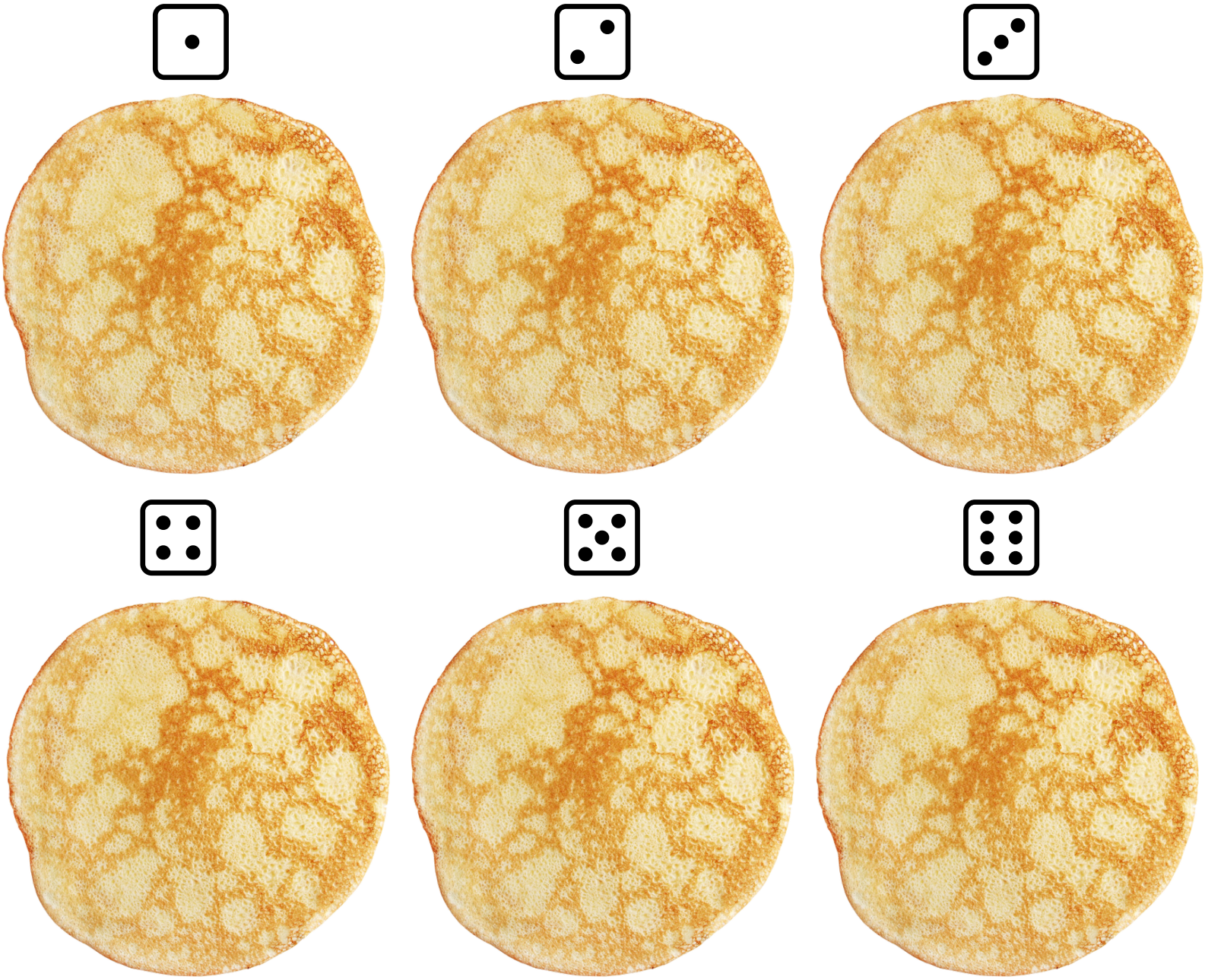

PROBABILITY CHART

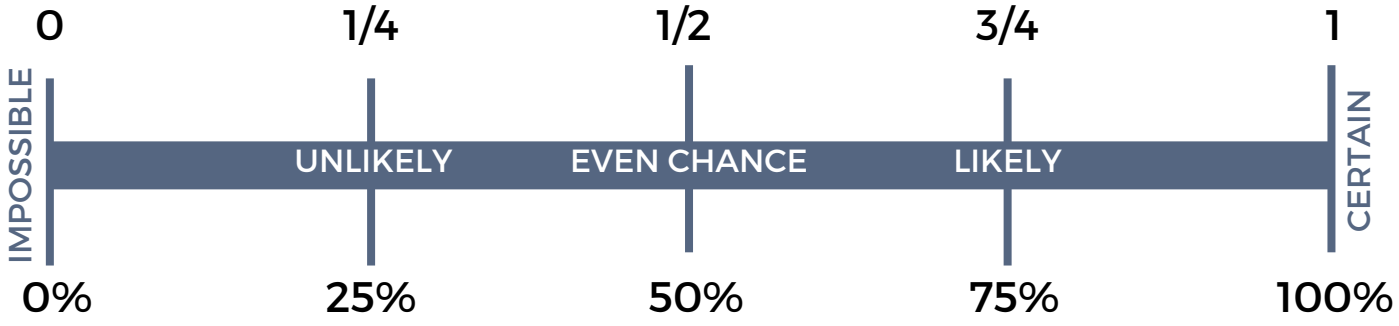

Created by: Lindsey Carroll with Driven By Grace (DrivenbyGrace.com)

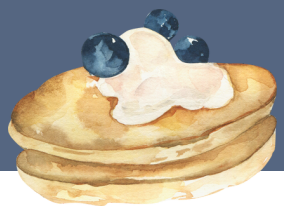

BLUEBERRY PANCAKES EXAMPLE (15 BLUEBERRIES)

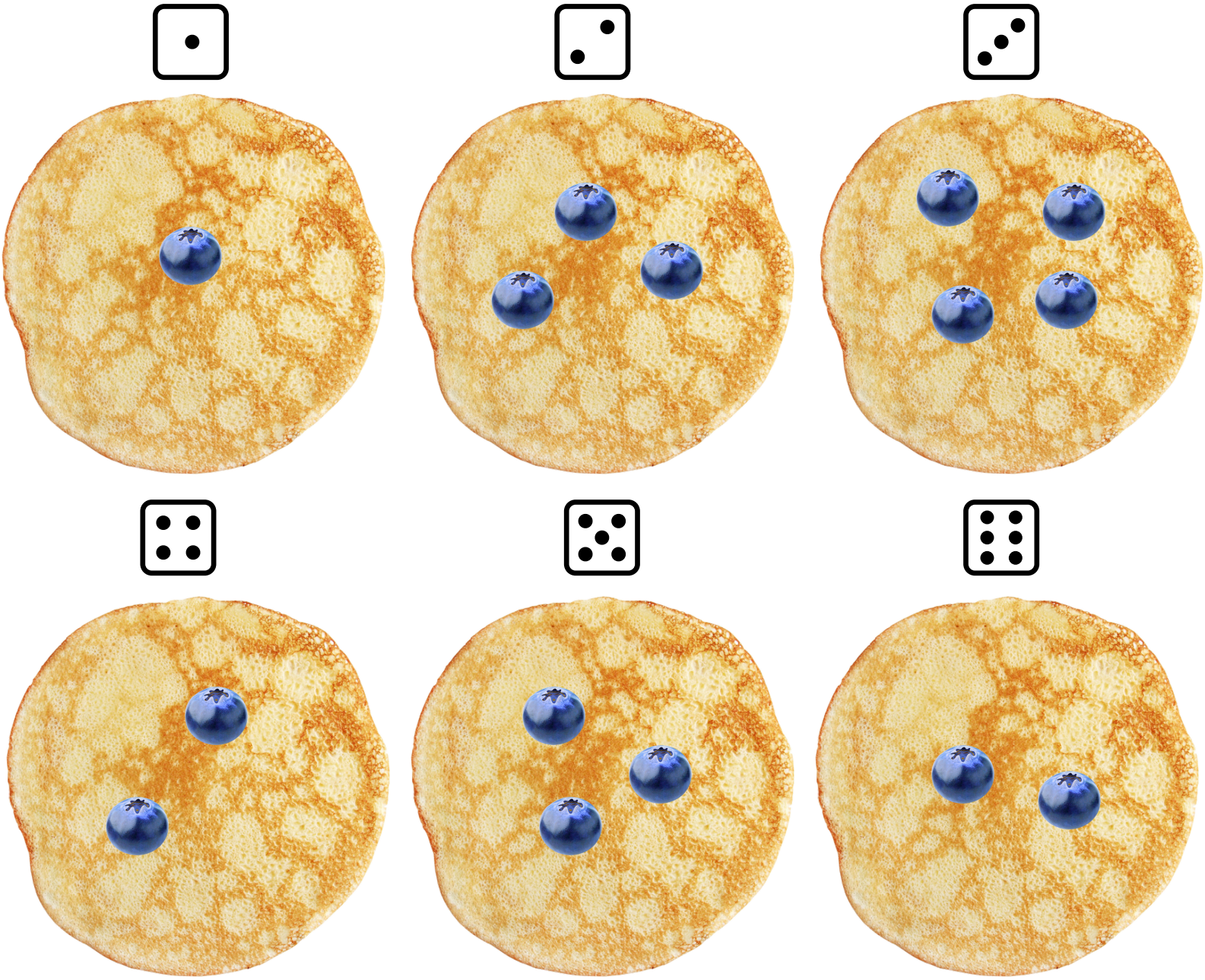

	RESULTS	PROBABILITY
1. How many pancakes got **ONE** blueberry only?	1/6	17% - Unlikely
2. How many pancakes got **TWO** or **THREE** blueberries only?	4/6 (or 2/3)	66% = Likely
3. How many pancakes got **FOUR** or **more** blueberries?	1/6	17% = Unlikely
4. Were there any **outliers** in the results?	Yes - 1 and 4 blueberries	Unlikely

Created by: Lindsey Carroll with Driven By Grace (DrivenbyGrace.com)

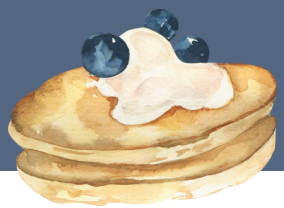

BLUEBERRY PANCAKES (TUTOR)
15 BLUEBERRIES EXAMPLE

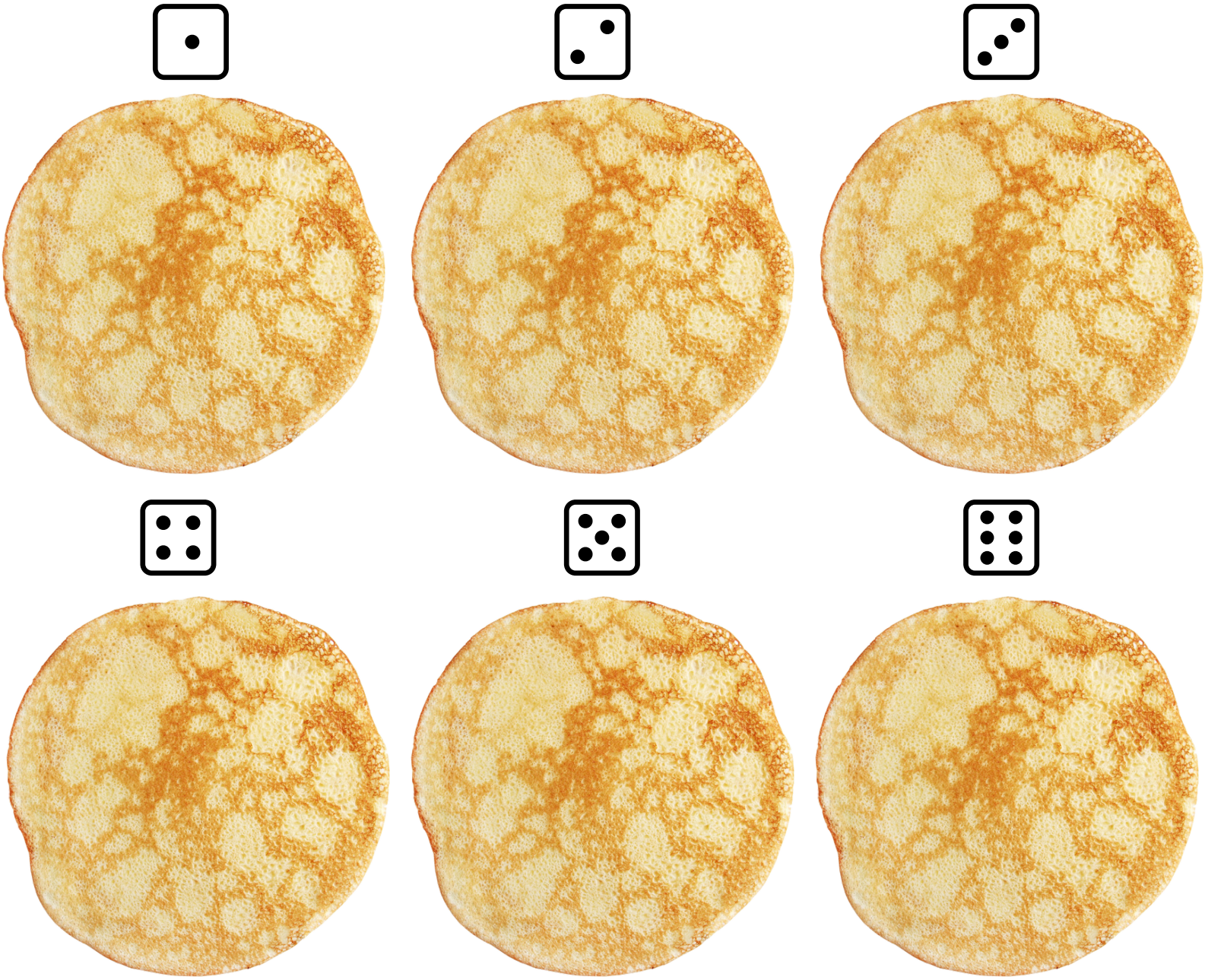

	RESULTS	PROBABILITY
1. How many pancakes got **ONE** blueberry only?		
2. How many pancakes got **TWO** or **THREE** blueberries only?		
3. How many pancakes got **FOUR** or **more** blueberries?		
4. Were there any **outliers** in the results?		

Created by: Lindsey Carroll with Driven By Grace (DrivenbyGrace.com)

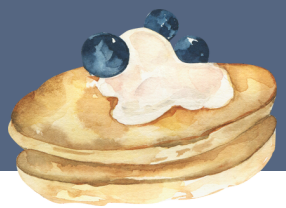

BLUEBERRY PANCAKES STUDENTS (30 BLUEBERRIES)

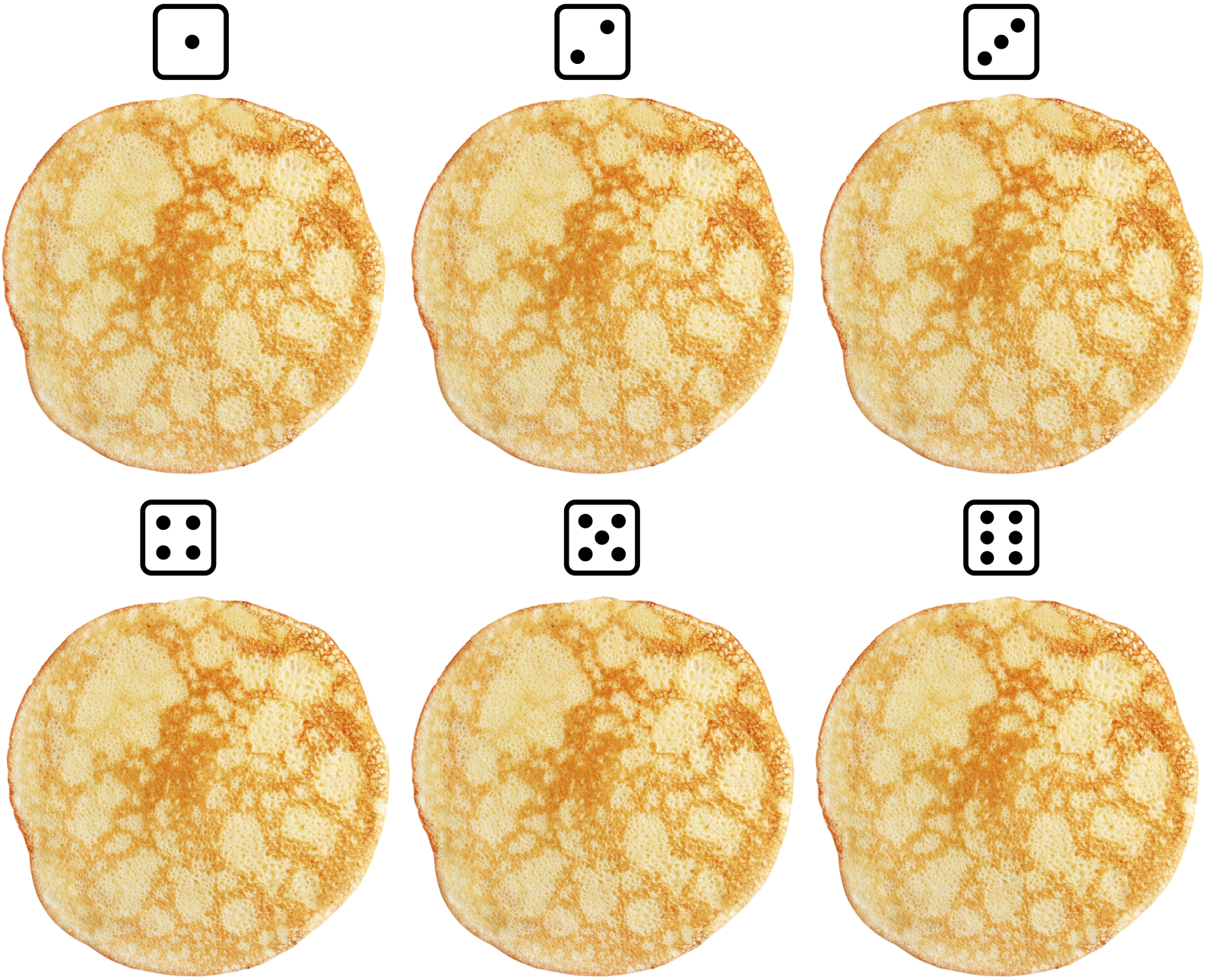

	RESULTS	PROBABILITY
1. How many pancakes got **ONE** blueberry only?		
2. How many pancakes got **TWO** or **THREE** blueberries only?		
3. How many pancakes got **FOUR** or **more** blueberries?		
4. Were there any **outliers** in the results?		

Created by: Lindsey Carroll with Driven By Grace (DrivenbyGrace.com)