




I need your help counting the fall items pictured above!
Write the number you find next to each item!

Bonus points if you can sum the total number of items on the page! The answers are on page 2















Bonus—
Sum Total



The answers are below! Did you get the bonus question right?

$$4 + 5 + 6 + 7 + 8 + 9 = 39!$$



tyy



4



5



6



7



8



9

Bonus—
Sum Total

39