FITZROY MATHS

Test

Fill in the cheque. Pay Mary Smith on the 28th of July 2016.

Bank of Australia

Date ___ / ___ / 20

Pay _____

The sum of _____

_____

_____

PAID BY: Jane Lee

NOT NEGOTIABLE

$658.00

SIGNATURE _____

Follow the pattern.

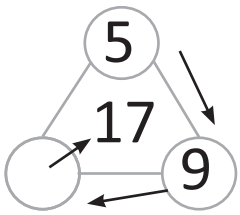

Add each pair to get the number above.

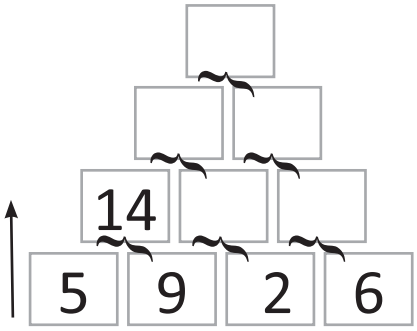

Complete the addition square.

25	35	
30	20	
		110

Write these numbers in Roman numerals.

54 _____ 140 _____

89 _____ 250 _____

32 _____ 456 _____

Show the biggest and smallest numbers you can make from each set of digits.

1 3 4 9 7

the smallest number is [ ]

the biggest number is [ ]

Work out what x represents.

$4 + x = 10$	$5 + x = 13$	$2 + x = 11$
$x =$	$x =$	$x =$
$3 + x = 11$	$6 + x = 12$	$7 + x = 14$
$x =$	$x =$	$x =$