Accelerated Studies in Physics and Chemistry

A Mastery-Oriented Curriculum

John D. Mays

Second Edition

NOVARE
SCIENCE & MATH

Austin, Texas
2018

© 2012, 2018 Novare Science & Math LLC

All rights reserved. Except as noted below, no part of this book may be reproduced or transmitted in any form or by any means, electronic or mechanical, including photocopying, recording, or by information storage and retrieval systems, without the written permission of the publisher, except by a reviewer who may quote brief passages in a review.

All images attributed to others under any of the Wikimedia Commons licenses, such as CC-BY-SA-3.0 and others, may be freely reproduced and distributed under the terms of those licenses.

Copyright for all images attributed to CERN belong to CERN, for the benefit of the CMS Collaboration.

Scriptural quotations are from The Holy Bible, English Standard Version, copyright © 2001 by Crossway Bibles, a publishing ministry of Good News Publishers. Used by permission. All rights reserved.

Published by Novare Science & Math.

novarescienceandmath.com

Printed in the United States of America.

ISBN: 978-0-9989833-4-9

Novare Science & Math is an imprint of Novare Science & Math LLC.

Cover design by Scarlett Rugers, scarlettrugers.com.

NOVARE
SCIENCE & MATH

For a catalog of titles published by Novare Science & Math, visit novarescienceandmath.com.

Preface for Teachers xiv

Preface for Students xxii
A Solid Study Strategy xxiv

Chapter 1
The Nature of Scientific Knowledge 2
1.1 Modeling Knowledge 3
1.1.1 Kinds of Knowledge 3
1.1.2 What is Truth and How Do We Know It? 4
1.1.3 Propositions and Truth Claims 5
1.1.4 Truth and Scientific Claims 7
1.1.5 Truth vs. Facts 7
1.1.6 Revelation of Truth 8
1.1.7 Relating Scientific Knowledge and Truth 9
1.2 The Cycle of Scientific Enterprise 9
1.2.1 Science 9
1.2.2 Theories 10
1.2.3 Hypotheses 12
1.2.4 Experiments 13
1.2.5 Analysis 13
1.2.6 Review 14
1.3 The Scientific Method 14
1.3.1 Conducting Reliable Experiments 14
1.3.2 Experimental Variables 15
1.3.3 Experimental Controls 16
Do you know ... Double-blind experiments 17
Chapter 1 Exercises 18
Do you know ... Hero Sir Humphry Davy 19

Chapter 2
Motion 20
2.1 Computations in Physics 21
2.1.1 The Metric System 22
2.1.2 MKS Units 23
Do you know ... Defining base units 23
2.1.3 Dimensional Analysis 24
2.1.4 Accuracy and Precision 24
2.1.5 Significant Digits 25
2.1.6 Scientific Notation 29
2.1.7 Problem Solving Methods 30
2.2 Motion 30
2.2.1 Velocity 31
Universal Problem Solving Method 32
2.2.2 Acceleration 35
2.2.3 Graphical Analysis of Motion 38
2.3 Planetary Motion and the Copernican Revolution 41
2.3.1 Science History and the Science of Motion 41
2.3.2 Aristotle 42

2.3.3 Ptolemy 43
2.3.4 The Ptolemaic Model 43
2.3.5 The Ancient Understanding of the Heavens 45
2.3.6 The Ptolemaic Model and Theology 47
2.3.7 Copernicus and Tycho 49
2.3.8 Kepler and the Laws of Planetary Motion 51
2.3.9 Galileo 54
2.3.10 Newton, Einstein, and Gravitational Theory 57
Do you know ... The first monster telescope 59
Chapter 2 Exercises 60
Do you know ... Saturn 65

Chapter 3
Newton's Laws of Motion 66
3.1 Matter, Inertia, and Mass 67
3.2 Newton's Laws of Motion 68
3.2.1 The Three Laws of Motion 68
3.2.2 Actions and Reactions 73
3.2.3 Showing Units of Measure in Computations 74
3.2.4 Weight 75
3.2.5 Applying Newton's Laws of Motion 76
Thinking About Newton's Laws of Motion 78
3.2.6 How a Rocket Works 79
3.3 Newton's Laws of Motion and Momentum 80
Do you know ... Gravity and elliptical orbits 81
Chapter 3 Exercises 82
Do you know ... Isaac Newton's tomb 85

Chapter 4
Variation and Proportion 86
4.1 The Language of Nature 87
4.2 The Mathematics of Variation 88
4.2.1 Independent and Dependent Variables 88
4.2.2 Common Types of Variation 88
4.2.3 Normalizing Equations 90
Chapter 4 Exercises 92

Chapter 5
Energy 104
5.1 What is Energy? 105
5.1.1 Defining Energy 105
5.1.2 The Law of Conservation of Energy 106
5.1.3 Mass-Energy Equivalence 106
5.2 Energy Transformations 106
5.2.1 Forms of Energy 106
5.2.2 Energy Transfer 107
5.2.3 The "Energy Trail" 108
Do you know ... Caloric theory 110
5.2.4 The Effect of Friction on a Mechanical System 111

5.2.5 Energy "Losses" and Efficiency 112
5.3 Calculations With Energy 113
5.3.1 Gravitational Potential Energy and Kinetic Energy 113
5.3.2 Work 116
Do you know ... Nuclear energy calculations (just for fun!) 118
5.3.3 Applying Conservation of Energy 120
5.3.4 Conservation of Energy Problems 121
Do you know ... The expanding universe and dark energy 125
5.3.5 Energy in the Pendulum 126
Chapter 5 Exercises 127

Chapter 6
Heat and Temperature 132
6.1 Measuring Temperature 133
6.1.1 Temperature Scales 133
6.1.2 Temperature Unit Conversions 134
6.2 Energy In Substances 135
6.2.1 How Atoms Possess Energy 135
Do you know ... The velocity of air molecules 136
6.2.2 Internal Energy, Thermal Energy, and Temperature 136
6.2.3 Absolute Zero 137
6.2.4 Thermal Equilibrium 137
6.3 Heat Transfer Processes 137
6.3.1 Heat Conduction In Nonmetal Solids 137
6.3.2 Heat Conduction in Metals 138
6.3.3 Convection 140
6.3.4 Radiation 140
6.4 The Kinetic Theory of Gases 142
6.5 Thermal Properties of Substances 143
6.5.1 Specific Heat Capacity 143
6.5.2 Thermal Conductivity 143
6.5.3 Heat Capacity vs. Thermal Conductivity 144
Chapter 6 Exercises 146
Do you know ... The temperature in outer space 149

Chapter 7
Waves, Sound, and Light 150
7.1 Modeling Waves 151
7.1.1 Describing Waves 152
7.1.2 Categorizing Waves 152
7.1.3 Modeling Waves Mathematically 154
7.2 Wave Interactions 157
7.2.1 Reflection 157
7.2.2 Refraction 157
7.2.3 Dispersion 158
7.2.4 Diffraction 158
7.2.5 Resonance 159
7.2.6 Interference 162
Do you know ... Resonant frequencies in skyscrapers 163

7.3 Sound Waves 165
7.3.1 Pressure Variations in Air 165
7.3.2 Frequencies of Sound Waves 165
7.3.3 Loudness of Sound 167
7.3.4 Connections Between Scientific and Musical Terms 167
Do you know ... Sonic booms 168
7.4 The Electromagnetic Spectrum and Light 168
Chapter 7 Exercises 171

Chapter 8
Electricity and DC Circuits 174
8.1 The Amazing History of Electricity 175
8.1.1 Greeks to Gilbert 176
8.1.2 18th-Century Discoveries 176
Intriguing Similarities between Gravity and Electricity 177
8.1.3 19th-Century Breakthroughs 178
8.2 Charge and Static Electricity 180
8.2.1 Electric Charge 180
8.2.2 How Static Electricity Forms 182
Do you know ... Plasmas 183
Do you know ... The first color photograph 186
8.3 Electric Current 186
8.3.1 Flowing Charge 186
8.3.2 Why Electricity Flows So Easily in Metals 186
8.3.3 The Water Analogy 187
8.4 DC Circuit Basics 189
8.4.1 AC and DC Currents 189
8.4.2 DC Circuits and Schematic Diagrams 189
8.4.3 Two Secrets 191
8.4.4 Electrical Variables and Units 192
8.4.5 Ohm's Law 193
8.4.6 What Exactly Are Resistors and Why Do We Have Them? 195
8.4.7 Through? Across? In? 196
8.4.8 Voltages Are Relative 196
8.4.9 Power in Electrical Circuits 197
8.4.10 Tips on Using Metric Prefixes in Circuit Problems 199
8.5 Multi-Resistor Circuits 200
8.5.1 Two-Resistor Networks 200
8.5.2 Equivalent Resistance 203
8.5.3 Significant Digits in Circuit Calculations 205
8.5.4 Larger Resistor Networks 205
8.6 Solving DC Circuits 209
8.6.1 Kirchhoff's Laws 209
Do you know ... Rectifiers and inverters 212
8.6.2 Putting it All Together to Solve DC Circuits 212
Do you know ... The war of currents 219
Chapter 8 Exercises 220

Chapter 9
Fields and Magnetism 230
9.1 Three Types of Fields 231
9.2 Laws of Magnetism 233
9.2.1 Ampère's Law 233
9.2.2 Faraday's Law of Magnetic Induction 233
9.2.3 The Right-Hand Rule 235
9.3 Magnetic Devices 236
9.3.1 Solenoids 236
9.3.2 Motors and Generators 237
9.3.3 Transformers 239
Do you know ... The first transformers 242
Chapter 9 Exercises 244

Chapter 10
Substances 246
10.1 Review of Some Basics 247
10.2 Types of Substances 248
10.2.1 Major Types of Substances 248
10.2.2 Elements 248
10.2.3 Compounds 253
10.2.4 Heterogeneous Mixtures 254
10.2.5 Homogeneous Mixtures 255
10.3 Solubility 257
Do you know ... Carbon structures 258
10.4 Phases and Phase Transitions 259
10.4.1 The Phases of Matter 259
10.4.2 Evaporation 263
Do you know ... The triple point 263
10.4.3 Sublimation 265
Do you know ... Crystalline beauty 265
10.5 Physical and Chemical Properties and Changes 266
10.5.1 Physical Properties 266
10.5.2 Chemical Properties 267
Do you know ... The crystal structure of ice 268
10.5.3 Physical and Chemical Changes 268
Chapter 10 Exercises 270

Chapter 11
Historical Atomic Models and Density 272
11.1 The History of Atomic Models 273
11.1.1 Ancient Greece 273
11.1.2 The Scientific Revolution 274
11.1.3 Dalton's Model 276
11.1.4 New Discoveries 277
11.2 Density 282
11.2.1 Volume 282
11.2.2 Density Calculations 282
Chapter 11 Exercises 286

Chapter 12
The Bohr and Quantum Atomic Models 290
12.1 The Bohr Model 291
12.1.1 Bohr's Planetary Model 291
12.1.2 Atomic Spectra 292
12.2 The Quantum Model 297
12.2.1 Quantum Numbers and Orbitals 297
Do you know ... Energy transitions in the hydrogen atom 298
12.2.2 Electron Configurations 302
12.3 Atomic Masses and Isotopes 302
12.3.1 Atomic Number, Atomic Mass, and Mass Number 302
12.3.2 Isotopes 303
Chapter 12 Exercises 304

Chapter 13
Atomic Bonding 306
13.1 Bonds and Valence Electrons 307
13.1.1 The Science of Atoms 307
13.1.2 The Three Types of Atomic Bonds 308
13.1.3 Valence Electrons and Atomic Shells 309
13.1.4 Goals Atoms Seek to Fulfill 310
13.1.5 Why Some Elements Are More Reactive than Others 311
13.2 Metallic Bonding 312
13.3 Ionic Bonds 313
13.3.1 Bonding by Electron Transfer 313
13.3.2 Valence Numbers and Ionic Compound Binary Formulas 315
13.4 Covalent Bonds 316
13.4.1 Bonding by Electron Sharing 316
13.4.2 Electron Dot Diagrams and Octets 317
13.4.3 Diatomic Gases 319
13.5 Hydrogen 319
13.6 Polyatomic Ions 320
Do you know... X-ray crystallography 321
Chapter 13 Exercises 322

Chapter 14
Chemical Reactions 326
14.1 Chemical Equations 327
14.2 Four Types of Chemical Reactions 328
14.2.1 Synthesis Reactions 328
14.2.2 Decomposition Reactions 329
14.2.3 Single Replacement Reactions 329
14.2.4 Double Replacement Reactions 331
14.3 Other Reactions 331
14.3.1 Salts 332
14.3.2 Combustion Reactions 332
14.3.3 Oxidation Reactions 333
14.3.4 Redox Reactions 333
14.3.5 Precipitation Reactions 334

14.3.6 Acid-Base Reactions 335
14.4 Balancing Chemical Equations 338
14.4.1 The Law of Conservation of Mass 338
14.4.2 Balancing Chemical Equations 338
Do you know... Metal pickling 339
14.5 Energy in Chemical Reactions 342
14.5.1 Activation Energy 342
14.5.2 Exothermic and Endothermic Reactions 343
14.6 Reaction Rates and Collision Theory 344
Chapter 14 Exercises 346

Glossary 348

Appendix A
Reference Data 370

Appendix B
Chapter Equations and Objectives Lists 372

Appendix C
Laboratory Experiments 380
C.1 Important Notes 380
C.2 Lab Journals 380
C.3 Experiments 381
Experiment 1 The Pendulum Experiment 381
Experiment 2 The Soul of Motion Experiment 384
Experiment 3 The Hot Wheels Experiment 389
Experiment 4 DC Circuits 391
Experiment 5 Solubility 398
Experiment 6 Density 402

Appendix D
Scientists to Know About 405

Appendix E
Unit Conversions Tutorial 406

Appendix F
Making Accurate Measurements 410
F.1 Parallax Error 410
F.2 Measurements with a Meter Stick or Rule 411
F.3 Liquid Measurements 411
F.4 Measurements with a Triple-Beam Balance 412
F.5 Measurements with an Analog Thermometer 412

Appendix G
References 413

Image Credits 415

Index 419

CHAPTER 1

The Nature of Scientific Knowledge

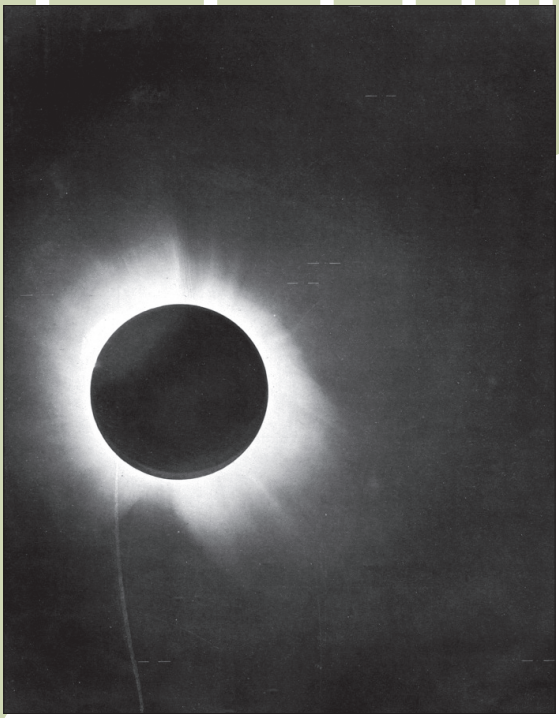

Theory → Hypothesis → Experiment

In 1915, Albert Einstein produced his general theory of relativity. In 1917, Einstein announced an amazing new hypothesis: according to the theory, light traveling through space bends as it passes near a star. In 1919, this hypothesis was confirmed by teams under the leadership of Sir Arthur Eddington, using photographs taken of stars positioned near the sun in the sky during a solar eclipse.

The image above is a positive created from one of Eddington's negatives.

OBJECTIVES

After studying this chapter and completing the exercises, students will be able to do each of the following tasks, using supporting terms and principles as necessary:

1. Define science, theory, hypothesis, and scientific fact.
2. Explain the difference between truth and scientific facts and describe how we obtain knowledge of each.
3. Describe the difference between General Revelation and Special Revelation and relate these to our definition of truth.
4. Describe the "Cycle of Scientific Enterprise," including the relationships between facts, theories, hypotheses, and experiments.
5. Explain what a theory is and describe the two main characteristics of a theory.
6. Explain what is meant by the statement, "a theory is a model."
7. Explain the role and importance of theories in scientific research.
8. State and describe the steps of the "scientific method."
9. Define explanatory, response, and lurking variables in the context of an experiment.
10. Explain why experiments are designed to test only one explanatory variable at a time. Use the procedures the class followed in the Pendulum Experiment as a case in point.
11. Explain the purpose of the control group in an experiment.
12. Describe the possible implications of a negative experimental result. In other words, if the hypothesis is not confirmed, explain what this might imply about the experiment, the hypothesis, or the theory itself.

1.1 Modeling Knowledge

1.1.1 Kinds of Knowledge

There are many different kinds of knowledge. One kind of knowledge is *truth*. As Christians, we are very concerned about truth because of its close relation to knowledge revealed to us by God. The facts and theories of science constitute a different kind of knowledge, and as students of the natural sciences we are also concerned about these.

Some people handle the distinction between the truths of the faith and scientific knowledge by referring to religious teachings as one kind of truth and scientific teaching as a different kind of truth. The problem here is that there are not different kinds of truth. There is only *one* truth, but there *are* different kinds of knowledge. Truth is one kind of knowledge, and scientific knowledge is a different kind of knowledge.

We are going to unpack this further over the next few pages, but here is a taste of where we are going. Scientific knowledge is not static. It is always changing as new discoveries are made. On the other hand, the core teachings of Christianity do not change. They are always true. We know this because God reveals them to us in his Word, which is true. This difference between scientific knowledge and knowledge from Scripture indicates to us that the knowledge we have from the Scriptures is a different kind of knowledge than what we learn from scientific investigations.

I have developed a model of knowledge that emphasizes the differences between what God reveals to us and what scientific investigations teach us. This model is not perfect (no

model is), nor is it exhaustive, but it is very useful, as all good models are. Our main goal in the next few sections is to develop this model of knowledge. The material in this chapter is crucial if you wish to have a proper understanding of what science is all about.

To understand science correctly, we need to understand what we mean by scientific knowledge. Unfortunately, there is much confusion among non-scientists about the nature of scientific knowledge and this confusion often leads to misunderstandings when we talk about scientific findings and scientific claims. This is nothing new. Misconceptions about scientific claims have plagued public discourse for thousands of years and continue to do so to this day. This confusion is a severe problem, one much written about within the scientific community in recent years.

To clear the air on this issue, it is necessary to examine what we mean by the term *truth*, as well as the different ways we discover truth. Then we must discuss the specific characteristics of scientific knowledge, including the key scientific terms *fact*, *theory*, and *hypothesis*.

1.1.2 What is Truth and How Do We Know It?

Epistemology, one of the major branches of philosophy, is the study of what we can know and how we know it. Both philosophers and theologians claim to have important insights on the issue of knowing truth, and because of the roles science and religion have played in our culture over the centuries, we need to look at what both philosophers and theologians have to say. The issue we need to treat briefly here is captured in this question: what is truth and how do we know it? In other words, what do we mean when we say something is *true*? And if we can agree on a definition for truth, how can we *know* whether something is true?

These are really complex questions, and philosophers and theologians have been working on them for thousands of years. But a few simple principles will be adequate for our purpose.

As for what truth is, my simple but practical definition is this:

Truth is the way things really are.

Whatever reality is like, that is the truth. If there *really* is life on other planets, then it is true to say, "There is life on other planets." If you live in Poughkeepsie, then when you say "I live in Poughkeepsie" you are speaking the truth.

The harder question is: how do we know the truth? According to most philosophers, there are two ways that we can know truth, and these involve either our senses or our use of reason. First, truths that are obvious to us by direct observation of the world around us are said to be *evident*. It is evident that birds can fly. No proof is needed; we all observe this for ourselves. So the proposition, "Birds can fly," conveys truth. Similarly, it is evident that humans can read books and birds cannot. Of course, when we speak of people knowing truth this way we are referring to people whose perceptive faculties are functioning normally.

The second way philosophers say we can know truth is through the valid use of logic. Logical conclusions are typically derived from a sequence of logical statements called a *syllogism*, in which two or more statements (called *premises*) lead to a conclusion. For example, if we begin with the premises, "All men are mortal," and, "Socrates was a man," then it is a valid conclusion to state, "Socrates was mortal." The truth of the conclusion of a logical syllogism definitely depends on the truth of the premises. The truth of the conclusion also depends on the syllogism having a valid structure. Some logical structures are not logically

valid. (These invalid structures are called *logical fallacies*.) If the premises are true and the structure is valid, then the conclusion must be true.

So the philosophers provide us with two ways of knowing truth that most people agree upon—truths can be evident (according to our senses) or they can be proven with reason (by valid use of logic, starting from true premises).

Believers in some faith traditions—including Christianity—argue for a crucial third possibility for knowing truth, which is by revelation from supernatural agents such as God or angels. Jesus said, "I am the way, and the truth, and the life" (John 14:6). As Christians, we believe that Jesus was "God with us" and that all he said and did were revelations of truth to us from God the Father. Further, we believe that the Bible is inspired by God and reveals truth to us. We return to the ways God reveals truth to us at the end of this section.

Obviously, not everyone accepts the possibility of knowing truth by revelation. Specifically, those who do not believe in God do not accept the possibility of revelations from God. Additionally, there are some who accept the existence of a transcendent power or being, but do not accept the possibility of revelations of truth from that power. So this third way of knowing truth is embraced by many people, but certainly not by everyone.

Few people would deny that knowing truth is important. This is why we started our study by briefly exploring what truth is. But this is a book about science, and we need now to move to addressing a different question: what does *science* have to do with truth? The question is not as simple as it seems, as evidenced by the continuous disputes between religious and scientific communities stretching back over the past 700 years. To get at the relationship between science and truth, we first look at the relationship between propositions and truth claims.

1.1.3 Propositions and Truth Claims

Not all that passes as valid knowledge can be regarded as *truth*, which I defined in the previous section as "the way things really are." In many circumstances—maybe most—we do not actually know the way things really are. People do, of course, often use propositions or statements with the intention of conveying truth. But with other kinds of statements, people intend to convey something else.

Let's unpack this with a few example statements. Consider the following propositions:

1. I have two arms.
2. My wife and I have three children.
3. I worked out at the gym last week.
4. My car is at the repair shop.
5. Texas gained its independence from Mexico in 1836.
6. Atoms are composed of three fundamental particles—protons, neutrons, and electrons.
7. God made the world.

Among these seven statements are actually three different types of claims. From the discussion in the previous section you may already be able to spot two of them. But some of these statements do not fit into any of the categories we explored in our discussion of truth. We can discover some important aspects about these claims be examining them one by one. So suppose for a moment that I, the writer, am the person asserting each of these statements as we examine the nature of the claim in each case.

I have two arms. This is true. I do have two arms, as is evident to everyone who sees me.

My wife and I have three children. This is true. To me it is just as evident as my two arms. I might also point out that it is true regardless of whether other people believe me when I say it. (Of course, someone could claim that I am delusional, but let's just keep it simple here and assume I am in normal possession of my faculties.) This bit about the statement being true regardless of others' acceptance of it comes up because of a slight difference here between the statement about children and the statement about arms. Anyone who looks at me will accept the truth that I have two arms. It will be evident, that is, obvious, to them. But the truth about my children is only really evident to a few people (my wife and I, and perhaps a few doctors and close family members). Nevertheless, the statement is true.

I worked out at the gym last week. This is also true; I did work out last week. The statement is evident to me because I clearly remember going there. Of course, people besides myself must depend on me to know it because they cannot know it directly for themselves unless they saw me there. Note that I cannot prove it is true. I can produce evidence, if needed, but the statement cannot be proven without appealing to premises that may or may not be true. Still, the statement is true.

My car is at the repair shop. Here is a statement that we cannot regard as a truth claim. It is merely a proposition about where I understand my car to be at present, based on where I left it this morning and what the people at the shop told me they were going to do with it. For all I know, they may have taken my car joy riding and presently it may be flying along the back roads of the Texas hill country. I *can* say that the statement is correct so far as I know.

Texas gained its independence from Mexico in 1836. We Texans were all taught this in school and we believe it to be correct, but as with the previous statement we must stop short of calling this a truth claim. It is certainly a *historical fact*, based on a lot of historical evidence. The statement is correct so far as we know. But it is possible there is more to that story than we know at present (or will ever know) and none of those now living were there.

Atoms are composed of three fundamental particles—protons, neutrons, and electrons. This statement is, of course, a scientific fact. But like the previous two statements, this statement is not—surprise!—a truth claim. We simply do not know the truth about atoms. The truth about atoms is clearly not evident to our senses. We cannot guarantee the truth of any premises we might use to construct a logical proof about the insides of atoms, so proof is not able to lead us to the truth. And so far as I know, there are no supernatural agents who have revealed to us anything about atoms. So we have no access to knowing how atoms really are. What we do have are the data from many experiments, which may or may not tell the whole story. Atoms may have other components we don't know about yet. The best we can say about this statement is that *it is correct so far as we know* (that is, so far as the scientific community knows).

God made the world. This statement clearly is a truth claim, and we Christians joyfully believe it. But other people disagree on whether the statement is true. I include this example here because we soon see what happens when scientific claims and religious truth claims get confused. I hope you are a Christian, but regardless of whether you are, the issue is important. We all need to learn to speak correctly about the different claims people make.

To summarize this section, some statements we make are evidently or obviously true. But for many statements, we must recognize that we don't know if they actually are true. The

best we can say about these kinds of statements—and scientific facts are like this—is that they are correct so far as we know. Finally, there are metaphysical or religious statements about which people disagree; some claim they are true, some deny the same, and some say there is no way to know.

1.1.4 Truth and Scientific Claims

Let's think a bit further about the truth of reality, both natural and supernatural. Most people agree that regardless of what different people think about God and nature, there is some actual truth or *reality* about nature and the supernatural. Regarding nature, there is some full reality about the way, say, atoms are structured, regardless of whether we currently understand that structure correctly. So far as we know, this reality does not shift or change from day to day, at least not since the early history of the universe. So the reality about atoms—the truth about atoms—does not change.

And regarding the supernatural, there is some reality about the supernatural realm, regardless of whether anyone knows what that is. Whatever these realities are, they are *truths*, and these truths do not change either.

Now, I have observed over the years that since (roughly) the beginning of the 20th century, careful scientists do not refer to scientific claims as truth claims. They do not profess to knowing the ultimate truth about how nature *really* is. For example, Niels Bohr, one of the great physicists of the 20th century, said, "It is wrong to think that the task of physics is to find out how nature *is*. Physics concerns what we can *say* about nature." Scientific claims are understood to be statements about *our best understanding* of the way things are. Most scientists believe that over time our scientific theories get closer and closer to the truth of the way things really are. But when they are speaking carefully, scientists do not claim that our present understanding of this or that is the truth about this or that.

1.1.5 Truth vs. Facts

Whatever the truth is about the way things are, that truth is presumably absolute and unchanging. If there is a God, then that's the way it is, period. And if matter is made of atoms as we think it is, then that is the truth about matter and it is always the truth. But what we call scientific facts, by their very nature, are not like this. Facts are subject to change, and sometimes do, as new information comes becomes known through ongoing scientific research. Our definitions for truth and for scientific facts need to take this difference into account. As we have seen, truth is the way things really are. By contrast, here is a definition for *scientific facts*:

> A scientific fact is a proposition supported by a great deal of evidence.
>
> Scientific facts are discovered by observation and experiment, and by making inferences from what we observe or from the results of our experiments.
>
> A scientific fact is *correct so far as we know*, but can change as new information becomes known.

So facts can change. Scientists do not put them forward as truth claims, but as propositions that are correct so far as we know. In other words, scientific facts are *provisional*. They are always subject to revision in the future. As scientists make new scientific discoveries,

Examples of Changing Facts

In 2006, the planet Pluto was declared not to be a planet any more.

In the 17th century, the fact that the planets and moon all orbit the earth changed to the present fact that the planets all orbit the sun, and only the moon orbits the earth.

At present, we know of only one kind of matter that causes gravitational fields. This is the matter made up of protons, electrons, and neutrons, which we discuss in a later chapter. But scientists now think there may be another kind of matter contributing to the gravitational forces in the universe. They call it *dark matter* because apparently this kind of matter does not reflect or refract light the way ordinary matter does. (We also study reflection and refraction later on.) For the existence of dark matter to become a scientific fact, a lot of evidence is required, evidence which is just beginning to emerge. If we are able to get enough evidence, then the facts about matter will change.

they must sometimes revise facts that formerly were considered to be correct. But the truth about reality, whatever it is, is absolute and unchanging.

The distinction between truth and scientific facts is crucial for a correct understanding of the nature of scientific knowledge. Facts can change; truth does not.

1.1.6 Revelation of Truth

In Section 1.1.2, I describe the ways we can know truth. Here we need to say a bit more about what Christian theology says about revealed truth.

Christians believe that the supreme revelation of God to us was through Jesus Christ in the incarnation. Those who knew Jesus and those who heard Jesus teach were receiving direct revelation from God. Jesus said, "Whoever has seen me has seen the Father" (John 14:9).

Jesus no longer walks with us on the earth in a physical body (although we look forward to his return when he will again be with us). But Christians believe that when Jesus departed he sent his Holy Spirit to us, and today the Spirit guides us in the truth. According to traditional Christian theology, God continues to reveal truth to us through the Spirit in two ways: *Special Revelation* and *General Revelation*. Special Revelation is the term theologians use to describe truths God teaches us in the Bible, his holy word. General Revelation refers to truths God teaches us through the world he made. Sometimes theologians have described Special and General Revelation as the two "books" of God's revelation to us, the book of God's *word* (the Bible) and the book of God's *works* (creation). And it is crucial to note that the truths revealed in God's word and those revealed in his works *do not conflict*.

Truth is not discovered the same way scientific facts are. Truth is true for all people, all times, and all places. Truth never changes. Here are just a few examples of the many truths revealed in God's word:

- Jesus is the divine Son of God (Matthew 16:16).
- All have sinned and fall short of what God requires (Romans 3:23).
- All people must die once and then face judgment (Hebrews 9:27).
- God is the creator of all that is (Colossians 1:16, Revelation 4:11).
- God loves us (John 3:16).

Each of these statements is true, and we know they are true because God has revealed them to us in his word. (The reasons for believing God's word are important for all of us to know and understand, but that is a subject for a different course of study.)

1.1.7 Relating Scientific Knowledge and Truth

There are two ways in which our discussion of scientific knowledge relates to our discussion of truth. First, we have seen that one way to know truth is by direct observation. We have also seen that scientists use observation as a way of discovering scientific facts. How do these two uses of observation relate to each other?

Imagine a scientist studying tigers who observes a tiger eating the meat of another animal. The scientist can say, "It is true that this tiger eats meat." The scientist might observe 25 other tigers exhibiting this same behavior. She can then say, "These 25 tigers all eat meat." So far, all the scientist has done is to say things that she has found to be true by direct observation.

But now suppose the scientist takes this information and makes a general claim about tigers: "It is a scientific fact that tigers are carnivores." The scientist has now made a leap from tigers she has directly observed to many other tigers she has not directly observed. Who knows whether there might be a species of vegetarian tiger somewhere out there? We have no way of knowing the eating habits of every single tiger. This is why we cannot say that meat eating is a truth about all tigers. We can only say that it is a scientific fact about tigers. The scientific fact about tigers is a statement based on a lot of evidence that is correct so far as we know, but it may need to be changed if further research shows that there are species of tigers that do not eat meat.

Second, we have studied tigers for a long time and are pretty sure that the statement, "all tigers are carnivores" is true. We are so sure that most of us probably do regard this statement as true. This is fine, but we must keep in mind that it is always possible that a scientific claim may turn out to be false.

1.2 The Cycle of Scientific Enterprise

1.2.1 Science

Having established some basic principles about the distinction between scientific facts and truth, we are now ready to define *science* itself and examine what science is and how it works. Here is a definition:

> Science is the process of using experiment, observation, and logical thinking to build "mental models" of the natural world. These mental models are called *theories*.

We do not and cannot know the natural world perfectly or completely, so we construct models of how it works. We explain these models to one another with descriptions, diagrams, and mathematics. These models are our scientific theories. Theories never explain the world to us perfectly. To know the world perfectly, we would have to know the absolute truth about reality just as God knows it, which in this present age we do not. So theories always have their limits, but we hope they become more accurate and more complete over time, accounting for more and more physical phenomena (data, facts), and helping us to understand creation as a coherent whole.

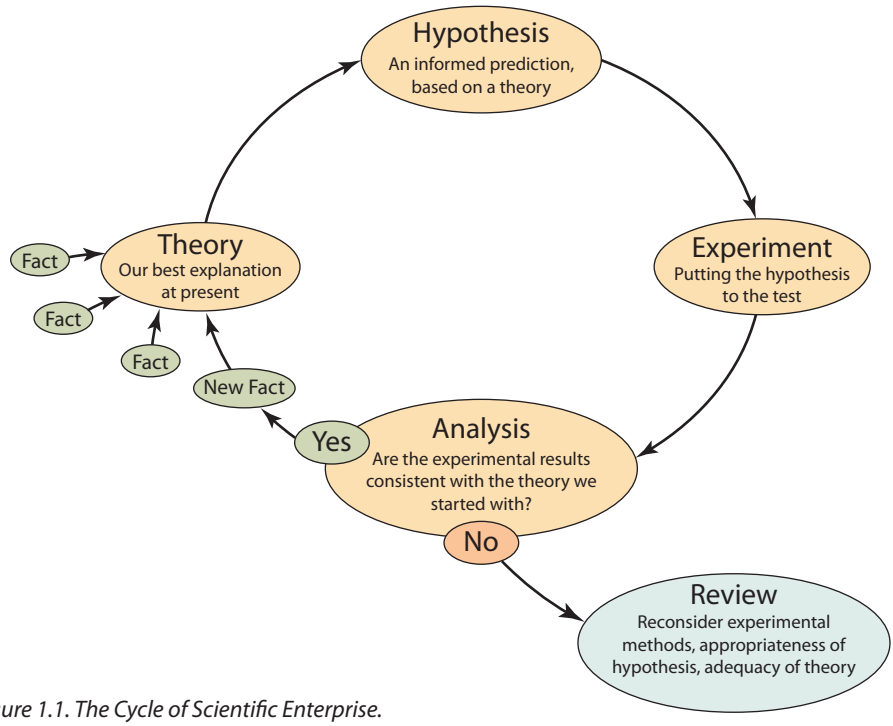

Figure 1.1. The Cycle of Scientific Enterprise.

Scientific knowledge is continuously changing and advancing through a cyclic process that I call the *Cycle of Scientific Enterprise*, represented in Figure 1.1. In the next few sections, we examine the individual parts of this cycle in detail.

1.2.2 Theories

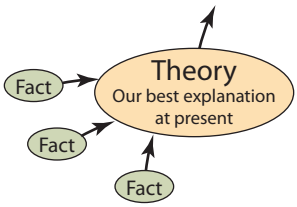

Theories are the grandest thing in science. In fact, it is fair to say that theories are the *glory* of science, and developing good theories is what science is all about. Electromagnetic field theory, atomic theory, quantum theory, the general theory of relativity—these are all theories in physics that have had a profound effect on scientific progress and on the way we all live.[1]

Now, even though many people do not realize it, *all scientific knowledge is theoretically based.* Let me explain. A *theory* is a mental model or explanatory system that explains and relates together most or all of the facts (the data) in a certain sphere of knowledge. A theory is not a hunch or a guess or a wild idea. Theories are the mental structures we use to make sense of the data we have. We cannot understand any scientific data without a theory to organize it and explain it. This is why I write that all scientific knowledge is theoretically based. And for this reason, it is inappropriate and scientifically incorrect to scorn these explanatory systems as "merely a theory" or "just a theory." Theories are explanations that account for a lot of different facts. If a theory has stood the test of time, that means it has wide support within the scientific community.

1 The term *law* is just a historical (and obsolete) term for what we now call a theory.

It is popular in some circles to speak dismissively of certain scientific theories, as if they represent some kind of untested speculation. It is simply incorrect—and very unhelpful—to speak this way. As students in high-school science, one of the important things you need to understand is the nature of scientific knowledge, the purpose of theories, and the way scientific knowledge progresses. These are the issues this chapter is about.

All useful scientific theories possess several characteristics. The two most important ones are:

- The theory accounts for and explains most or all of the related facts.
- The theory enables new hypotheses to be formed and tested.

Examples of Famous Theories

In the next chapter, we encounter Einstein's general theory of relativity, one of the most important theories in modern physics. Einstein's theory represents our best current understanding of how gravity works.

Another famous theory we address later is the kinetic theory of gases, our present understanding of how molecules of gas too small to see are able to create pressure inside a container.

Theories typically take decades or even centuries to gain credibility. If a theory gets replaced by a new, better theory, this also usually takes decades or even centuries to happen. No theory is ever "proven" or "disproven" and we should not speak of them in this way. We also should not speak of them as being "true" because, as we have seen, we do not use the word "truth" when speaking of scientific knowledge. Instead, we speak of facts being correct so far as we know, or of current theories as representing our best understanding, or of theories being successful and useful models that lead to accurate predictions.

An experiment in which the hypothesis is confirmed is said to support the theory. After such an experiment, the theory is stronger but it is not proven. If a hypothesis is not confirmed by an experiment, the theory might be weakened but it is not disproven. Scien-

Key Points About Theories

1. A theory is a way of modeling nature, enabling us to explain why things happen in the natural world from a scientific point of view.
2. A theory tries to account for and explain the known facts that relate to it.
3. Theories must enable us to make new predictions about the natural world so we can learn new facts.
4. Strong, successful theories are the glory and goal of scientific research.
5. A theory becomes stronger by producing successful predictions that are confirmed by experiment. A theory is gradually weakened when new experimental results repeatedly turn out to be inconsistent with the theory.
6. It is incorrect to speak dismissively of successful theories because theories are not just guesses.
7. We don't speak of theories as being proven or disproven. Instead, we speak of them in terms such as how successful they have been at making predictions and how accurate the predictions have been.

Figure 1.2. Key points about theories.

tists require a great deal of experimental evidence before a new theory can be established as the best explanation for a body of data. This is why it takes so long for theories to become widely accepted. And since no theory ever explains everything perfectly, there are always phenomena we know about that our best theories do not adequately explain. Of course, scientists continue their work in a certain field hoping eventually to have a theory that does explain all the facts. But since no theory explains everything perfectly, it is impossible for one experimental failure to bring down a theory. Just as it takes a lot of evidence to establish a theory, so it takes a large and growing body of conflicting evidence before scientists abandon an established theory.

At the beginning of this section, I state that theories are mental *models*. This statement needs a bit more explanation. A model is a representation of something, and models are designed for a purpose. You have probably seen a model of the organs in the human body in a science classroom or textbook. A model like this is a physical model and its purpose is to help people understand how the human body is put together. A mental model is not physical; it is an intellectual understanding, although we often use illustrations or physical models to help communicate to one another our mental ideas. But as in the example of the model of the human body, a theory is also a model. That is, a theory is a representation of how part of the world works. In physics and chemistry, scientific models generally take the form of mathematical equations that allow scientists to make numerical predictions and calculate the results of experiments. The more accurately a theory represents the way the world works, which we judge by forming new hypotheses and testing them with experiments, the better and more successful the theory is.

To summarize, a successful theory represents the natural world accurately. This means the model (theory) is useful because if a theory is an accurate representation, then it leads to accurate predictions about nature. When a theory repeatedly leads to predictions that are confirmed in scientific experiments, it is a strong, useful theory. The key points about theories are summarized in Figure 1.2.

1.2.3 Hypotheses

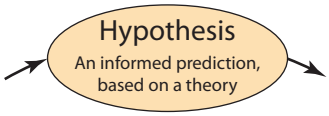

A *hypothesis* is a positively stated, informed prediction about what will happen in certain circumstances. We say a hypothesis is an *informed* prediction because when we form hypotheses we are not just speculating out of the blue. We are applying a certain theoretical understanding of the subject to the new situation before us and predicting what will happen or what we expect to find in the new situation based on the theory the hypothesis is coming from. Every scientific hypothesis is based on a particular theory,and competing theories can lead to different hypotheses.

Often hypotheses are worded as *if-then* statements, such as, "If various forces are applied to a vehicle, then the vehicle accelerates at a rate that is in direct proportion to the net force." Every scientific hypothesis is based on a theory and it is the hypothesis that is directly tested by an experiment. If the experiment turns out the way the hypothesis predicts, the hypothesis is confirmed and the the-

Key Points About Hypotheses

1. A hypothesis is an informed prediction about what will happen in certain circumstances.
2. Every hypothesis is based on a particular theory.
3. Well-formed scientific hypotheses must be testable, which is what scientific experiments are designed to do.

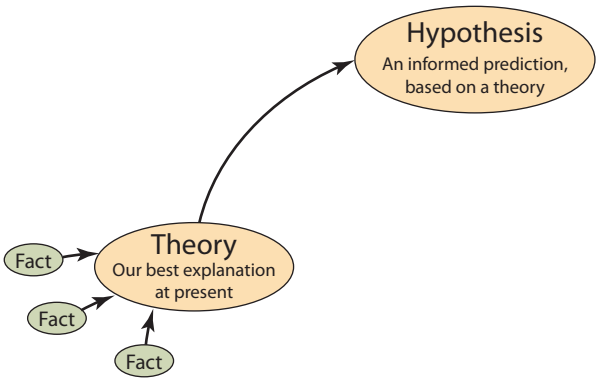

Figure 1.3. Key points about hypotheses.

ory it came from is strengthened. Of course, the hypothesis may not be confirmed by the experiment. We see how scientists respond to this situation in Section 1.2.6.

The terms *theory* and *hypothesis* are often used interchangeably in common speech, but in science they mean different things. For this reason, you should make note of the distinction.

One more point about hypotheses. A hypothesis that cannot be tested is not a scientific hypothesis. For example, horoscopes purport to predict the future with statements like, "You will meet someone important to your career in the coming weeks." Statements like this are so vague they are untestable and do not qualify as scientific hypotheses.

The key points about hypotheses are summarized in Figure 1.3.

Examples of Famous Hypotheses

Einstein used his general theory of relativity to make an incredible prediction in 1917: that gravity causes light to bend as it travels through space. In the next chapter, you read about the stunning result that occurred when this hypothesis was put to the test.

The year 2012 was a very important year for the standard theory in the world of subatomic particles, called the Standard Model. This theory led in the 1960s to the prediction that there are weird particles in nature, now called Higgs bosons, which no one had ever detected. Until 2012, that is! An enormous machine that could detect these particles, called the Large Hadron Collider, was built in Switzerland and completed in 2008. In 2012, scientists announced that the Higgs boson had been detected at last, a major victory for the Standard Model, and for Peter Higgs, the physicist who first proposed the particle that now bears his name.

*1.2.

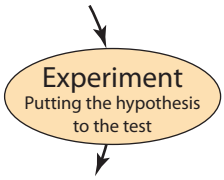

4 Experiments*

Experiments are tests of the predictions in hypotheses, under controlled conditions. Effective experiments are difficult to perform. Thus, for any experimental outcome to become regarded as a "fact" it must be replicated by several different experimental teams, often working in different labs around the world. Scientists have developed rigorous methods for conducting valid experiments. We consider these in Section 1.3.

1.2.5 Analysis

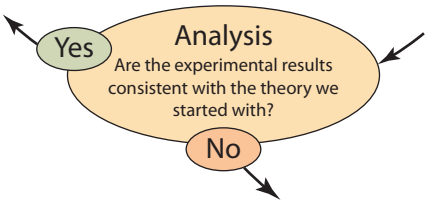

In the Analysis phase of the Cycle of Scientific Enterprise, researchers must interpret the experimental results. The results of an experiment are essentially data, and data must always be interpreted.

The main goal of this analysis is to determine whether the original hypothesis is confirmed by the experiment. If it is, then the result of the experiment is new facts that are consistent with the original theory because the hypothesis is based on that theory. As a result, the support for the theory is increased—the theory was successful in generating a hypothesis that was confirmed by experiment. As a result of the experiment, our confidence in the theory as a useful model is increased and the theory is even more strongly supported than before.

1.2.6 Review

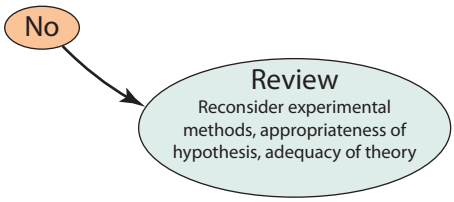

If the outcome of an experiment does not confirm the hypothesis, the researchers must consider all the possibilities for why this might have happened. Why didn't our theory, which is our best explanation of how things work, enable us to form a correct prediction? There are a number of possibilities, beginning with the experiment and going backwards around the cycle:

- The experiment may have been flawed. Scientists double check everything about the experiment, making sure all equipment is working properly, double checking the calculations, looking for unknown factors that may have inadvertently influenced the outcome, verifying that the measurement instruments are accurate enough and precise enough to do the job, and so on. They also wait for other experimental teams to try the experiment to see if they get the same results or different results, and then compare. (Although, naturally, every scientific team likes to be the first one to complete an important new experiment.)
- The hypothesis may have been based on a incorrect understanding of the theory. Maybe the experimenters did not understand the theory well enough, and maybe the hypothesis is not a correct statement of what the theory says will happen.
- The values used in the calculation of the hypothesis' predictions may not have been accurate or precise enough, throwing off the hypothesis' predictions.
- Finally, if all else fails, and the hypothesis still cannot be confirmed by experiment, it is time to look again at the theory. Maybe the theory can be altered to account for this new fact. If the theory simply cannot account for the new fact, then the theory has a weakness, namely, there are facts it doesn't adequately account for. If enough of these weaknesses accumulate, then over a long period of time (like decades) the theory might eventually need to be replaced with a different theory, that is, another, better theory that does a better job of explaining all the facts we know. Of course, for this to happen someone would have to conceive of a new theory, which usually takes a great deal of scientific insight. And remember, it is also possible that the facts themselves can change.

1.3 The Scientific Method

1.3.1 Conducting Reliable Experiments

The so-called *scientific method* that you have been studying ever since about 4th grade is simply a way of conducting reliable experiments. Experiments are an important part

of the *Cycle of Scientific Enterprise*, so the scientific method is important to know. You probably remember studying the steps in the scientific method from prior courses, so they are listed in Table 1.1 without further comment.

The Scientific Method	
1. State the problem.	5. Collect data.
2. Research the problem.	6. Analyze the data.
3. Form a hypothesis.	7. Form a conclusion.
4. Conduct an experiment.	8. Repeat the work.

Table 1.1. Steps in the scientific method.

We discuss variables and measurements a lot in this course, so we take the opportunity here to identify some of the language researchers use during the experimental process. In a scientific experiment, the researchers have a question they are trying to answer (from the State the Problem step in the scientific method), and typically it is some kind of question about the way one physical quantity affects another one. So the researchers design an experiment in which one quantity can be manipulated (that is, deliberately varied in a controlled fashion) while the value of another quantity is monitored.

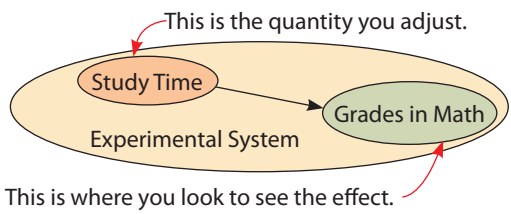

Figure 1.4. Study time and math grades in a simple experimental system.

A simple example of this in everyday life that you can easily relate to is varying the amount of time you spend each week studying for your math class in order to see what effect the time spent has on the grades you earn. If you reduce the time you spend, will your grades go down? If you increase the time, will they go up? A precise answer depends on a lot of things, of course, including the person involved, but in general we would expect that if a student varies the study time enough we will see the grades vary as well. And in particular, we expect more study time to result in higher grades. The way your study time and math grades relate together can be represented in a diagram such as Figure 1.4.

Now let us consider this same concept in the context of scientific experiments. An experiment typically involves some kind of complex system that the scientists are modeling. The system could be virtually anything in the natural world—a galaxy, a system of atoms, a mixture of chemicals, a protein, or a badger. The variables in the scientists' mathematical models of the system correspond to the physical quantities that can be manipulated or measured in the system. As I describe the different kinds of variables, refer to Figure 1.5.

1.3.2 Experimental Variables

When performing an experiment, the variable that is deliberately manipulated by the researchers is called the *explanatory variable*. As the explanatory variable is manipulated, the researchers monitor the effect this variation has on the *response variable*. In the example of study time versus math grade, the study time is the explanatory variable and the grade earned is the response variable.

Usually, a good experimental design allows only one explanatory variable to be manipulated at a time so that the researchers can tell definitively what its effect is on the response variable. If more than one explanatory variable is changing during the course of the experiment, researchers may not be able to tell which one is causing the effect on the response variable.

A third kind of variable that plays a role in experiments is the *lurking variable*. A lurking variable is a variable that affects the response variable without the researchers being

where the control group trees are, or, the nutrients in the soil in different locations might vary.

In a good experimental design, researchers seek to identify such factors and take measures to ensure that they do not affect the outcome of the experiment. They do this by making sure there are trees from both the experimental group and the control group in all the different conditions the trees will experience. This way, variations in sunlight, soil type, soil water content, elevation, exposure to wind, and other factors are experienced equally by trees in both groups.

Chapter 1 Exercises

As you go through the chapters in this book, always answer the questions in complete sentences, using correct grammar and spelling.

Here is a tip to help improve the quality of your written responses: avoid pronouns! Pronouns almost always make your responses vague or ambiguous. If you want to receive full credit for written responses, avoid them. (Oops. I mean, avoid pronouns!)

Study Questions

Answer the following questions with a few complete sentences.

1. Distinguish between theories and hypotheses.
2. Explain why a single experiment can never prove or disprove a theory.
3. Explain how an experiment can still provide valuable data even if the hypothesis under test is not confirmed.
4. Explain the difference between truth and facts and describe the sources of each.
5. State the two primary characteristics of a theory.
6. Does a theory need to account for all known facts? Why or why not?
7. It is common to hear people say, "I don't accept that; it's just a theory." What is the error in a comment like this?
8. Distinguish between facts and theories.
9. Distinguish between explanatory variables, response variables, and lurking variables.
10. Why do good experiments that seek to test some kind of new treatment or therapy include a control group?
11. Explain specifically how the procedure students follow in the Pendulum Experiment satisfies every step of the "scientific method."
12. This chapter argues that scientific facts should not be regarded as true. Someone might question this and ask, If they aren't true, then what are they good for? Develop a response to this question.
13. Explain what a model is and why theories are often described as models.

14. Consider an experiment that does not deliver the result the experimenters expect. In other words, the result is negative because the hypothesis is not confirmed. There are many reasons why this might happen. Consider each of the following elements of the Cycle of Scientific Enterprise. For each one, describe how it might be the driving factor that results in the experiment's failure to confirm the hypothesis.
    a. the experiment
    b. the hypothesis
    c. the theory

15. Identify the explanatory and response variables in the Pendulum Experiment, and identify two realistic possibilities for ways the results may be influenced by lurking variables.

Do you know ... *Hero Sir Humphry Davy*

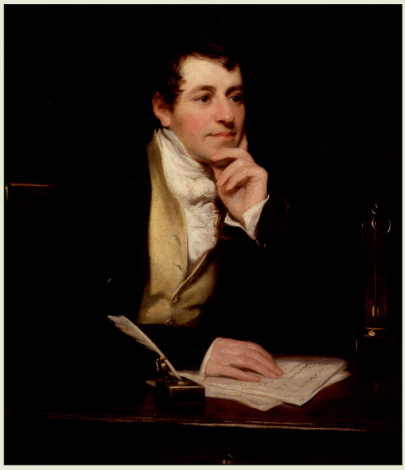

Sir Humphry Davy (1778–1829) was one of the leading experimenters and inventors in England in the early nineteenth century. He conducted many early experiments with gases; discovered sodium, potassium, and numerous other elements; and produced the first electric light from a carbon arc.

In the early nineteenth century, explosions in coal mines were frequent, resulting in much tragic loss of life. The explosions were caused by the miners' lamps igniting the methane gas found in the mines.

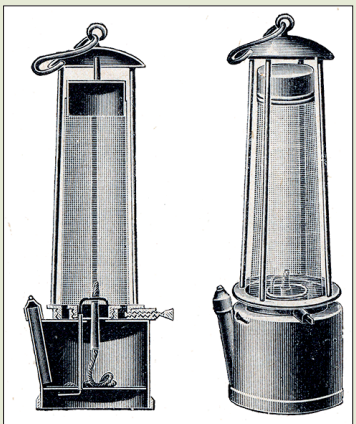

Fig. 192. Davysche Sicherheitslampe

Davy became a national hero when he invented the Davy Safety Lamp (below). This lamp incorporated an iron mesh screen around the flame. The cooling from the iron reduces the flame temperature so the flame does not pass through the mesh, and thus cannot cause an explosion. The Davy Lamp was produced in 1816 and was soon in wide use.

Davy's experimental work proceeded by reasoning from first principles (theory) to hypothesis and experiment. Davy stated, "The gratification of the love of knowledge is delightful to every refined mind; but a much higher motive is offered in indulging it, when that knowledge is felt to be practical power, and when that power may be applied to lessen the miseries or increase the comfort of our fellow-creatures."

CHAPTER 2

Motion

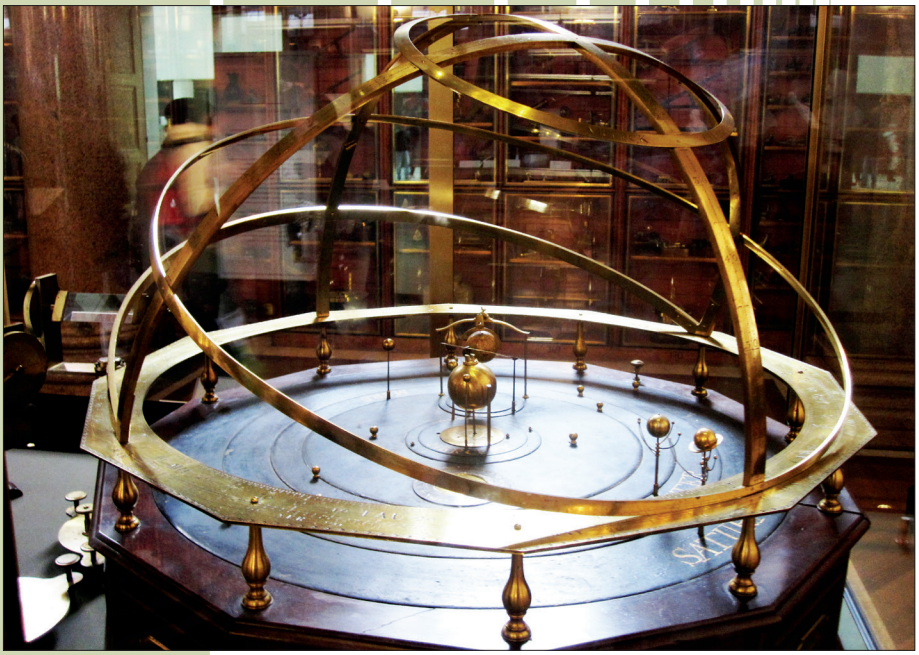

Orrery

Orreries, mechanical models of the solar system, were well-known teaching tools in the 18th century, often forming the centerpiece of lessons on astronomy. They demonstrated Copernicus' theory that the earth and other planets orbit the sun. This example, from around 1750, is smaller but otherwise similar to George II's grand orrery.

This photo of the orrery was taken in the British Museum in London.

OBJECTIVES

Memorize and learn how to use these equations:

$$v = \frac{d}{t} \qquad a = \frac{v_f - v_i}{t}$$

After studying this chapter and completing the exercises, students will be able to do each of the following tasks, using supporting terms and principles as necessary:

1. Define and distinguish between velocity and acceleration.
2. Use scientific notation correctly with a scientific calculator.
3. Calculate distance, velocity, and acceleration using the correct equations, MKS units, and correct dimensional analysis.
4. Use from memory the conversion factors, metric prefixes, and physical constants listed in Appendix A.
5. Explain the difference between accuracy and precision and apply these terms to questions about measurement.
6. Demonstrate correct understanding of precision by using the correct number of significant digits in calculations and rounding.
7. Draw and interpret graphs of distance, velocity, and acceleration vs. time and describe an object's motion from the graphs.
8. Describe the key features of the Ptolemaic model of the heavens, including all the spheres and regions in the model.
9. State several additional features of the medieval model of the heavens and relate them to the theological views of the Christian authorities opposing Copernicanism.
10. Briefly describe the roles and major scientific models or discoveries of Copernicus, Tycho, Kepler, and Galileo in the Copernican Revolution. Also, describe the significant later contributions of Isaac Newton and Albert Einstein to our theories of motion and gravity.
11. Describe the theoretical shift that occurred in the Copernican Revolution and how Christian officials (both supporters and opponents) were involved.
12. State Kepler's three laws of planetary motion.
13. Describe how the gravitational theories of Kepler, Newton, and Einstein illustrate the way the Cycle of Scientific Enterprise works.

2.1 Computations in Physics

In this chapter. you begin mastering the skill of applying mathematics to the study of physics. To do this well, you must know a number of things about the way measurements are handled in scientific work. You must also have a solid problem-solving strategy that you can depend on to help you solve problems correctly without becoming confused. These are the topics of the next few sections.

2.1.1 The Metric System

Units of measure are crucial in science. Science is about making measurements and a measurement without its units of measure is a meaningless number. For this reason, your answers to computations in scientific calculations must *always* show the units of measure.

The two major unit systems you must know about are the SI (from the French *Système international d'unités*), typically known in the United States as the metric system, and the USCS (U.S. Customary System). You have probably studied these systems before and should already be familiar with some of the SI units and prefixes, so our treatment here is brief.

If you think about it, you would probably agree that the USCS is cumbersome. One problem is that there are many different units of measure for every kind of physical quantity. For example, just for measuring length or distance we have the inch, foot, yard, and mile. The USCS is also full of random numbers like 3, 12, and 5,280, and there is no inherent connection between units for different types of quantities.

By contrast, the SI system is simple and has many advantages. There is only one basic unit for each kind of quantity, such as the meter for measuring length. Instead of having many unrelated units of measure for measuring quantities of different sizes, fractional and multiple *prefixes* based on powers of ten are used with the units to accommodate various sizes of measurements.

A second advantage is that since quantities with different prefixes are related by some power of ten, unit conversions can often be performed mentally. To convert 4,555 ounces into gallons, we first have to look up the conversion from ounces to gallons (which is hard to remember), and then use a calculator to perform the conversion. But to convert 40,555 cubic centimeters into cubic meters is simple—simply divide by 1,000,000 and you have 0.040555 m^3. (If this doesn't seem to click for you, take time to study the unit conversions tutorial in Appendix E.

Another SI advantage is that the units for different types of quantities relate to one another in some way. Unlike the gallon and the foot, which have nothing to do with each other, the liter (a volume) relates to the centimeter (a length): 1 liter = 1,000 cubic centimeters.[1] For all these reasons, the USCS is not used much in scientific work. The SI system is the international standard and it is important to know it well.

In the SI unit system, there are seven *base units*, listed in Table 2.1. (In this text, we use only the first five of them.) There are also many additional units of measure, known as *derived units*. All the derived units are formed by various combinations of the seven base units. To illustrate, below are a few examples of derived units that we discuss and use in this book. Note, however, that we won't be working much with the messy fractions; they are simply shown to illustrate how base units are combined to form derived units.

Unit	Symbol	Quantity
meter	m	length
kilogram	kg	mass
second	s	time
ampere	A	electric current
kelvin	K	temperature
candela	Cd	luminous intensity
mole	mol	amount of substance

Table 2.1. The seven base units in the SI unit system.

1 The liter is not actually an official SI unit of measure, but it is used all the time anyway in scientific work.

Do you know ... *Defining base units*

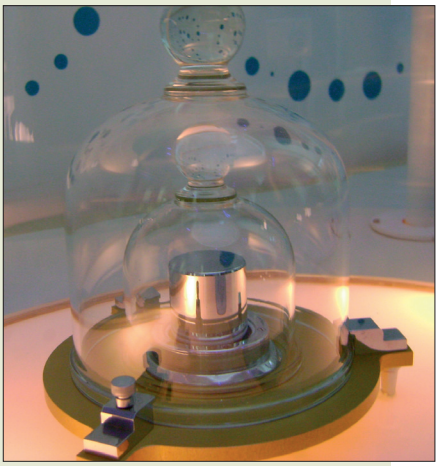

The definitions of the base units are fascinating, and they all have interesting stories behind them. The official definition of the second is based on the waves of light emitted by cesium atoms. The meter is defined as the distance light travels in a specific tiny fraction of a second (1/299,792,458 of a second). The kilogram is the only base unit that is still defined by a man-made physical object. (It is also the only base unit with a metric prefix.) The official kilogram is a golf-ball sized platinum cylinder kept in a vault in Paris, France. There are a number of copies of the official kilogram stored in different countries. One of these replicas is shown to the right. In 2014, officials decided to explore new possibilities for defining the kilogram that use only natural constants.

- the newton (N) is the SI unit for measuring force: $1\ \text{N} = 1\ \dfrac{\text{kg}\cdot\text{m}}{\text{s}^2}$
- the joule (J) is the SI unit for measuring energy: $1\ \text{J} = 1\ \dfrac{\text{kg}\cdot\text{m}^2}{\text{s}^2}$
- the watt (W) is the SI unit for measuring power: $1\ \text{W} = 1\ \dfrac{\text{kg}\cdot\text{m}^2}{\text{s}^3}$

Using the SI system requires knowing the units of measure—base and derived—and the prefixes that are applied to the units to form fractional units (such as the centimeter) and multiple units (such as the kilometer). The complete list of metric prefixes is shown in Appendix A in Table A.1. The short list of prefixes you must know by memory for use in this course is in Table A.2. Note that even though the kilogram is a base unit, prefixes are not added to the kilogram. Instead, prefixes are added to the gram to form units such as the milligram and microgram.

2.1.2 MKS Units

A subset of the SI system is the *MKS system*. The MKS system, summarized in Table 2.2, uses the *meter*, the *kilogram*, and the *second* (hence, "MKS") as primary units. Dealing with different systems of units can become very confusing. But the wonderful thing about sticking to the MKS system is that any calculation performed with MKS units gives a result in MKS units. This is why the MKS system is so handy and why we use it almost exclusively in physics.

Variable	Variable Symbol	Unit	Unit Symbol
length	*d* (distance) *L* (length) *h* (height) *r* (radius), etc.	meter	m
mass	*m*	kilogram	kg
time	*t*	second	s

Table 2.2. The three base units in the MKS system.

To convert the units of measure given in problems into MKS units, you must know the conversion factors listed in Appendix A (Tables A.2 and A.3). Appendix A also lists several physical constants you must know (Table A.4) and some common unit conversion factors that you are not required to memorize, but should have handy when working problem assignments.

2.1.3 Dimensional Analysis

Dimensional analysis is a term that refers to all the work of dealing with units of measure in computations. This work includes converting units from one set of units to another and using units consistently in equations. You are probably already familiar with methods for performing unit conversions. I have a lot of practice problems cued up for you (coming up soon!), but if you need a refresher on using unit conversion factors to convert from one set of dimensions to another, please refer to the tutorial in Appendix E.

2.1.4 Accuracy and Precision

The terms *accuracy* and *precision* refer to the limitations inherent in making measurements. Science is all about investigating nature and to do that we must make measurements. Accuracy relates to *error*, which is the difference between a measured value and the true value of a given quantity. The lower the error is in a measurement, the better the accuracy. Error can be caused by a number of different factors, including human mistakes, malfunctioning equipment, incorrectly calibrated instruments, or unknown factors that influence a measurement without the knowledge of the experimenter. All measurements contain error because (alas!) perfection is simply not a thing we have access to in this world.

Precision refers to the resolution or degree of "fine-ness" in a measurement. The limit to the precision obtained in a measurement is ultimately dependent on the instrument used to make the measurement. If you want greater precision, you must use a more precise instrument. The precision of a measurement is indicated by the number of *significant digits* (or significant figures) included when the measurement is written down (see next section).

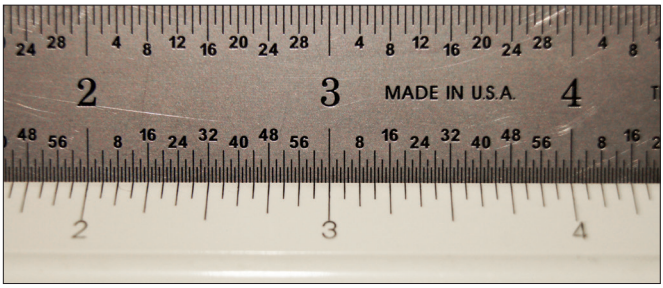

Figure 2.1. The accuracy of these two scales is the same, but the machinist's rule on the top is more precise.

Figure 2.1 is a photograph of a machinist's rule and an architect's scale placed side by side. Since the marks on the two scales line up consistently, these two scales are equally accurate. But the machinist's rule (on top) is more precise. The architect's scale is marked in 1/16-inch increments, but the machinist's rule is marked in 1/64-inch increments. The machinist's rule has higher resolution, and thus greater precision.

It is important that you are able to distinguish between accuracy and precision. Here is an example to illustrate the difference. Let's say Shana and Marius each buy digital thermometers for their homes. The thermometer Shana buys cost $10 and measures to the nearest 1°F. Marius pays $40 and gets one that reads to the nearest 0.1°F. Note that on a day when the actual temperature is 95.1°F, if the two thermometers are reading accurately Shana's thermometer reads 95° and Marius' reads 95.1°. Thus, Marius' thermometer is more precise.

Now suppose Shana reads the directions and properly installs the sensor for her new thermometer in the shade. Marius doesn't read the directions and mounts his sensor in the direct sunlight, which causes a significant error in the measurement for much of the day. The result is that Shana has lower-precision, higher-accuracy measurements!

2.1.5 Significant Digits

The precision in any measurement is indicated by the number of *significant digits* it contains. Thus, the number of digits we write in any measurement we deal with in science is very important. The number of digits is meaningful because it shows the precision present in the instrument used to make the measurement.

Let's say you are working a computational exercise in a science book. The problem tells you that a person drives a distance of 110 miles at an average speed of 55 miles per hour and wants you to calculate how long the trip takes. The correct answer to this problem *will be different* from the correct answer to a similar problem with given values of 110.0 miles and 55.0 miles per hour. And if the given values are 110.0 miles and 55.00 miles per hour, the correct answer is different yet again. Mathematically, of course, all three answers are the same. If you drive 110 miles at 55 miles per hour, the trip takes two hours. But scientifically, the correct answers to these three problems are different: 2.0 hours, 2.00 hours, and 2.000 hours, respectively. The difference between these cases is in the precision indicated by the given data, which are *measurements*. (Even though this is just a made-up problem in a book and not an actual measurement someone made in an experiment, the given data are still measurements. There is no way to talk about distances or speeds without talking about measurements, even if the measurements are only imaginary or hypothetical.)

When you perform a calculation with physical quantities (measurements), you cannot simply write down all the digits shown by your calculator. The precision inherent in the measurements used in a computation governs the precision in any result you calculate from those measurements. And since the precision in a measurement is indicated by the number of significant digits, data and calculations must be written with the correct numbers of significant digits. To do this, you need to know how to count significant digits and you must use the correct number of significant digits in all your calculations and experimental data.

Correctly counting significant digits involves four different cases:

1. A rule for determining how many significant digits there are in a given measurement.
2. Rules for writing down the correct number of significant digits in a measurement you are making and recording.
3. Rules for computations you perform with measurements—multiplication and division.
4. Rules for computations you perform with measurements—addition and subtraction.

In this course, we do not use the rules for addition and subtraction, so we leave those for a future course (probably chemistry). We now address the first three cases, in order.

Case 1 We begin with the rule for determining how many significant digits there are in a given measurement value. The rule is as follows:

> The number of significant digits (or figures) in a number is found by counting all the digits from left to right beginning with the first nonzero digit on the left. When no decimal is present, trailing zeros are not considered significant.

Let's apply this rule to several example values to see how it works:

15,679 This value has five significant digits.

21.0005 This value has six significant digits.

37,000 This value has only two significant digits because when there is no decimal, trailing zeros are not significant. Notice that the word *significant* here is a reference to the *precision* of the measurement, which in this case is rounded to the nearest thousand. The zeros in this value are certainly *important*, but they are not *significant* in the context of precision.

0.0105 This value has three significant digits because we start counting with the first nonzero digit on the left.

0.001350 This value has four significant digits. Trailing zeros count when there is a decimal.

The significant digit rules enable us to tell the difference between two measurements such as 13.05 m and 13.0500 m. Mathematically, of course, these values are equivalent. But they are different in what they tell us about the process of how the measurements were made. The first measurement has four significant digits. The second measurement is more precise. It has six significant digits and would come from a more precise instrument.

Now, just in case you are bothered by the zeros at the end of 37,000 that are not significant, here is one more way to think about significant digits that may help. The precision in a measurement depends on the instrument used to make the measurement. If we express the measurement in different units, this does not change the precision. A measurement of 37,000 grams is equivalent to 37 kilograms. Whether we express this value in grams or kilograms, it still has two significant digits.

Case 2 The second case addresses the rules that apply when you record a measurement yourself, rather than reading a measurement someone else has made. When you take measurements yourself, as you do in laboratory experiments, you must know the rules for which digits are significant in the reading you are taking on the measurement instrument. The rule for taking measurements depends on whether the instrument you are using is a digital instrument or an analog instrument. Here are the rules for these two possibilities:

Rule 1 for digital instruments

For the digital instruments commonly found in high school or undergraduate science labs, assume all the digits in the reading are significant, except leading zeros.

Rule 2 for analog instruments

The significant digits in a measurement include all the digits known with certainty, plus one digit at the end that must be estimated between the finest marks on the scale of your instrument.

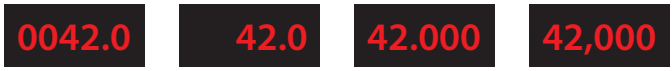

The first of these rules is illustrated in Figure 2.2. The reading on the left has leading zeros, which do not count as significant. Thus, the first reading has three significant digits.

Figure 2.2. With digital instruments, all digits are significant except leading zeros. Thus, the numbers of significant digits in these readings are, from left to right, three, three, five, and five.

The second reading also has three significant digits. The third reading has five significant digits.

The fourth reading also has five significant digits because with a digital display, the only zeros that don't count are the leading zeros. Trailing zeros are significant with a digital instrument. However, when you write this measurement down, you must write it in a way that shows those zeros to be significant. The way to do this is by using scientific notation. Thus, the right-hand value in Figure 2.2 must be written as 4.2000×10^4.

Dealing with digital instruments is actually more involved than the simple rule above implies, but the issues involved go beyond what we typically deal with in introductory or intermediate science classes. So, simply take your readings and assume that all the digits in the reading except leading zeros are significant.

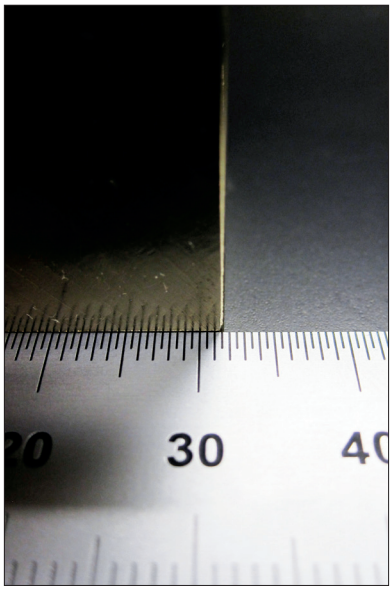

Figure 2.3. Reading the significant digits with a machinist's rule.

Now let's look at some examples illustrating the rule for analog instruments. Figure 2.3 shows a machinist's rule being used to measure the length in millimeters (mm) of a brass block. We know the first two digits of the length with certainty; the block is clearly between 31 mm and 32 mm long. We have to estimate the third significant digit. The scale on the rule is marked in increments of 0.5 mm. Comparing the edge of the block with these marks, I would estimate the next digit to be a 6, giving a measurement of 31.6 mm. Others might estimate the last digit to be 5 or 7; these small differences in the last digit are unavoidable because the last digit is estimated. Whatever you estimate the last digit to be, two digits of this measurement are known with certainty, the third digit is estimated, and the measurement has three significant digits.

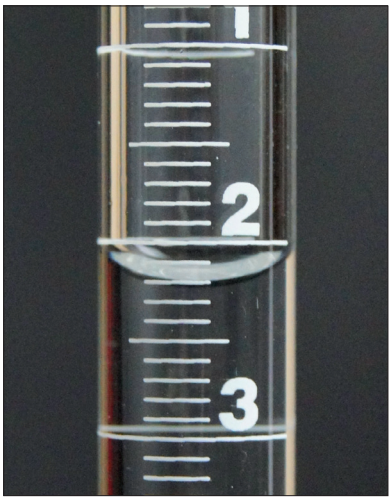

Figure 2.4. Reading the significant digits on a buret.

The photograph in Figure 2.4 shows a measurement in milliliters (mL) being taken with a piece of apparatus called a *buret*—a long glass tube used for measuring liquid volumes. Notice in this figure that when measuring liquid volume, the surface of the liquid curls up at the edge of the cylinder. This curved surface is called a *meniscus*. The liquid measurement must be made at the bottom of the meniscus for most liquids, including water. The scale on the buret shown is marked in increments of 0.1 mL. This means we estimate to the nearest 0.01 mL. To one person, the bottom of the meniscus (the black curve) may appear to be just below 2.2 mL, so that per-

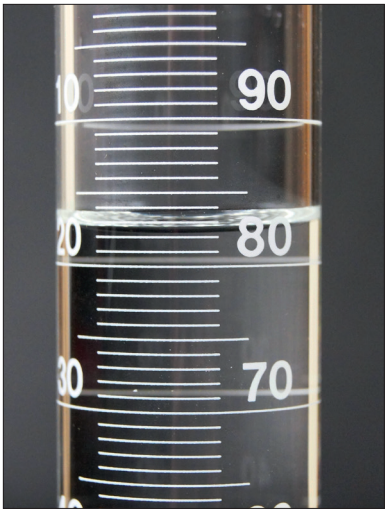

Figure 2.5. Reading the significant digits on a graduated cylinder.

son would call this measurement 2.21 mL. To someone else, it may seem that the bottom of the meniscus is right on 2.2, in which case that person would call the reading 2.20 mL. Either way, the reading has three significant digits and the last digit is estimated to be either 1 or 0.

As a third example, Figure 2.5 shows a liquid volume measurement being taken with a piece of apparatus called a *graduated cylinder*. (We use graduated cylinders in an experiment we perform later on in this course.) The scale on the graduated cylinder shown is marked in increments of 1 mL. In the photo, the entire meniscus appears silvery in color with a black curve at the bottom. For the liquid shown in the figure, we know the first two digits of the volume measurement with certainty because the reading at the bottom of the meniscus is clearly between 82 mL and 83 mL. We have to estimate the third digit, and I would estimate the black line to be at 40% of the distance between 82 and 83, giving a reading of 82.4 mL. Someone else might read 82.5 mL, or even 82.6 mL.

It is important for you to keep the significant digits rules in mind when you are taking measurements and entering data for your lab reports. The data in your lab journal and the values you use in your calculations and report must correctly reflect the use of the significant digits rules as they apply to the actual instruments you use to take your measurements. Note also the helpful fact that when a measurement is written in scientific notation, the digits written in the stem (the numerals in front of the power of 10) *are* the significant digits.

Case 3 The third case of rules for significant digits applies to the calculations (multiplication and division) you perform with measurements. The main idea behind the rule for multiplying and dividing is that the precision you report in your result cannot be higher than the precision you have in the measurements to start with. The precision in a measurement depends on the instrument used to make the measurement, nothing else. Multiplying and dividing things cannot improve that precision, and thus your results can be no more precise than the measurements that go into the calculations. In fact, your result can be no more precise than the *least precise value* used in the calculation. The least precise value is, so to speak, the "weak link" in the chain, and a chain is no stronger than its weakest link.

There are two rules for combining the measured values into calculated values, including any unit conversions that must be performed. Here are the two rules for using significant digits in our calculations in this course:

Rule 1

Count the significant digits in each of the values you use in a calculation, including the conversion factors you use. (Exact conversion factors are not considered.) Determine how many significant digits there are in the least precise of these values. The result of your calculation must have this same number of significant digits.

Rule 1 is the rule for multiplying and dividing, which is what most of our calculations entail. (As I mentioned previously, there is another rule for adding and subtracting that you learn later in chemistry.)

Rule 2

When performing a multi-step calculation, you must keep at least one extra digit during intermediate calculations and round off to the final number of significant digits you need at the very end. This practice ensures that small round-off errors don't add up during the calculation. This extra digit rule also applies to unit conversions performed as part of the computation.

As I present example problems in the coming chapters, I frequently refer to these rules and show how they apply to the example at hand. Get this skill down as soon as you can because soon you must use significant digits correctly in your computations to obtain the highest scores on your quizzes.

2.1.6 Scientific Notation

In this course, we are assuming you already know how to use scientific notation in computations. However, you must also make sure you are correctly using the EE or EXP feature on your scientific calculator for executing computations that involve values in scientific notation. All scientific calculators have a key for entering values in scientific notation. This key is labeled [EE] or [EXP] on most calculators, but others use a different label.[2] It is *very* common for those new to scientific calculators to use this key incorrectly, sometimes obtaining incorrect results. So read carefully as I outline the general procedure.

The whole point of using the [EE] key is to make keying in the value as quick and error-free as possible. When using the scientific notation key to enter a value, you do not press the [×] key, nor do you enter the 10. The scientific calculator is designed to reduce all this key entry, and the potential for error, by use of the scientific notation key. You only enter the stem of the value and the power on the ten and let the calculator do the rest.

Here's how. To enter a value, simply enter the digits and decimal in the stem of the number, then hit the [EE] key, then enter the power on the ten. The value is now entered and you may do with it as you wish. As an example, to multiply the value 7.29×10^9 by 25 using a standard scientific calculator, the sequence of key strokes is as follows:

7.29 [EE] 9 [×] 25 [=]

Notice that between the stem and the power, the only key pushed is the [EE] key.

When entering values in scientific notation with negative powers on the 10, the [+/−] key is used before the power to make the power negative. Thus, to divide 1.6×10^{-8} by 36.17, the sequence of key strokes is:

1.6 [EE] [+/−] 8 [÷] 36.17 [=]

2 One infuriating model uses the extremely unfortunate label [x10ˣ] which looks a *lot* like [10ˣ], a different key with a completely different function.

Again, neither the "10" nor the "×" sign that comes before it is keyed in. The [EE] key has these built in.

Students sometimes wonder why it is incorrect to use the [10^x] key for scientific notation. To execute 7.29×10^9 times 25, they are tempted to enter the following:

7.29 [×] [10^x] 9 [×] 25 [=]

The answer is that sometimes this works, and sometimes it doesn't, and calculator users must use key entries that *always* work. The scientific notation key ([EE]) keeps a value in scientific notation all together as one number. That is, when the [EE] key is used, the calculator regards 7.29×10^9 not as two numbers but as a single numerical value. But when the [×] key is manually inserted, the calculator treats the numbers separated by the [×] key as two separate values. This causes the calculator to render an *incorrect* answer for a calculation such as

$$\frac{3.0\times10^6}{1.5\times10^6}$$

The denominator of this expression is exactly half the numerator, so the value of this fraction is obviously 2. But when using the [10^x] key, the 1.5 and the 10^6 in the denominator are separated and treated as separate values. The calculator then performs the following calculation:

$$\frac{3.0\times10^6}{1.5}\times10^6$$

This comes out to 2,000,000,000,000 (2×10^{12}), which is not the same as 2!

The bottom line is that the [EE] key, however it may be labeled, is the correct key to use for scientific notation.

2.1.7 Problem Solving Methods

Organizing problems on your paper in a reliable and orderly fashion is an essential practice. Physics problems can get very complex and proper solution practices can often make the difference between getting most or all the points for a problem and getting few or none. Each time you start a new problem, you must set it up and follow the steps according to the outline presented in the box on pages 32 and 33, entitled *Universal Problem Solving Method*. It is important that you always show all your work. Do not give in to the temptation to skips steps or take shortcuts. Develop correct habits for problem solving and stick with them!

2.2 Motion

In this course, we address two types of *motion*: motion at a constant *velocity*, when an object is not accelerating, and motion with *uniform acceleration*. Defining these terms is a lot simpler if we stick to motion in one dimension, that is, motion in a straight line. So in this course, this is what we do.

2.2.1 Velocity

When thinking about motion, one of the first things we must consider is how fast an object is moving. The common word for how fast an object is moving is *speed*. A similar term is the word *velocity*. For the purposes of this course, you may treat these two terms as synonyms. The difference is technical. Technically, the term velocity means not only *how fast* an object is moving, but also in what *direction*. The term speed refers only to how fast an object is moving. But since we only consider motion in one direction at a time, we can use the terms *speed* and *velocity* interchangeably.

An important type of motion is motion at a constant velocity, as with a car with the cruise control on. At a constant velocity, the velocity of an object is defined as the distance the object travels in a certain period of time. Expressed mathematically, the velocity, v, of an object is calculated as

$$v = \frac{d}{t}$$

The velocity is calculated by dividing the distance the object travels, d, by the amount of time, t, it takes to travel that distance. So, if you walk 5.0 miles in 2.0 hours, your velocity is v = (5.0 miles)/(2.0 hours), or 2.5 miles per hour.

Notice that for a given length of time, if an object covers a greater distance it is moving with a higher velocity. In other words, the velocity is proportional to the distance traveled in a certain length of time. When performing calculations using the SI System of units, distances are measured in meters and times are measured in seconds. This means the units for a velocity are meters per second, or m/s.

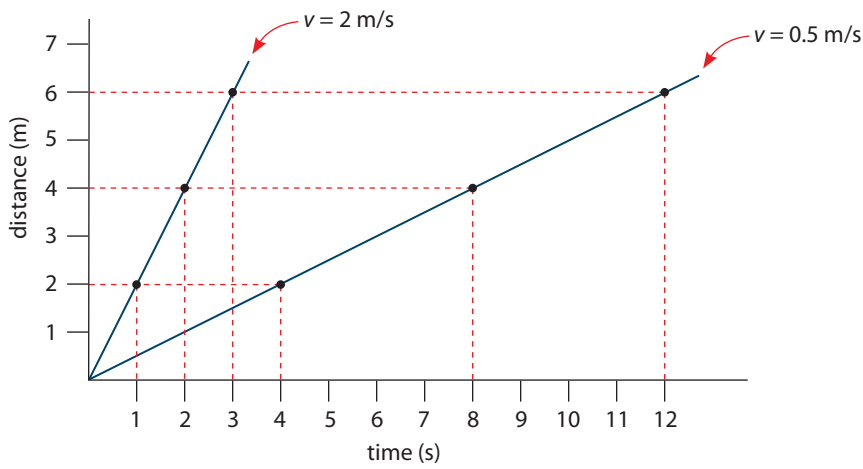

Figure 2.6. A plot of distance versus time for an object moving at constant velocity. Two different velocity cases are shown.

The relationship between velocity, distance, and time for motion at a constant velocity is shown graphically in Figure 2.6. Travel time is shown on the horizontal axis and distance traveled is shown on the vertical axis. The steeper curve[3] shows distances and times for an

3 The lines or curves on a graph are all referred to as *curves*, whether they are curved or straight.

Universal Problem Solving Method

Solid Steps to Reliable Problem Solving

In *ASPC*, you learn how to use math to solve scientific problems. Developing a sound and reliable method for approaching problems is crucial. The problem solving method shown below is used in scientific work everywhere. Always follow every step closely and show all your work.

1. Write down the given quantities at the left side of your paper. Include the variable quantities given in the problem statement and the variable you must solve for. Make a mental note of the precision in each given quantity.
2. For each given quantity that is not already in MKS units, work immediately to the right of it to convert the units of measure into MKS units. To help prevent mistakes, always use horizontal fraction bars in your units and unit conversion factors. Write the results of these unit conversions with one extra digit of precision over what is required in your final result.
3. Write the standard form of the equation to be used in solving the problem.
4. If necessary, use algebra to isolate the variable you are solving for on the left side of the equation. Never put values into the equation until this step is done.
5. Write the equation again with the values in it, using only MKS units, and compute the result.
6. If you are asked to state the answer in non-MKS units, perform the final unit conversion now.
7. Write the result, with the correct number of significant digits and the correct units of measure.
8. Check your work.
9. Make sure your result is reasonable.

Example Problem

If you want a complete and happy life, do 'em just like this!

A car is traveling at 35.0 mph. The driver then accelerates uniformly at a rate of 0.15 m/s^2 for 2 minutes and 10.0 seconds. Determine the final velocity of the car in mph.

Step 1 Write down the given information in a column down the left side of your page, using horizontal lines for the fraction bars in the units of measure.

$$v_i = 35.0\ \frac{\text{mi}}{\text{hr}}$$

$$a = 0.15\ \frac{\text{m}}{\text{s}^2}$$

$$t = 2\ \text{min}\ 10.0\ \text{s}$$

$$v_f = ?$$

Step 2 Perform the needed unit conversions, writing the conversion factors to the right of the given quantities you wrote in the previous step. Use only horizontal bars in unit fractions.

$$v_i = 35.0\ \frac{\text{mi}}{\text{hr}} \cdot \frac{1609\ \text{m}}{\text{mi}} \cdot \frac{1\ \text{hr}}{3600\ \text{s}} = 15.6\ \frac{\text{m}}{\text{s}}$$

$$a = 0.15\ \frac{\text{m}}{\text{s}^2}$$

$$t = 2\ \text{min}\ 10.0\ \text{s} = 130.0\ \text{s}$$

$$v_f = ?$$

Step 3 Write the equation to be used in its standard form.

$$a = \frac{v_f - v_i}{t}$$

Step 4 Perform the algebra necessary to isolate the unknown you are solving for on the left side of the equation.

$$a = \frac{v_f - v_i}{t}$$

$$at = v_f - v_i$$

$$v_f = v_i + at$$

Step 5 Using only values in MKS units, insert the values and compute the result.

$$v_f = v_i + at = 15.6\ \frac{\text{m}}{\text{s}} + 0.15\ \frac{\text{m}}{\text{s}^2} \cdot 130.0\ \text{s} = 35.1\ \frac{\text{m}}{\text{s}}$$

Step 6 Convert to non-MKS units, if required in the problem.

$$v_f = 35.1\ \frac{\text{m}}{\text{s}} \cdot \frac{1\ \text{mi}}{1609\ \text{m}} \cdot \frac{3600\ \text{s}}{1\ \text{hr}} = 78.5\ \frac{\text{mi}}{\text{hr}}$$

Step 7 Write the result with correct significant digits and units of measure.

$$v_f = 79\ \text{mph}$$

Step 8 Check over your work, looking for errors.

Step 9 Make sure your result is reasonable. First, check to see if your result makes sense. The example above is about an accelerating car, so the final velocity we calculate should be a velocity a car can have. A result like 14,000 mph is obviously incorrect. (And remember that nothing can travel faster than the speed of light, so make sure your results are reasonable in this way as well.) Second, if possible, estimate the answer from the given information and compare your estimate to your result. In step 6 above, we see that 3600/1609 is about 2, and $2 \cdot 35.1$ is about 70. Thus our result of 79 mph makes sense.

(Optional Step 10: Revel in the satisfaction of knowing that once you get this down you can work physics problems perfectly nearly every time!)

object moving at 2 m/s. At a time of one second, the distance traveled is two meters because the object is moving at two meters per second (2 m/s). After two seconds at this speed, the object has moved four meters: (4 m)/(2 s) = 2 m/s. And after three seconds, the object has moved six meters: (6 m)/(3 s) = 2 m/s.

The right-hand curve in Figure 2.6 represents an object traveling at the much slower velocity of 0.5 m/s. At this speed, the graph shows that an object travels two meters in four seconds, four meters in eight seconds, and so on.

To see this algebraically, look again at the velocity equation above. This equation can be written as

$$d = vt$$

Written this way, t is the independent variable, d is the dependent variable, and v serves as the slope of the line relating d to t. With this form of the velocity equation, we can calculate how far an object travels in a given amount of time, assuming the object is moving at a constant velocity.

Now we work a couple of example problems, following the problem-solving method described on pages 32–33. And remember, all the unit conversion factors you need are listed in Appendix A.

▼ Example 2.1

Sound travels 1,120 ft/s in air. How much time does it take to hear the crack of a gun fired 1,695.5 m away?

First, write down the given information and perform the required unit conversions so that all given values are in MKS units. Check to see how many significant digits your result must have and do the unit conversions with one extra significant digit. The given speed of sound has three significant digits, so we perform our unit conversions with four digits.

$$v = 1120\ \frac{\text{ft}}{\text{s}} \cdot \frac{0.3048\ \text{m}}{\text{ft}} = 341.4\ \frac{\text{m}}{\text{s}}$$

$$d = 1695.5\ \text{m}$$

$$t = ?$$

Next, write the appropriate equation to use.

$$v = \frac{d}{t}$$

Perform any necessary algebra, insert the values in MKS units, and compute the result.

$$t = \frac{d}{v} = \frac{1695.5\ \text{m}}{341.4\ \frac{\text{m}}{\text{s}}} = 4.966\ \text{s}$$

Next, round the result so that it has the correct number of significant digits. In the velocity unit conversion and in the calculated result, I used four significant digits. The given velocity has three significant digits and the given distance has five significant digits. Thus, our

result must be reported with three significant digits, but all intermediate calculations must use one extra digit. This is why I use four digits. But now we have he result, and it must be rounded to three significant digits because the least precise measurement in the problem has three significant digits. Rounding our result accordingly, we have

$$t = 4.97 \text{ s}$$

The final step is to check the result for reasonableness. The result should be roughly the same as 1500/300 or 2000/400, both of which equal 5. Thus, our result makes sense.

▲

2.2.2 Acceleration

An object's velocity is a measure of how fast it is going; it is not a measure of whether its velocity is changing. The quantity we use to measure if a velocity is changing, and if so, how fast it is changing, is the *acceleration*. If an object's velocity is changing, the object is accelerating, and the value of the acceleration is the rate at which the velocity is changing. The equation we use to calculate uniform acceleration, in terms of an initial velocity v_i and a final velocity v_f, is

$$a = \frac{v_f - v_i}{t}$$

where a is the acceleration (m/s^2), t is the time spent accelerating (s), and v_i and v_f are the initial and final velocities, respectively, (m/s).

Notice that the MKS units for acceleration are meters per second *squared* (m/s^2). These units sometimes drive students crazy, so we pause here to discuss what this means so you can sleep peacefully tonight. I mention just above that the acceleration is the *rate* at which the velocity is changing. The acceleration simply means that the velocity is increasing by so many meters per second, every (per) second. Now, "per" indicates a fraction, and if a velocity is changing so many meters per second, per second, we write these units in a fraction this way and simplify the expression:

$$\frac{\frac{\text{m}}{\text{s}}}{\text{s}} = \frac{\frac{\text{m}}{\text{s}}}{\frac{\text{s}}{1}} = \frac{\text{m}}{\text{s}} \cdot \frac{1}{\text{s}} = \frac{\text{m}}{\text{s}^2}$$

Because the acceleration equation results in negative accelerations when the initial velocity is greater than the final velocity, you can see that a negative value for acceleration means the object is slowing down. In future physics courses, you may learn more sophisticated interpretations for what a negative acceleration means, but in this course you are safe associating negative accelerations with decreasing velocity. In common speech, people sometimes use the term "deceleration" when an object is slowing down, but mathematically we just say the acceleration is negative.

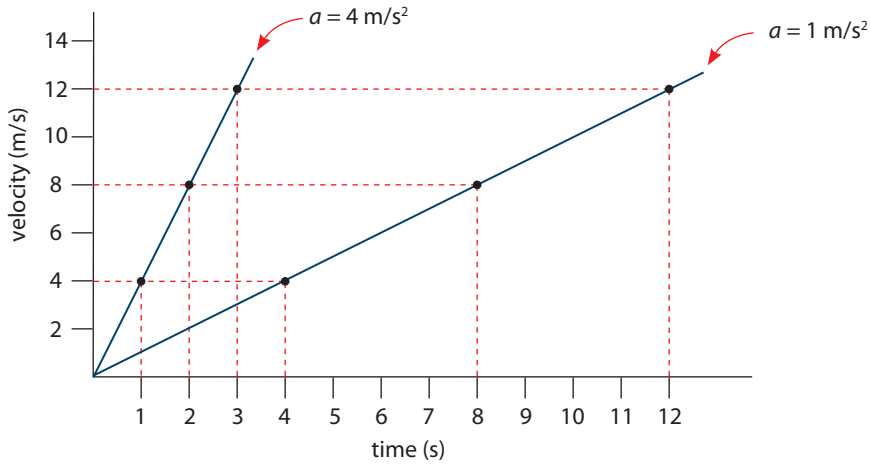

Figure 2.7. A plot of velocity versus time for an object accelerating uniformly. Two different acceleration cases are shown.

Before we work through some examples, let's look at a graphical depiction of uniform acceleration the same way we did with velocity. Figure 2.7 shows two different acceleration curves, representing two different acceleration values. For the curve on the right, after 1 s

the object is going 1 m/s. After 2 s, the object is going 2 m/s. After 12 s, the object is going 12 m/s. You can take the velocity that corresponds to any length of time (by finding where their lines intersect on the curve) and calculate the acceleration by dividing the velocity by the time to get $a = 1$ m/s^2. The other curve has a higher acceleration, 4 m/s^2. An acceleration of 4 m/s^2 means the velocity is increasing by 4 m/s every second. Accordingly, after 2 s the velocity is 8 m/s, and after 3 s, the velocity is 12 m/s. No matter what point you select on that curve, $v/t = 4$ m/s^2.

We must be careful to distinguish between velocity (m/s) and acceleration (m/s^2). Acceleration is a measure of how fast an object's velocity is changing. To see the difference, note that an object can be at rest ($v = 0$) and accelerating *at the same instant*.

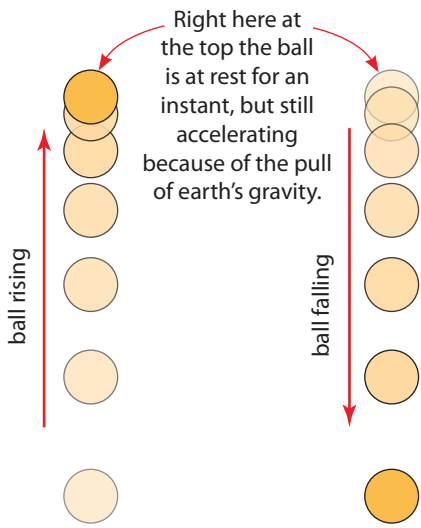

Figure 2.8. A rising and falling ball illustrates the difference between velocity and acceleration.

Now, although you may not see this at first, it is important for you to think this through and understand how this counter-intuitive situation can come about. Here are two examples. The instant an object starts from rest, such as when the driver hits the gas while sitting at a traffic light, the object is simultaneously at rest and accelerating. This is because if an object at rest is to ever begin moving, its velocity must *change* from zero to something else. In other words, the object must accelerate. Of course, this situation only holds for an instant; the velocity instantly begins changing and does not stay zero.

Perhaps my point will be easier to see with this second example. As depicted in Figure 2.8, when a ball is thrown straight up and reaches its highest point, it stops for an instant as it starts to come back down. At its highest point, the ball is simultaneously at rest and accelerating due to the force of gravity pulling it down. As before, this situation only holds for a single instant.

The point of these two examples is to help you understand the difference between the two variables

we are discussing, velocity and acceleration. If an object is moving at all, then it has a velocity that is not zero. The object may or may not be accelerating. But acceleration is about whether the velocity itself is changing. If the velocity is constant, then the acceleration is zero. If the object is speeding up or slowing down, then the acceleration is not zero.

And now for another example problem, this time using the acceleration equation.

▼ Example 2.2

A truck is moving with a velocity of 42 mph (miles per hour) when the driver hits the brakes and brings the truck to a stop. The total time required to stop the truck is 8.75 s. Determine the acceleration of the truck, assuming the acceleration is uniform.

Begin by writing the givens and performing the unit conversions.

$$v_i = 42\ \frac{\text{mi}}{\text{hr}} \cdot \frac{1609\ \text{m}}{\text{mi}} \cdot \frac{1\ \text{hr}}{3600\ \text{s}} = 18.8\ \frac{\text{m}}{\text{s}}$$

$$v_f = 0$$

$$t = 8.75\ \text{s}$$

$$a = ?$$

Now write the equation and complete the problem.

$$a = \frac{v_f - v_i}{t} = \frac{0 - 18.8\ \frac{\text{m}}{\text{s}}}{8.75\ \text{s}} = -2.15\ \frac{\text{m}}{\text{s}^2}$$

The initial velocity has two significant digits, so I perform the calculations with three significant digits until the end. Now we round off to two digits giving

$$a = -2.2\ \frac{\text{m}}{\text{s}^2}$$

If you keep all the digits in your calculator throughout the calculation and round to two digits at the end, you have $-2.1\ \text{m/s}^2$. This answer is fine, too. Remember, the last digit of a measurement or computation always contains some uncertainty, so it is reasonable to expect small variations in the last significant digit. A check of our work shows the result should be about –20/10, which is –2. Thus the result makes sense.

One more point on this example: Notice that the calculated acceleration value is negative. This is because the final velocity is lower than the initial velocity. Thus we see that a negative acceleration means the vehicle is slowing down.

▲

If you haven't yet read the example problem in the yellow Universal Problem Solving Method box on page 32, you should read it now to see a slightly more difficult example using this same equation.

2.2.3 Graphical Analysis of Motion

Analyzing motion graphically is a powerful tool. When you understand the graphical analysis in this section, you will be off to a solid start in being able to think conceptually and quantitatively about motion the way a student of physics should be able to do.

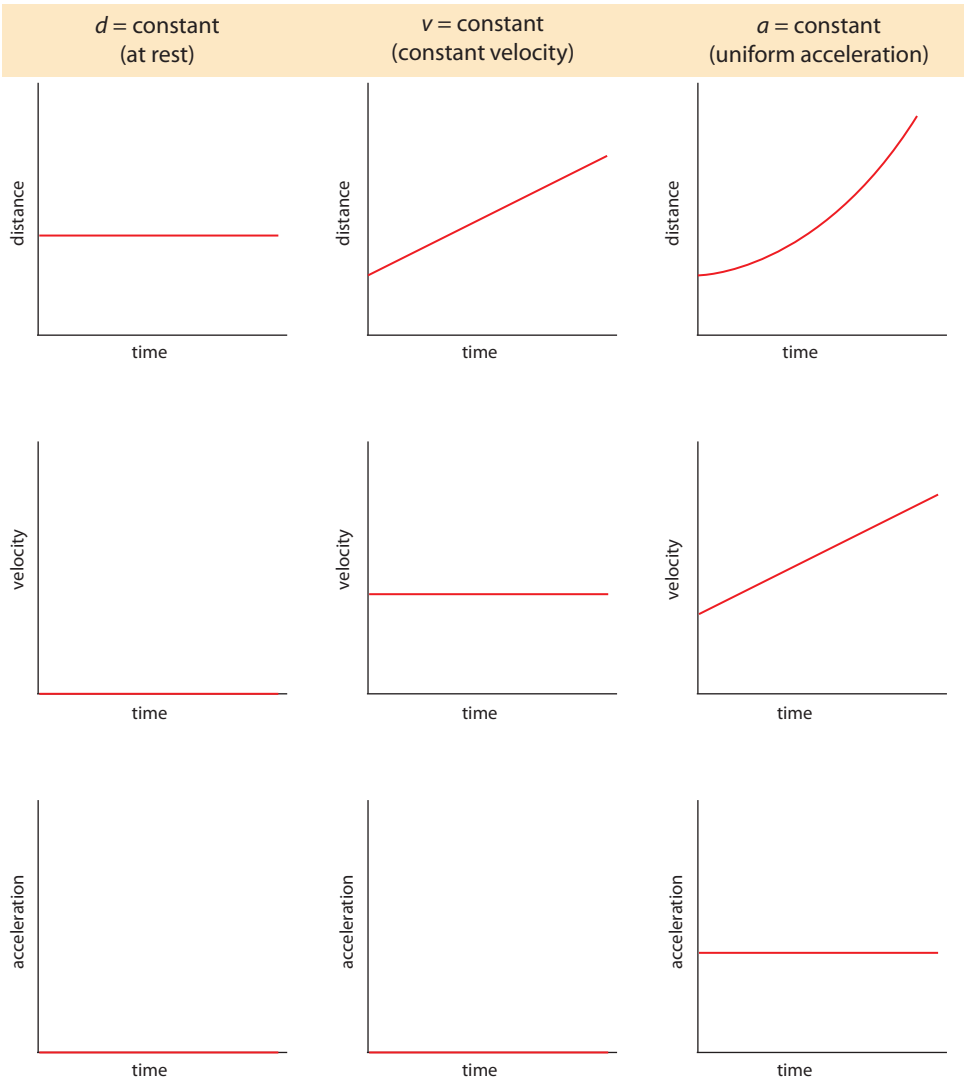

Figure 2.9. Graphical depictions of states of motion.

The graphs in Figure 2.9 show representative curves for three different motion states an object can be in: at rest (no motion), moving at a constant velocity, and accelerating uniformly. Each vertical group of curves depicts distance, velocity, and acceleration as functions of time. In the first group, the object is at rest, which means the distance from the object to the "starting line" (from which we measure how far it has gone) is a constant. The only way this can happen is for the object to be at rest. (Well, yes, technically the object could be moving in a circle, but we are not going to consider that in this course!)

In the second group, the velocity is a constant (and not zero). This means the distance to the starting line is changing at a constant rate, and the object is not accelerating. In the third group, the object is accelerating uniformly, which means its velocity is changing at a constant rate. Notice that I always start the distance graphs at an arbitrary point. This is just to make the curves as generic as possible. When drawing your own curves if you wish to start the distance curves at the origin that is fine. However, the origin on a velocity graph represents a velocity of zero, meaning the object is at rest. Thus, you can only start a velocity graph at the origin if you are depicting an object that is starting from rest.

Interestingly, when an object is accelerating the distance graph is no longer linear. Instead, it is a type of curve called a *quadratic*. We address this type of curve in Chapter 4, but essentially it is the type of curve that occurs when the relationship between y and x, that is, between the distance and time in this case, can be modeled by an equation such as $y = kx^2$, or, in our specific case, $d = kt^2$. In an equation like this, k is simply a constant that depends on the circumstances.

In these time diagrams, the distance graph is the only one that is ever curved. All the others are linear. Also make note that in this course if an object is accelerating the acceleration is always uniform. On graphs like these, this means the acceleration is always a horizontal line. This horizontal line is at a positive value when the object is speeding up and at a negative value when the object is slowing down.

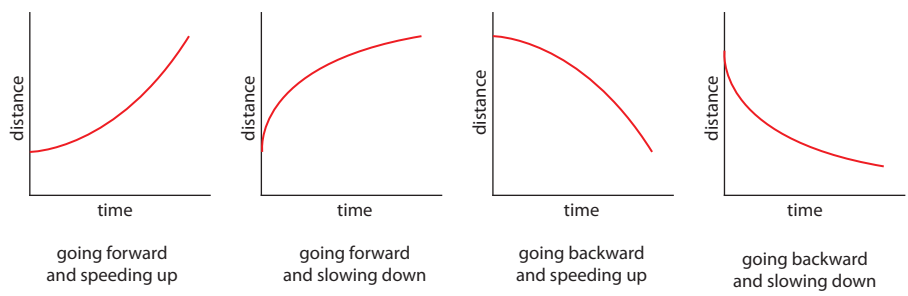

Figure 2.10. Curvature possibilities for distance vs. time graphs.

As I mention above, when an object is accelerating the graph of the object's distance vs. time has a quadratic curvature. This curvature makes this graph more complex than the others, so we now look more closely at this type of graph. There are four ways this graph can curve, depending on what the object is doing, shown in Figure 2.10.

The first thing to notice is that if the object is going forward the distance is increasing, so the curve slopes upward. If the slope is getting steeper, the object is speeding up. If it is getting less steep, the object is slowing down. The only way the curve can slope downward is if the object is going backwards, so that the distance to the starting line is decreasing. Just as before, if the curve is getting steeper, the object is going faster. If the curve is getting less steep (more horizontal), the object is slowing down.

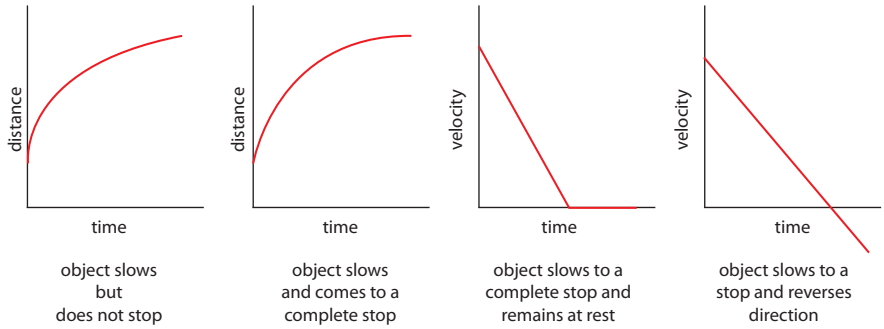

Figure 2.11. Details for distance and velocity graphs.

Figure 2.11 highlights additional details of distance and velocity graphs. When a distance graph curves all the way over to horizontal it means the object stops. If it stays stopped, then the distance graph becomes a horizontal line. A downward sloping velocity graph means the object is slowing, but if the velocity curve actually goes below the horizontal axis that means the velocity is negative and the object is going in reverse.

When given a description of an object's motion for a graphing exercise, your task is to piece together segments from different representative curves to represent motion in different time intervals. For example, a vehicle could be traveling at one velocity, accelerate for a

while, and then travel at a new velocity. In such a case, there are three distinct time intervals associated with this motion—one for the constant speed at the beginning, one for the acceleration in the middle, and one for the new constant speed motion at the end.

Example 2.3

Consider a car driving down the road at a constant velocity. The driver then accelerates uniformly to a higher velocity and continues at this new, higher velocity. Draw diagrams of d vs. t, v vs. t, and a vs. t depicting this scenario. Show the time intervals distinctly in your diagrams and align your time intervals vertically.

There are three distinct time intervals in this scenario. First, there is a period of time at the initial constant velocity. Then there is an interval when the car is accelerating. Finally, the car continues at the new velocity.

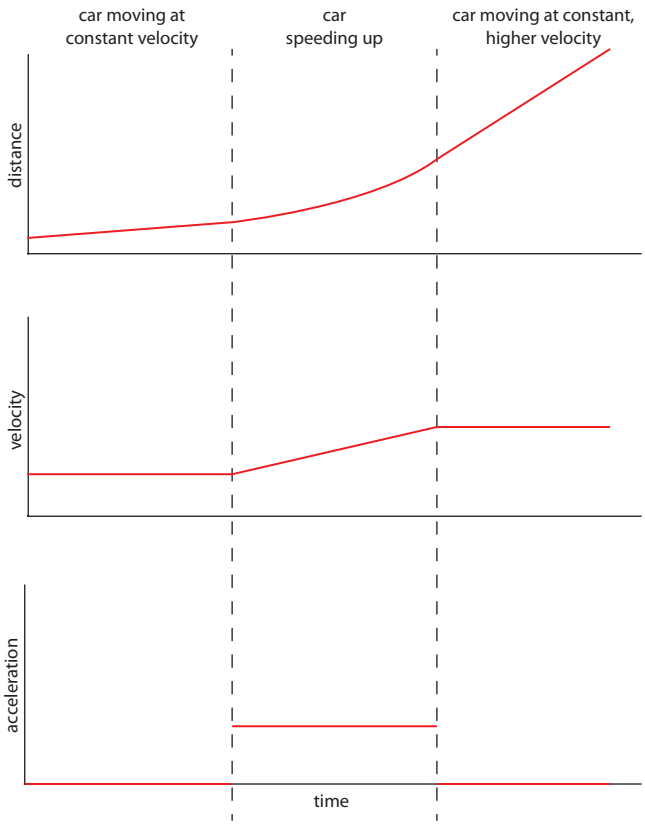

Figure 2.12. Combining time intervals to make a complete graph of an object's motion.

The graphical depiction of this sequence of events is shown in Figure 2.12. The three graphs (distance, velocity and acceleration vs. time) are drawn above one another so the time intervals can be aligned in each graph. The three time intervals are separated by the dashed lines. Notice some key details. First, on the distance graph, the slope is higher in the third interval than in the first because the car's velocity is higher. Second, the two linear sections on

the distance graph are smoothly connected to the curved (quadratic) section in the middle. There should never be kinks (sharp corners) in a distance graph. The quadratic curvature only occurs in the distance graph, and only when the car is accelerating. Finally, the acceleration graph is zero everywhere except in the middle when the car is accelerating, and there the curve is a horizontal line representing positive, uniform acceleration.

▲

2.3 Planetary Motion and the Copernican Revolution

2.3.1 Science History and the Science of Motion

People have been fascinated with the heavens since ancient times. God's people love to quote Psalm 19:

> *The heavens declare the glory of God, and the sky above proclaims his handiwork.*
> *Day to day pours out speech, and night to night reveals knowledge.*

The psalmist tells us that the glory of the stars and other heavenly bodies reveals the glory of their creator, our God. This means they convey truth to us, the truth we call General Revelation.

The study of motion has always been associated with the motion of the heavenly bodies we see in the sky, so it is particularly fitting in this chapter on motion for us to review the history of views about the solar system and the rest of the universe, referred to as "the heavens" by those in ancient times. As we will see, the particular episode known as the Copernican Revolution was a pivotal moment in that history and was the setting for the emergence of our contemporary understanding of scientific epistemology—what knowledge is and how we know what we know.

As you recall, Chapter 1 addresses the Cycle of Scientific Enterprise and examines the way science works. From that discussion you know that science is an ongoing process of modeling nature—at least that is the way we understand science now. We now understand that scientists use theories as models of the way nature works, and over time theories change and evolve as scientists learn more. Sometimes scientists find that a theory is so far off the mark that they have to toss it out completely and replace it with a different one.

The present general understanding among scientists that science is a process of modelling nature took hold around the beginning of the 20th century. The ideas that led to this understanding began to emerge at the time of the Copernican Revolution in the 16th and 17th centuries. But since natural philosophy was then entering new territory, there was a period of difficult struggle that involved both theologians and philosophers.

There are a lot of misconceptions about what happened at that time. The conflict in Galileo's day is often regarded as a fight between faith and science, and these misconceptions have led many people in today's world to the position that faith is dead and only science gives us real knowledge. But that depiction is not even close to what really happened, and that belief about science is not even close to the truth. The real issue with Galileo was about epistemology. The so-called "faith versus science" debate rages today as much as ever, so it is worth spending some time to understand that crucial period in scientific history.