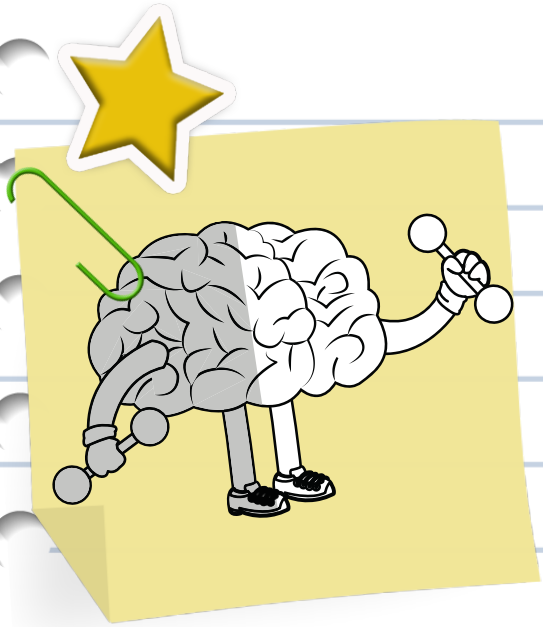

Brain Teaser #10
Sticker Sum Puzzle

An addition equation is shown below. Each type of sticker represents a number from 1 to 9.

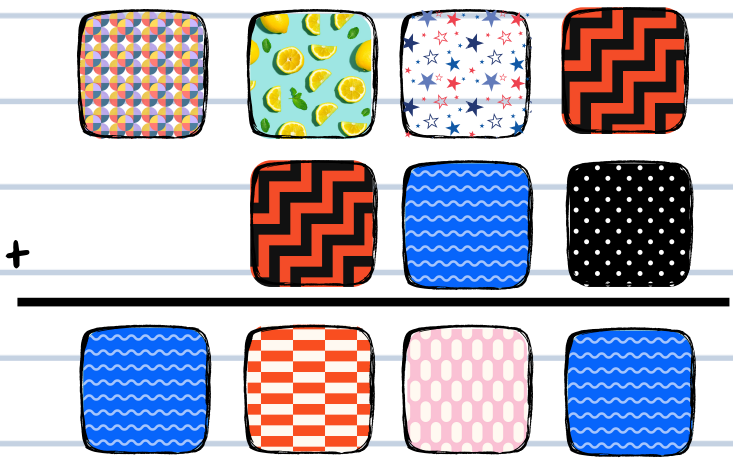

Some of the sticker values have been identified. Find the missing values.

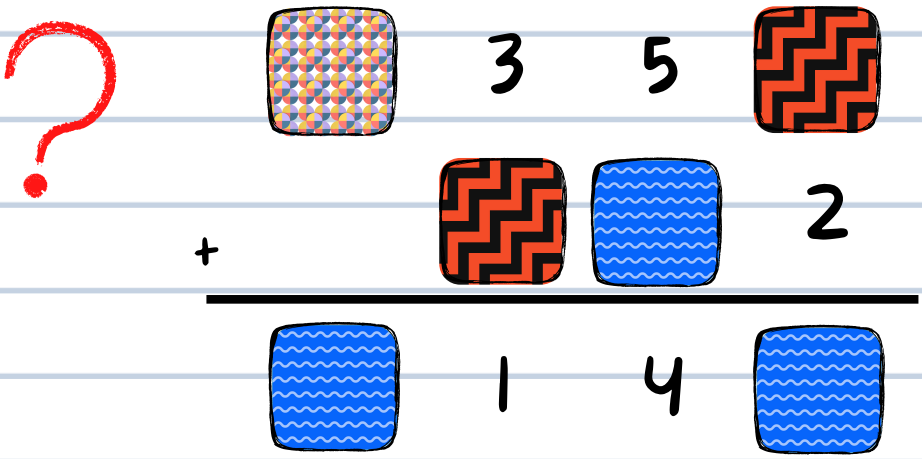